Place d'Aiguiles sur Une Horloge Analogique (I)

Nom: _____ Date: _____

Placer les aiguilles de l'horloge pour qu'elles montrent le temps indiqué.

1. 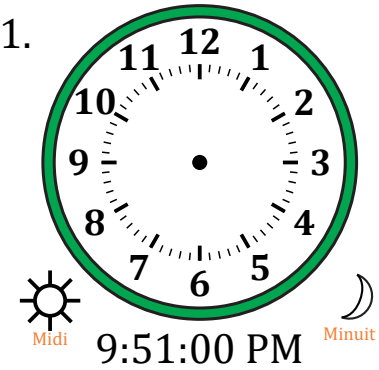

9:51:00 PM

2. 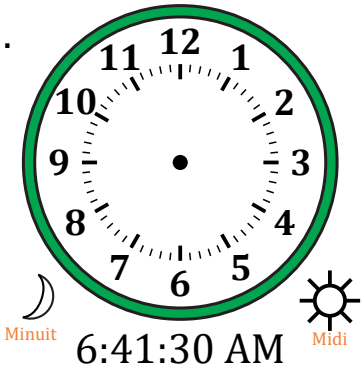

6:41:30 AM

3. 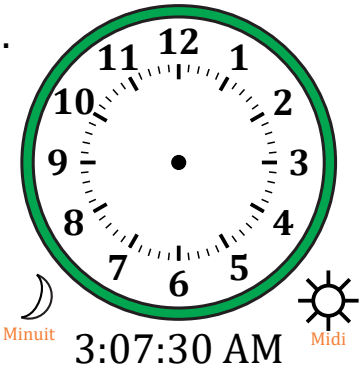

3:07:30 AM

4. 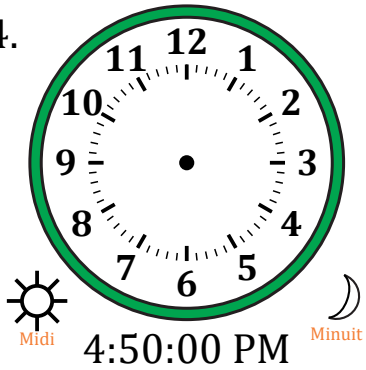

4:50:00 PM

5. 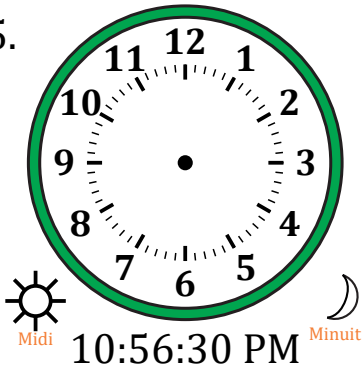

10:56:30 PM

6. 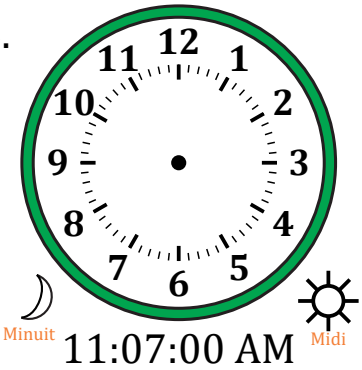

11:07:00 AM

7. 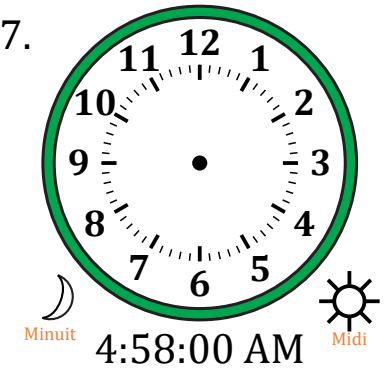

4:58:00 AM

8. 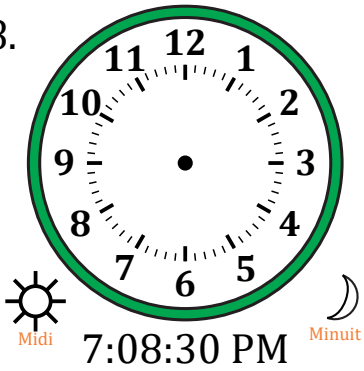

7:08:30 PM

9. 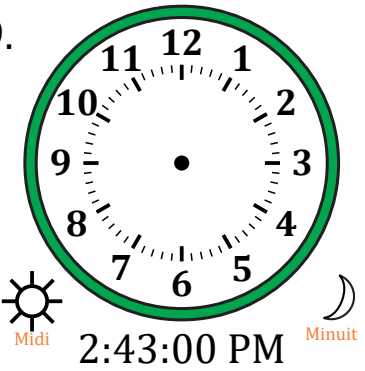

2:43:00 PM

10. 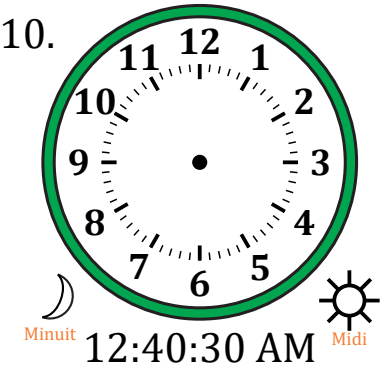

12:40:30 AM

11. 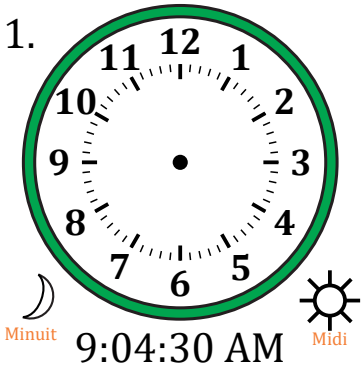

9:04:30 AM

12. 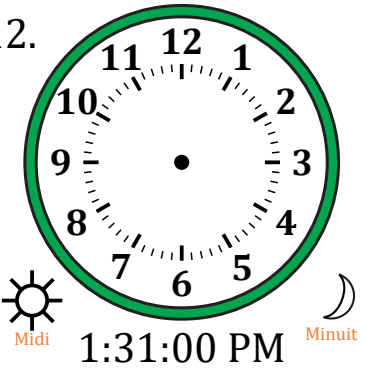

1:31:00 PM

Place d'Aiguiles sur Une Horloge Analogique (I) Solutions

Nom: _____ Date: _____

Placer les aiguilles de l'horloge pour qu'elles montrent le temps indiqué.

1. 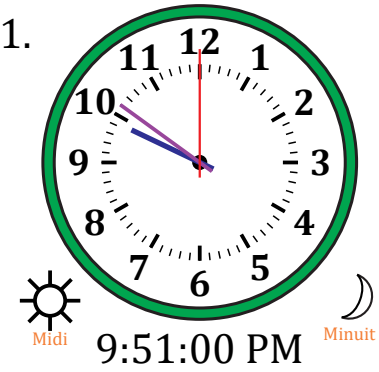

9:51:00 PM

2. 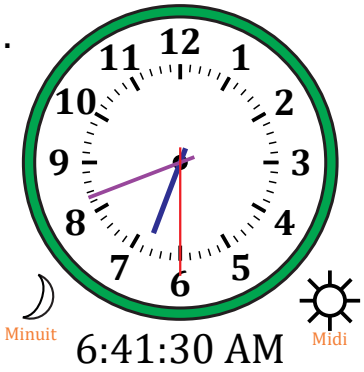

6:41:30 AM

3. 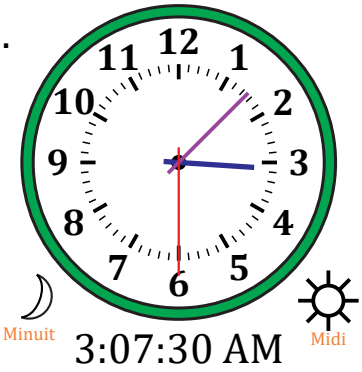

3:07:30 AM

4. 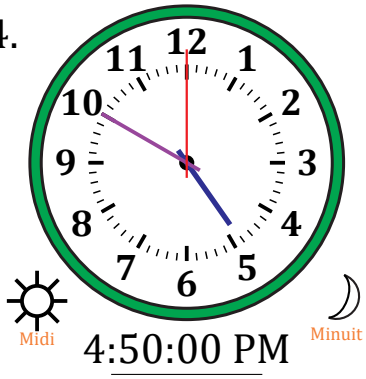

4:50:00 PM

5. 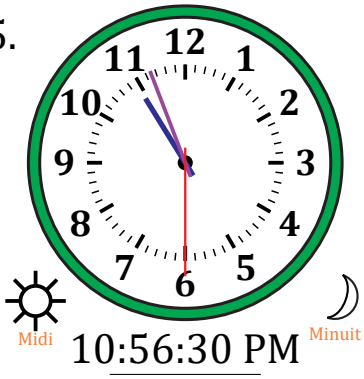

10:56:30 PM

6. 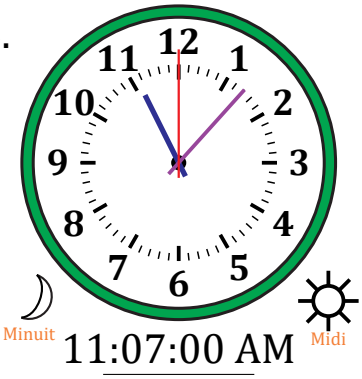

11:07:00 AM

7. 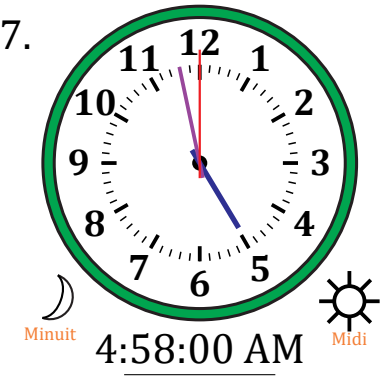

4:58:00 AM

8. 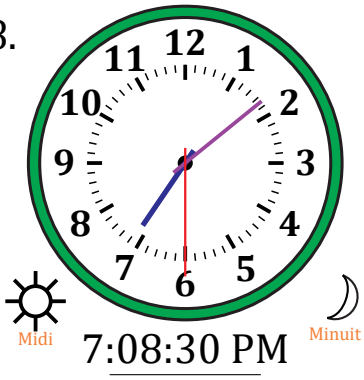

7:08:30 PM

9. 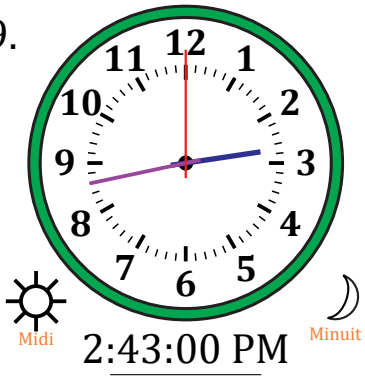

2:43:00 PM

10. 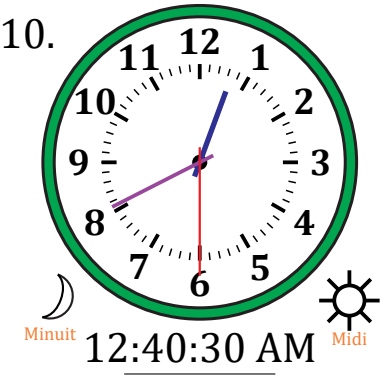

12:40:30 AM

11. 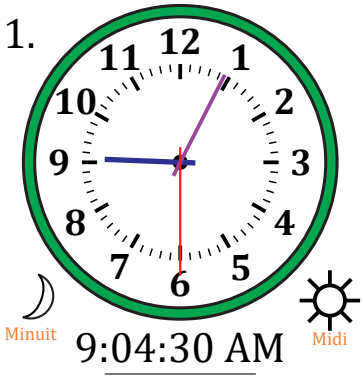

9:04:30 AM

12. 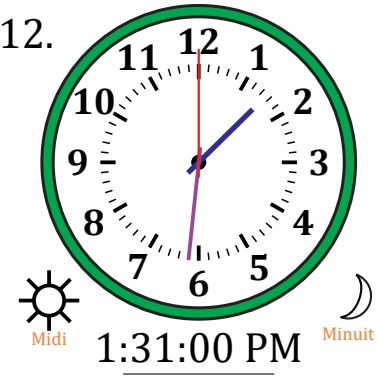

1:31:00 PM