Place d'Aiguiles sur Une Horloge Analogique (F)

Nom: _____ Date: _____

Placer les aiguilles de l'horloge pour qu'elles montrent le temps indiqué.

1. 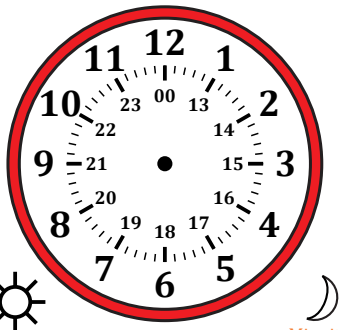

16h17m30s

2. 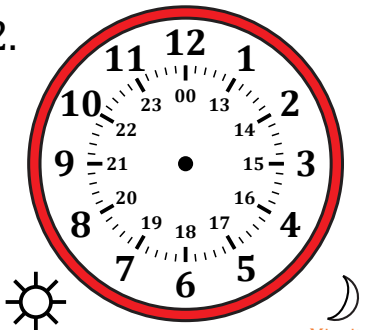

15h29m45s

3. 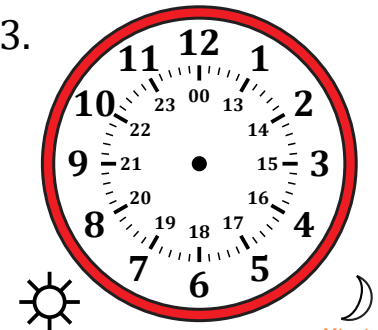

19h46m15s

4. 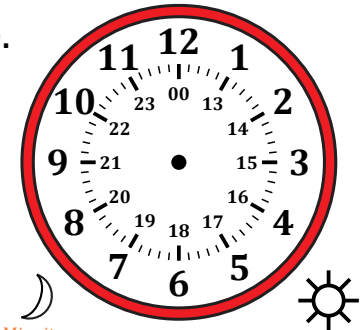

00h19m00s

5. 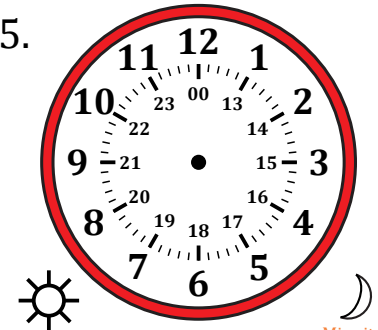

21h13m45s

6. 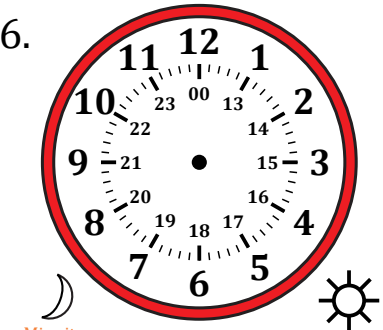

06h08m30s

7. 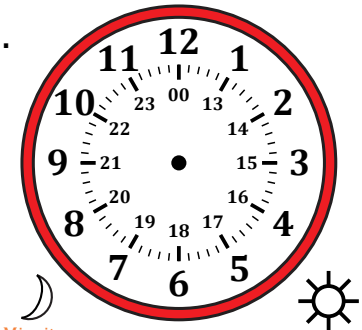

04h06m00s

8. 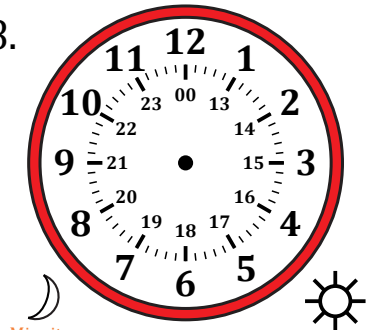

03h15m45s

9. 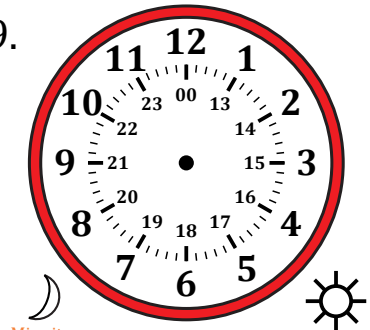

11h20m30s

10. 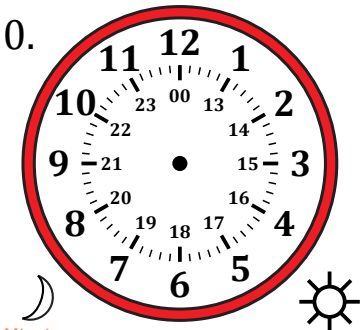

08h53m15s

11. 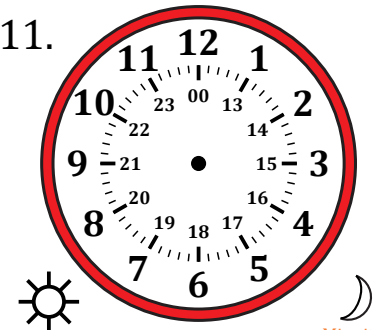

22h47m15s

12. 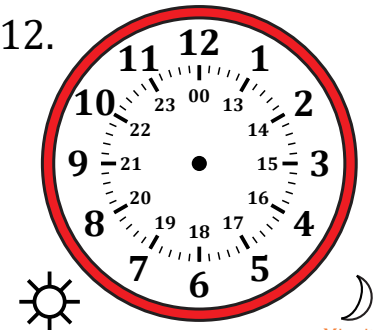

12h05m00s