Place d'Aiguiles sur Une Horloge Analogique (J)

Nom: _____ Date: _____

Placer les aiguilles de l'horloge pour qu'elles montrent le temps indiqué.

1. 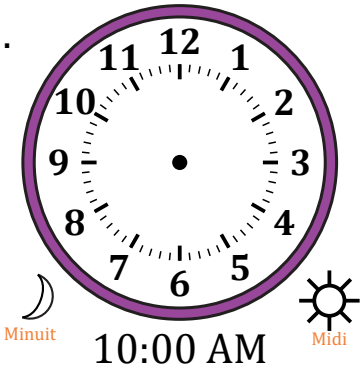

10:00 AM

2. 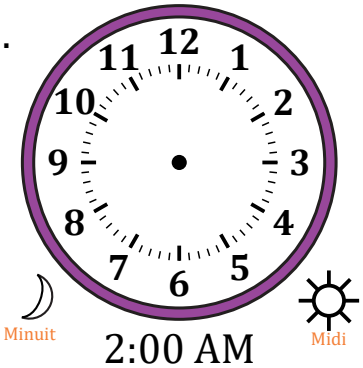

2:00 AM

3. 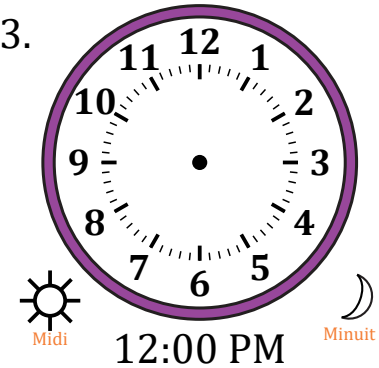

12:00 PM

4. 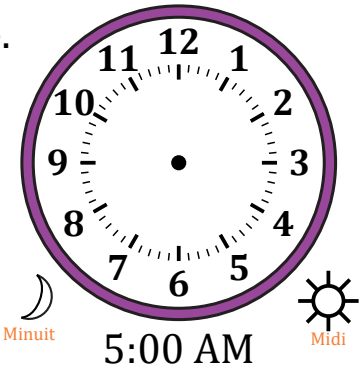

5:00 AM

5. 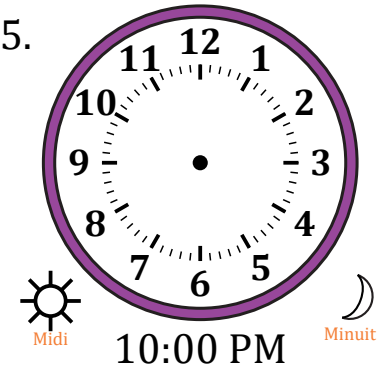

10:00 PM

6. 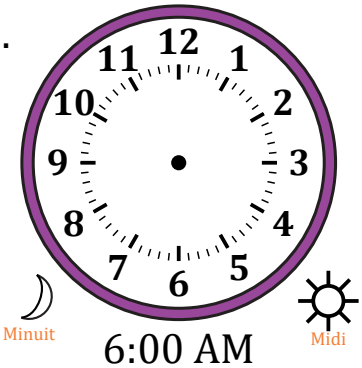

6:00 AM

7. 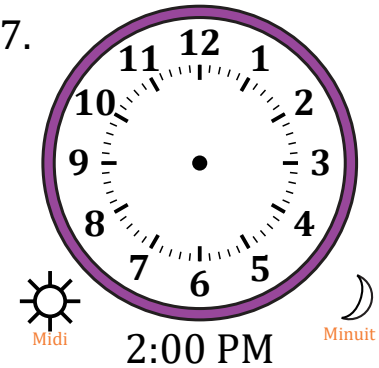

2:00 PM

8. 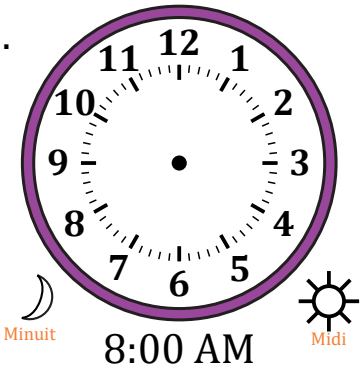

8:00 AM

9. 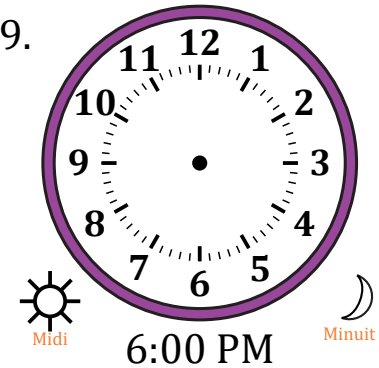

6:00 PM

10. 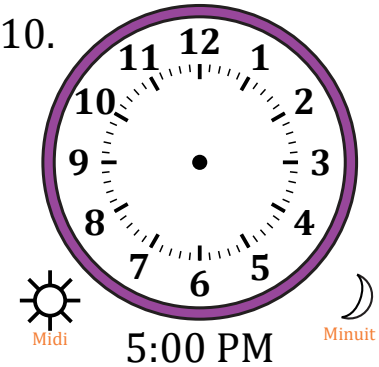

5:00 PM

11. 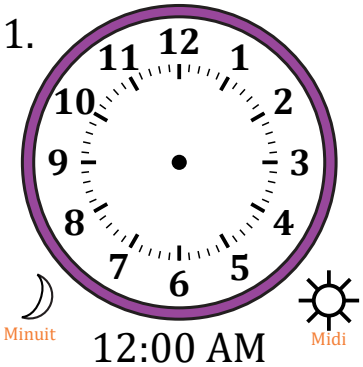

12:00 AM

12. 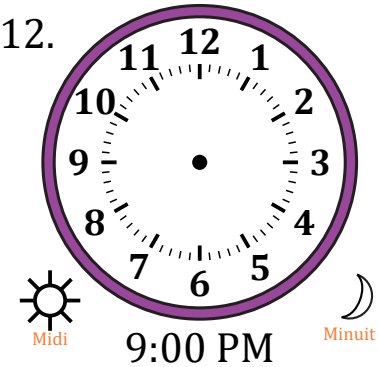

9:00 PM

Place d'Aiguiles sur Une Horloge Analogique (J) Solutions

Nom: _____ Date: _____

Placer les aiguilles de l'horloge pour qu'elles montrent le temps indiqué.

1.
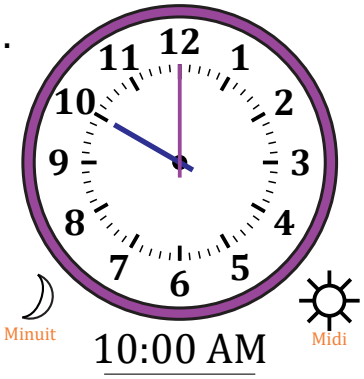

10:00 AM

2.
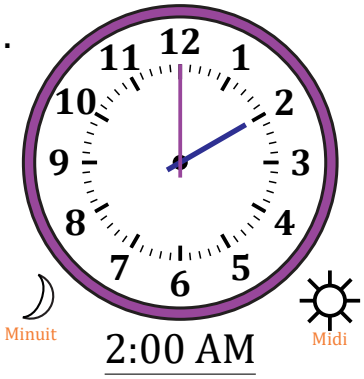

2:00 AM

3.
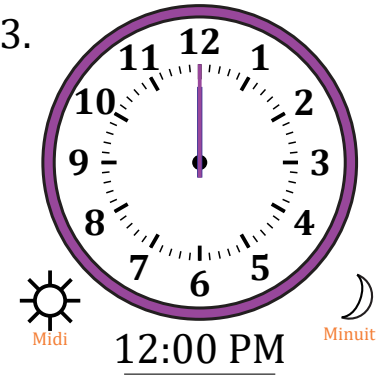

12:00 PM

4.
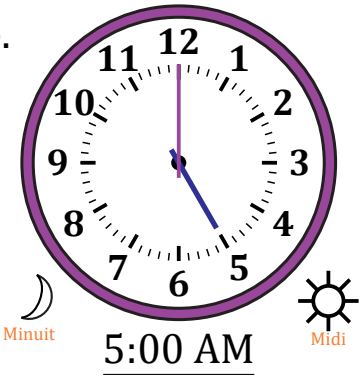

5:00 AM

5.
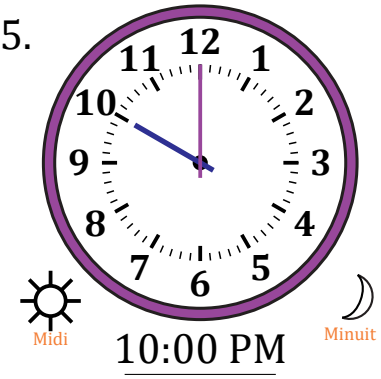

10:00 PM

6.
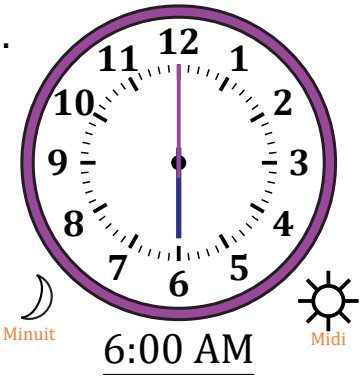

6:00 AM

7.
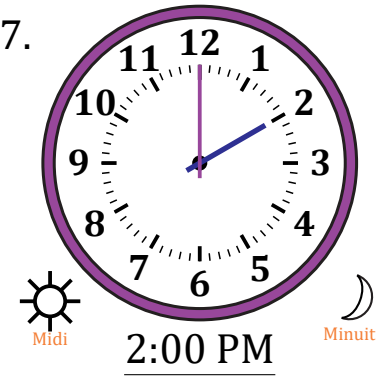

2:00 PM

8.
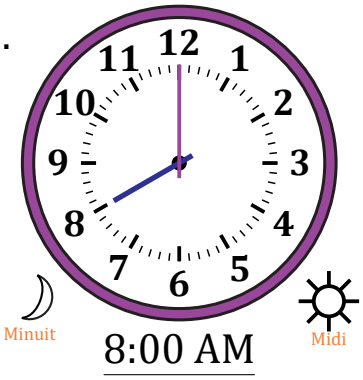

8:00 AM

9.
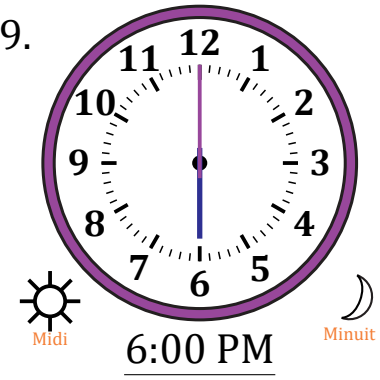

6:00 PM

10.
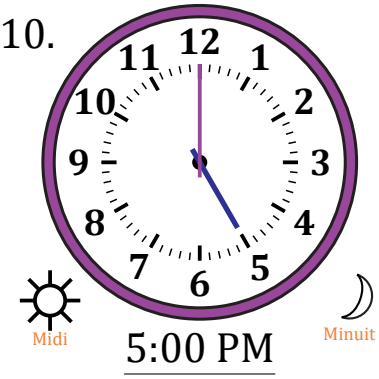

5:00 PM

11.
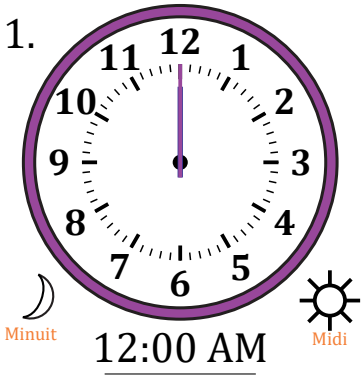

12:00 AM

12.
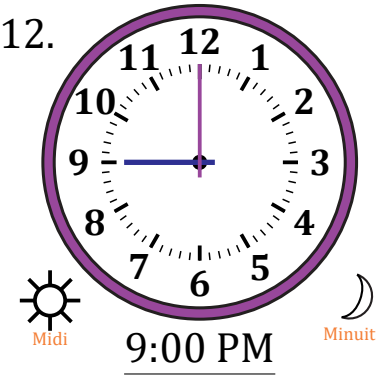

9:00 PM