Place d'Aiguiles sur Une Horloge Analogique (E)

Nom: _____ Date: _____

Placer les aiguilles de l'horloge pour qu'elles montrent le temps indiqué.

1. 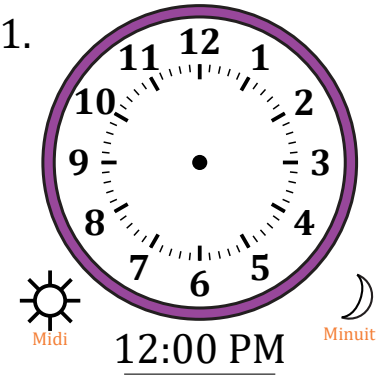

12:00 PM

2. 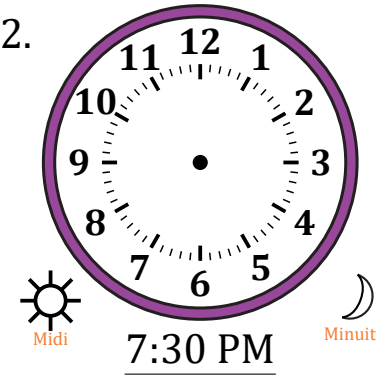

7:30 PM

3. 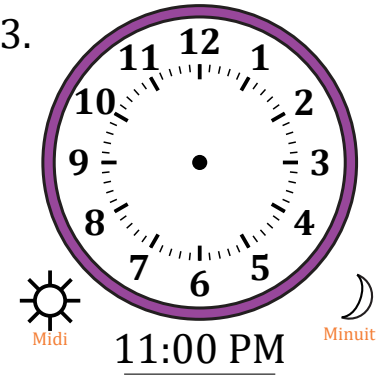

11:00 PM

4. 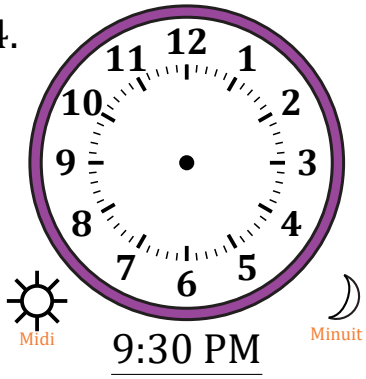

9:30 PM

5. 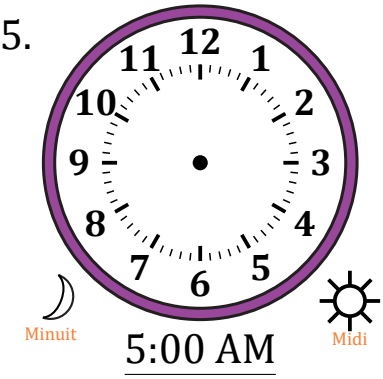

5:00 AM

6. 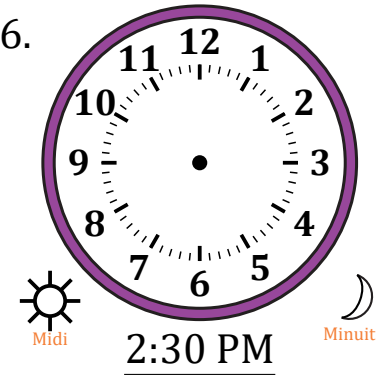

2:30 PM

7. 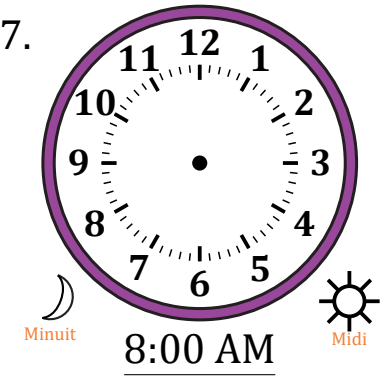

8:00 AM

8. 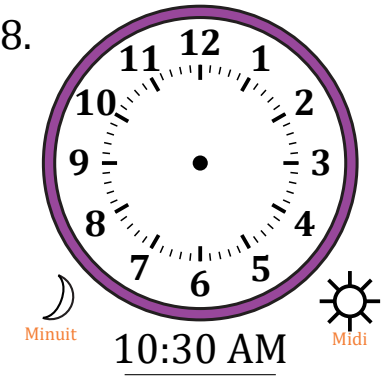

10:30 AM

9. 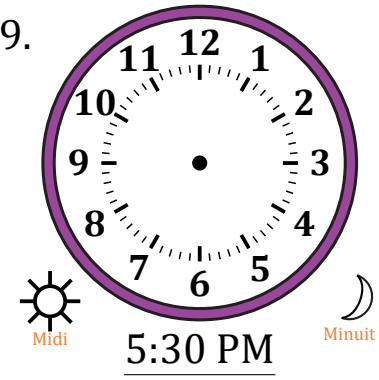

5:30 PM

10. 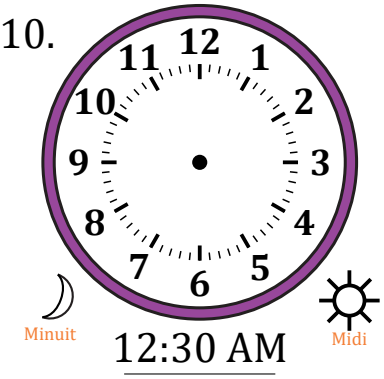

12:30 AM

11. 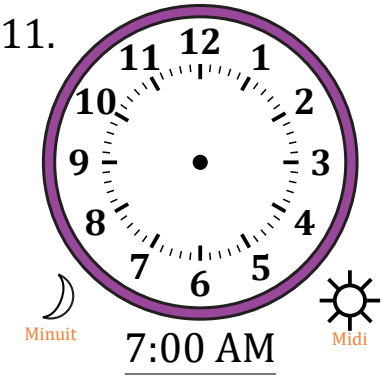

7:00 AM

12. 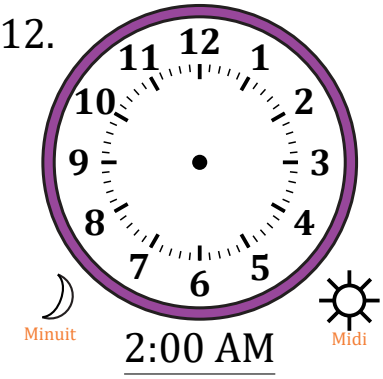

2:00 AM