Place d'Aiguiles sur Une Horloge Analogique (C)

Nom: _____ Date: _____

Placer les aiguilles de l'horloge pour qu'elles montrent le temps indiqué.

1.
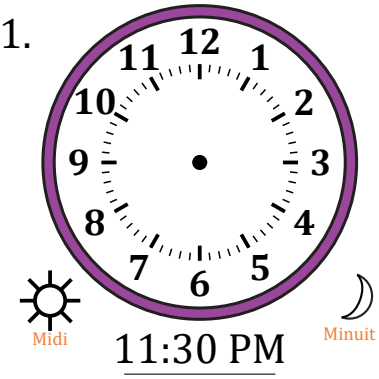

11:30 PM

2.
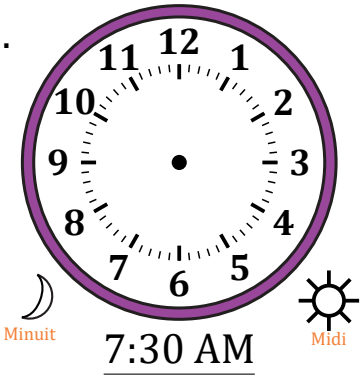

7:30 AM

3.
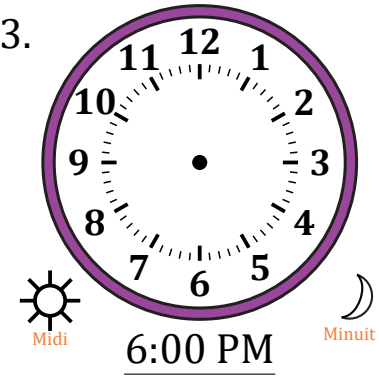

6:00 PM

4.
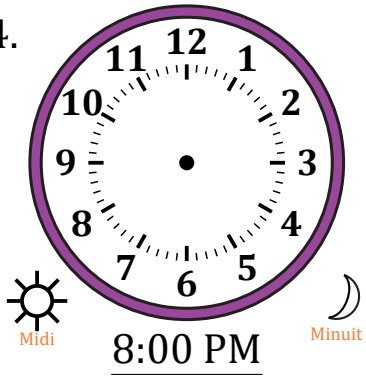

8:00 PM

5.
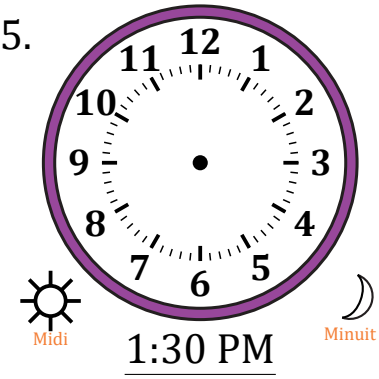

1:30 PM

6.
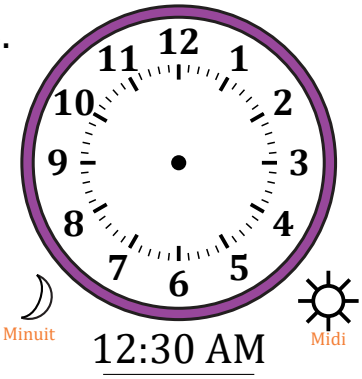

12:30 AM

7.
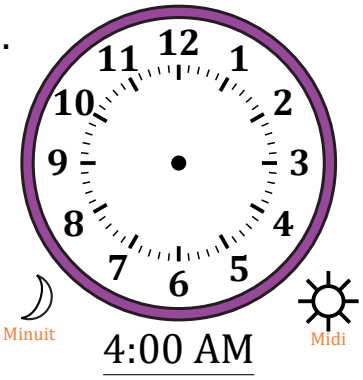

4:00 AM

8.
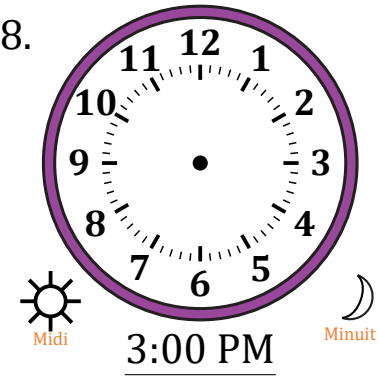

3:00 PM

9.
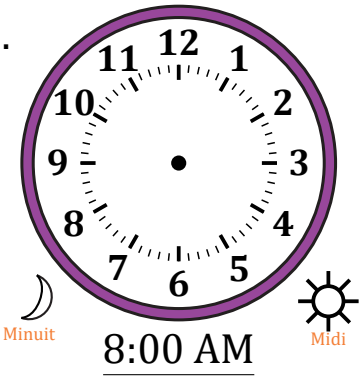

8:00 AM

10.
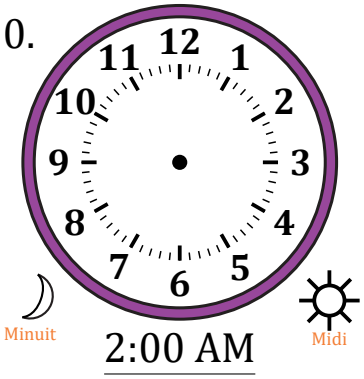

2:00 AM

11.
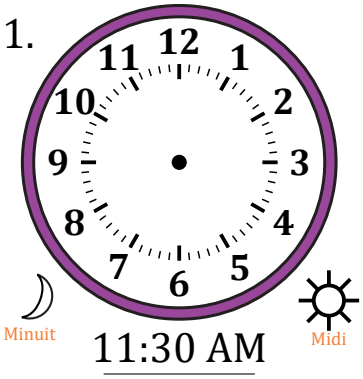

11:30 AM

12.
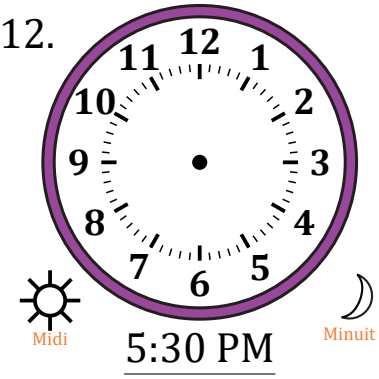

5:30 PM

Place d'Aiguiles sur Une Horloge Analogique (C) Solutions

Nom: _____ Date: _____

Placer les aiguilles de l'horloge pour qu'elles montrent le temps indiqué.

1. 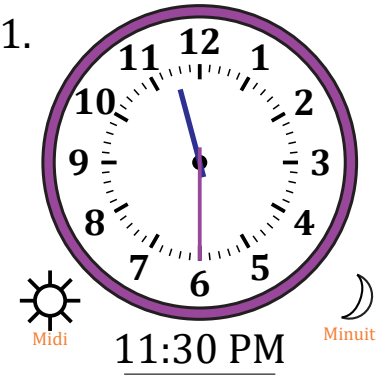

11:30 PM

2. 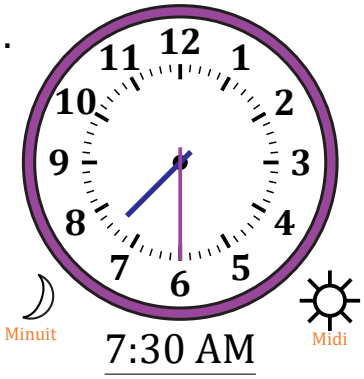

7:30 AM

3. 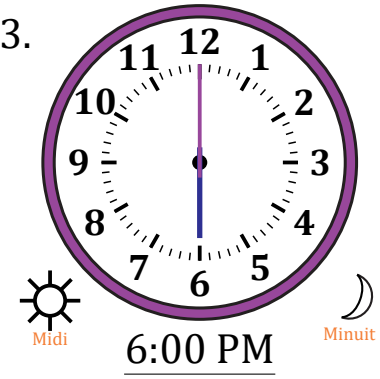

6:00 PM

4. 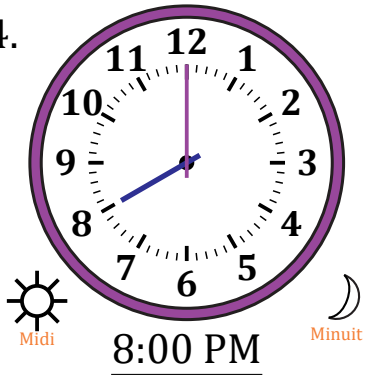

8:00 PM

5. 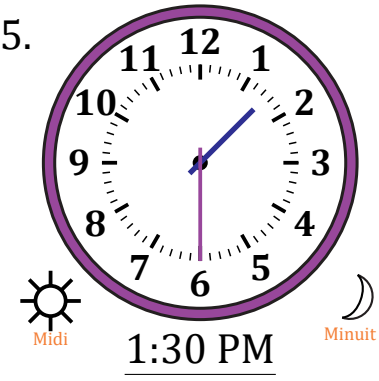

1:30 PM

6. 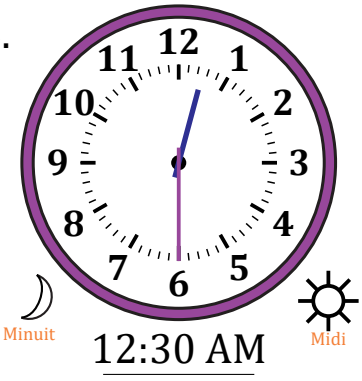

12:30 AM

7. 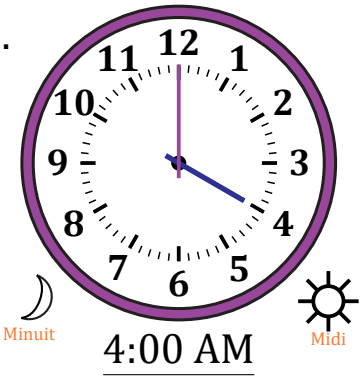

4:00 AM

8. 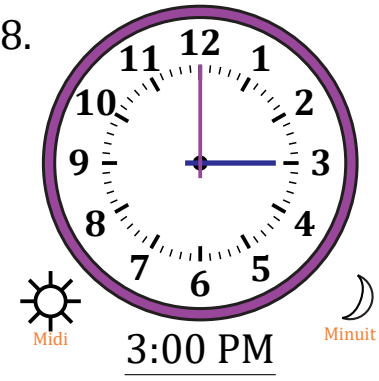

3:00 PM

9. 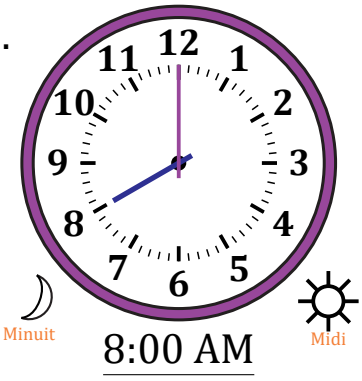

8:00 AM

10. 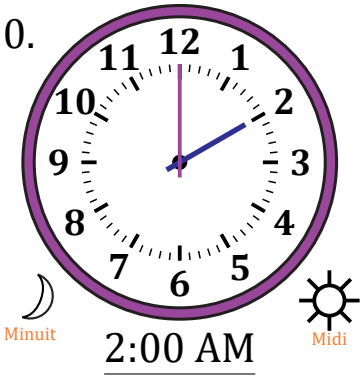

2:00 AM

11. 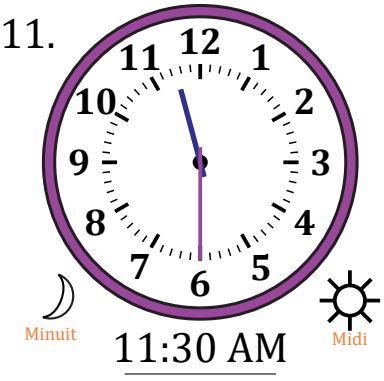

11:30 AM

12. 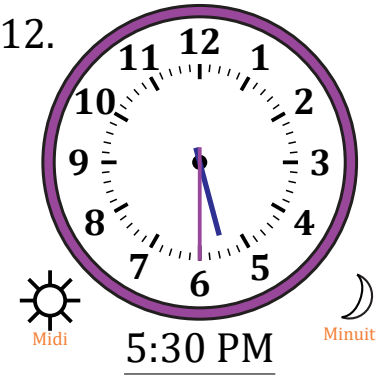

5:30 PM