Place d'Aiguiles sur Une Horloge Analogique (G)

Nom: _____ Date: _____

Placer les aiguilles de l'horloge pour qu'elles montrent le temps indiqué.

1. 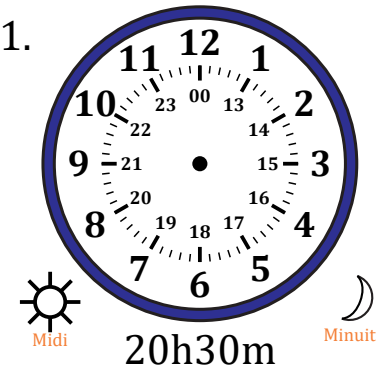

20h30m

2. 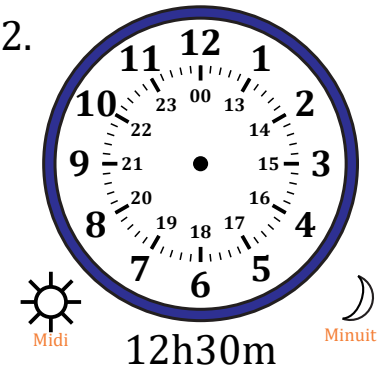

12h30m

3. 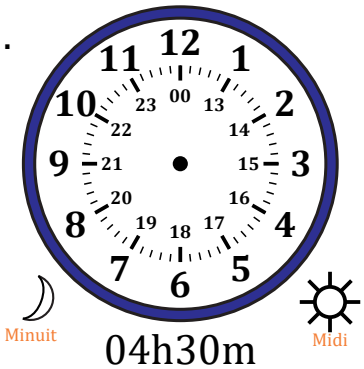

04h30m

4. 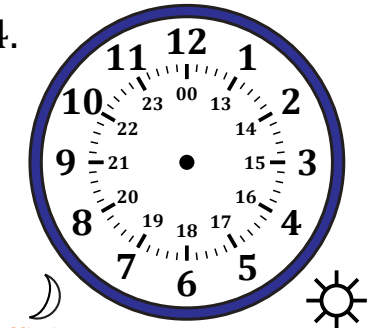

11h00m

5. 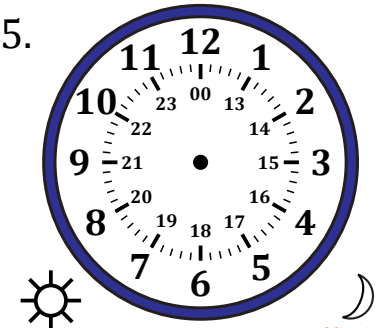

18h00m

6. 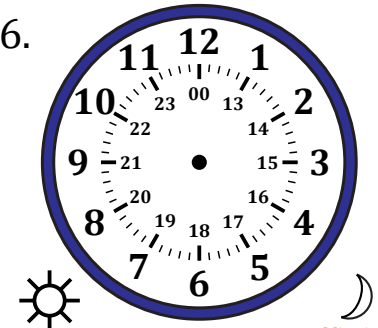

14h30m

7. 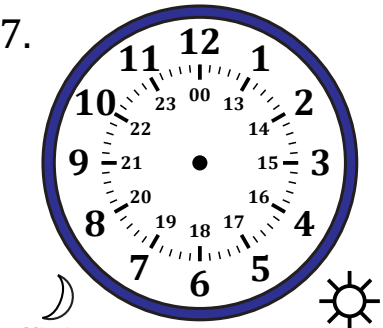

03h30m

8. 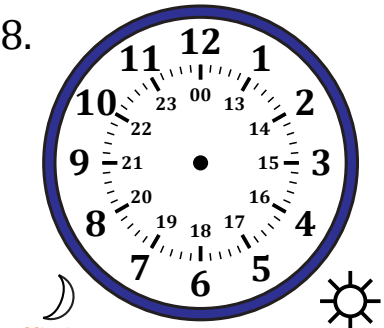

09h00m

9. 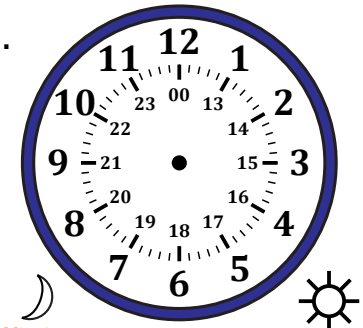

07h00m

10. 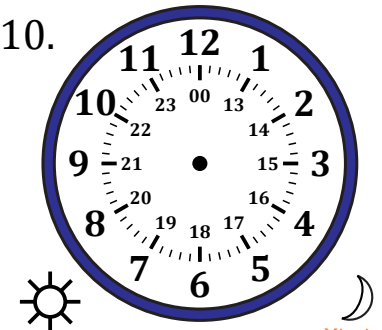

16h00m

11. 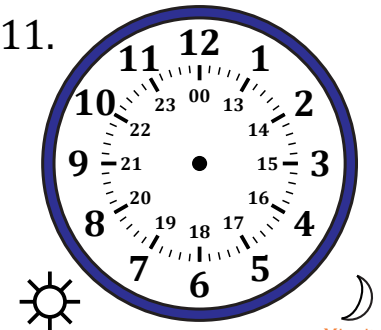

23h00m

12. 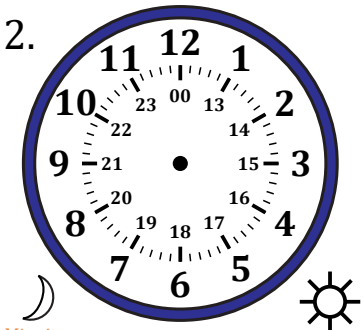

00h30m

Place d'Aiguiles sur Une Horloge Analogique (G) Solutions

Nom: _____ Date: _____

Placer les aiguilles de l'horloge pour qu'elles montrent le temps indiqué.

1.
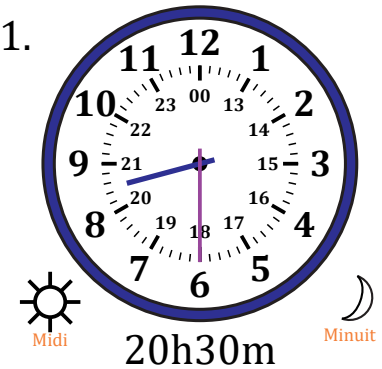

20h30m

2.
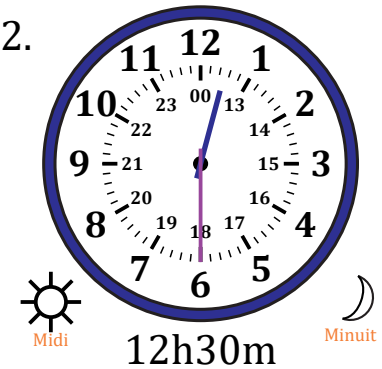

12h30m

3.
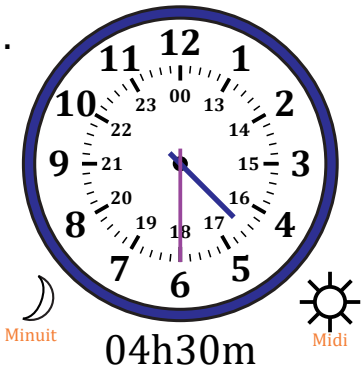

04h30m

4.
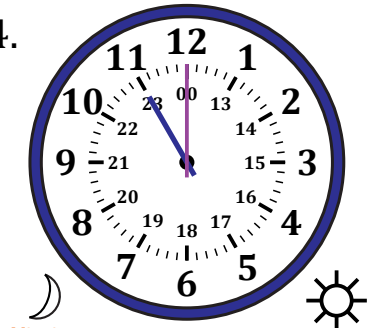

11h00m

5.
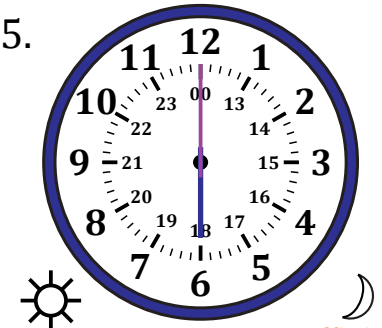

18h00m

6.
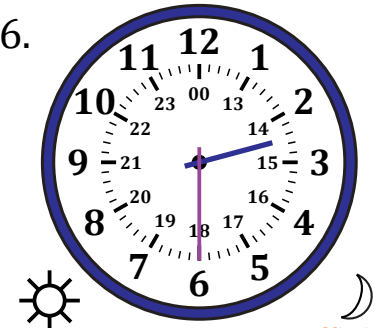

14h30m

7.
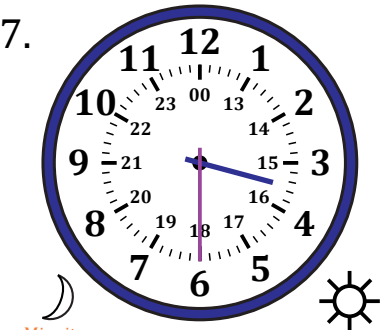

03h30m

8.
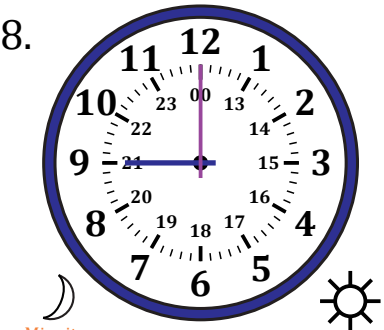

09h00m

9.
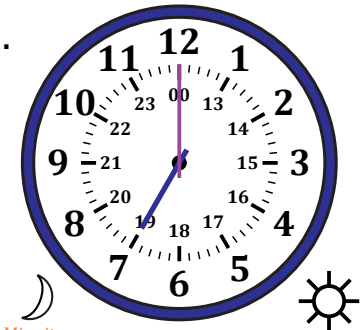

07h00m

10.
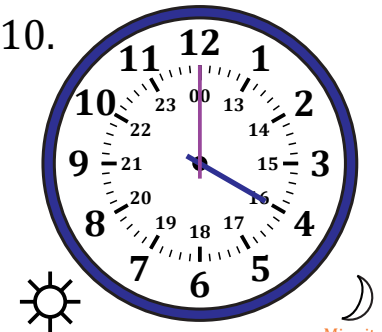

16h00m

11.
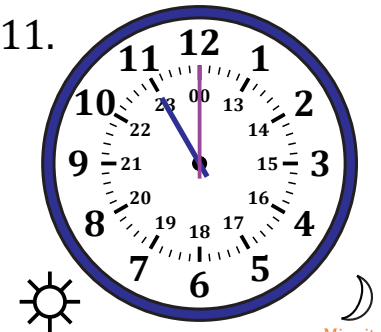

23h00m

12.
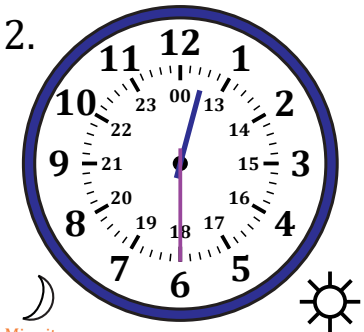

00h30m