Place d'Aiguiles sur Une Horloge Analogique (J)

Nom: _____ Date: _____

Placer les aiguilles de l'horloge pour qu'elles montrent le temps indiqué.

1.
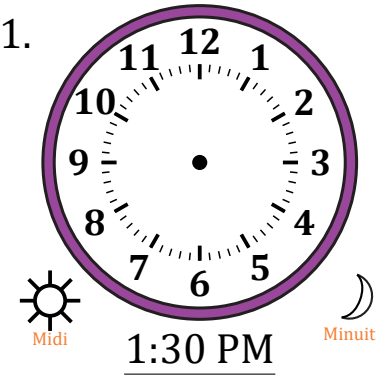

1:30 PM

2.
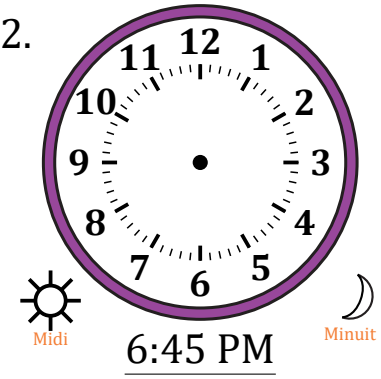

6:45 PM

3.
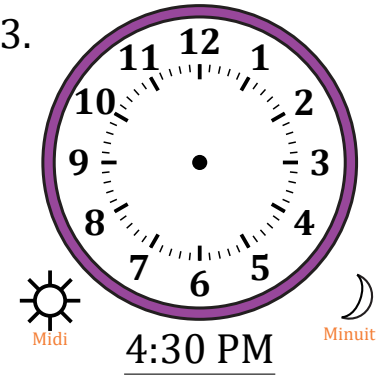

4:30 PM

4.
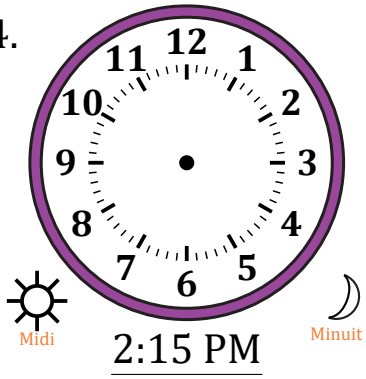

2:15 PM

5.
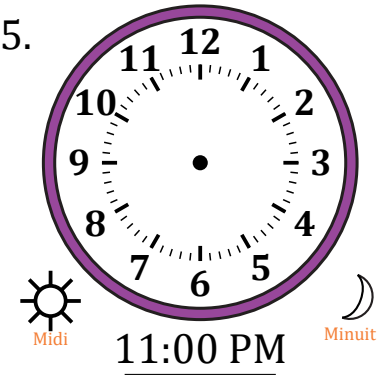

11:00 PM

6.
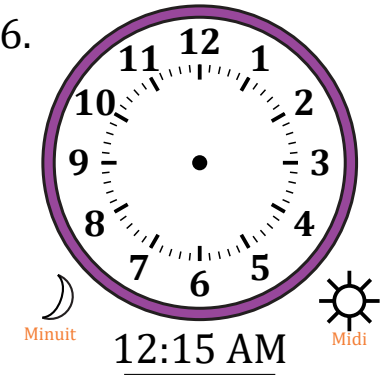

12:15 AM

7.
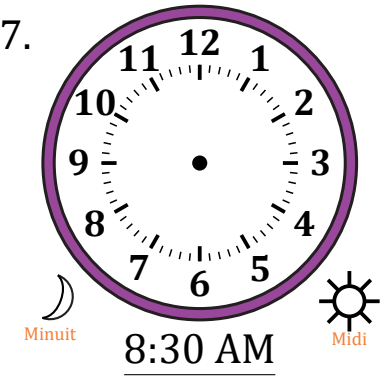

8:30 AM

8.
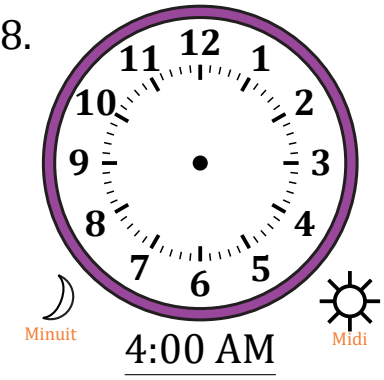

4:00 AM

9.
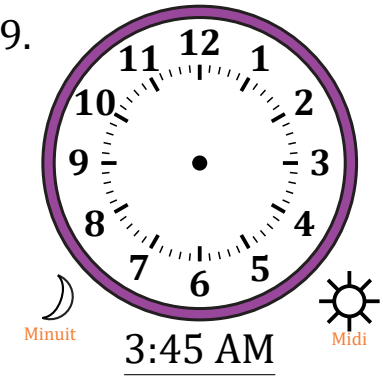

3:45 AM

10.
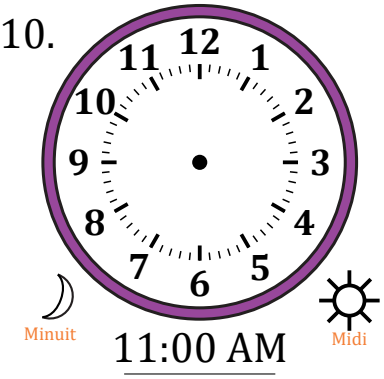

11:00 AM

11.
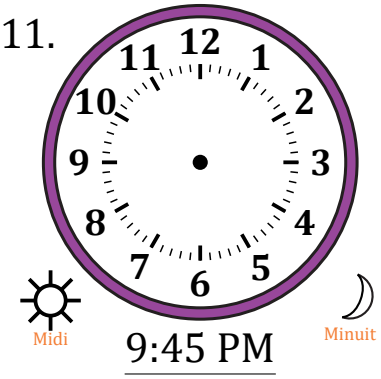

9:45 PM

12.
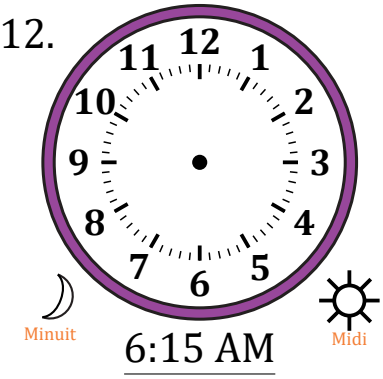

6:15 AM

Place d'Aiguiles sur Une Horloge Analogique (J) Solutions

Nom: _____ Date: _____

Placer les aiguilles de l'horloge pour qu'elles montrent le temps indiqué.

1. 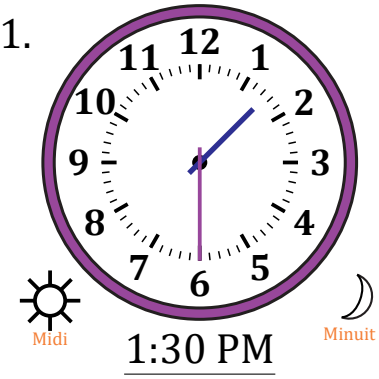

1:30 PM

2. 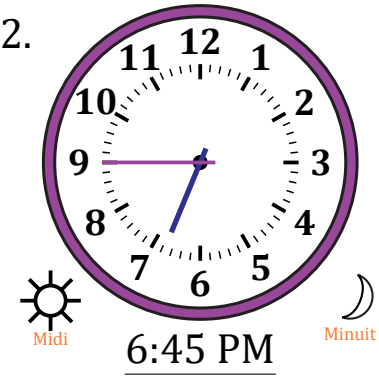

6:45 PM

3. 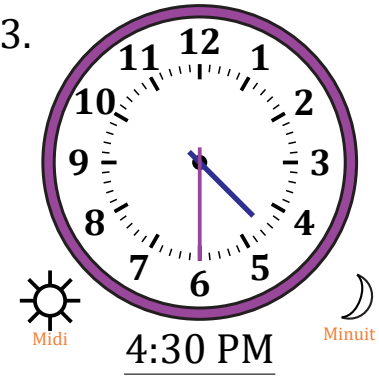

4:30 PM

4. 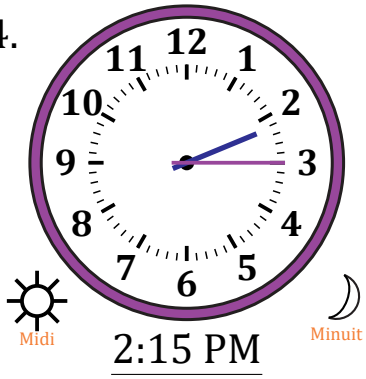

2:15 PM

5. 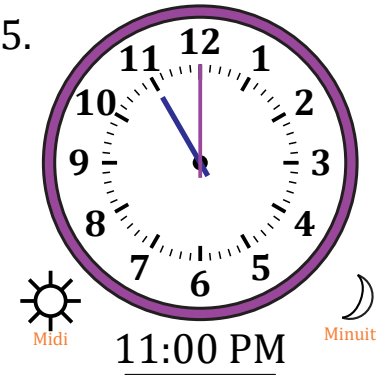

11:00 PM

6. 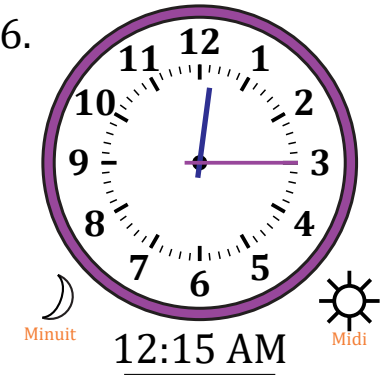

12:15 AM

7. 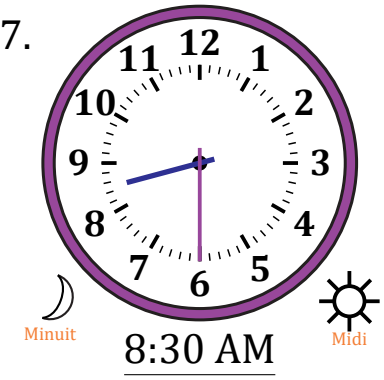

8:30 AM

8. 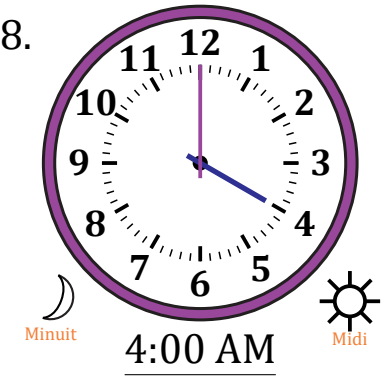

4:00 AM

9. 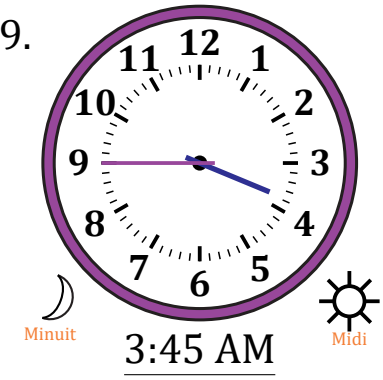

3:45 AM

10. 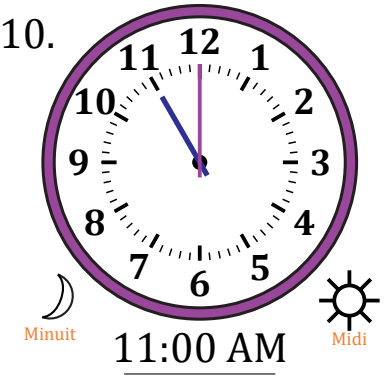

11:00 AM

11. 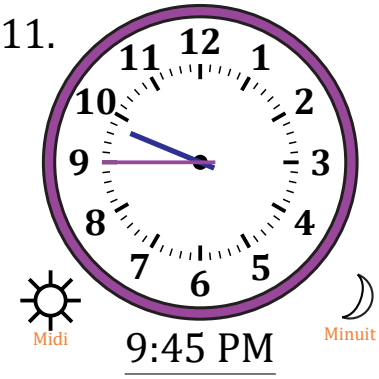

9:45 PM

12. 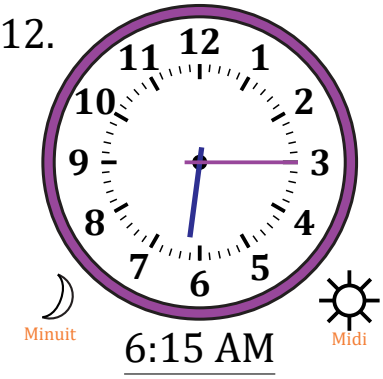

6:15 AM