Place d'Aiguiles sur Une Horloge Analogique (E)

Nom: _____ Date: _____

Placer les aiguilles de l'horloge pour qu'elles montrent le temps indiqué.

1. 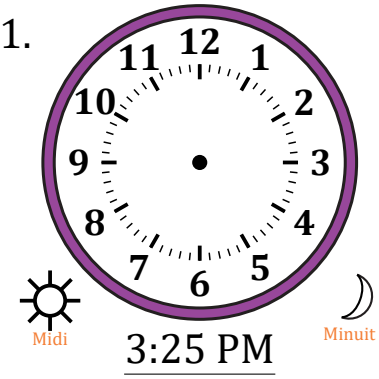

3:25 PM

2. 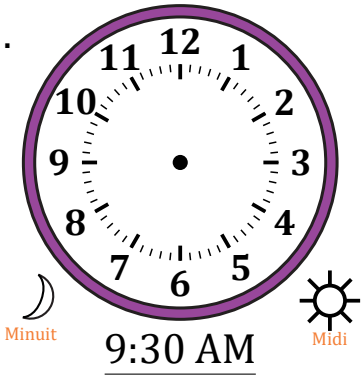

9:30 AM

3. 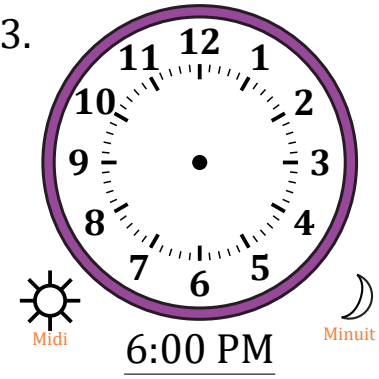

6:00 PM

4. 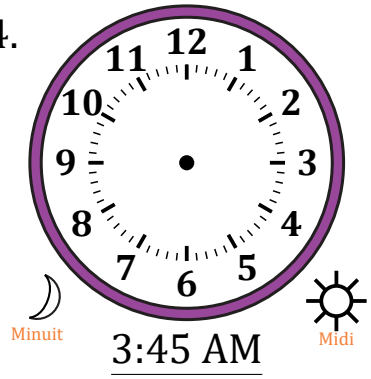

3:45 AM

5. 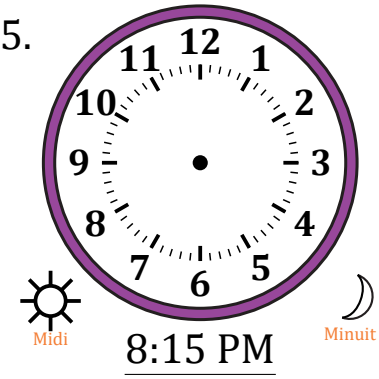

8:15 PM

6. 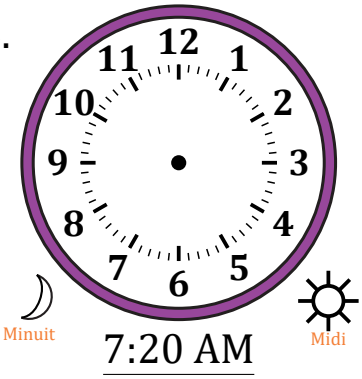

7:20 AM

7. 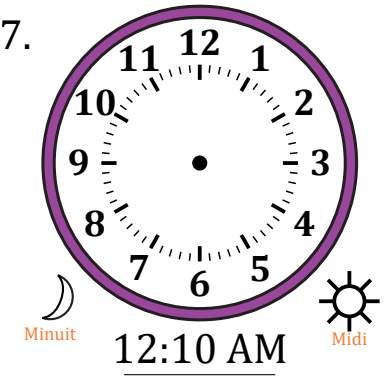

12:10 AM

8. 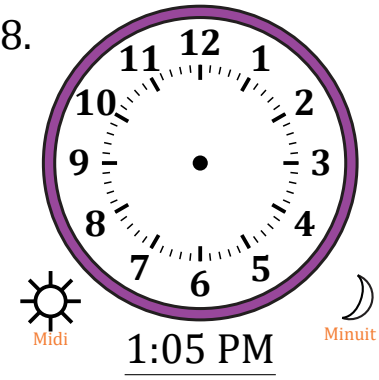

1:05 PM

9. 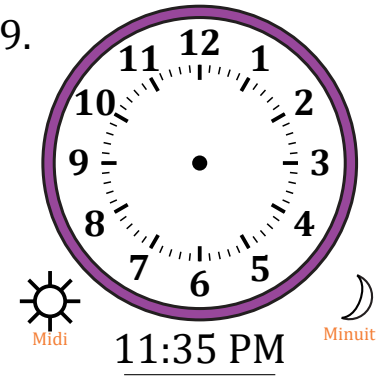

11:35 PM

10. 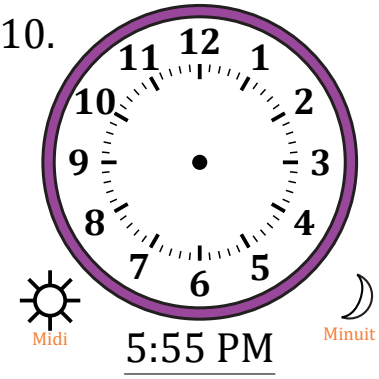

5:55 PM

11. 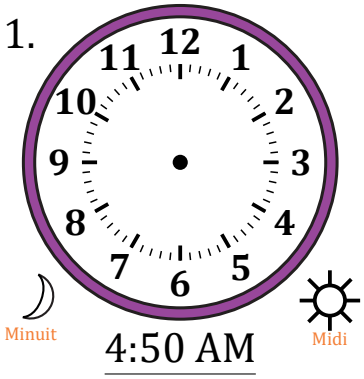

4:50 AM

12. 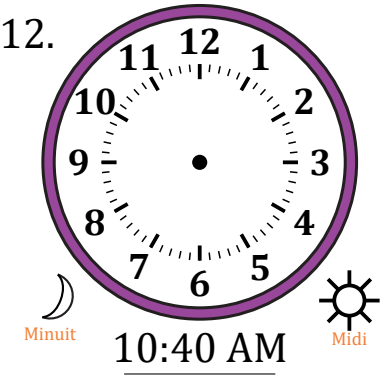

10:40 AM

Place d'Aiguiles sur Une Horloge Analogique (E) Solutions

Nom: _____ Date: _____

Placer les aiguilles de l'horloge pour qu'elles montrent le temps indiqué.

1. 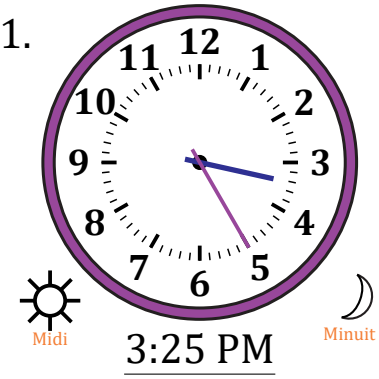

3:25 PM

2. 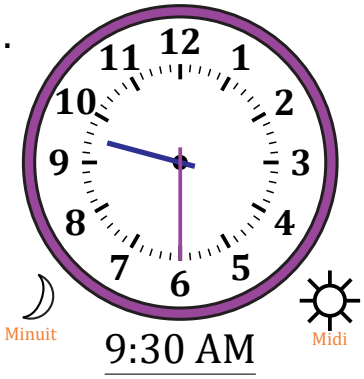

9:30 AM

3. 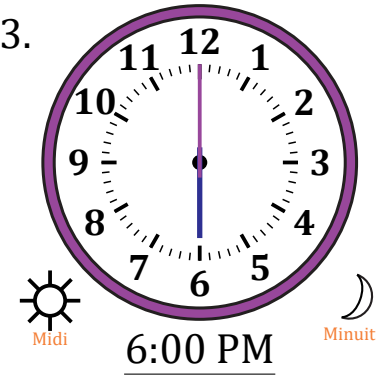

6:00 PM

4. 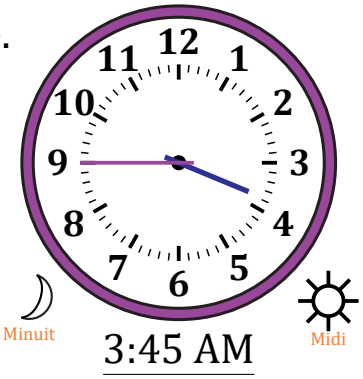

3:45 AM

5. 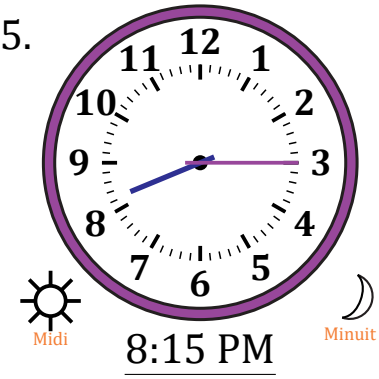

8:15 PM

6. 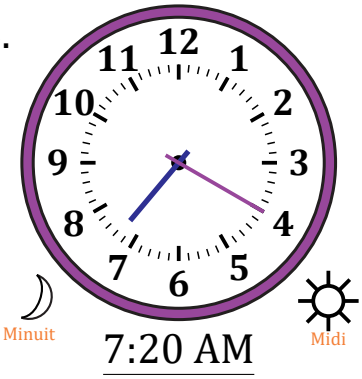

7:20 AM

7. 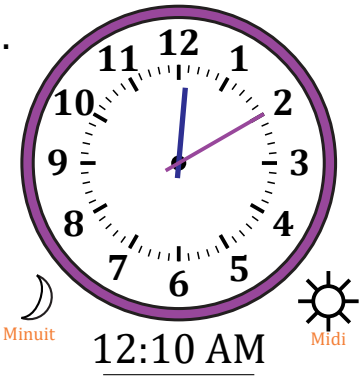

12:10 AM

8. 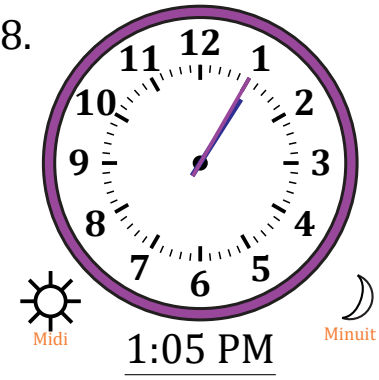

1:05 PM

9. 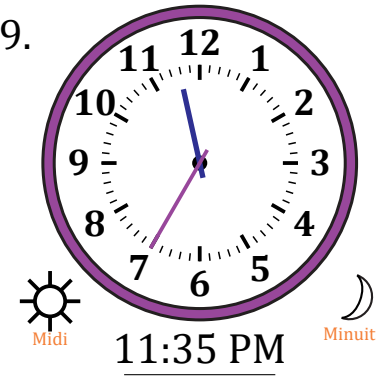

11:35 PM

10. 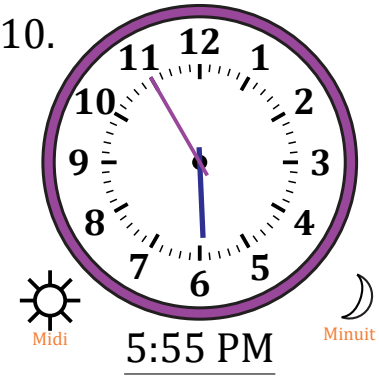

5:55 PM

11. 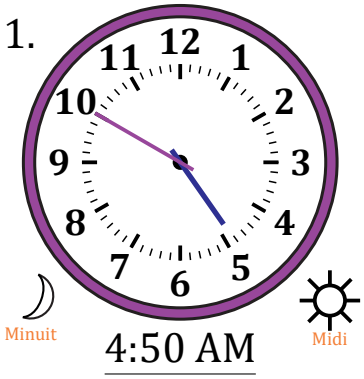

4:50 AM

12. 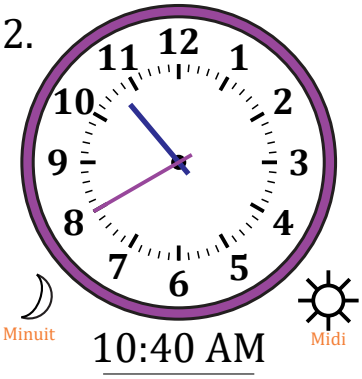

10:40 AM