Place d'Aiguiles sur Une Horloge Analogique (C)

Nom: _____ Date: _____

Placer les aiguilles de l'horloge pour qu'elles montrent le temps indiqué.

1. 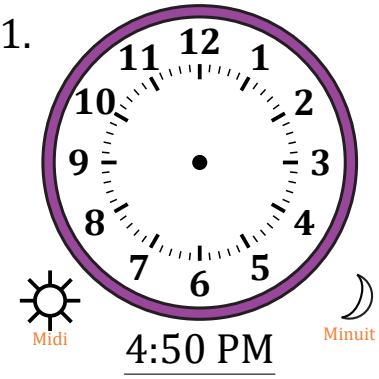

4:50 PM

2. 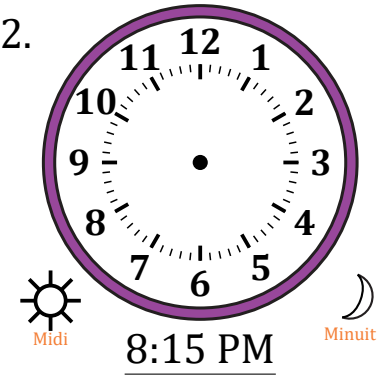

8:15 PM

3. 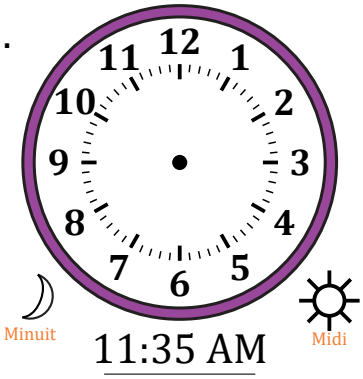

11:35 AM

4. 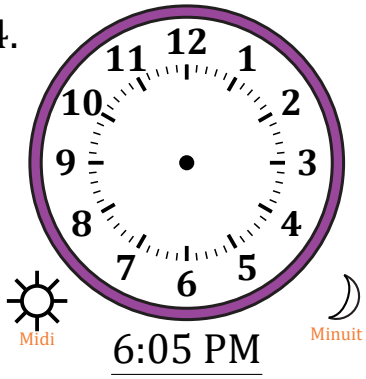

6:05 PM

5. 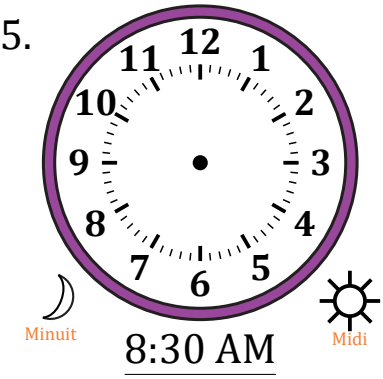

8:30 AM

6. 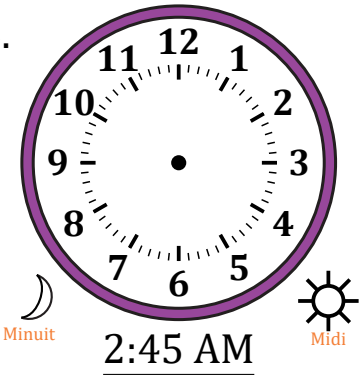

2:45 AM

7. 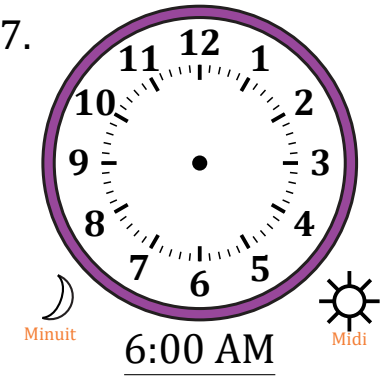

6:00 AM

8. 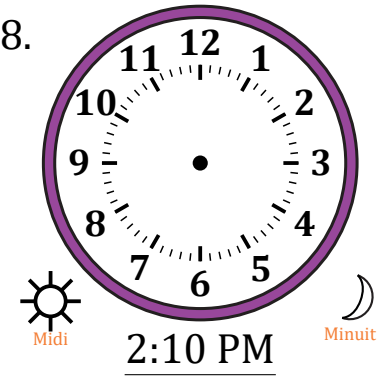

2:10 PM

9. 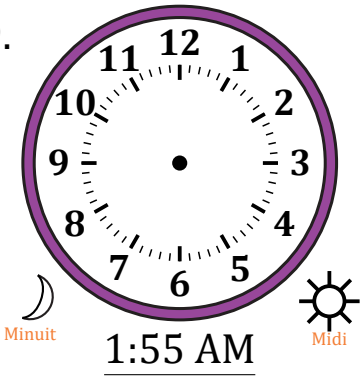

1:55 AM

10. 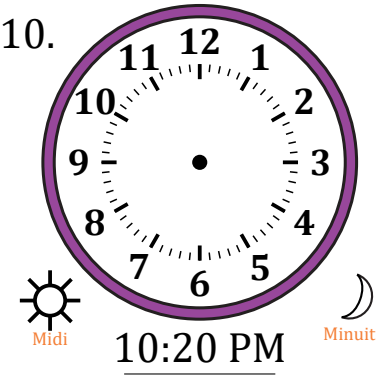

10:20 PM

11. 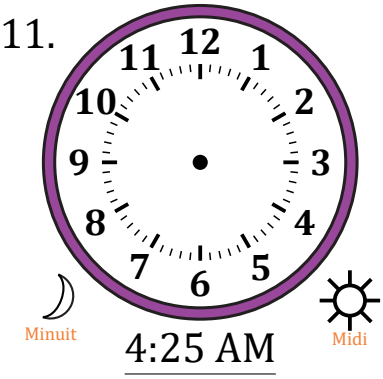

4:25 AM

12. 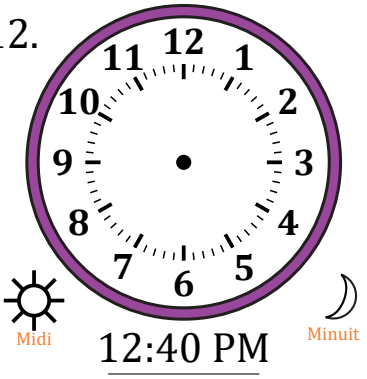

12:40 PM

Place d'Aiguiles sur Une Horloge Analogique (C) Solutions

Nom: _____ Date: _____

Placer les aiguilles de l'horloge pour qu'elles montrent le temps indiqué.

1. 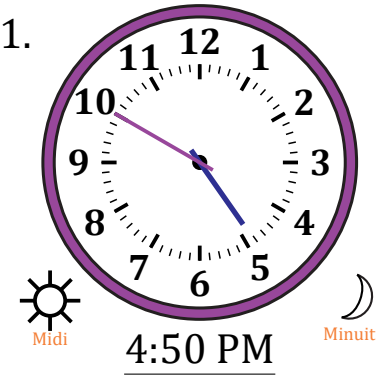

4:50 PM

2. 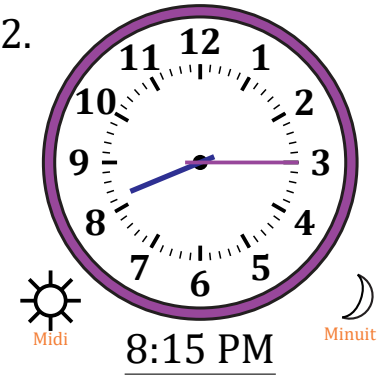

8:15 PM

3. 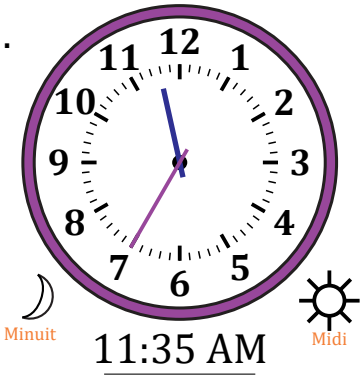

11:35 AM

4. 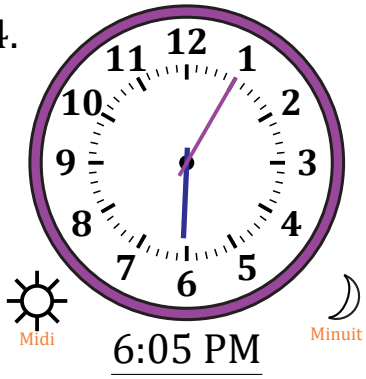

6:05 PM

5. 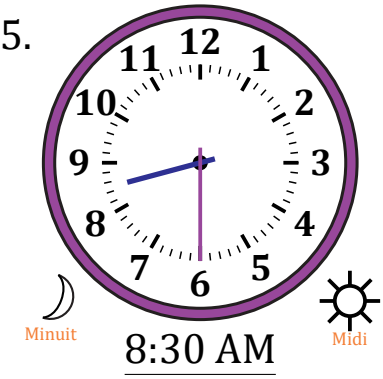

8:30 AM

6. 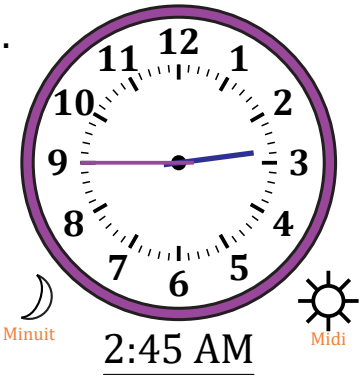

2:45 AM

7. 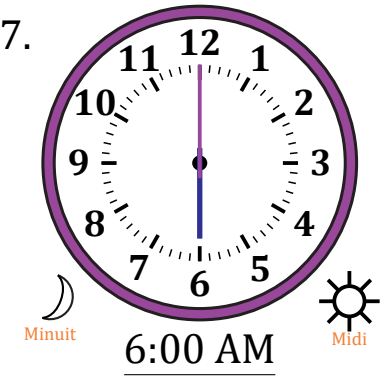

6:00 AM

8. 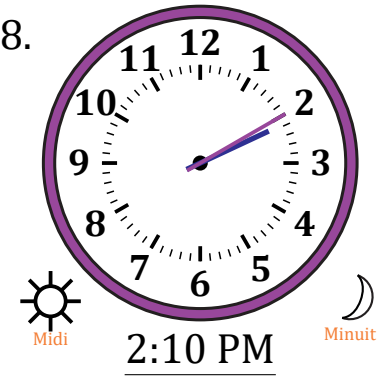

2:10 PM

9. 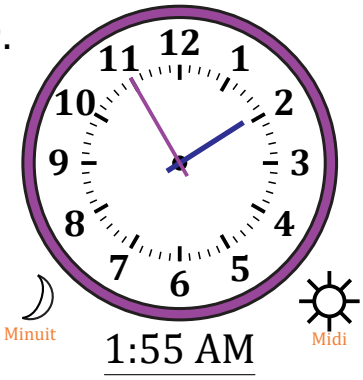

1:55 AM

10. 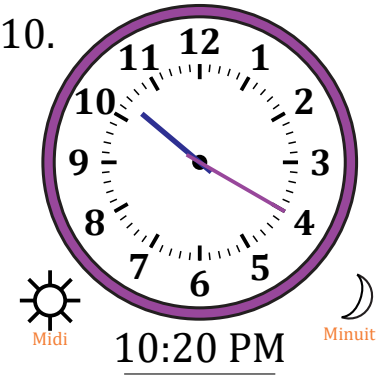

10:20 PM

11. 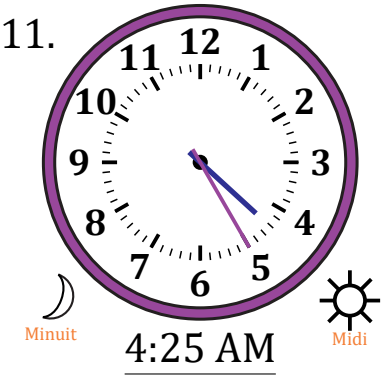

4:25 AM

12. 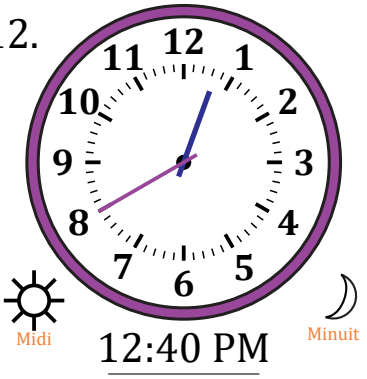

12:40 PM