Place d'Aiguiles sur Une Horloge Analogique (A)

Nom: _____ Date: _____

Placer les aiguilles de l'horloge pour qu'elles montrent le temps indiqué.

1. 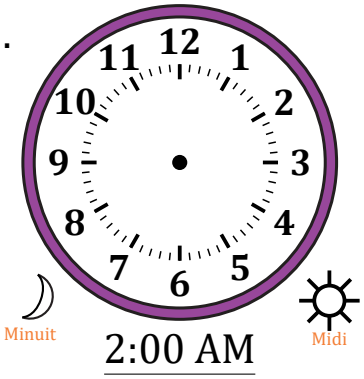

2:00 AM

2. 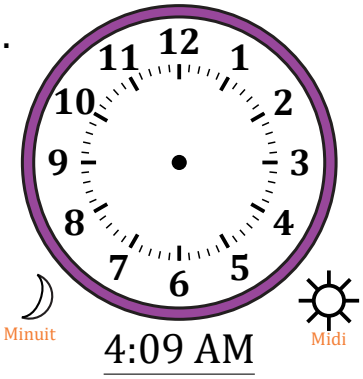

4:09 AM

3. 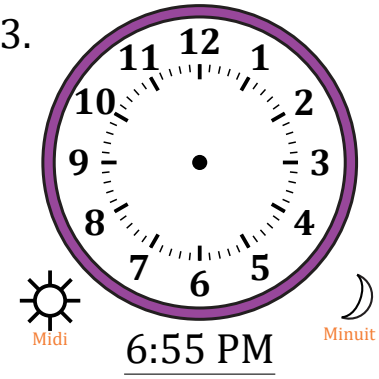

6:55 PM

4. 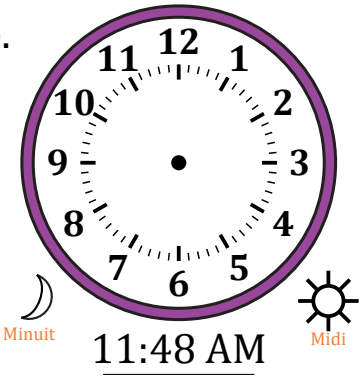

11:48 AM

5. 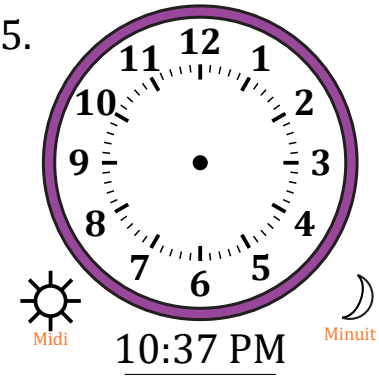

10:37 PM

6. 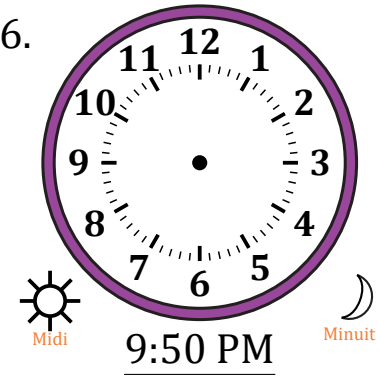

9:50 PM

7. 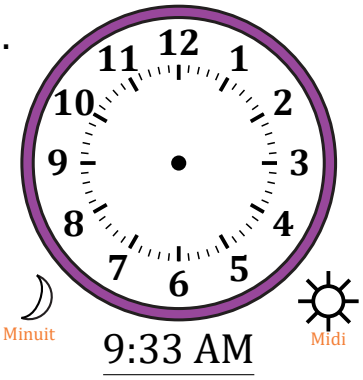

9:33 AM

8. 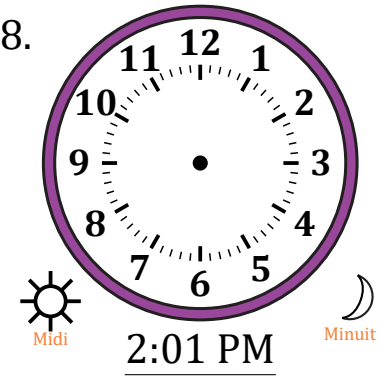

2:01 PM

9. 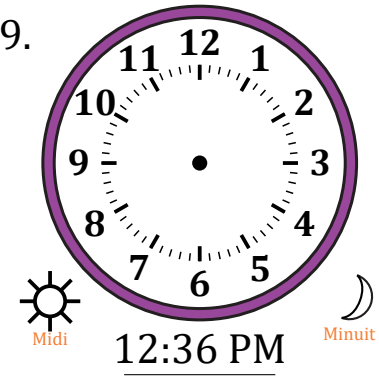

12:36 PM

10. 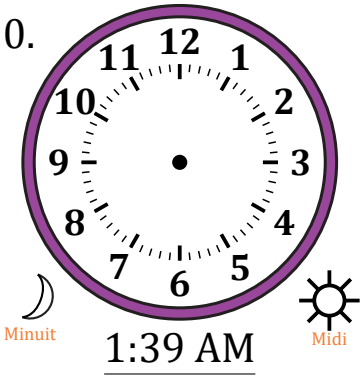

1:39 AM

11. 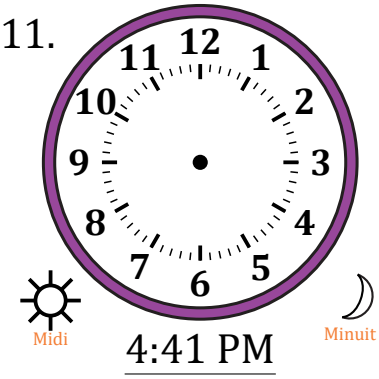

4:41 PM

12. 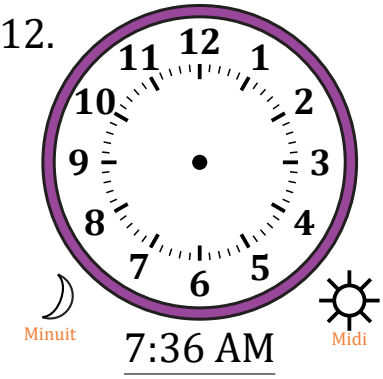

7:36 AM

Place d'Aiguiles sur Une Horloge Analogique (A) Solutions

Nom: _____ Date: _____

Placer les aiguilles de l'horloge pour qu'elles montrent le temps indiqué.

1.
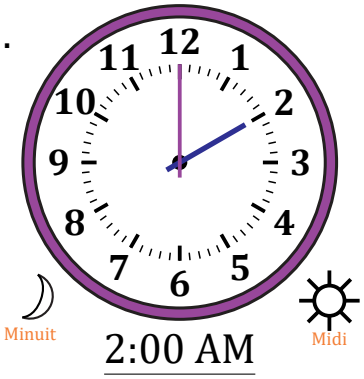

2:00 AM

2.
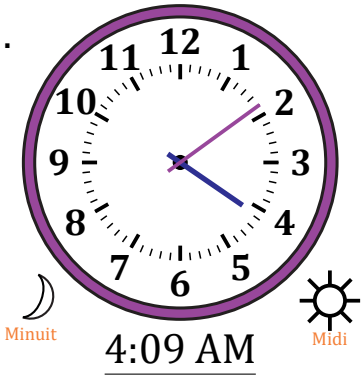

4:09 AM

3.
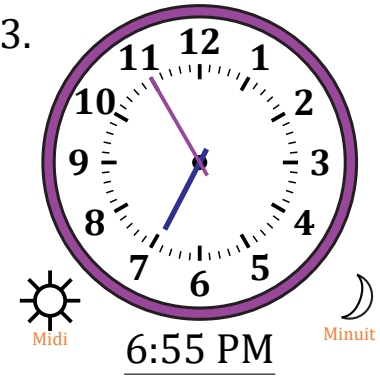

6:55 PM

4.
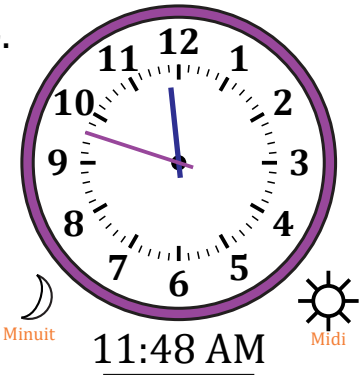

11:48 AM

5.
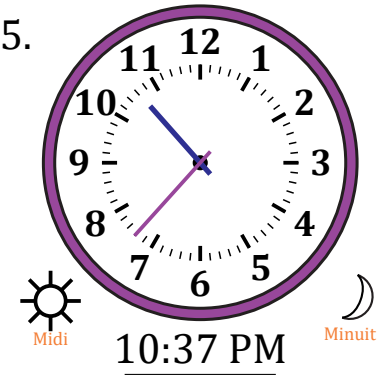

10:37 PM

6.
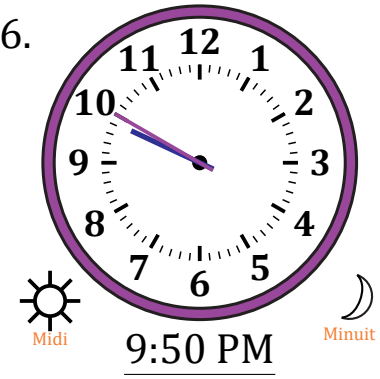

9:50 PM

7.
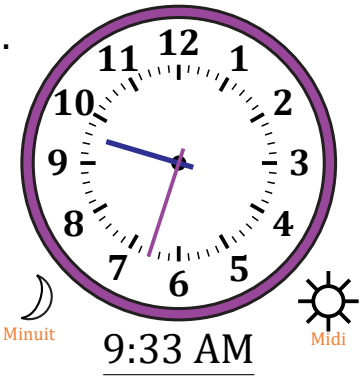

9:33 AM

8.
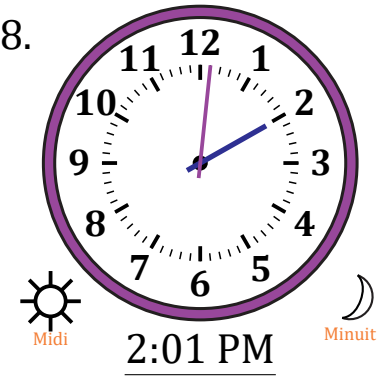

2:01 PM

9.
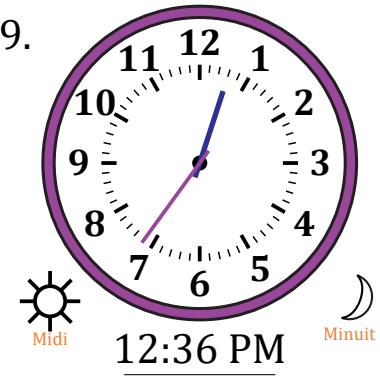

12:36 PM

10.
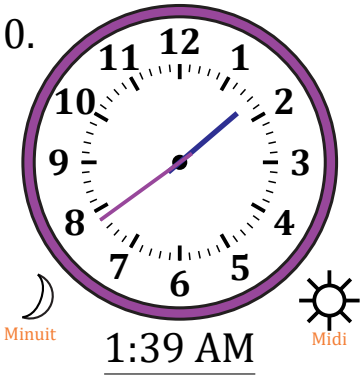

1:39 AM

11.
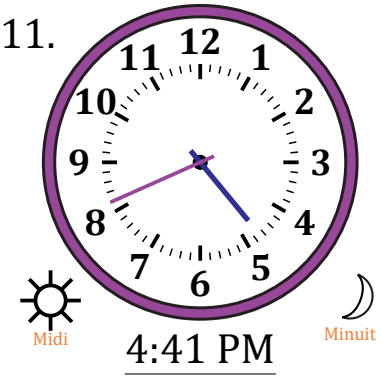

4:41 PM

12.
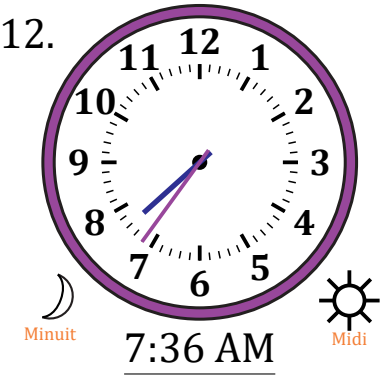

7:36 AM