Place d'Aiguiles sur Une Horloge Analogique (E)

Nom: _____ Date: _____

Placer les aiguilles de l'horloge pour qu'elles montrent le temps indiqué.

1. 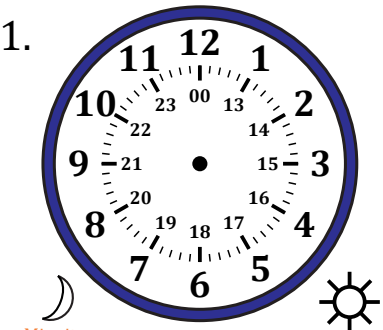

09h01m

2. 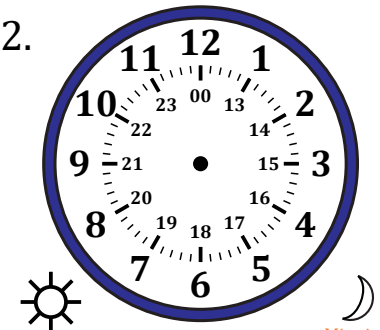

17h49m

3. 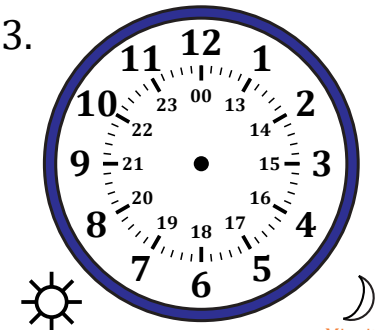

18h14m

4. 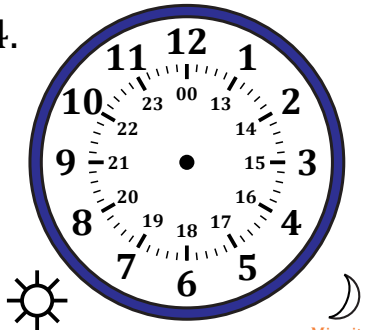

20h31m

5. 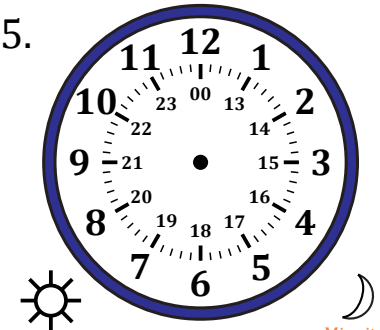

14h04m

6. 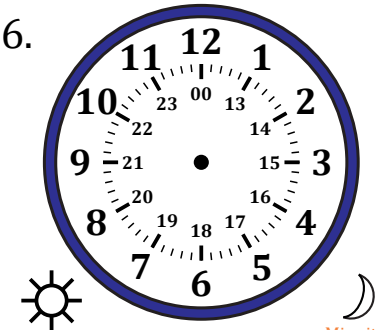

12h09m

7. 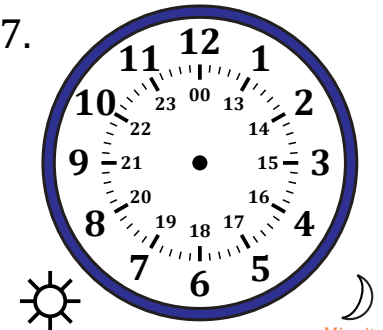

22h43m

8. 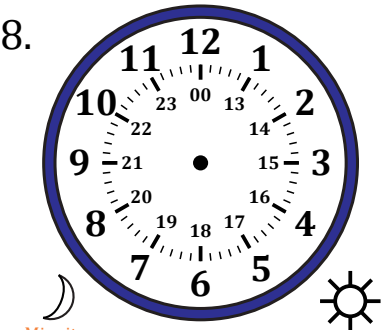

07h00m

9. 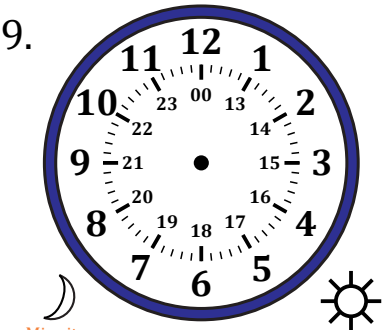

00h33m

10. 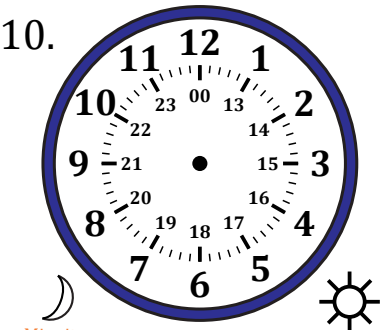

02h27m

11. 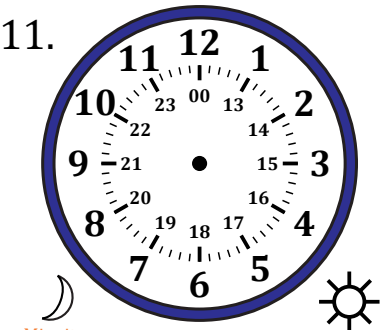

04h34m

12. 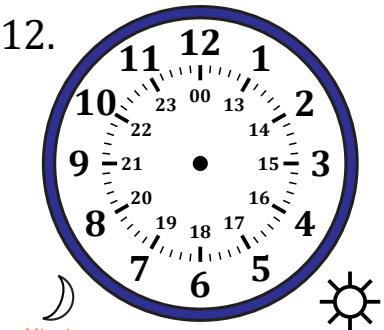

10h49m

Place d'Aiguiles sur Une Horloge Analogique (E) Solutions

Nom: _____ Date: _____

Placer les aiguilles de l'horloge pour qu'elles montrent le temps indiqué.

1. 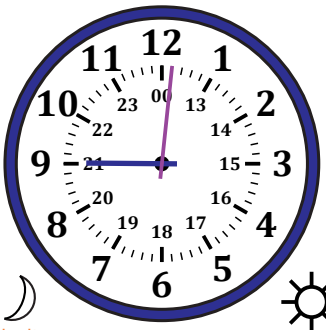

09h01m

2. 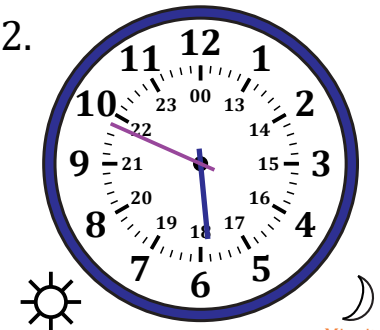

17h49m

3. 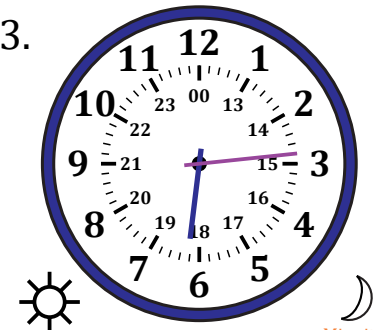

18h14m

4. 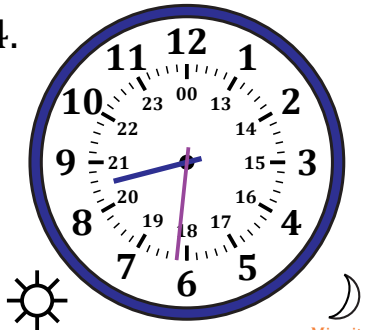

20h31m

5. 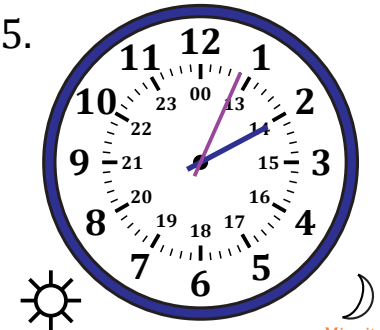

14h04m

6. 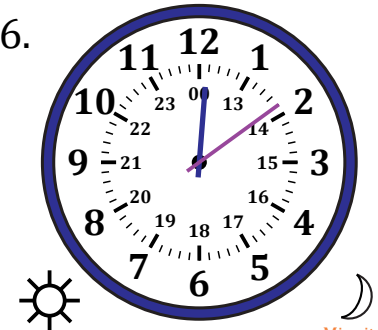

12h09m

7. 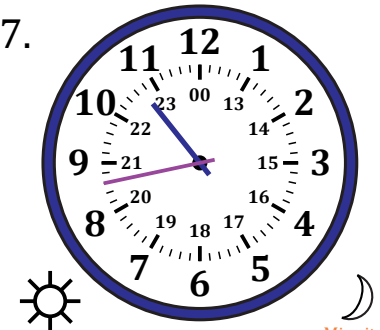

22h43m

8. 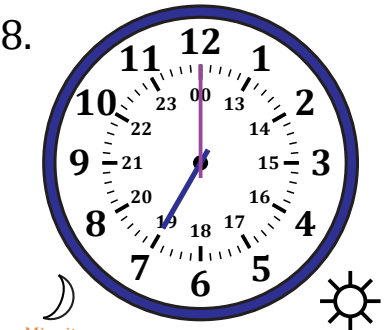

07h00m

9. 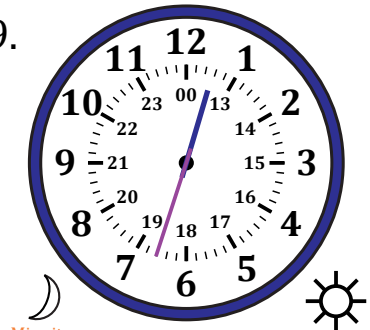

00h33m

10. 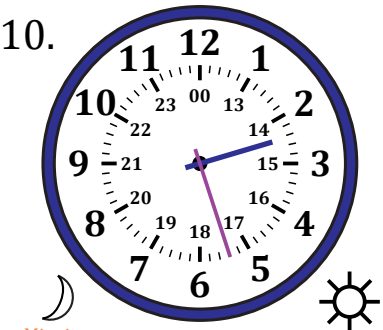

02h27m

11. 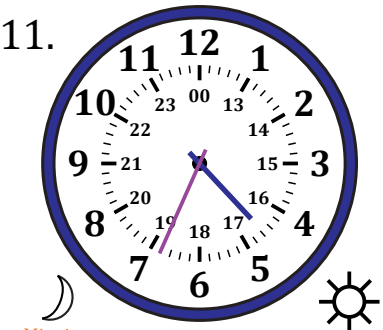

04h34m

12. 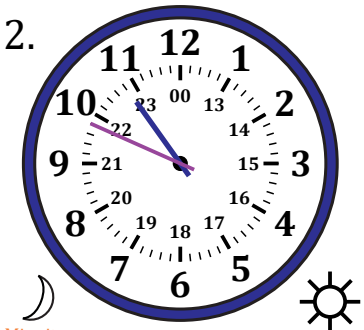

10h49m