Lecture d'une Horloge Analogique (C)

Nom: _____ Date: _____

Lisez chaque heure et écrivez-la dans l'espace sous l'horloge.

1. 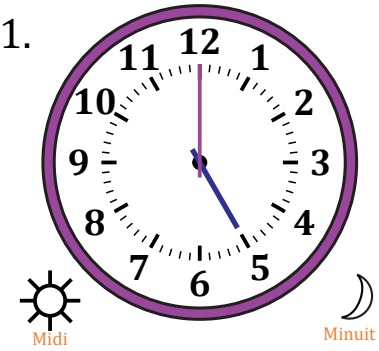

_____

2. 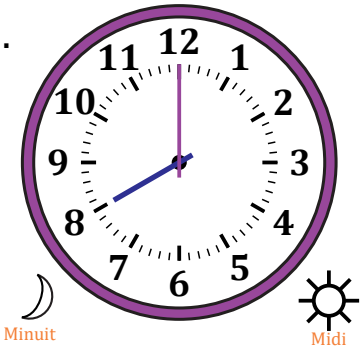

_____

3. 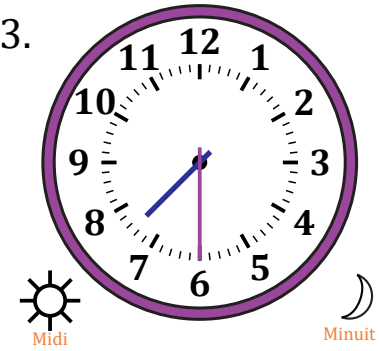

_____

4. 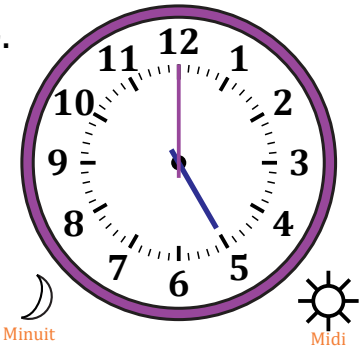

_____

5. 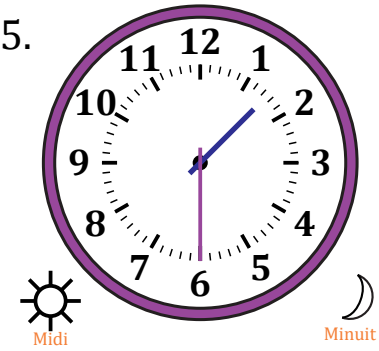

_____

6. 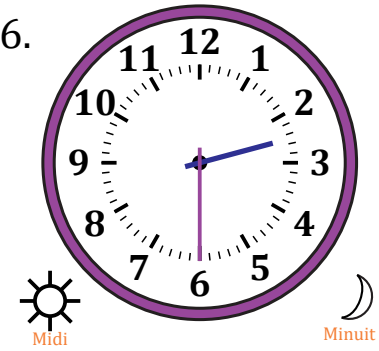

_____

7. 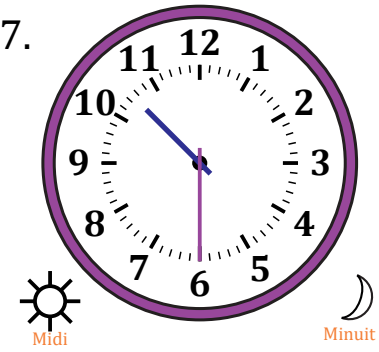

_____

8. 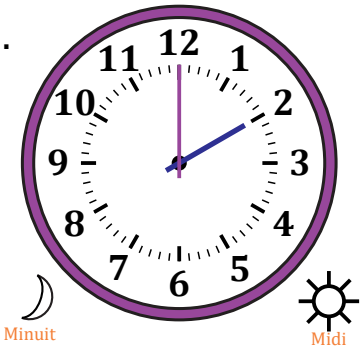

_____

9. 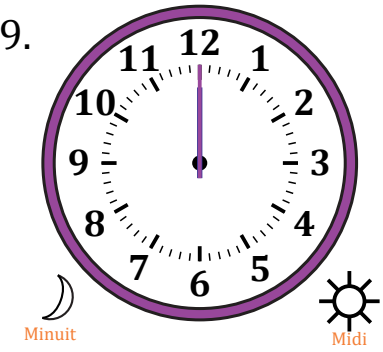

_____

10. 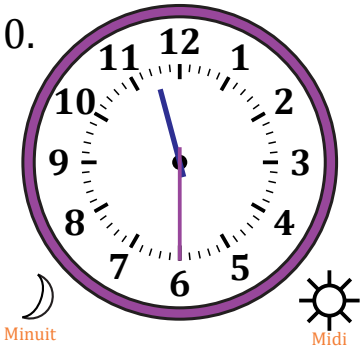

_____

11. 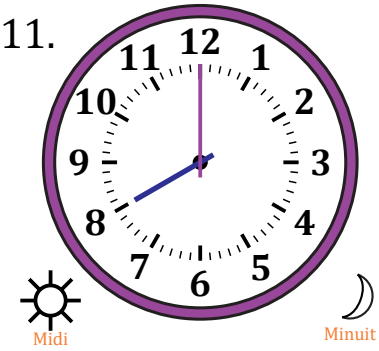

_____

12. 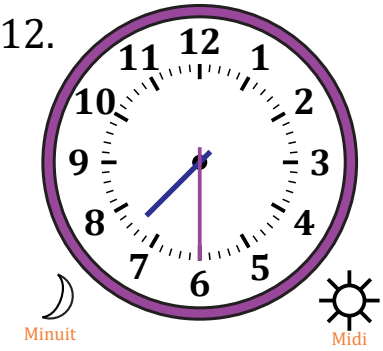

_____

Lecture d'une Horloge Analogique (C) Solutions

Nom: _____ Date: _____

Lisez chaque heure et écrivez-la dans l'espace sous l'horloge.

1. 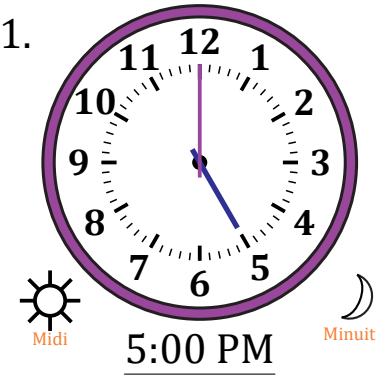

5:00 PM

2. 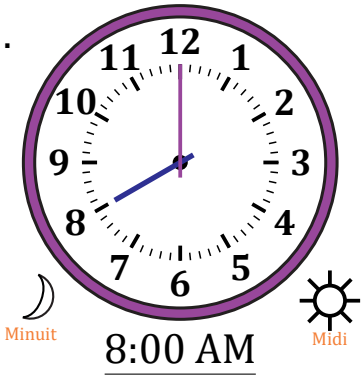

8:00 AM

3. 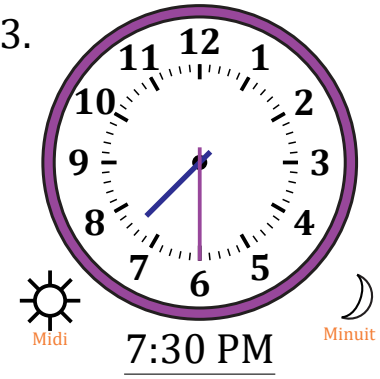

7:30 PM

4. 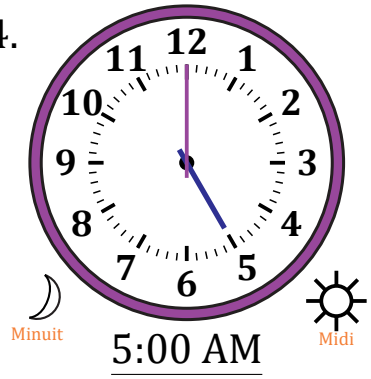

5:00 AM

5. 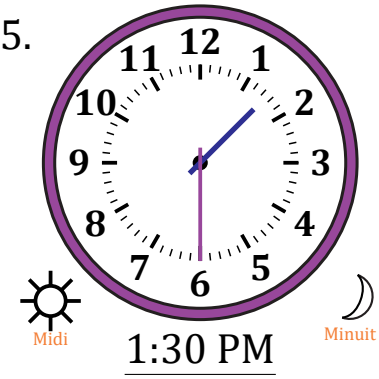

1:30 PM

6. 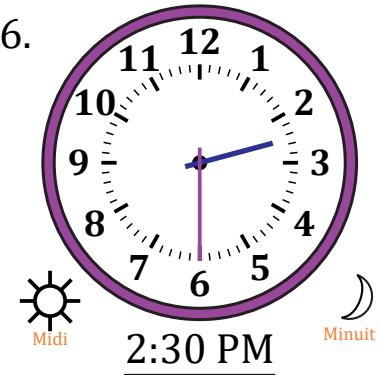

2:30 PM

7. 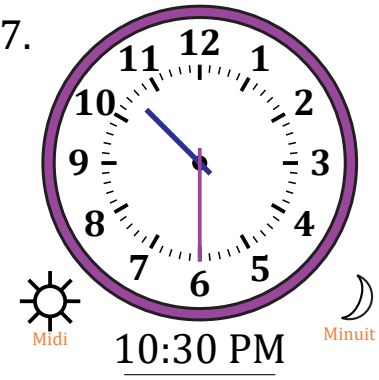

10:30 PM

8. 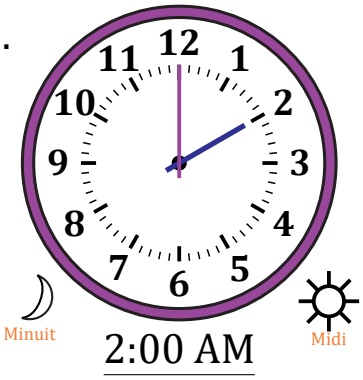

2:00 AM

9. 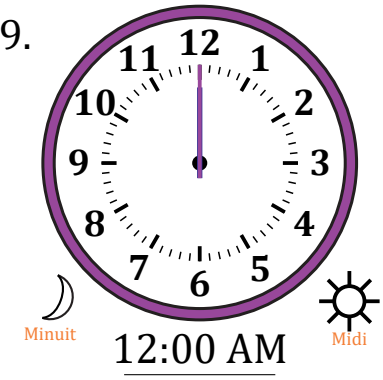

12:00 AM

10. 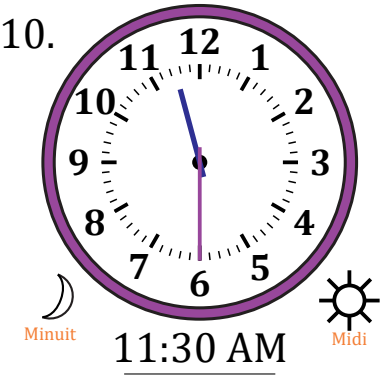

11:30 AM

11. 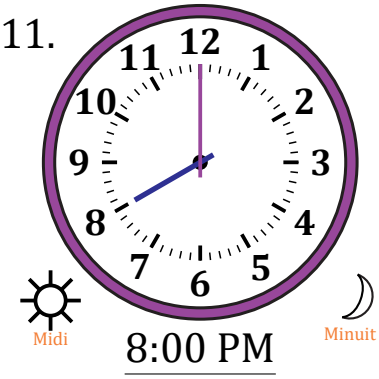

8:00 PM

12. 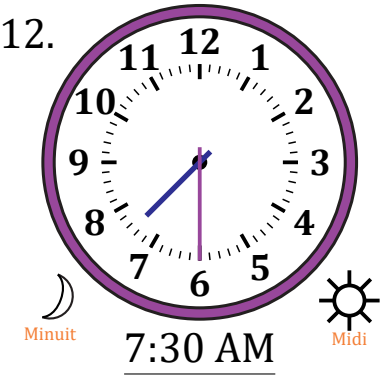

7:30 AM