Lecture d'une Horloge Analogique (A)

Nom: _____ Date: _____

Lisez chaque heure et écrivez-la dans l'espace sous l'horloge.

1.
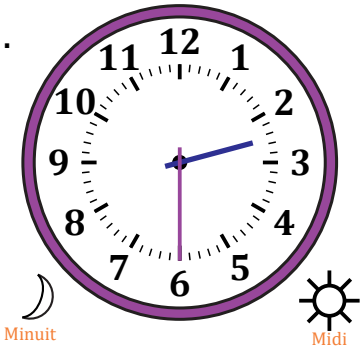

_____

2.
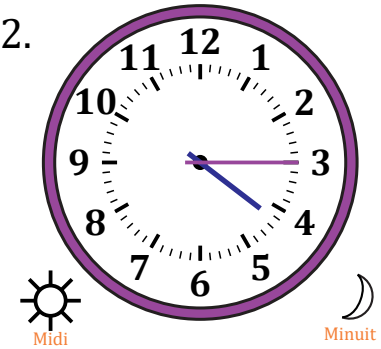

_____

3.
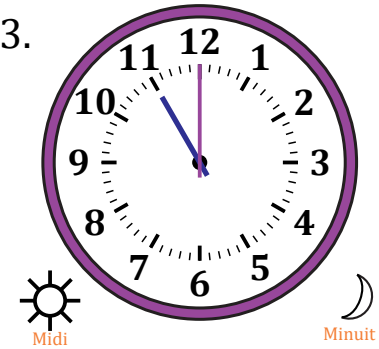

_____

4.
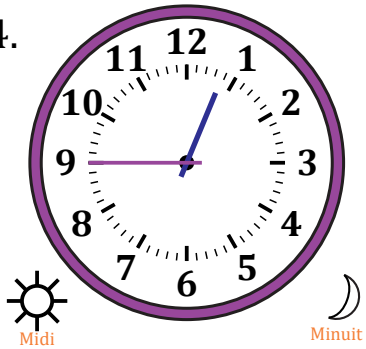

_____

5.
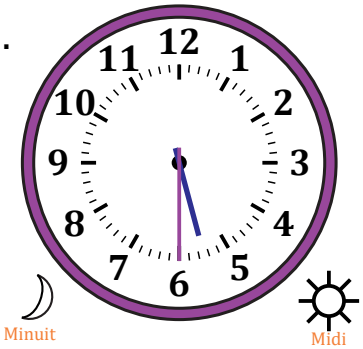

_____

6.
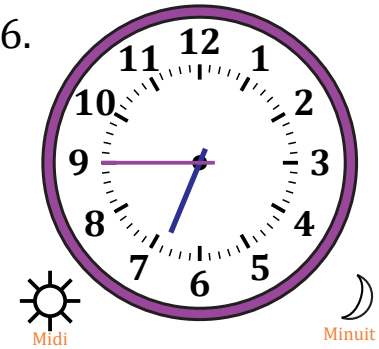

_____

7.
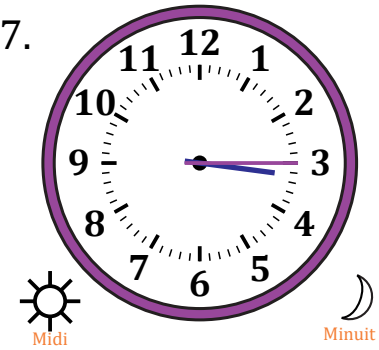

_____

8.
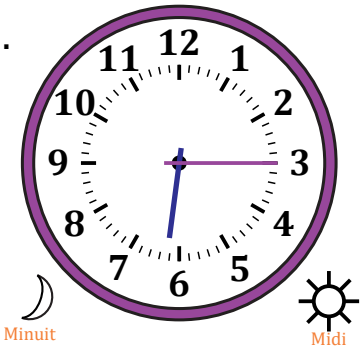

_____

9.
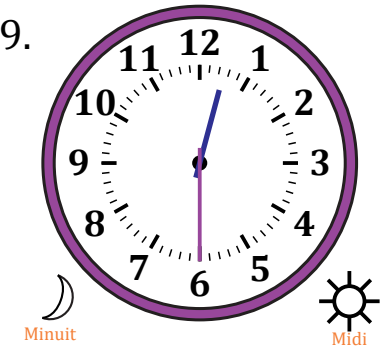

_____

10.
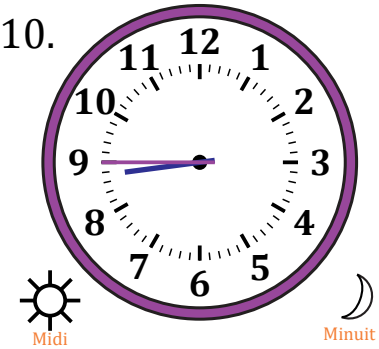

_____

11.
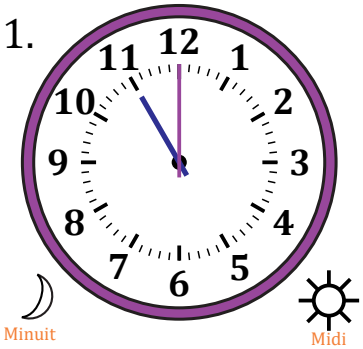

_____

12.
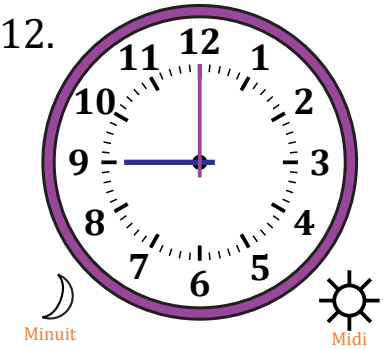

_____

Lecture d'une Horloge Analogique (A) Solutions

Nom: _____ Date: _____

Lisez chaque heure et écrivez-la dans l'espace sous l'horloge.

1.
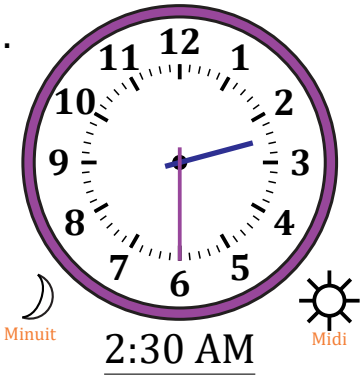

2:30 AM

2.
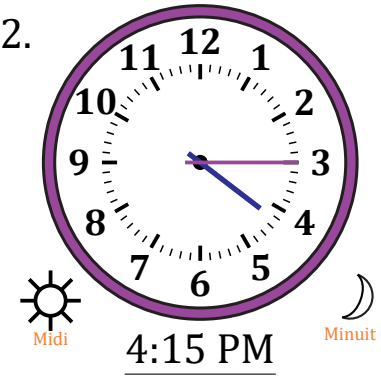

4:15 PM

3.
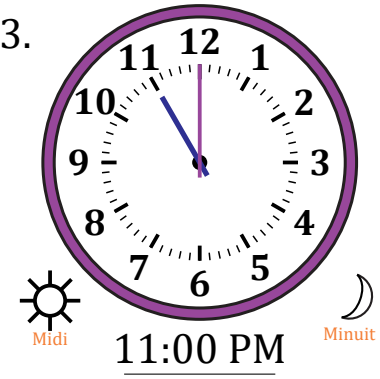

11:00 PM

4.
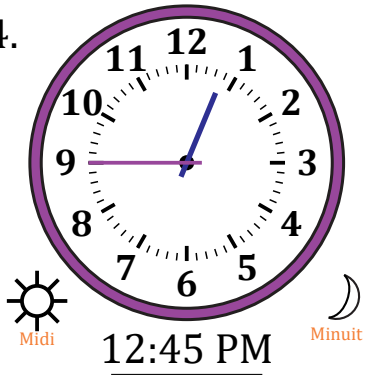

12:45 PM

5.
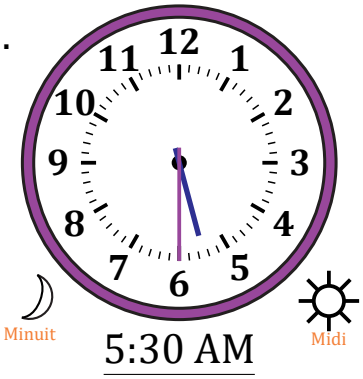

5:30 AM

6.
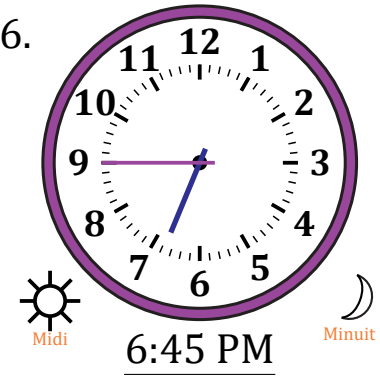

6:45 PM

7.
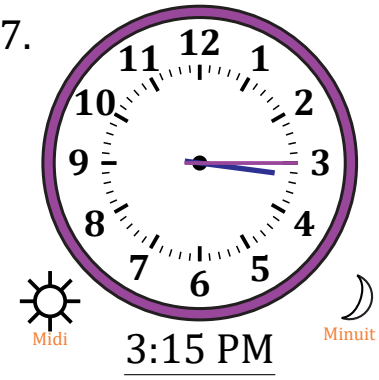

3:15 PM

8.
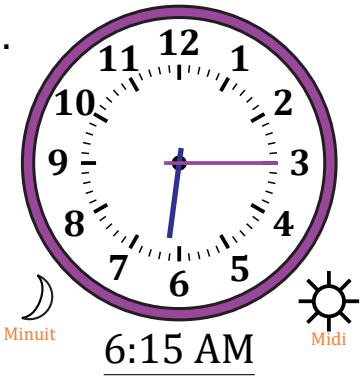

6:15 AM

9.
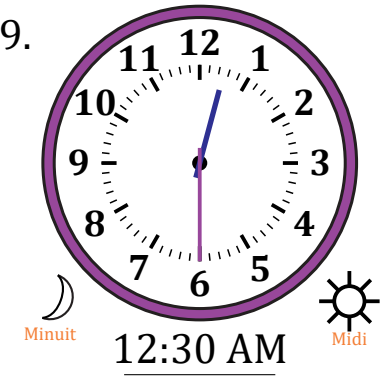

12:30 AM

10.
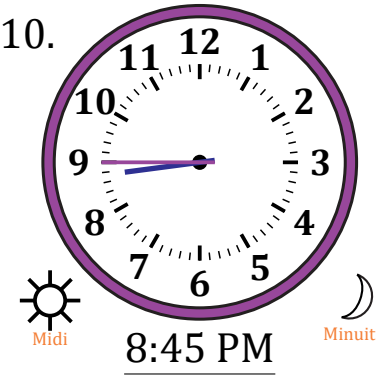

8:45 PM

11.
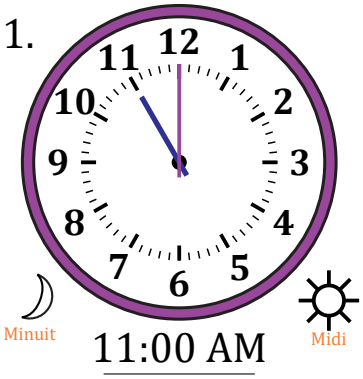

11:00 AM

12.
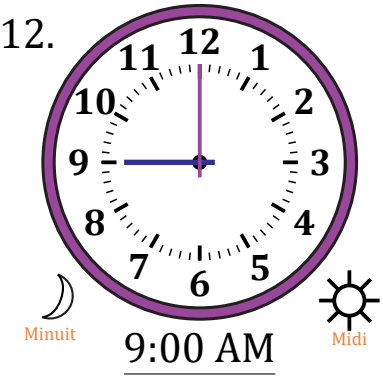

9:00 AM