# Lecture d'une Horloge Analogique (D)

Nom: _____ Date: _____

Lisez chaque heure et écrivez-la dans l'espace sous l'horloge.

1.
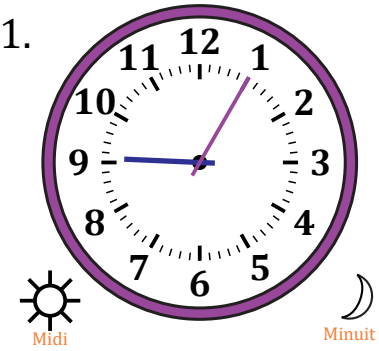


_____

2.
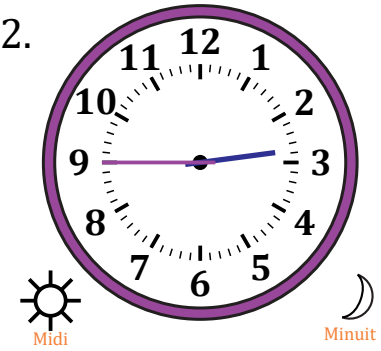


_____

3.
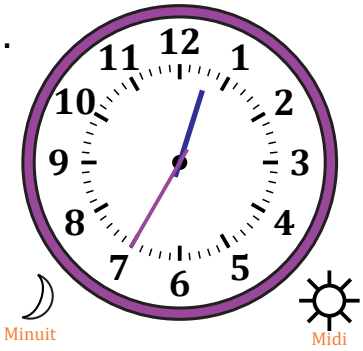


_____

4.
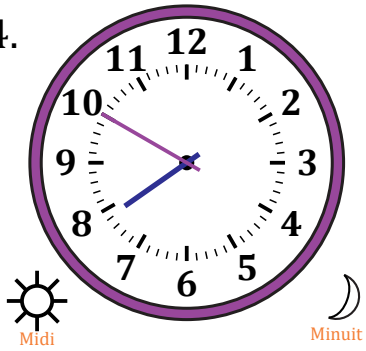


_____

5.
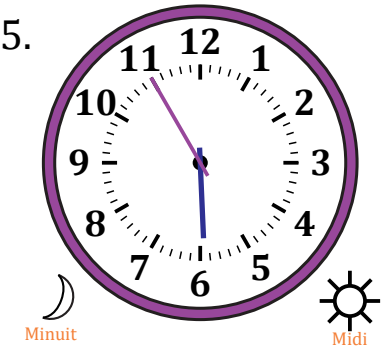


_____

6.
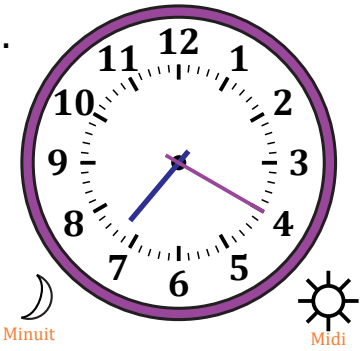


_____

7.
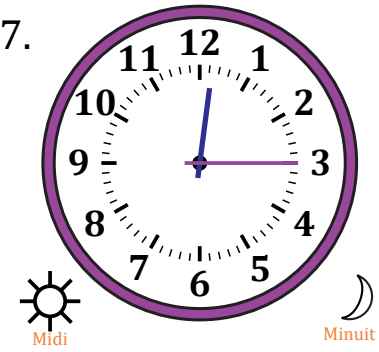


_____

8.
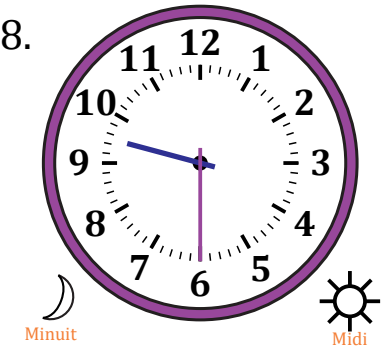


_____

9.
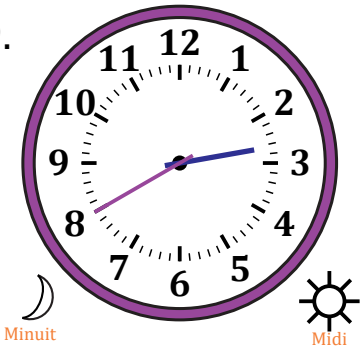


_____

10.
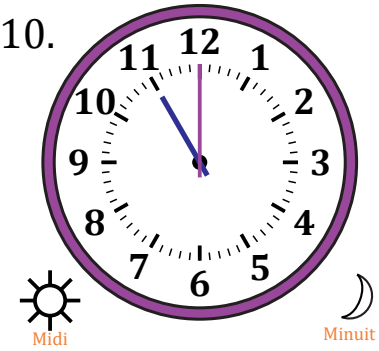


_____

11.
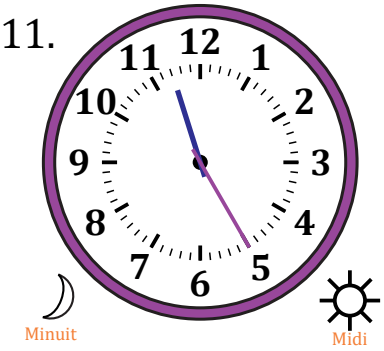


_____

12.
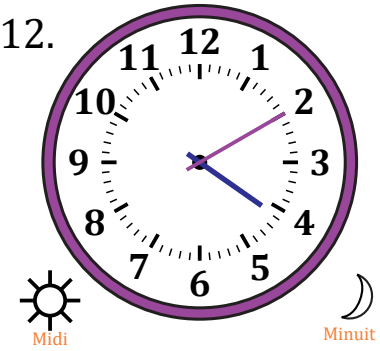


_____