Lecture d'une Horloge Analogique (B)

Nom: _____ Date: _____

Lisez chaque heure et écrivez-la dans l'espace sous l'horloge.

1.
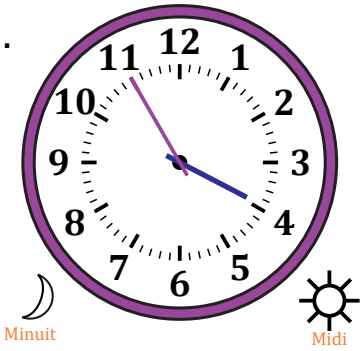

_____

2.
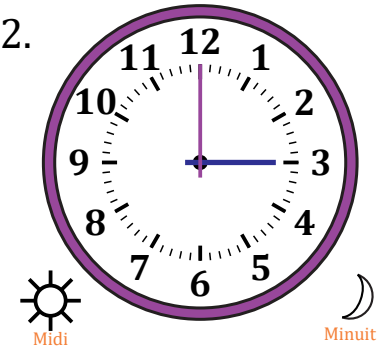

_____

3.
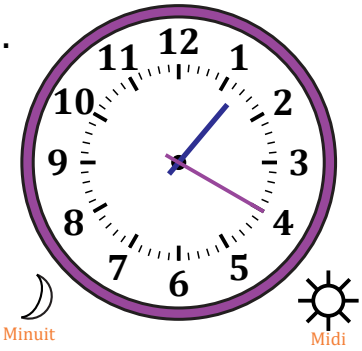

_____

4.
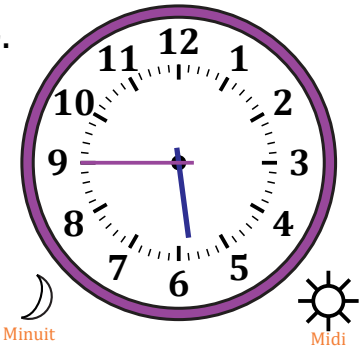

_____

5.
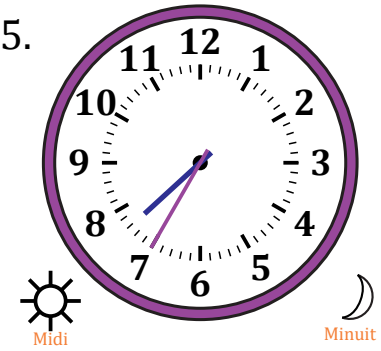

_____

6.
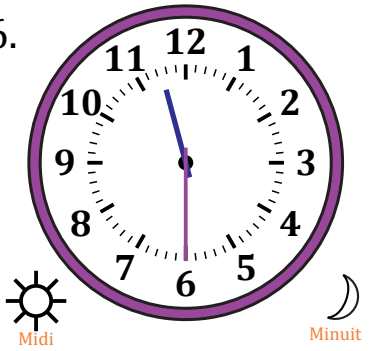

_____

7.
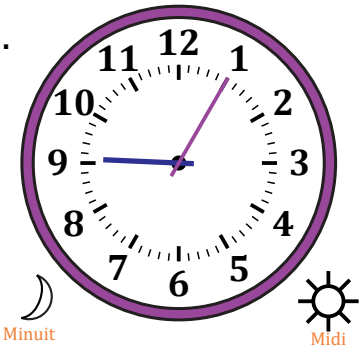

_____

8.
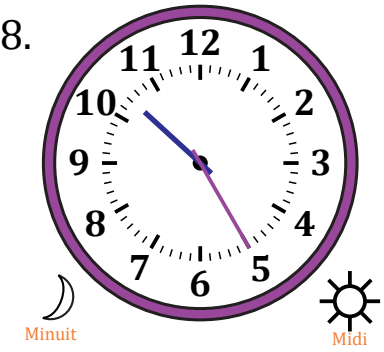

_____

9.
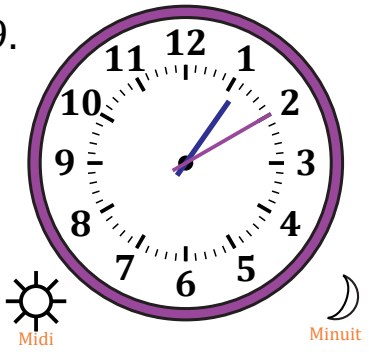

_____

10.
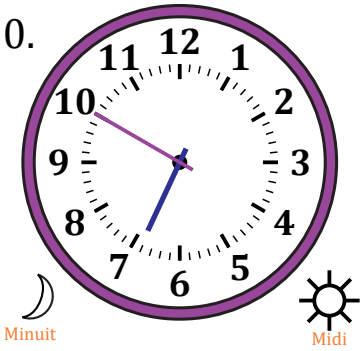

_____

11.
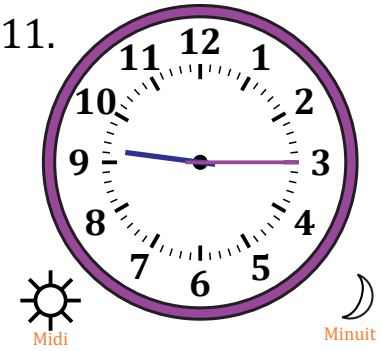

_____

12.
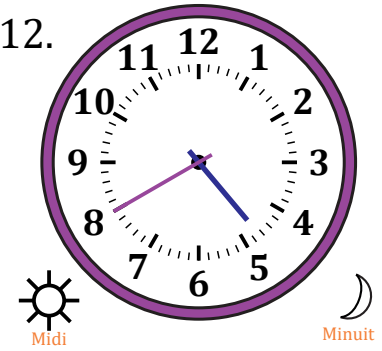

_____

Lecture d'une Horloge Analogique (B) Solutions

Nom: _____ Date: _____

Lisez chaque heure et écrivez-la dans l'espace sous l'horloge.

1. 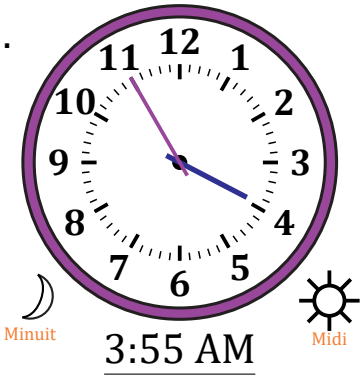

3:55 AM

2. 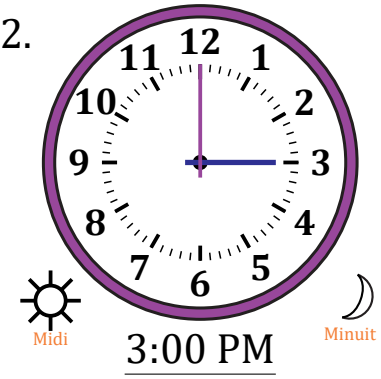

3:00 PM

3. 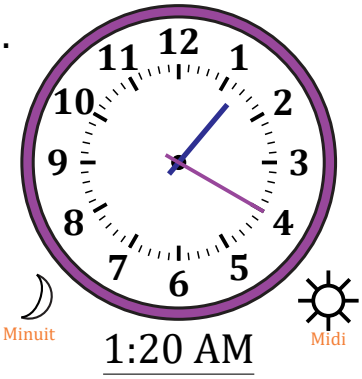

1:20 AM

4. 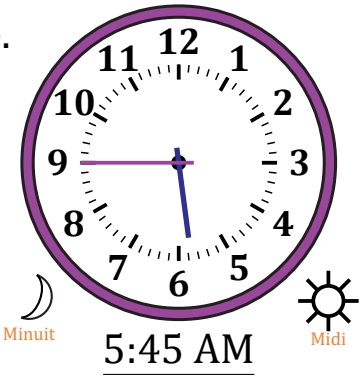

5:45 AM

5. 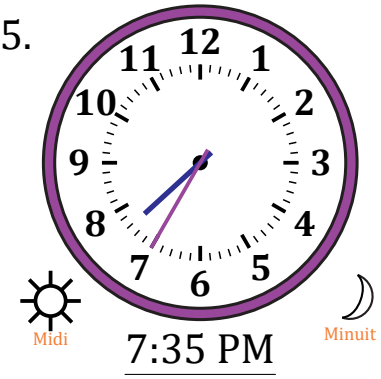

7:35 PM

6. 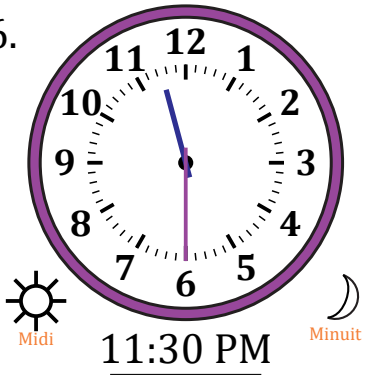

11:30 PM

7. 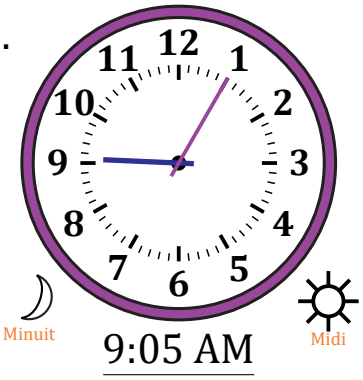

9:05 AM

8. 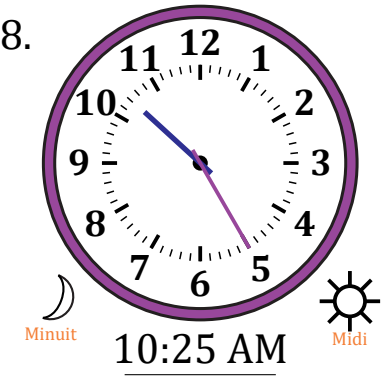

10:25 AM

9. 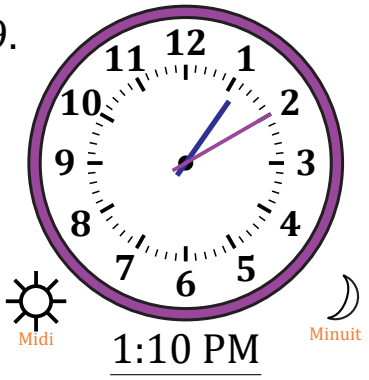

1:10 PM

10. 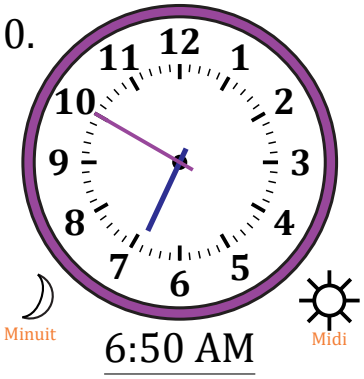

6:50 AM

11. 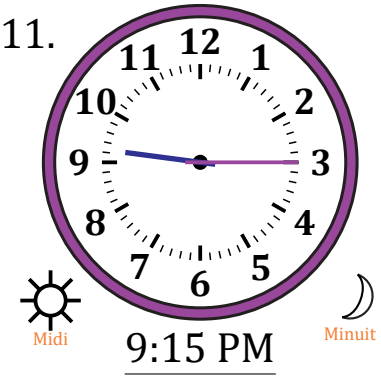

9:15 PM

12. 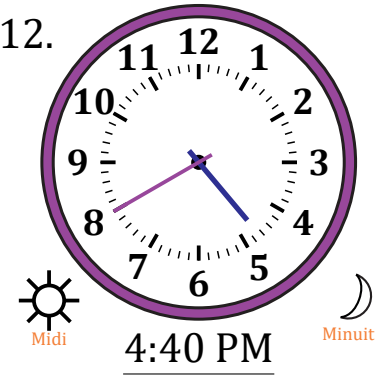

4:40 PM