Lecture d'une Horloge Analogique (J)

Lisez chaque heure et écrivez-la dans l'espace sous l'horloge.

1.
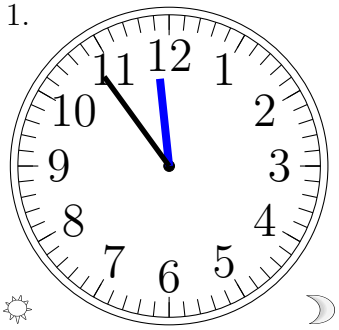

2.
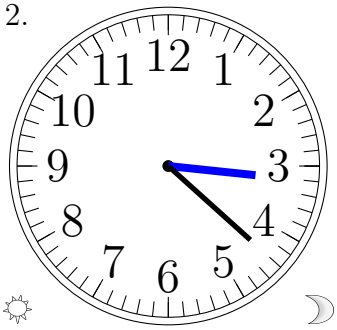

3.
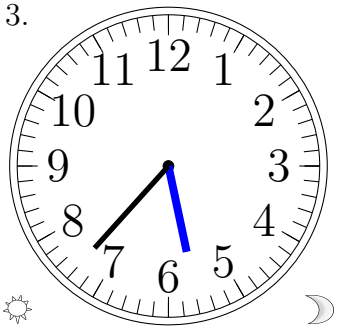

4.
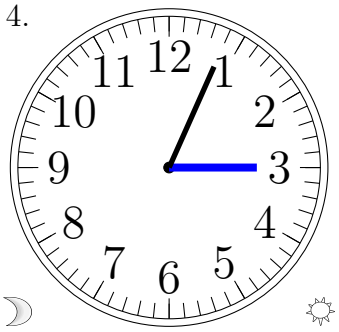

5.
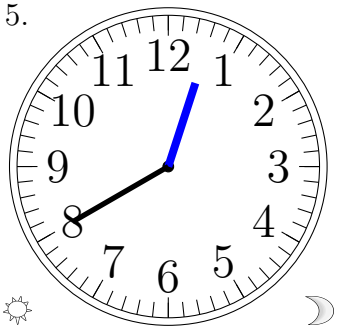

6.
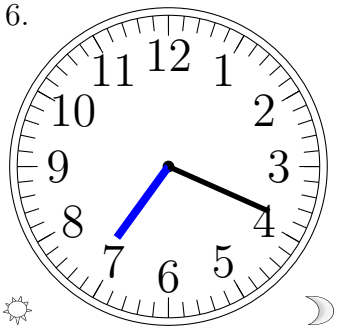

7.
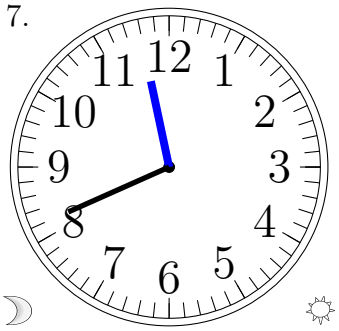

8.
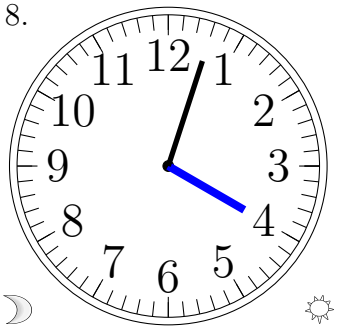

9.
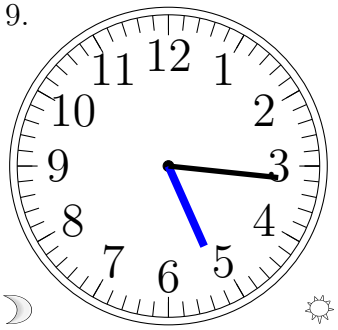

10.
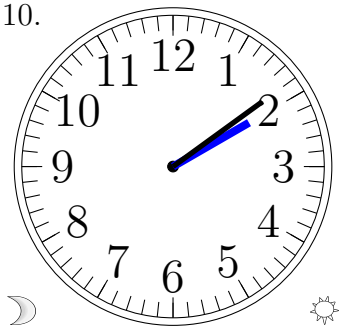

11.
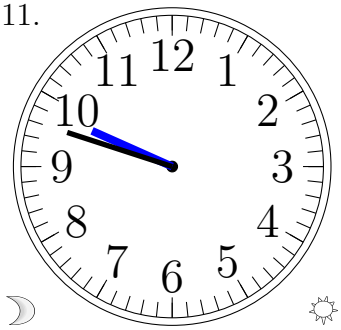

12.
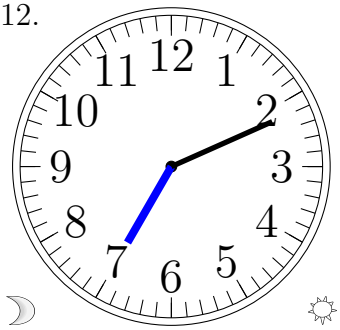

Lecture d'une Horloge Analogique (J) Solutions

Lisez chaque heure et écrivez-la dans l'espace sous l'horloge.

1.
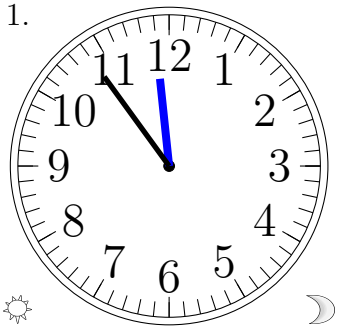

11:54 PM

2.
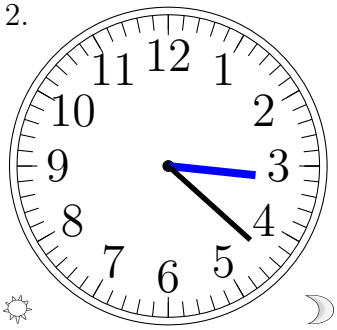

3:22 PM

3.
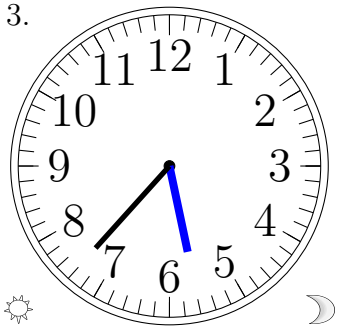

5:37 PM

4.
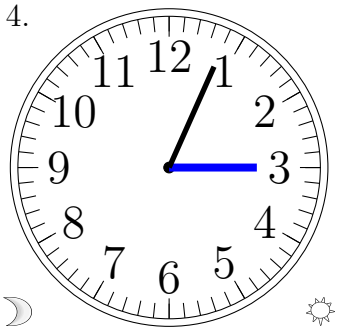

3:04 AM

5.
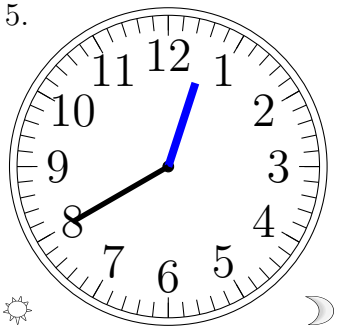

12:40 PM

6.
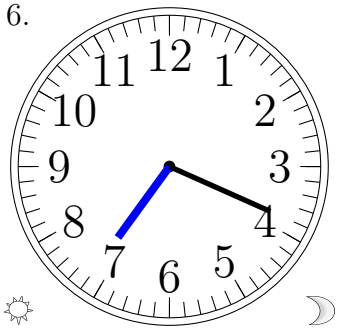

7:19 PM

7.
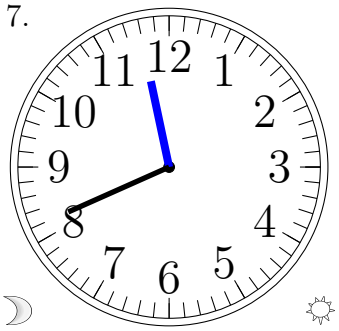

11:41 AM

8.
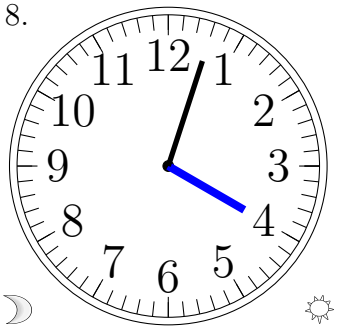

4:03 AM

9.
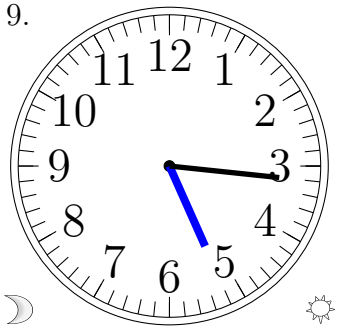

5:16 AM

10.
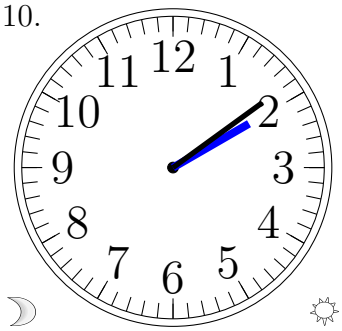

2:09 AM

11.
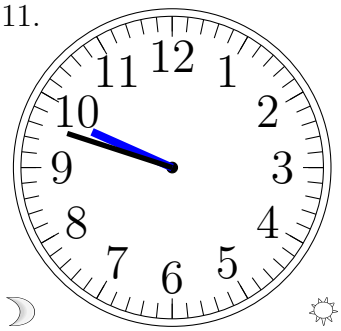

9:48 AM

12.
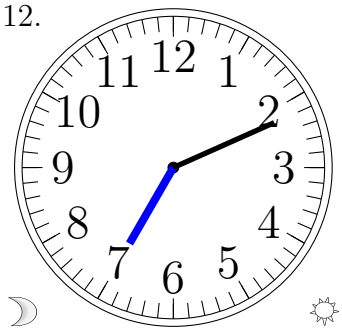

7:11 AM