Lecture d'une Horloge Analogique (G)

Nom: _____ Date: _____

Lisez chaque heure et écrivez-la dans l'espace sous l'horloge.

1.
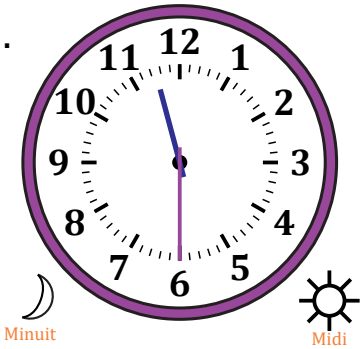

_____

2.
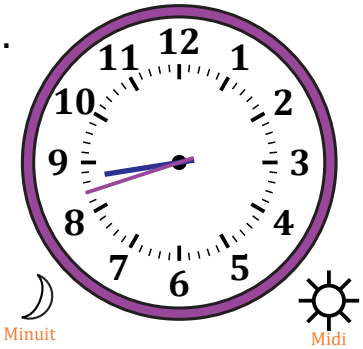

_____

3.
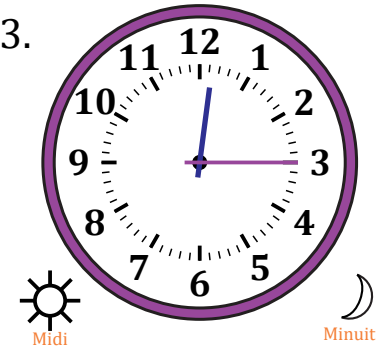

_____

4.
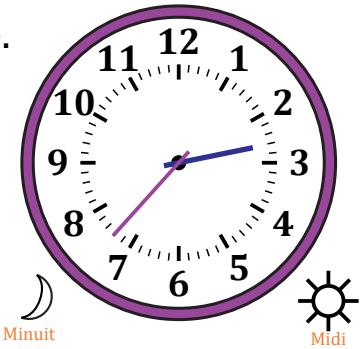

_____

5.
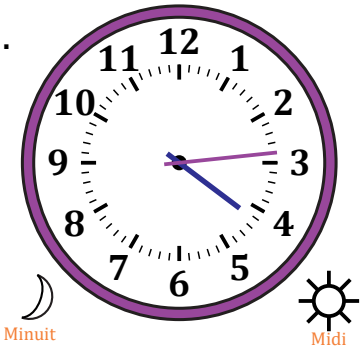

_____

6.
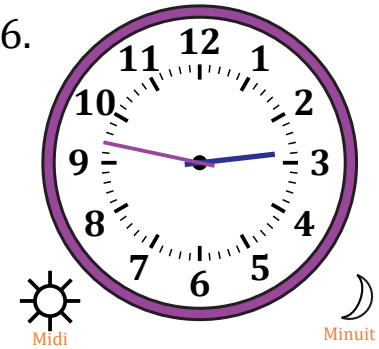

_____

7.
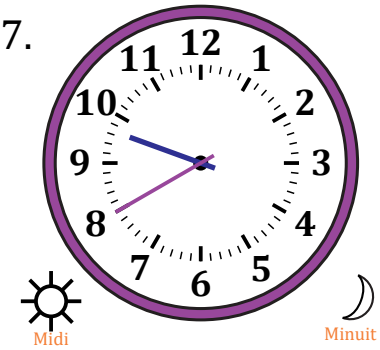

_____

8.
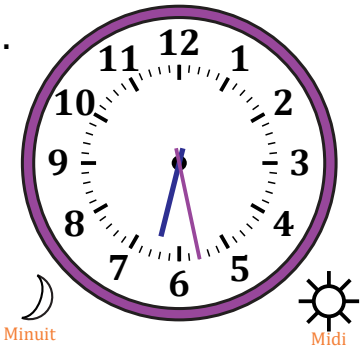

_____

9.
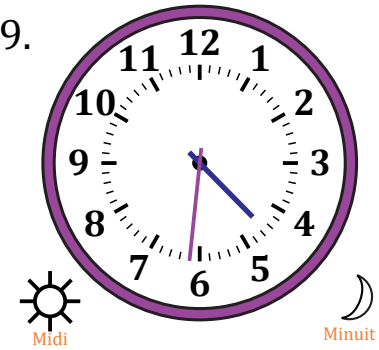

_____

10.
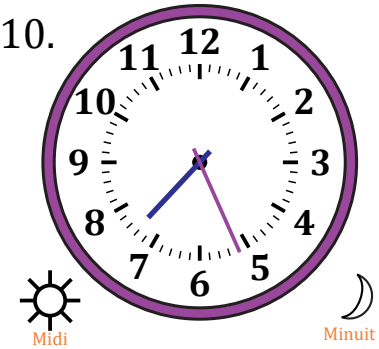

_____

11.
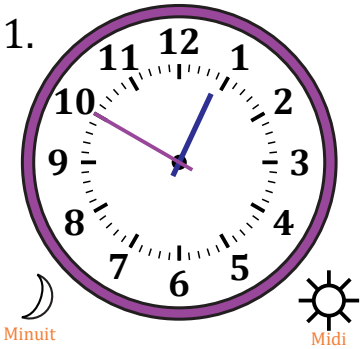

_____

12.
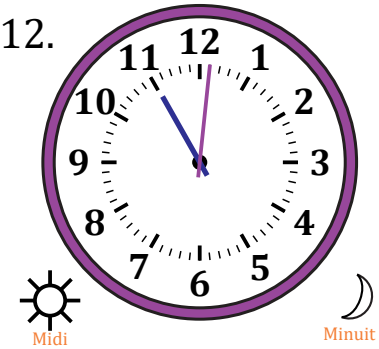

_____

Lecture d'une Horloge Analogique (G) Solutions

Nom: _____ Date: _____

Lisez chaque heure et écrivez-la dans l'espace sous l'horloge.

1. 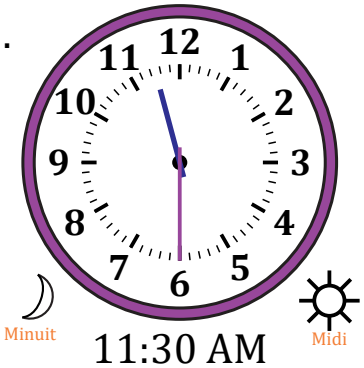

11:30 AM

2. 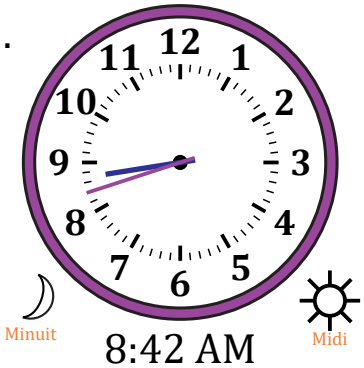

8:42 AM

3. 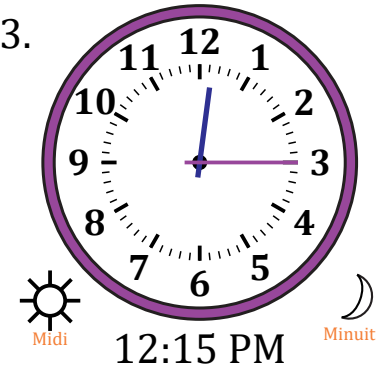

12:15 PM

4. 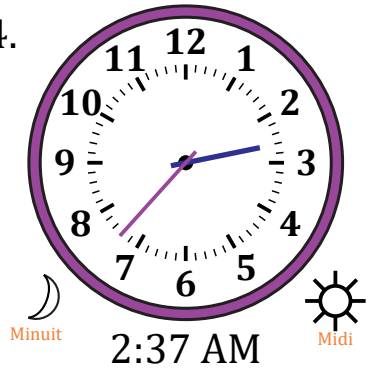

2:37 AM

5. 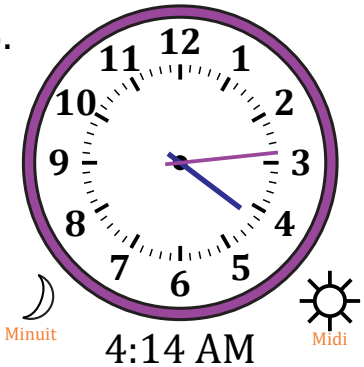

4:14 AM

6. 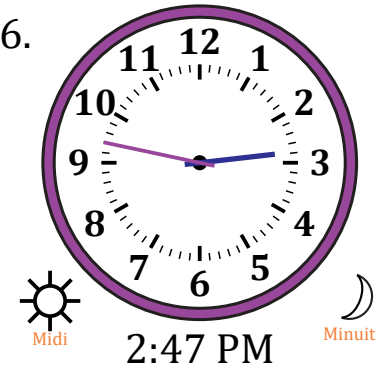

2:47 PM

7. 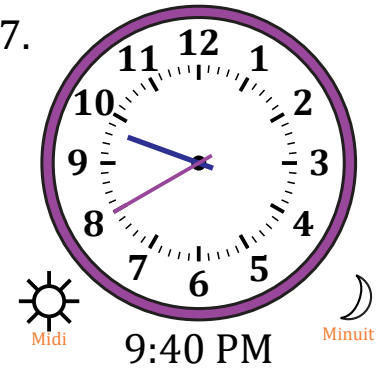

9:40 PM

8. 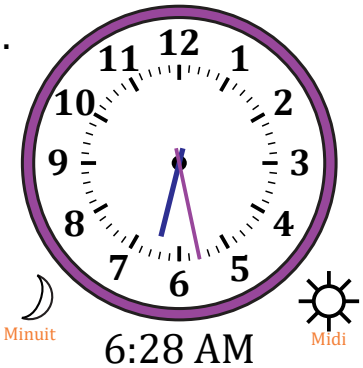

6:28 AM

9. 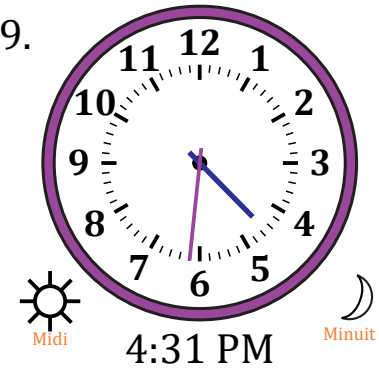

4:31 PM

10. 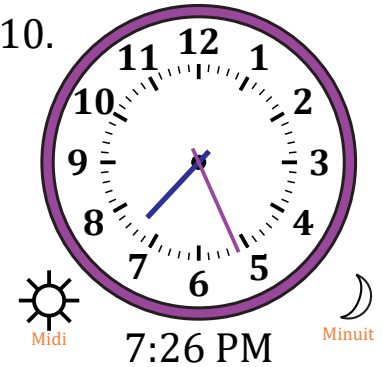

7:26 PM

11. 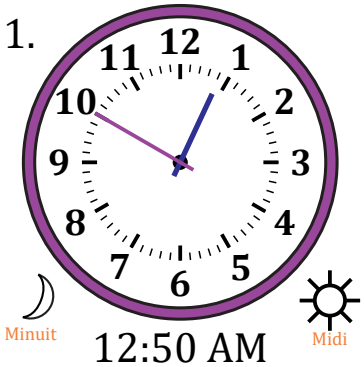

12:50 AM

12. 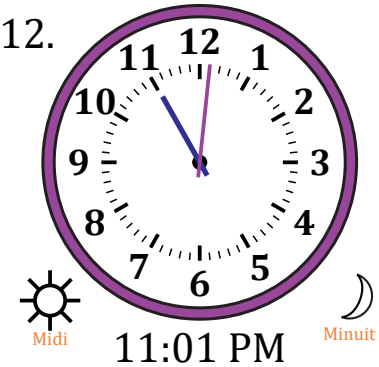

11:01 PM