Lecture d'une Horloge Analogique (H)

Lisez chaque heure et écrivez-la dans l'espace sous l'horloge.

1.
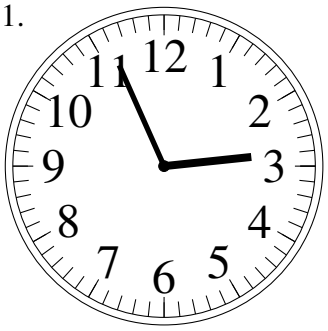

2.
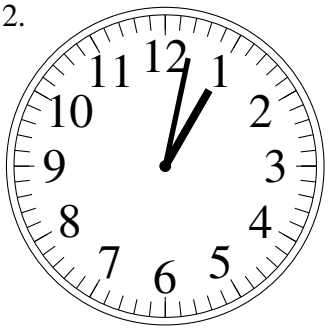

3.
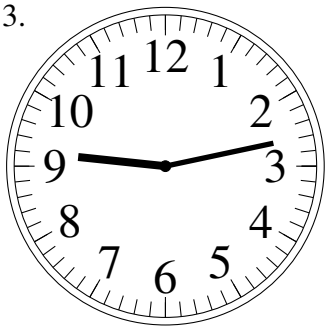

4.
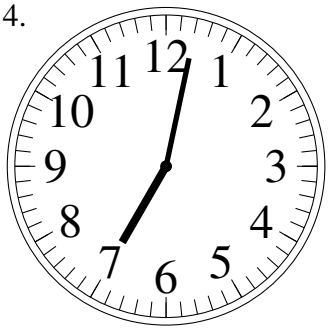

5.
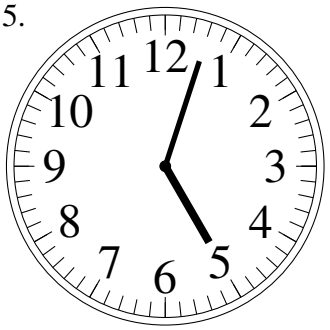

6.
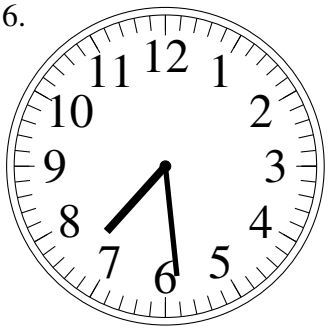

7.
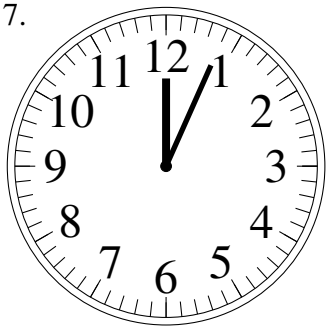

8.
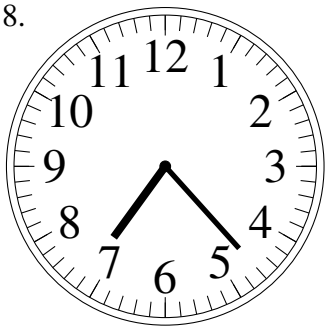

9.
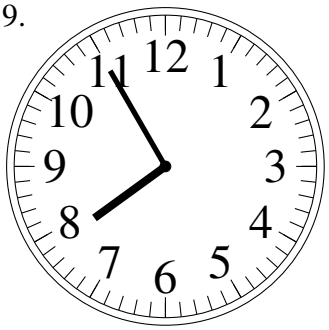

10.
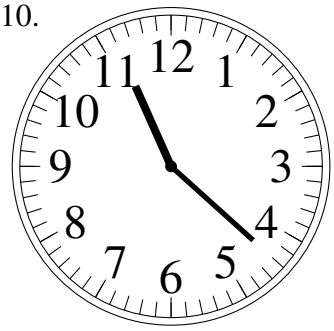

11.
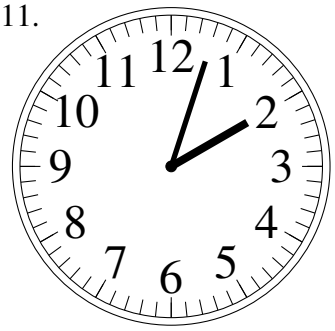

12.
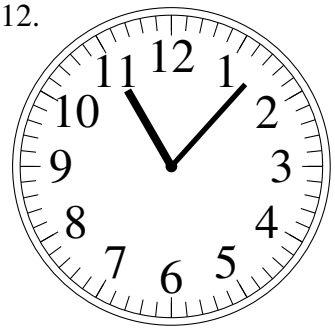

Lecture d'une Horloge Analogique (H) Solutions

Lisez chaque heure et écrivez-la dans l'espace sous l'horloge.

1.

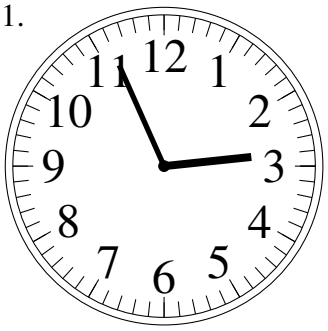

2:56

2.

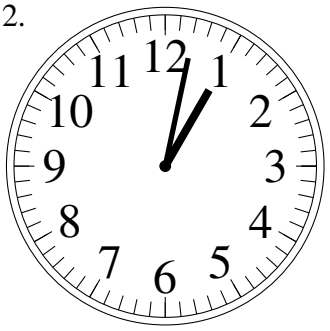

1:02

3.

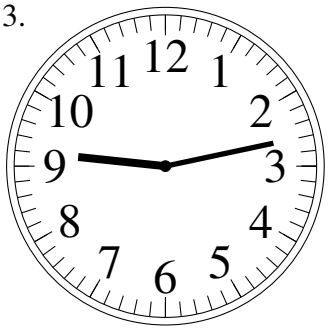

9:13

4.

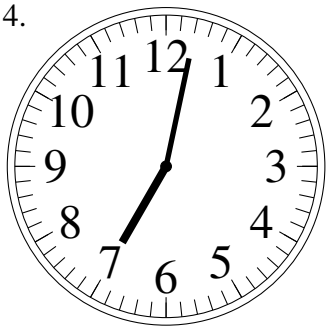

7:02

5.

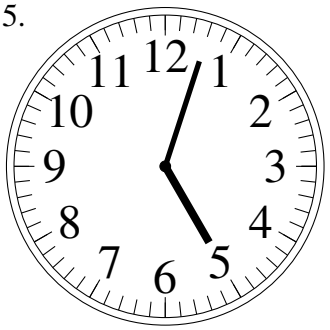

5:03

6.

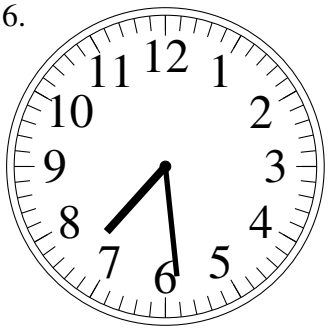

7:29

7.

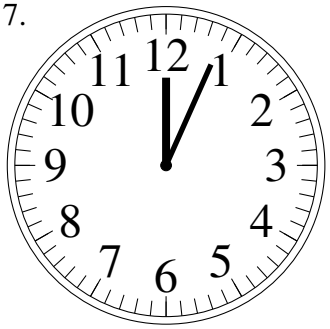

12:04

8.

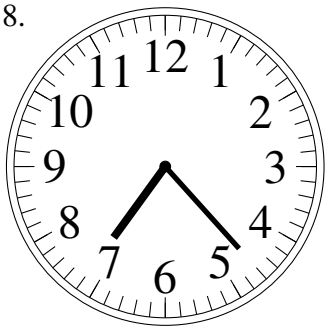

7:23

9.

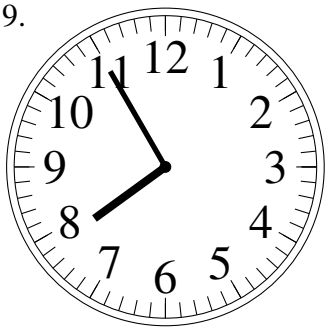

7:55

10.

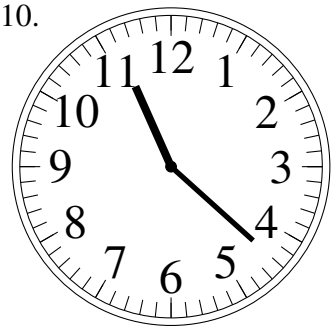

11:22

11.

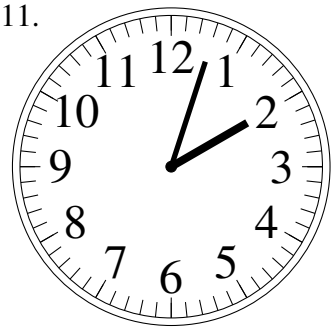

2:03

12.

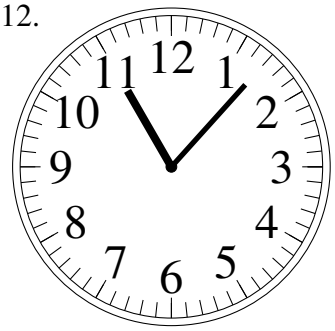

11:07