Lecture d'une Horloge Analogique (A)

Nom: _____ Date: _____

Lisez chaque heure et écrivez-la dans l'espace sous l'horloge.

1.

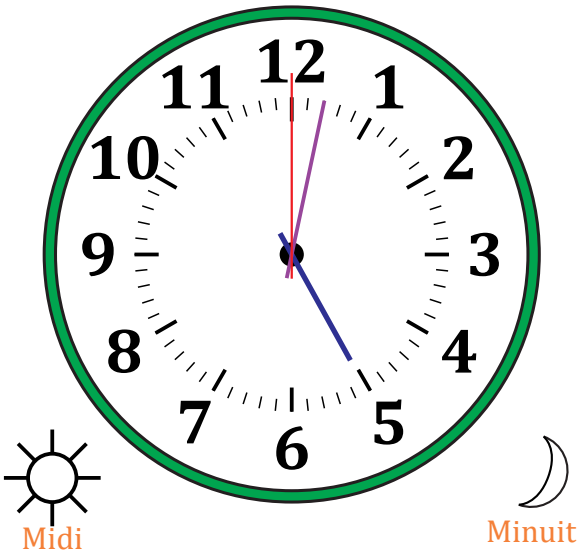

_____

2.

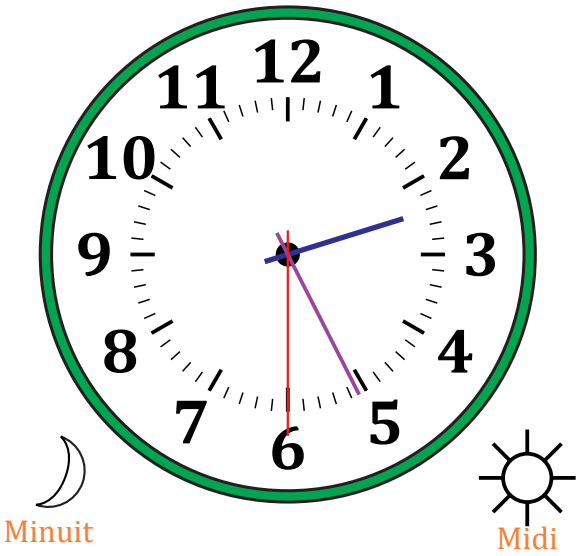

_____

3.

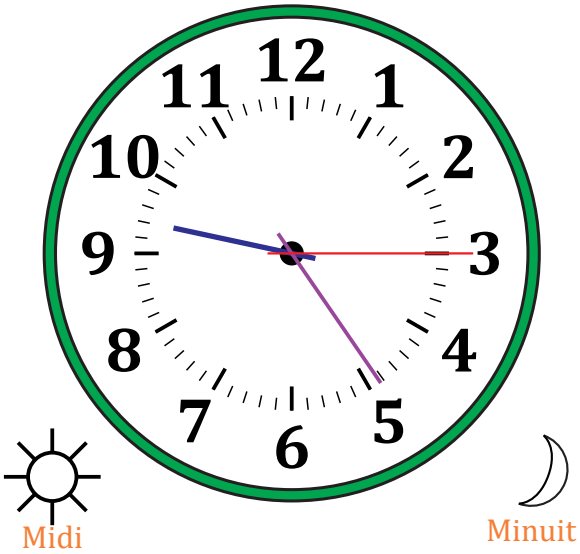

_____

4.

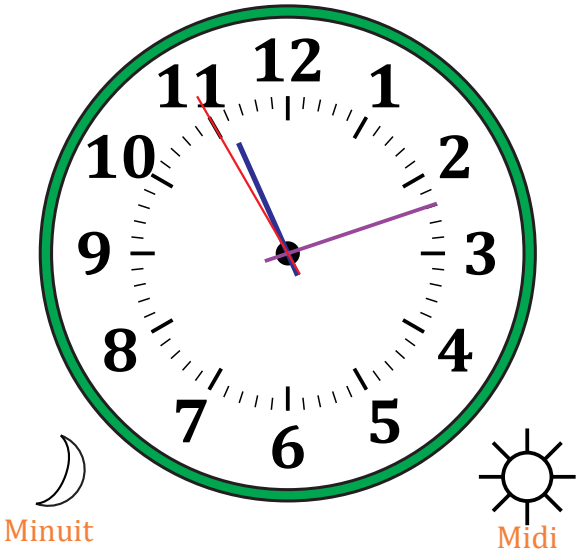

_____

Lecture d'une Horloge Analogique (A) Solutions

Nom: _____ Date: _____

Lisez chaque heure et écrivez-la dans l'espace sous l'horloge.

1.

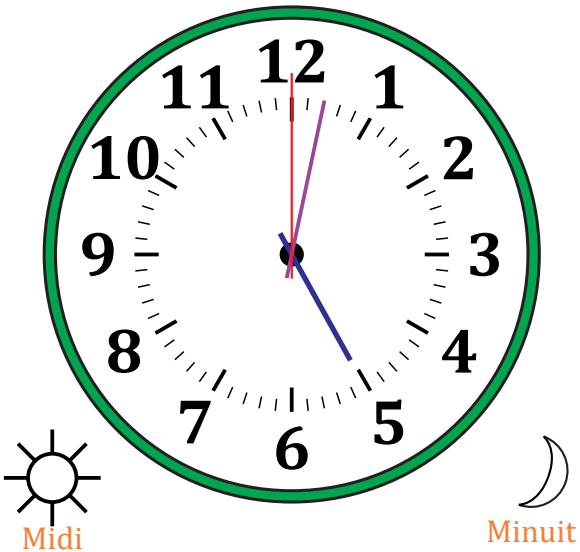

5:02:00 PM

2.

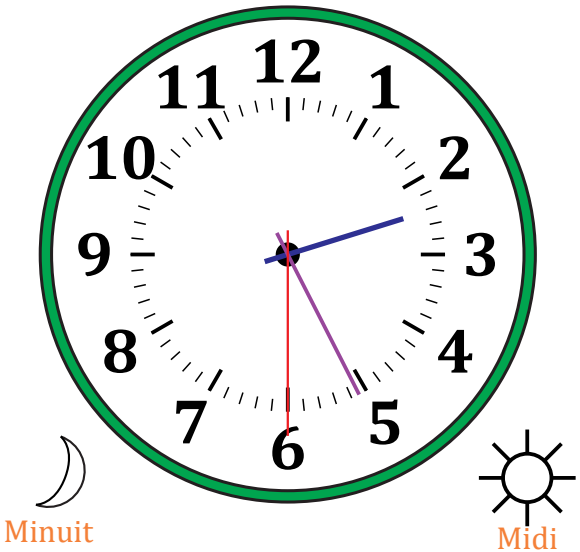

2:25:30 AM

3.

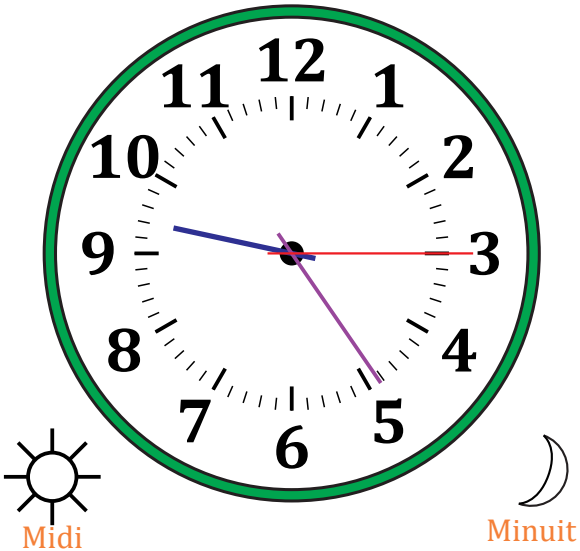

9:24:15 PM

4.

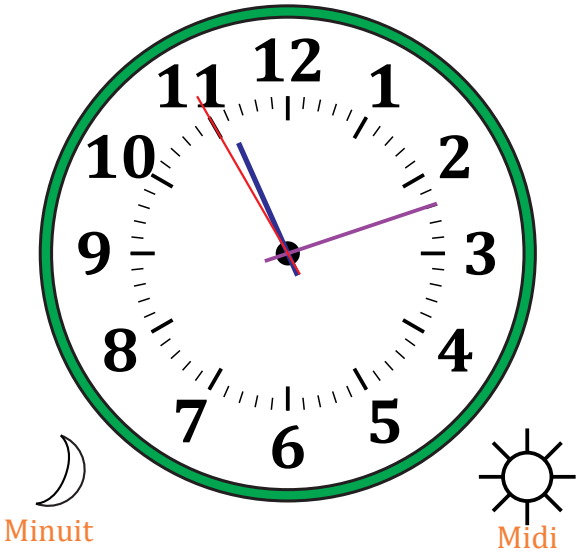

11:11:55 AM