


Lecture d'une Horloge Analogique (A)

Nom: _____

Date: _____

Lisez chaque heure et écrivez-la dans l'espace sous l'horloge.

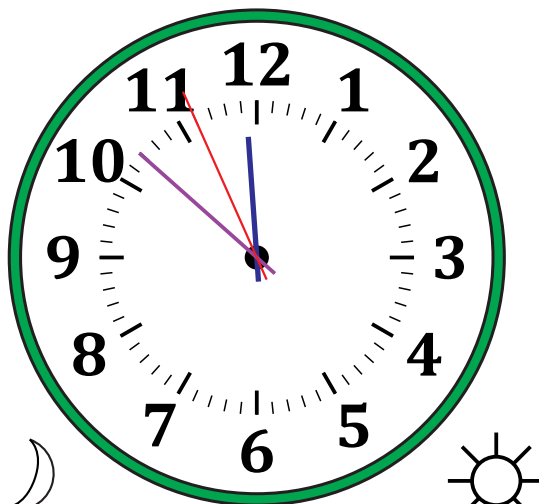
1.




Minuit


Midi


2.




Minuit


Midi


3.




Midi


Minuit

4.




Midi


Minuit

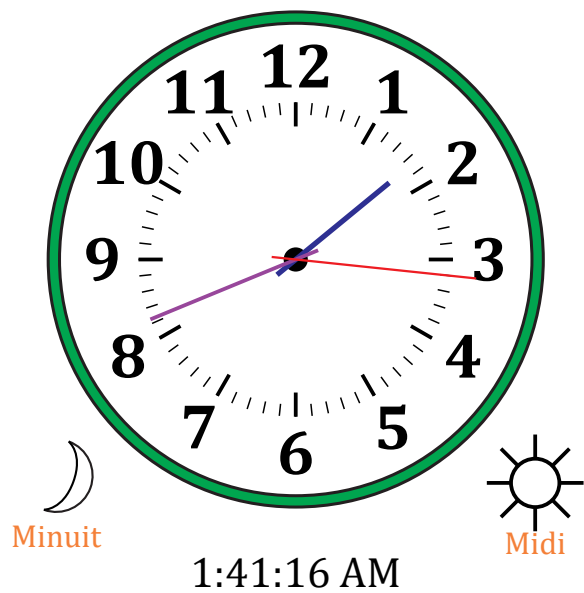
Lecture d'une Horloge Analogique (A) Solutions

Nom: _____

Date: _____

Lisez chaque heure et écrivez-la dans l'espace sous l'horloge.

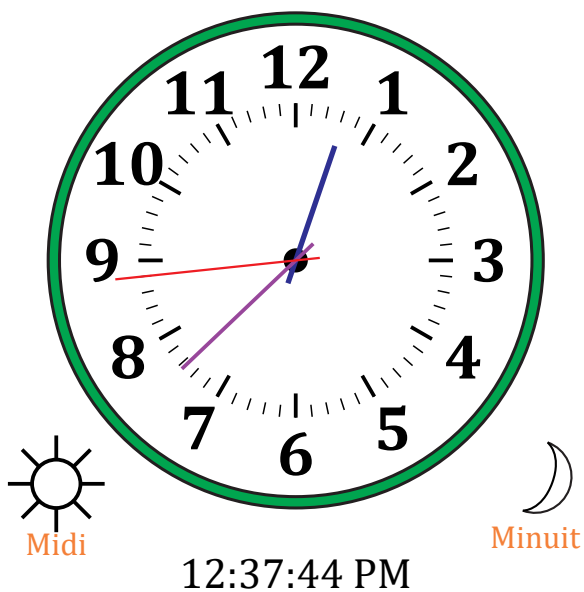
1.



2.



3.



4.




Lecture d'une Horloge Analogique (B)

Nom: _____

Date: _____

Lisez chaque heure et écrivez-la dans l'espace sous l'horloge.

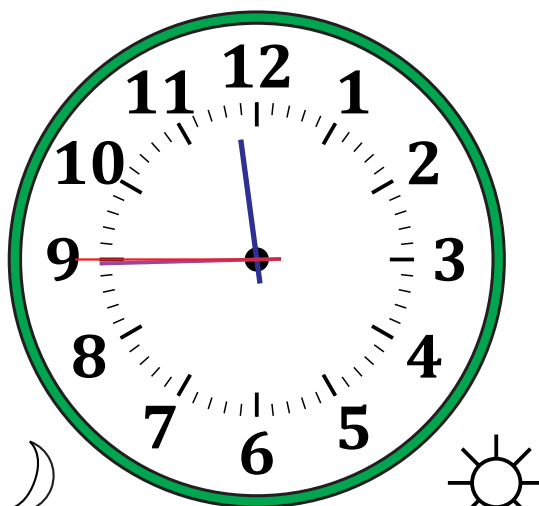
1.




Minuit


Midi


2.




Minuit


Midi


3.




Midi


Minuit

4.




Midi


Minuit


Lecture d'une Horloge Analogique (B) Solutions

Nom: _____

Date: _____

Lisez chaque heure et écrivez-la dans l'espace sous l'horloge.

1.




2.



3.



4.



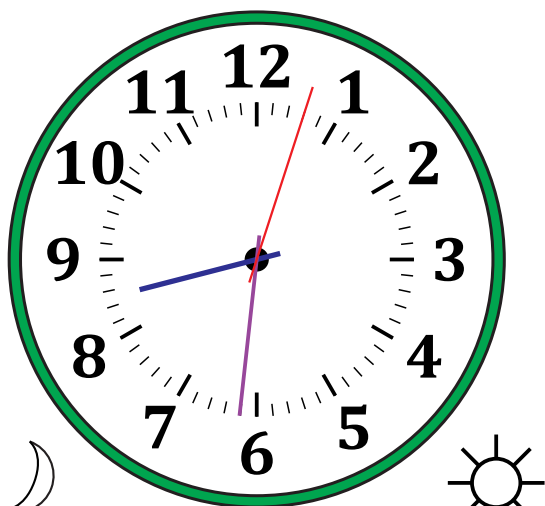
Lecture d'une Horloge Analogique (C)

Nom: _____

Date: _____

Lisez chaque heure et écrivez-la dans l'espace sous l'horloge.

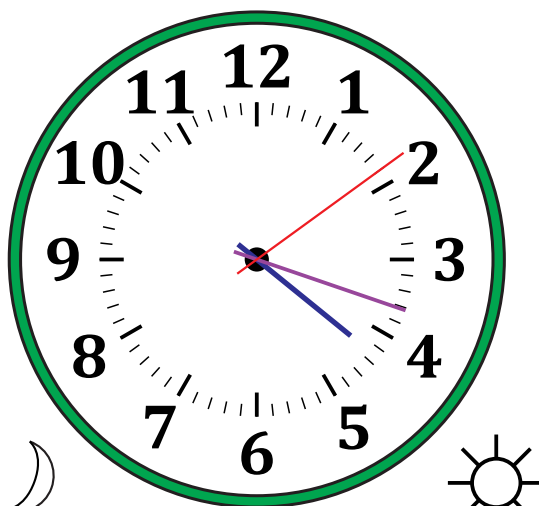
1.




Minuit


Midi


2.




Minuit


Midi

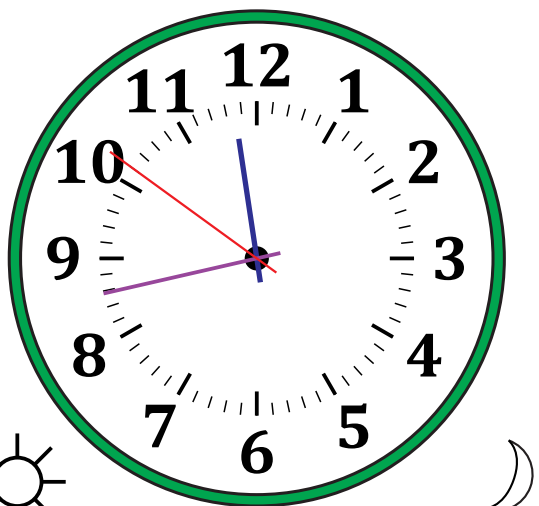
3.




Midi


Minuit

4.




Midi


Minuit

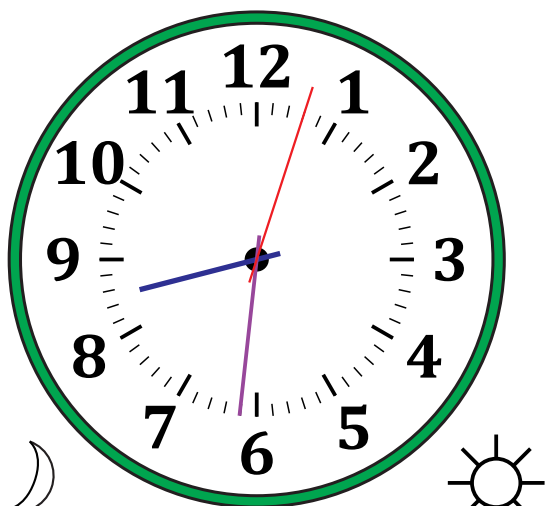
Lecture d'une Horloge Analogique (C) Solutions

Nom: _____

Date: _____

Lisez chaque heure et écrivez-la dans l'espace sous l'horloge.

1.

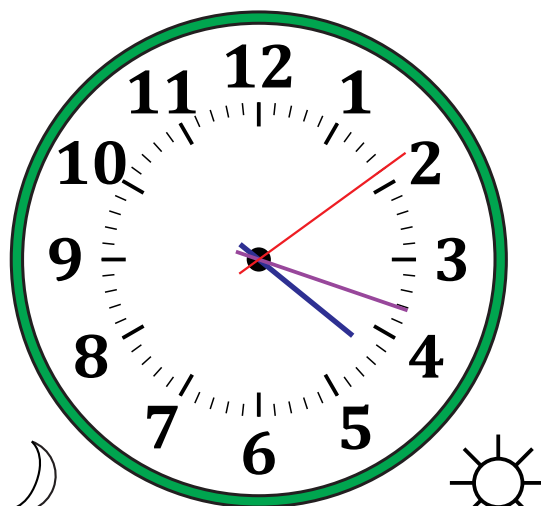


Minuit



8:31:03 AM

2.




Minuit



4:18:09 AM

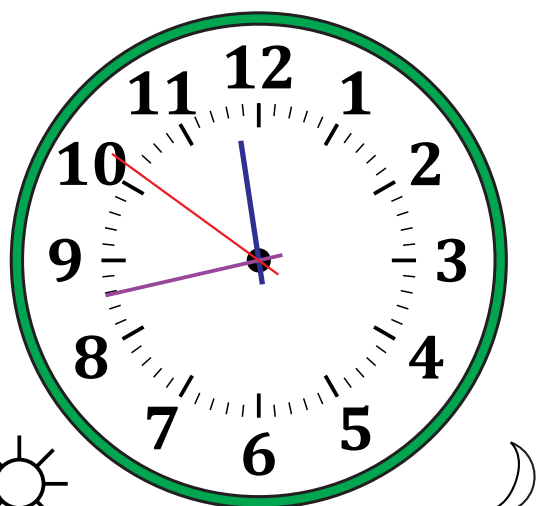
3.



Minuit

3:25:21 PM

4.



Minuit

11:42:51 PM


Lecture d'une Horloge Analogique (D)

Nom: _____

Date: _____

Lisez chaque heure et écrivez-la dans l'espace sous l'horloge.

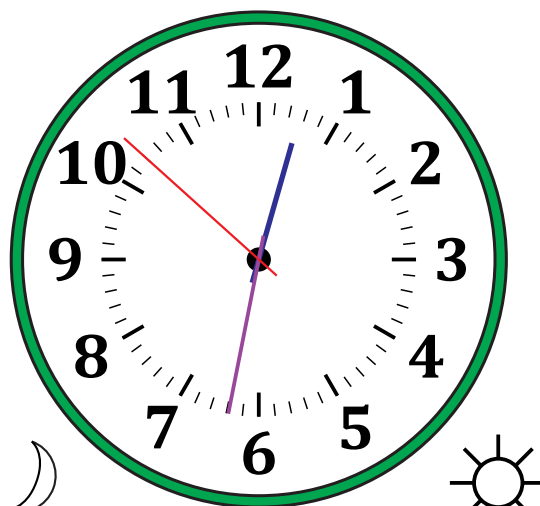
1.




Minuit


Midi


2.




Minuit


Midi

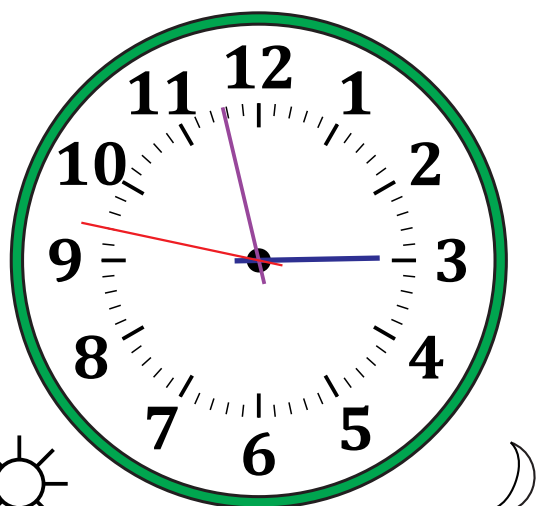
3.




Midi


Minuit

4.




Midi


Minuit

Lecture d'une Horloge Analogique (D) Solutions

Nom: _____

Date: _____

Lisez chaque heure et écrivez-la dans l'espace sous l'horloge.

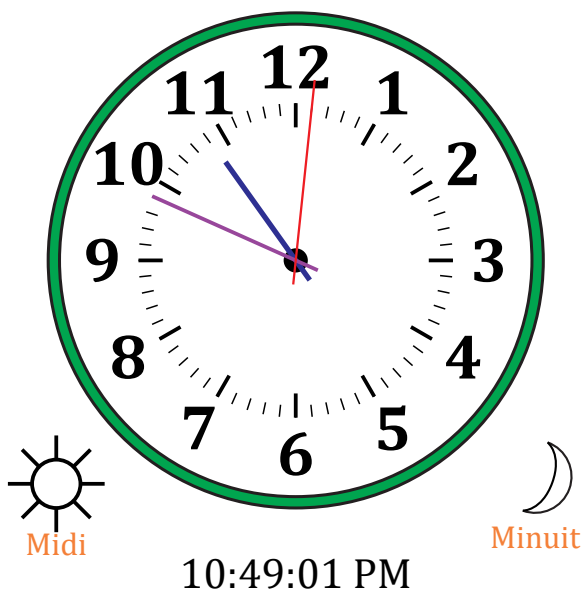
1.



2.



3.



4.




Lecture d'une Horloge Analogique (E)

Nom: _____

Date: _____

Lisez chaque heure et écrivez-la dans l'espace sous l'horloge.

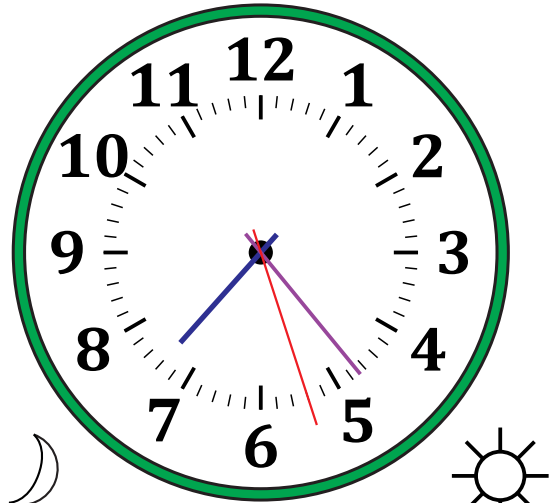
1.




Minuit


Midi

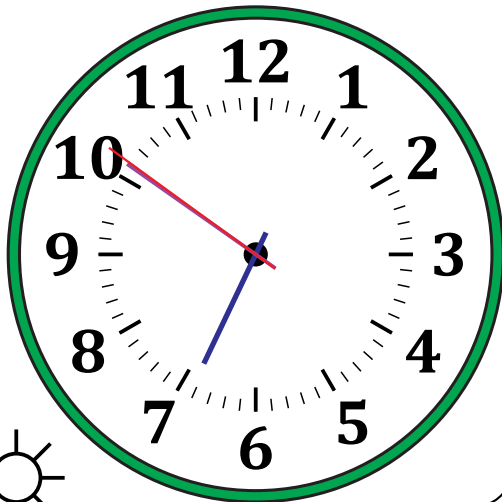
2.




Minuit


Midi

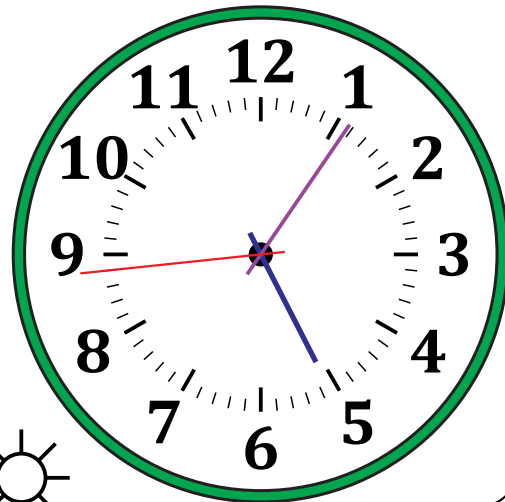
3.




Midi


Minuit

4.




Midi


Minuit

Lecture d'une Horloge Analogique (E) Solutions

Nom: _____

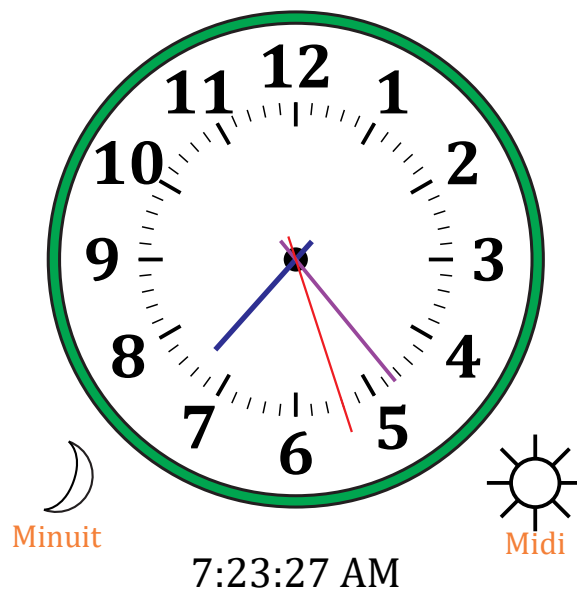
Date: _____

Lisez chaque heure et écrivez-la dans l'espace sous l'horloge.

1.



2.



3.



4.




Lecture d'une Horloge Analogique (F)

Nom: _____

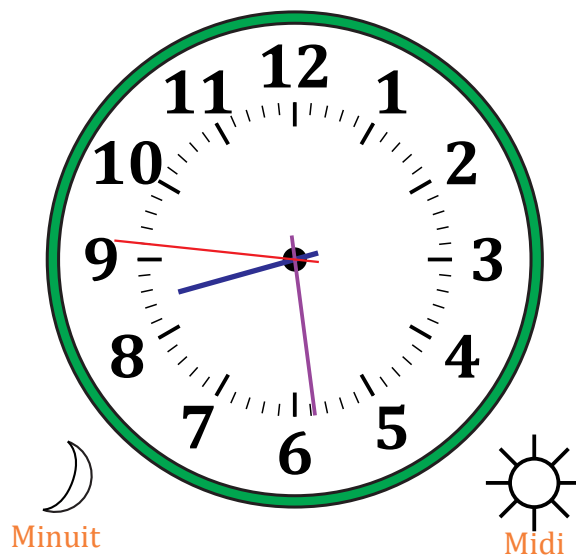
Date: _____

Lisez chaque heure et écrivez-la dans l'espace sous l'horloge.


1.



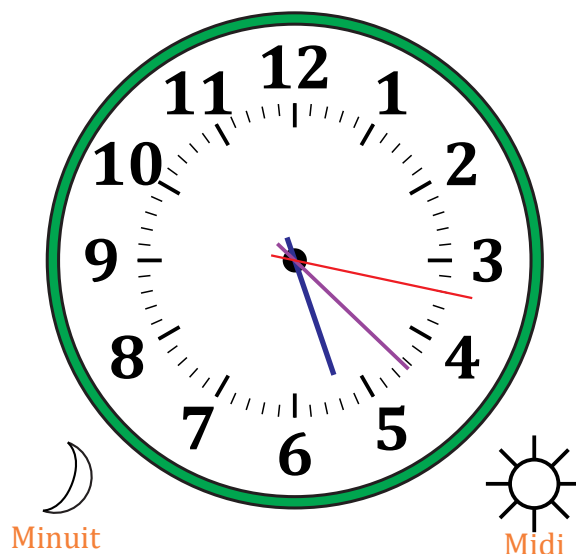
2.



3.



4.



Lecture d'une Horloge Analogique (F) Solutions

Nom: _____

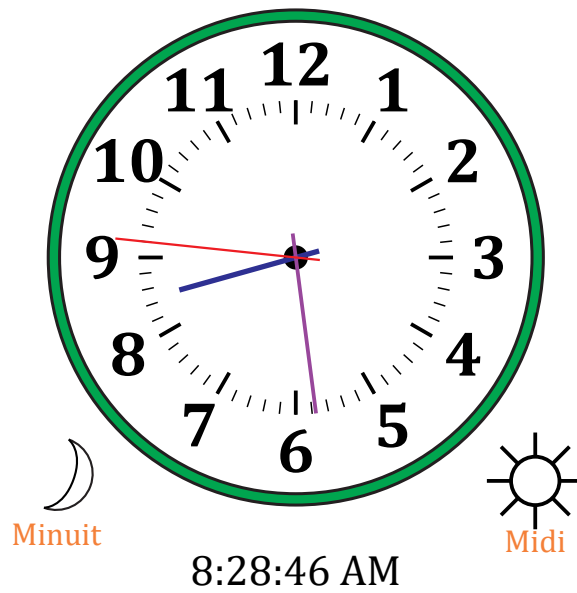
Date: _____

Lisez chaque heure et écrivez-la dans l'espace sous l'horloge.

1.



2.



3.



4.




Lecture d'une Horloge Analogique (G)

Nom: _____

Date: _____

Lisez chaque heure et écrivez-la dans l'espace sous l'horloge.

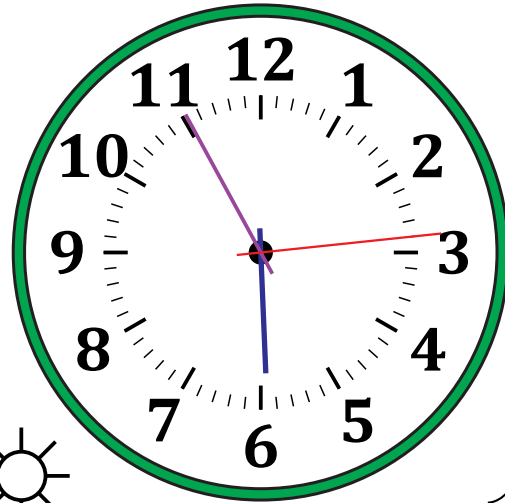
1.




Minuit


Midi

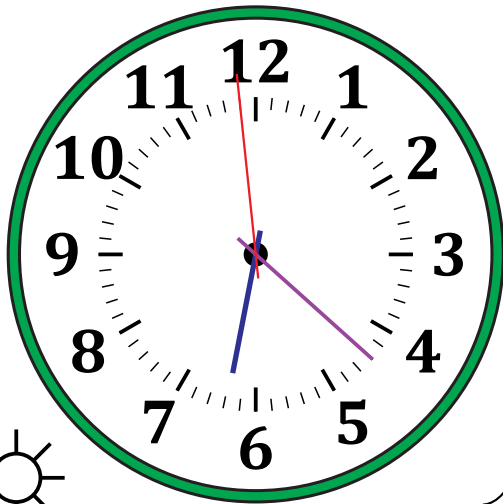
2.




Midi


Minuit

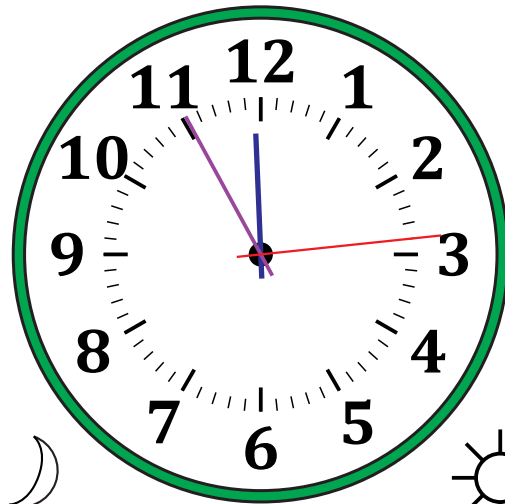
3.




Midi


Minuit

4.




Minuit


Midi


Lecture d'une Horloge Analogique (G) Solutions

Nom: _____

Date: _____

Lisez chaque heure et écrivez-la dans l'espace sous l'horloge.

1.

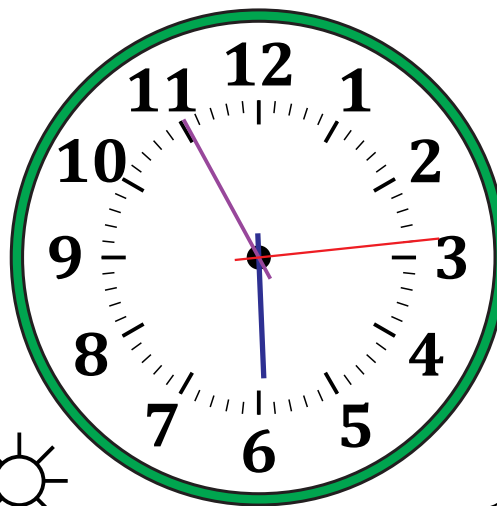


Minuit

Midi

2:48:57 AM

2.




Midi



Minuit

5:55:14 PM

3.



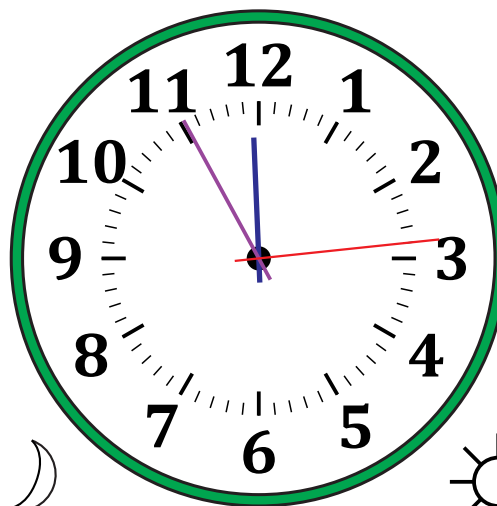
Midi



Minuit

6:21:59 PM

4.



Minuit



Midi

11:55:14 AM

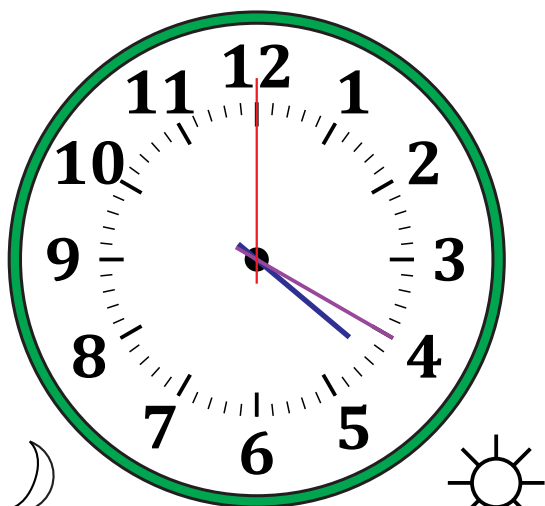
Lecture d'une Horloge Analogique (H)

Nom: _____

Date: _____

Lisez chaque heure et écrivez-la dans l'espace sous l'horloge.

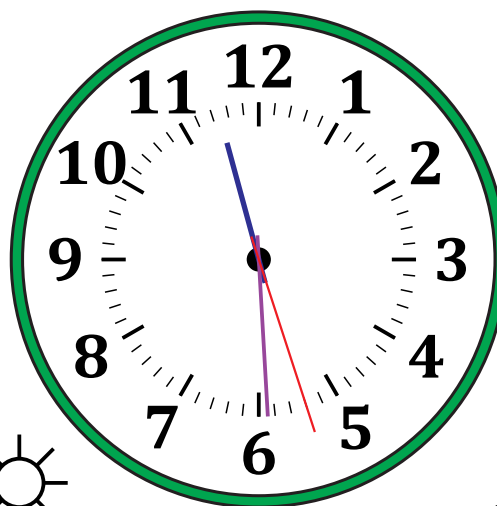
1.




Minuit


Midi

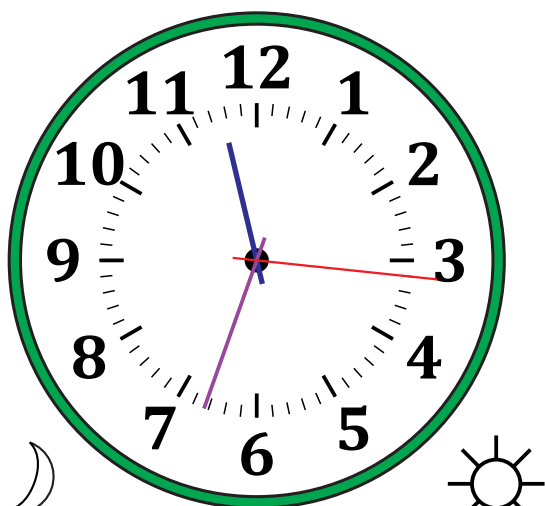
2.




Midi


Minuit

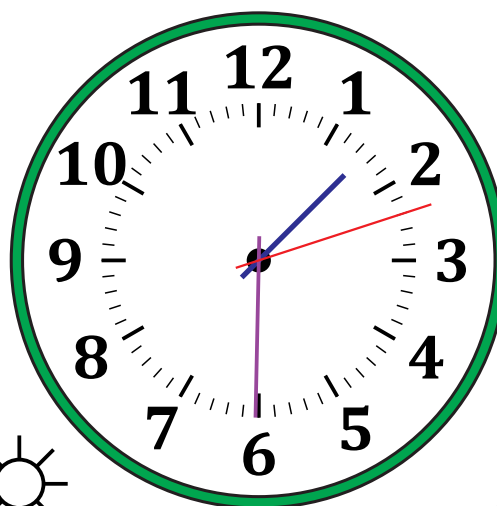
3.




Minuit


Midi

4.




Midi


Minuit

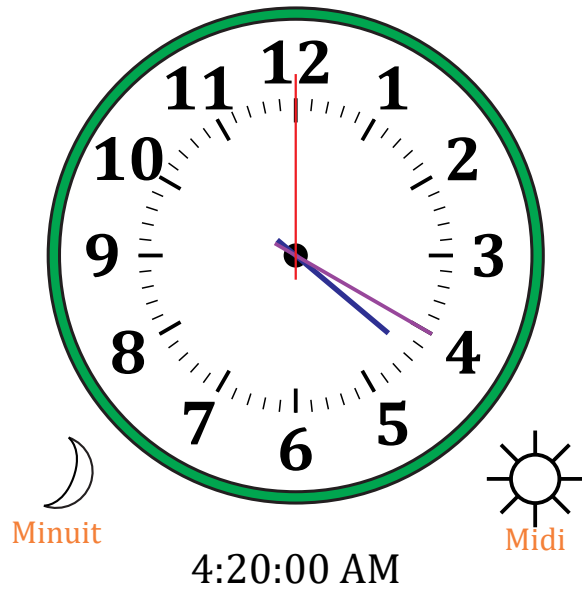
Lecture d'une Horloge Analogique (H) Solutions

Nom: _____

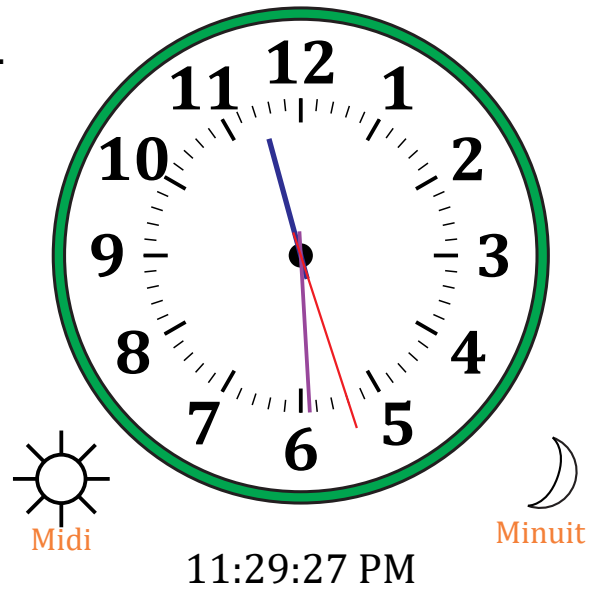
Date: _____

Lisez chaque heure et écrivez-la dans l'espace sous l'horloge.

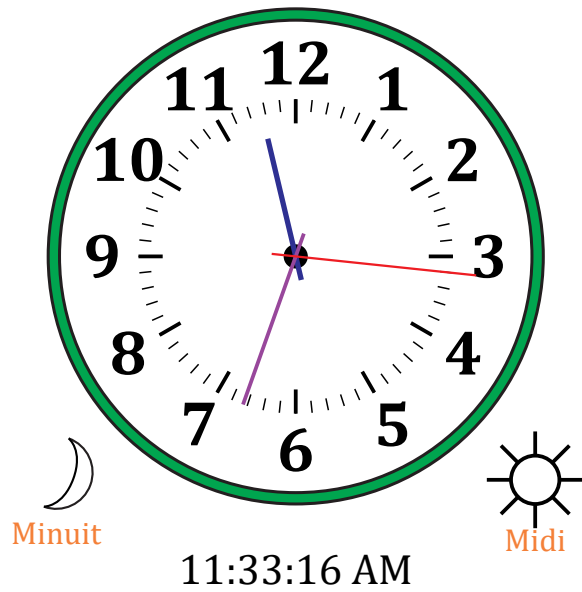
1.



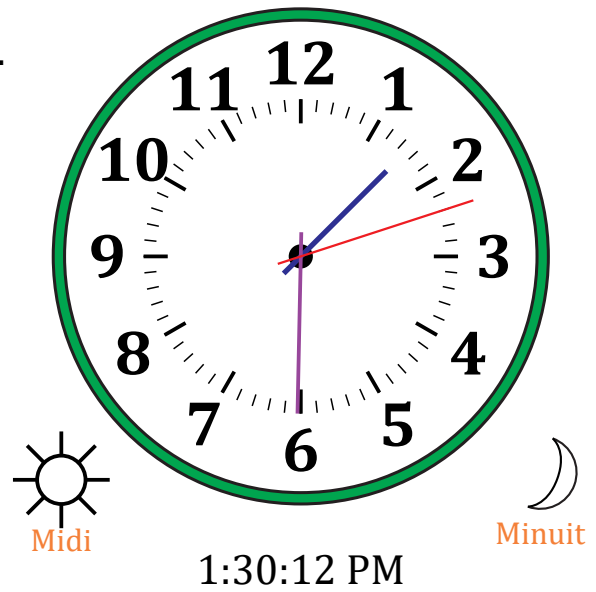
2.



3.



4.




Lecture d'une Horloge Analogique (I)

Nom: _____

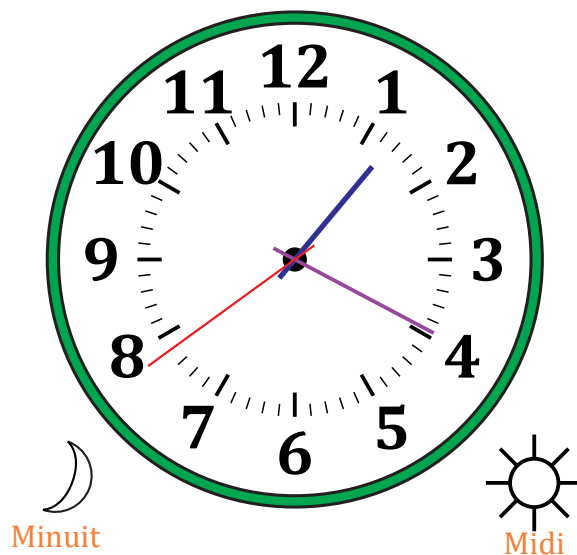
Date: _____

Lisez chaque heure et écrivez-la dans l'espace sous l'horloge.


1.



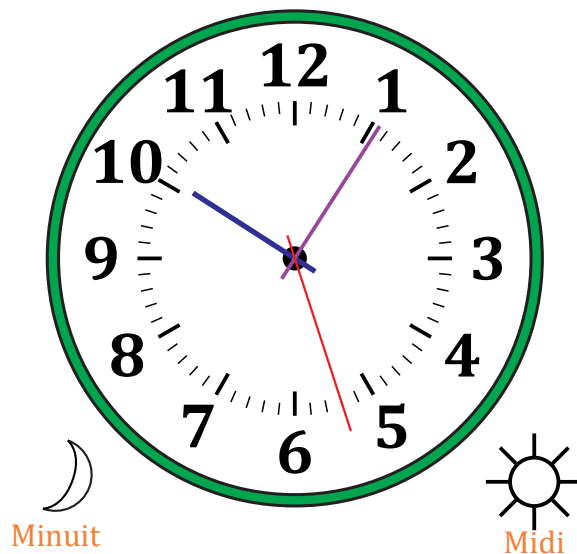
2.



3.



4.



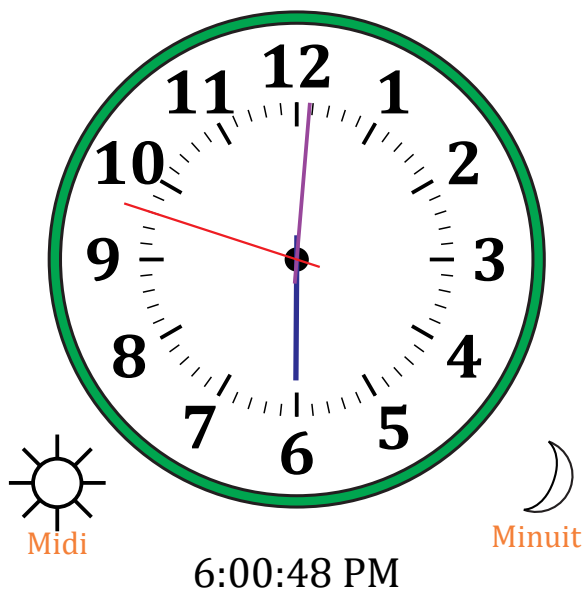
Lecture d'une Horloge Analogique (I) Solutions

Nom: _____

Date: _____

Lisez chaque heure et écrivez-la dans l'espace sous l'horloge.

1.



2.



3.



4.



Lecture d'une Horloge Analogique (J)

Nom: _____

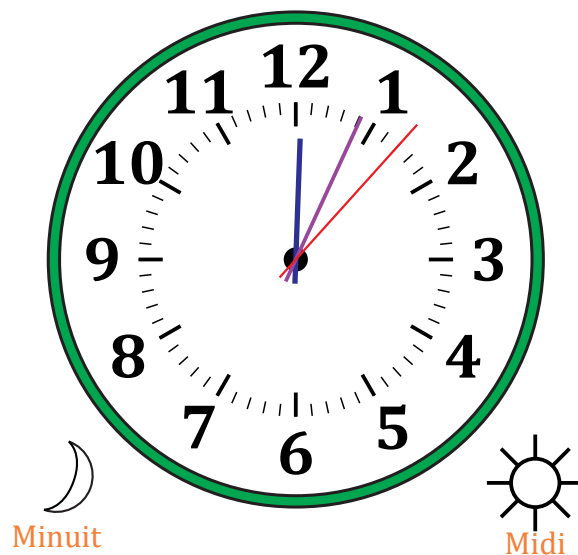
Date: _____

Lisez chaque heure et écrivez-la dans l'espace sous l'horloge.

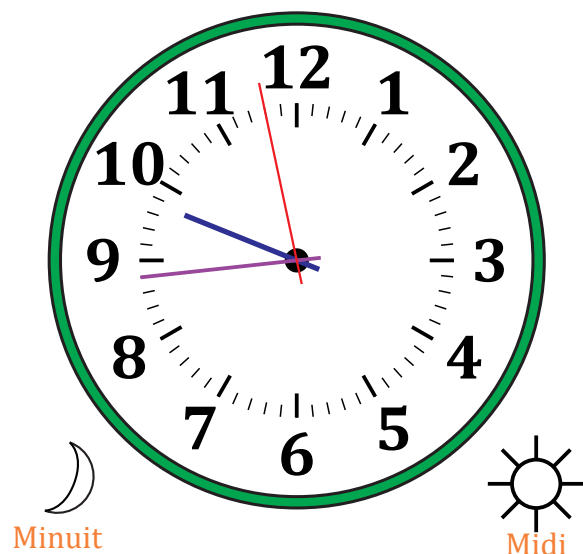
1.



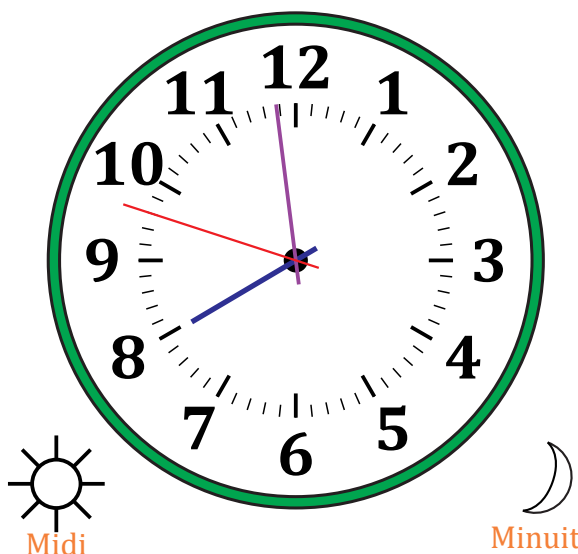
2.



3.



4.



Lecture d'une Horloge Analogique (J) Solutions

Nom: _____

Date: _____

Lisez chaque heure et écrivez-la dans l'espace sous l'horloge.

1.



2.



3.



4.

