


Lecture d'une Horloge Analogique (D)

Nom: _____

Date: _____

Lisez chaque heure et écrivez-la dans l'espace sous l'horloge.

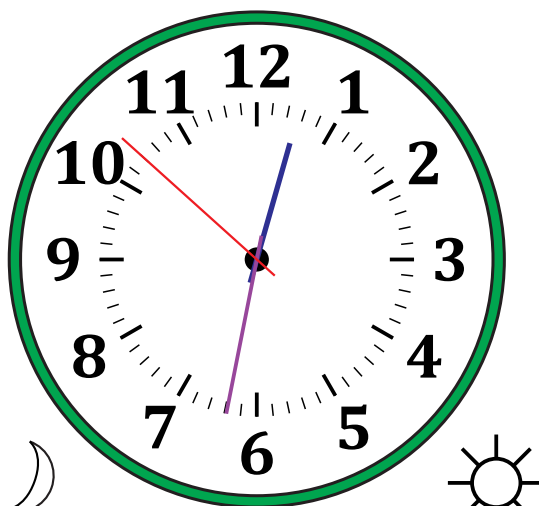
1.




Minuit


Midi


2.




Minuit


Midi

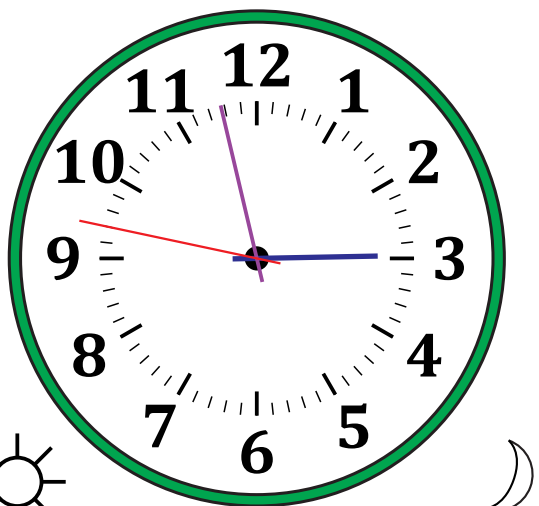
3.




Midi


Minuit

4.




Midi


Minuit
