Lecture d'une Horloge Analogique (A)

Nom: _____ Date: _____

Lisez chaque heure et écrivez-la dans l'espace sous l'horloge.

1.

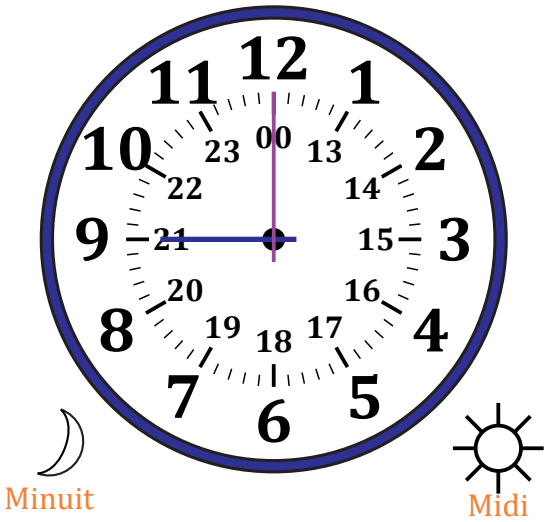

_____

2.

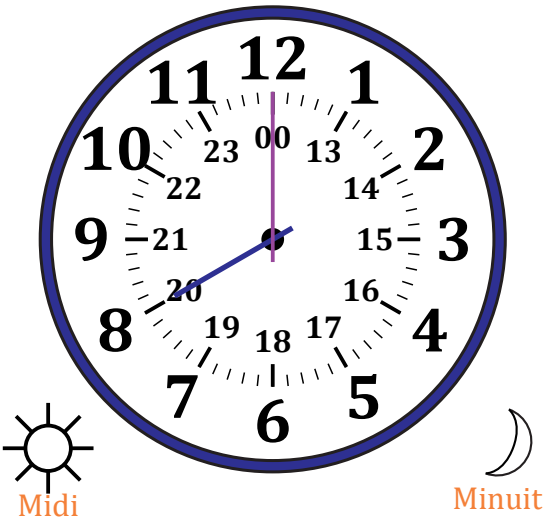

_____

3.

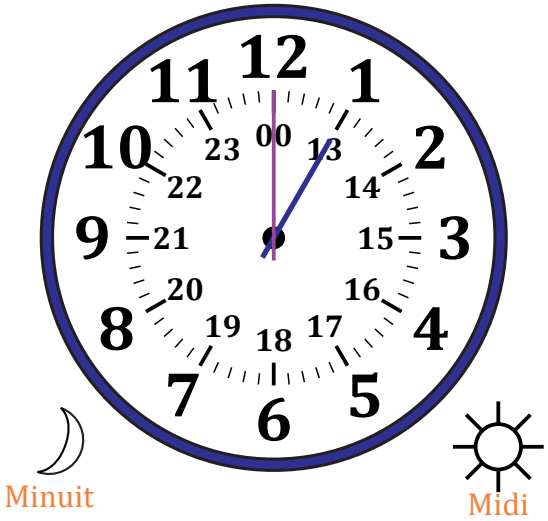

_____

4.

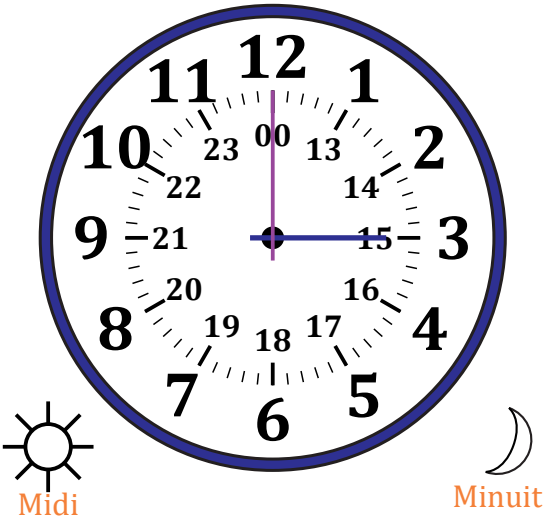

_____

Lecture d'une Horloge Analogique (A) Solutions

Nom: _____ Date: _____

Lisez chaque heure et écrivez-la dans l'espace sous l'horloge.

1.

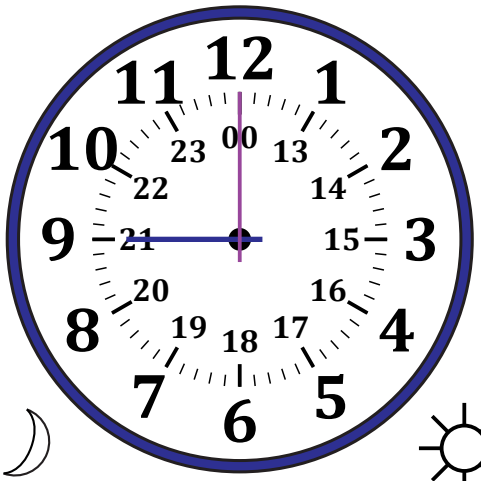

Minuit Midi

09h00m

2.

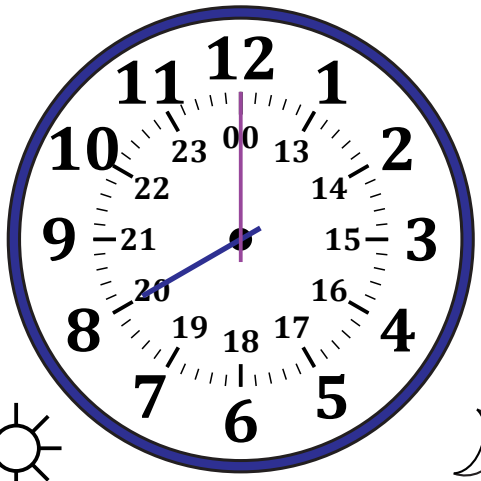

Midi Minuit

20h00m

3.

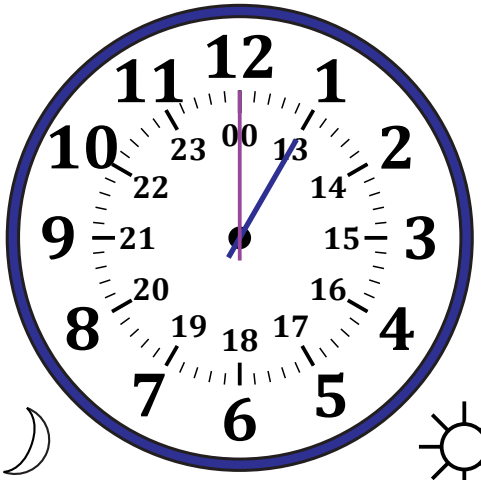

Minuit Midi

01h00m

4.

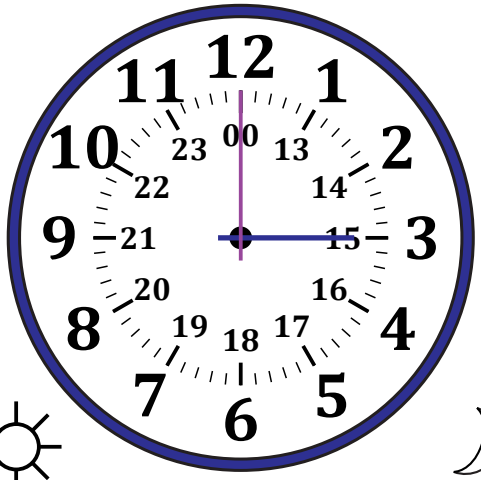

Midi Minuit

15h00m