Lecture d'une Horloge Analogique (G)

Nom: _____ Date: _____

Lisez chaque heure et écrivez-la dans l'espace sous l'horloge.

1.
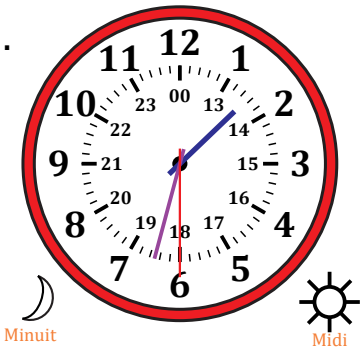

_____

2.
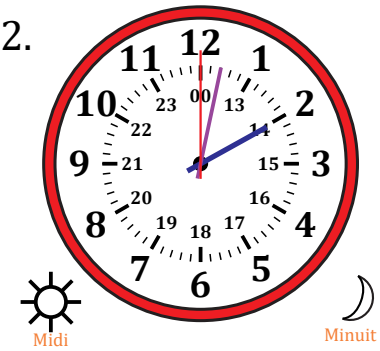

_____

3.
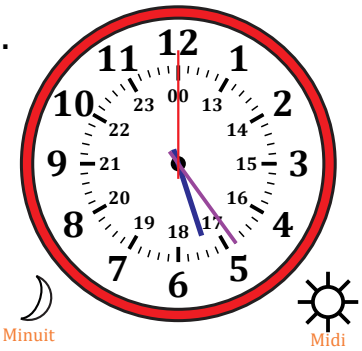

_____

4.
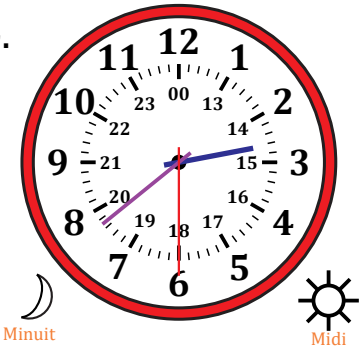

_____

5.
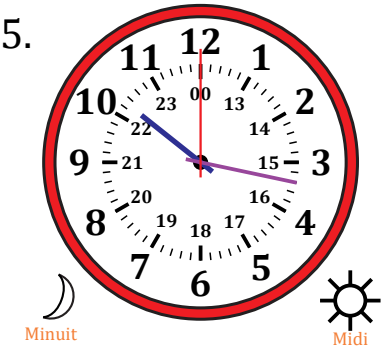

_____

6.
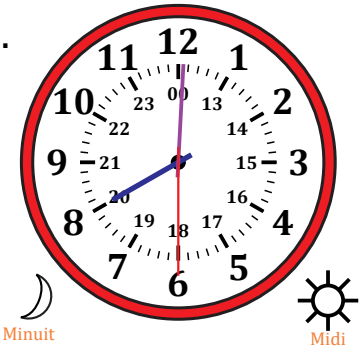

_____

7.
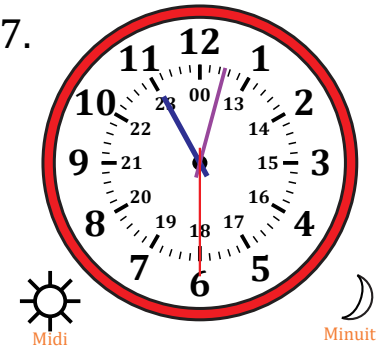

_____

8.
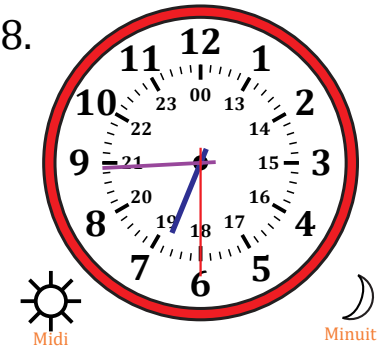

_____

9.
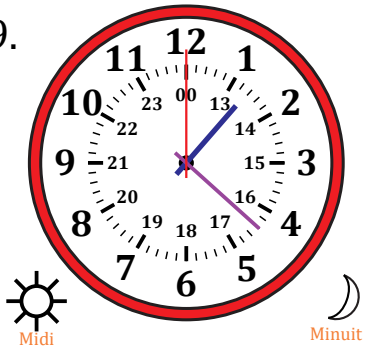

_____

10.
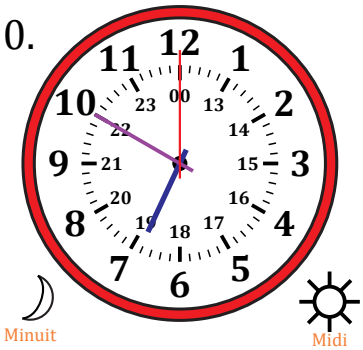

_____

11.
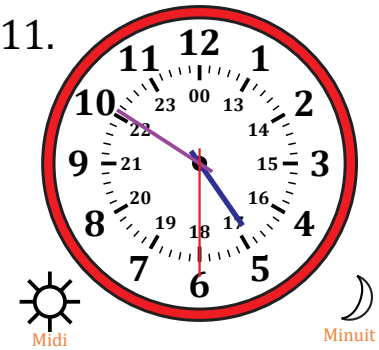

_____

12.
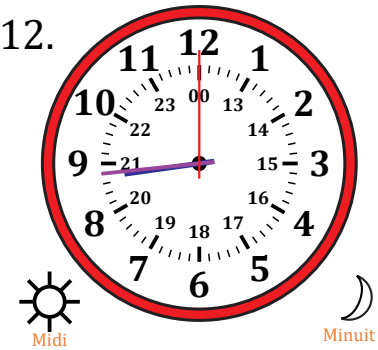

_____

Lecture d'une Horloge Analogique (G) Solutions

Nom: _____ Date: _____

Lisez chaque heure et écrivez-la dans l'espace sous l'horloge.

1. 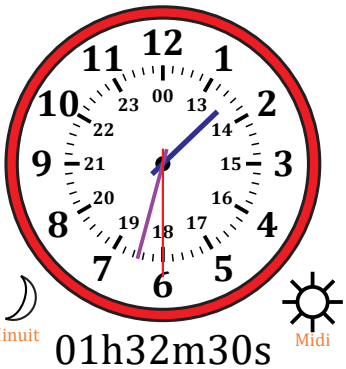

01h32m30s

2. 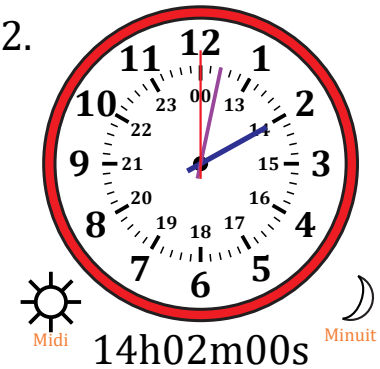

14h02m00s

3. 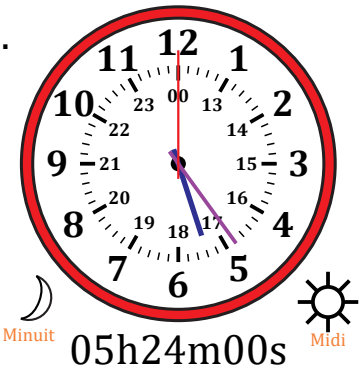

05h24m00s

4. 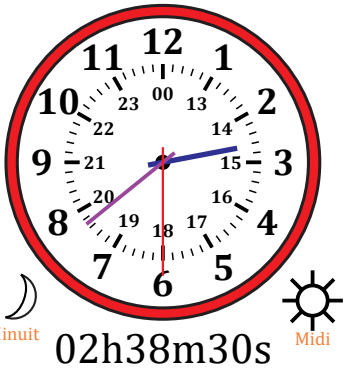

02h38m30s

5. 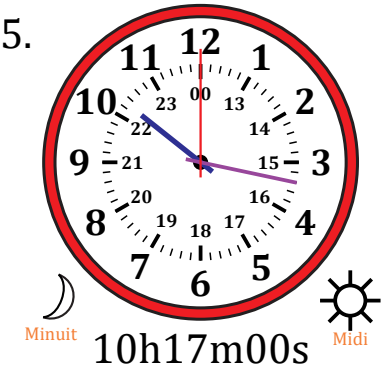

10h17m00s

6. 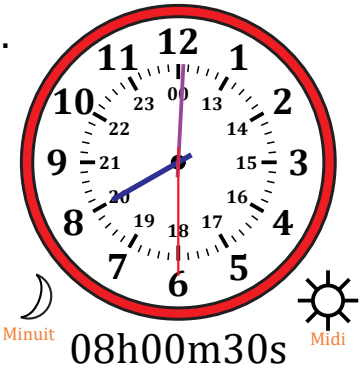

08h00m30s

7. 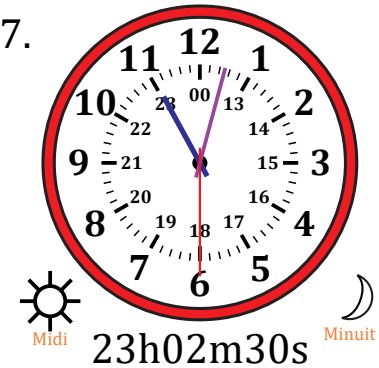

23h02m30s

8. 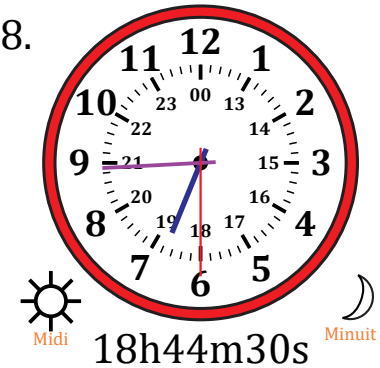

18h44m30s

9. 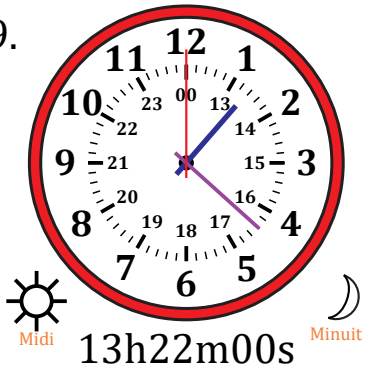

13h22m00s

10. 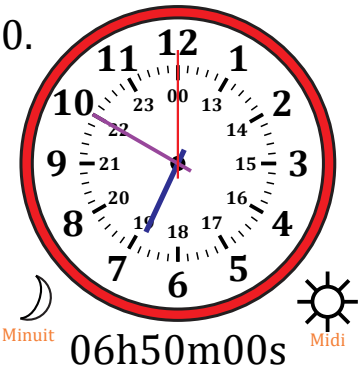

06h50m00s

11. 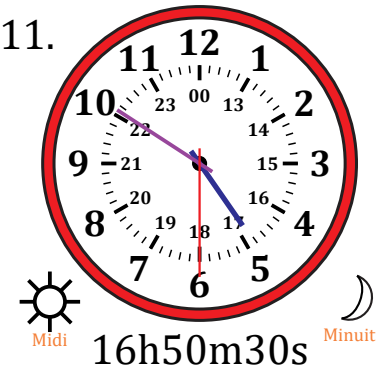

16h50m30s

12. 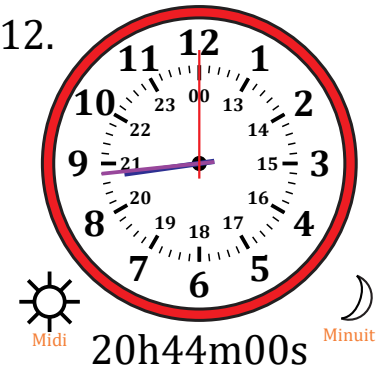

20h44m00s