Lecture d'une Horloge Analogique (A)

Nom: _____ Date: _____

Lisez chaque heure et écrivez-la dans l'espace sous l'horloge.

1.
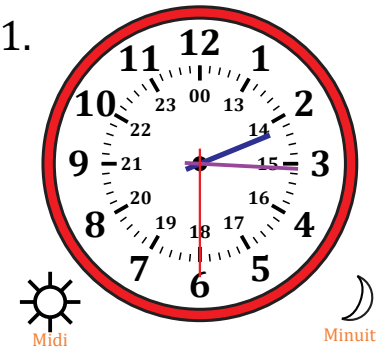

_____

2.
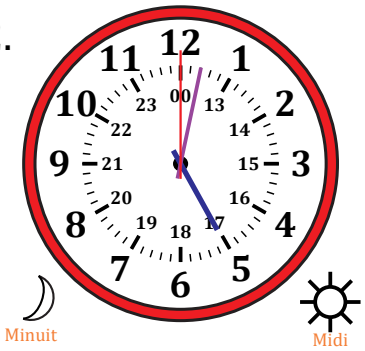

_____

3.
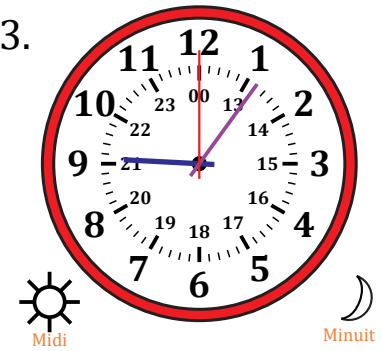

_____

4.
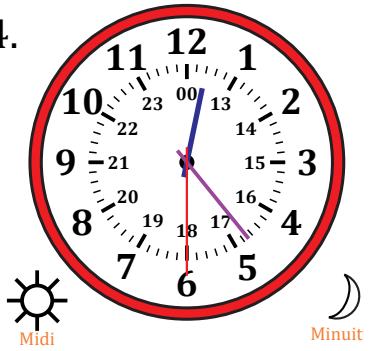

_____

5.
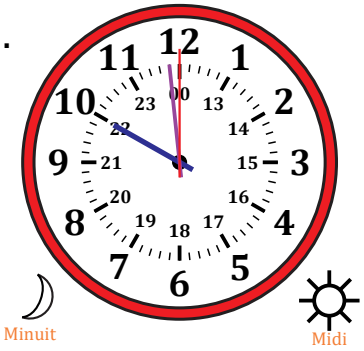

_____

6.
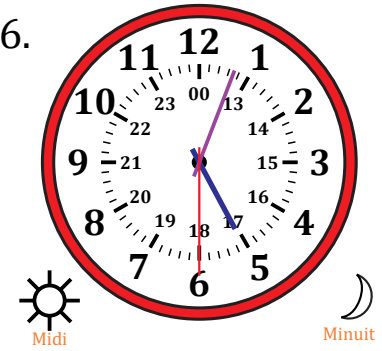

_____

7.
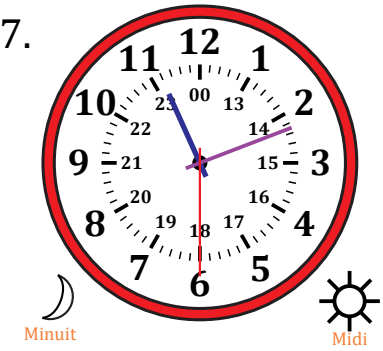

_____

8.
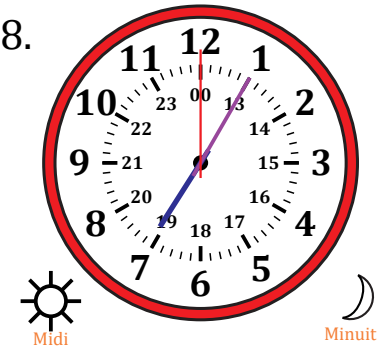

_____

9.
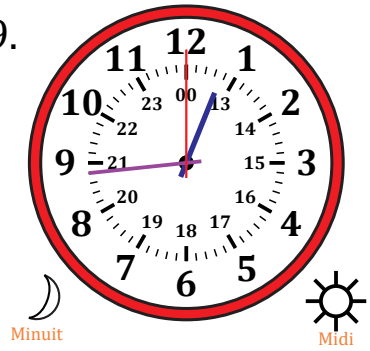

_____

10.
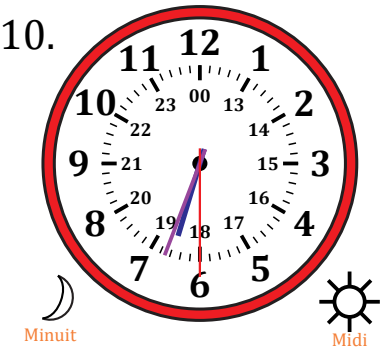

_____

11.
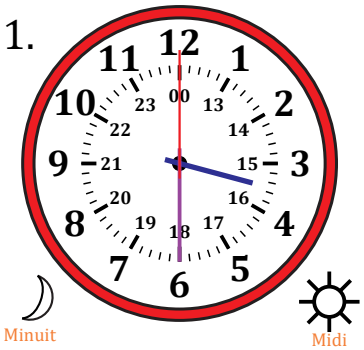

_____

12.
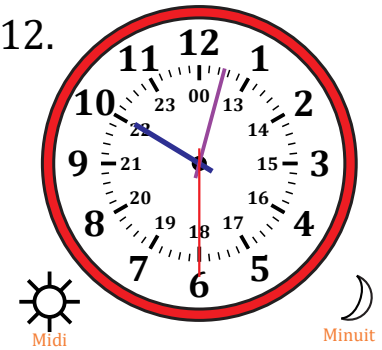

_____

Lecture d'une Horloge Analogique (A) Solutions

Nom: _____ Date: _____

Lisez chaque heure et écrivez-la dans l'espace sous l'horloge.

1. 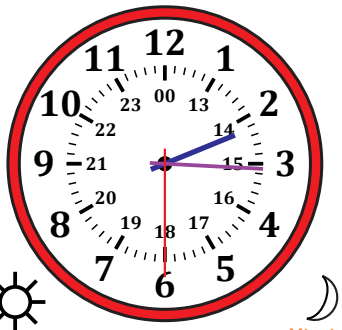

14h15m30s

2. 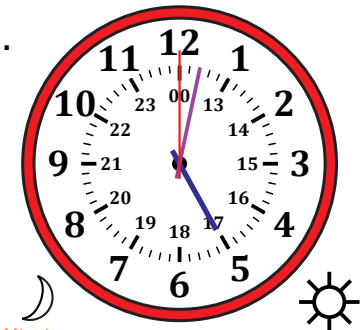

05h02m00s

3. 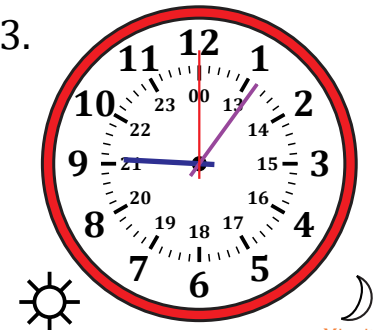

21h06m00s

4. 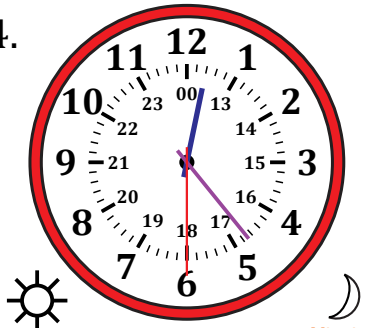

12h23m30s

5. 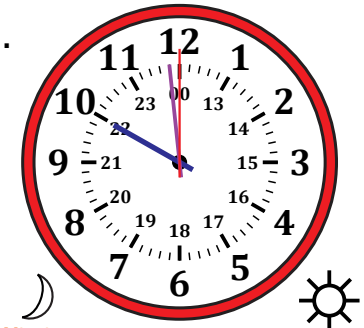

09h59m00s

6. 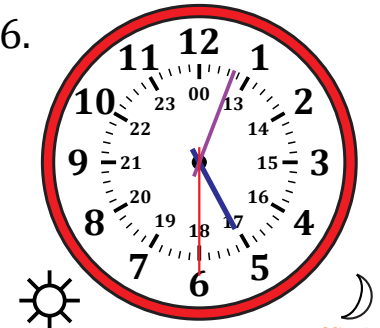

17h03m30s

7. 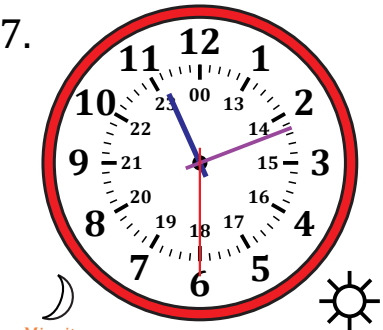

11h11m30s

8. 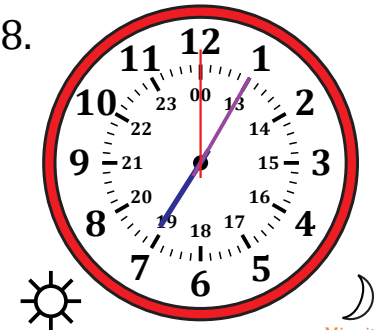

19h05m00s

9. 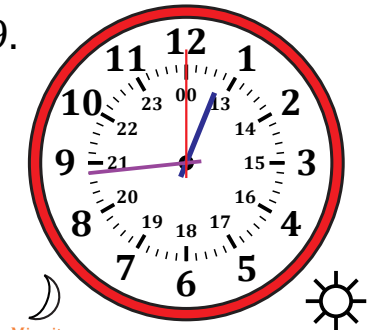

00h44m00s

10. 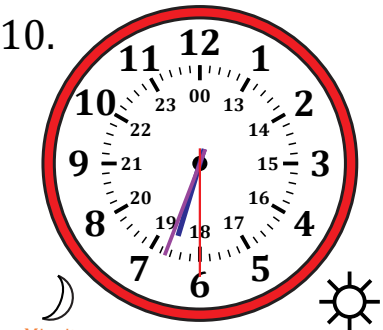

06h33m30s

11. 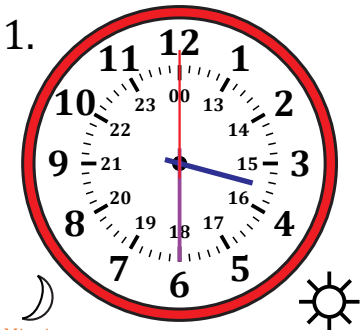

03h30m00s

12. 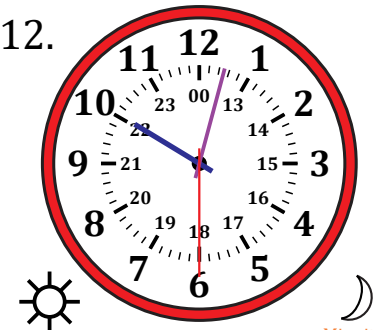

22h02m30s