Lecture d'une Horloge Analogique (H)

Nom: _____ Date: _____

Lisez chaque heure et écrivez-la dans l'espace sous l'horloge.

1.
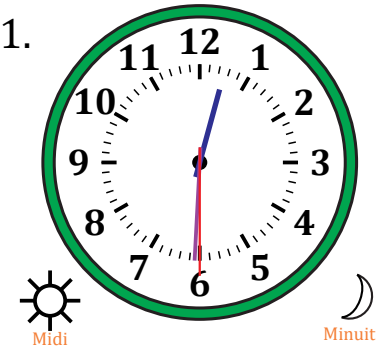

_____

2.
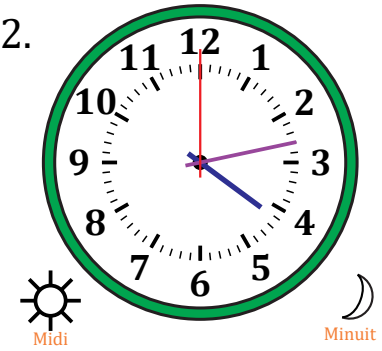

_____

3.
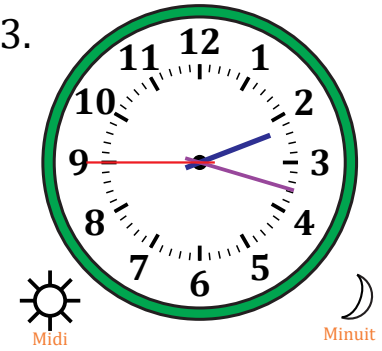

_____

4.
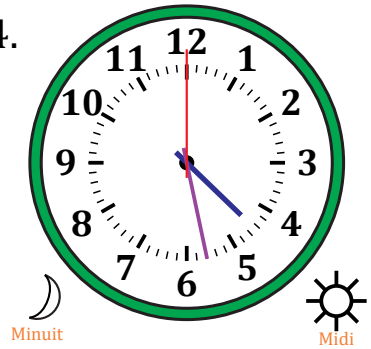

_____

5.
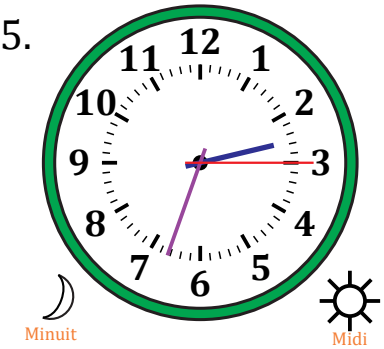

_____

6.
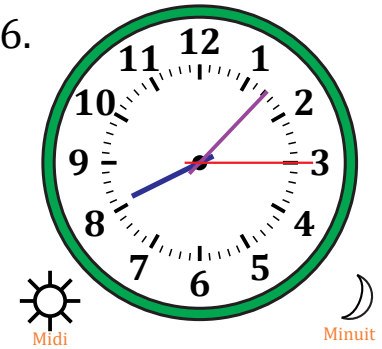

_____

7.
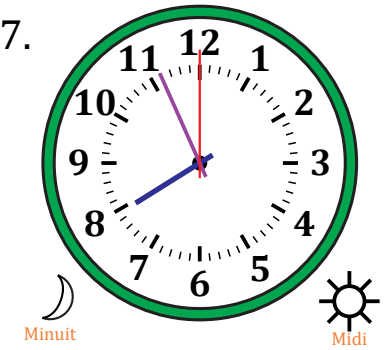

_____

8.
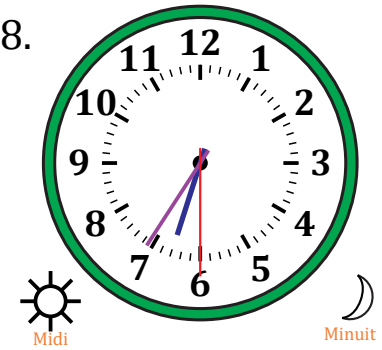

_____

9.
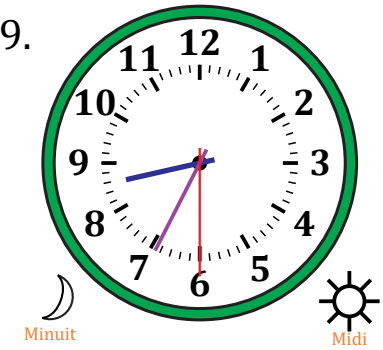

_____

10.
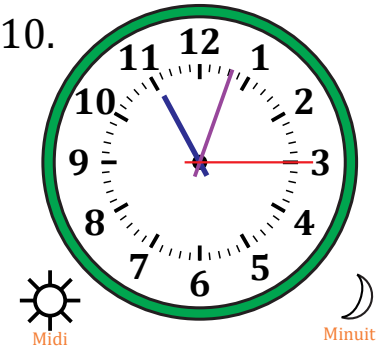

_____

11.
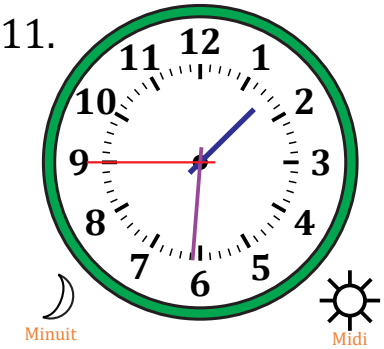

_____

12.
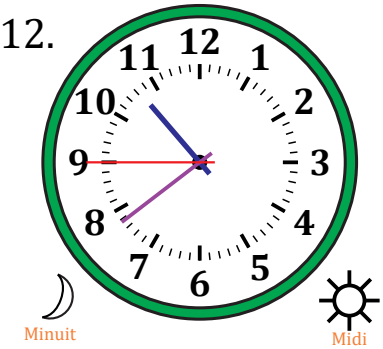

_____

Lecture d'une Horloge Analogique (H) Solutions

Nom: _____ Date: _____

Lisez chaque heure et écrivez-la dans l'espace sous l'horloge.

1. 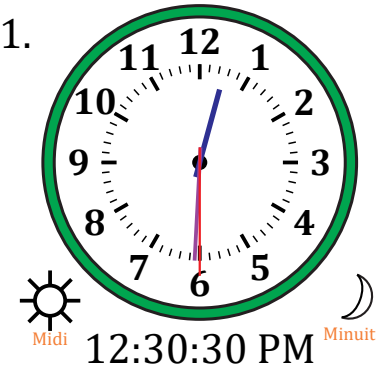

12:30:30 PM

2. 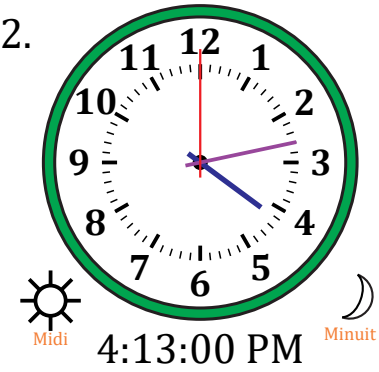

4:13:00 PM

3. 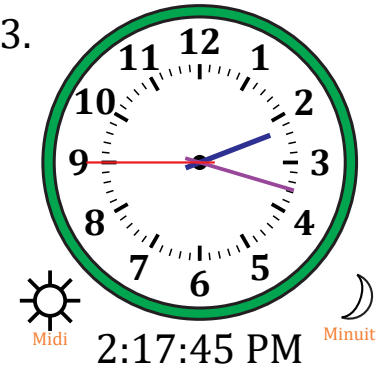

2:17:45 PM

4. 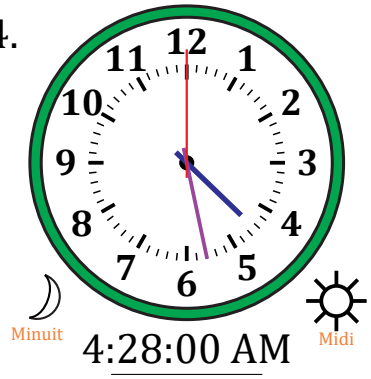

4:28:00 AM

5. 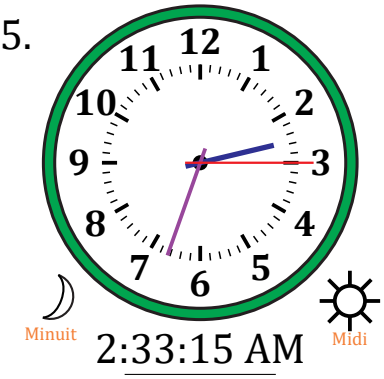

2:33:15 AM

6. 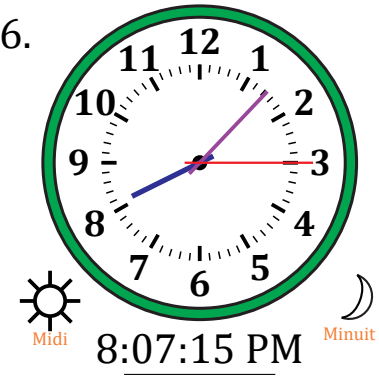

8:07:15 PM

7. 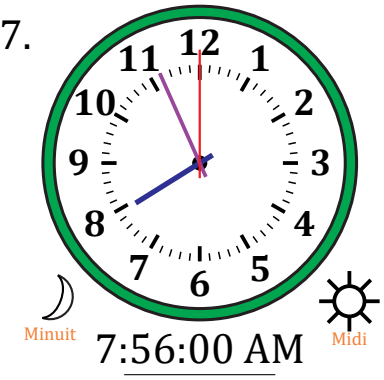

7:56:00 AM

8. 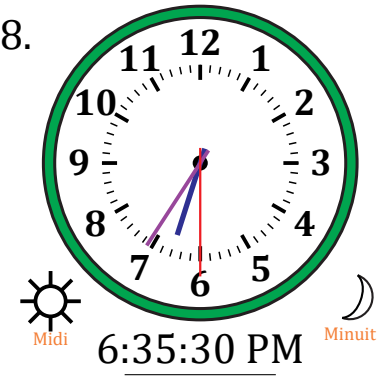

6:35:30 PM

9. 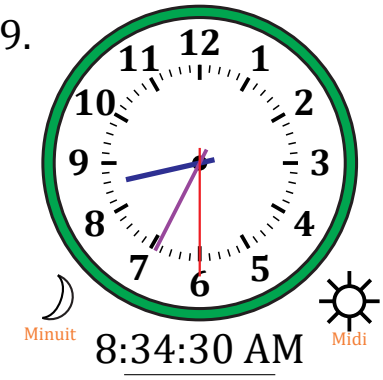

8:34:30 AM

10. 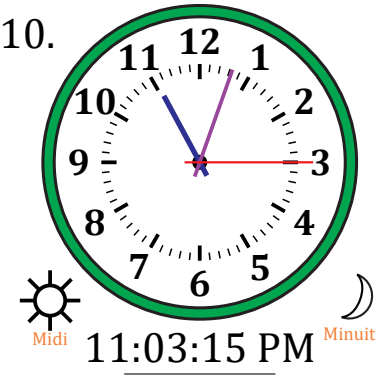

11:03:15 PM

11. 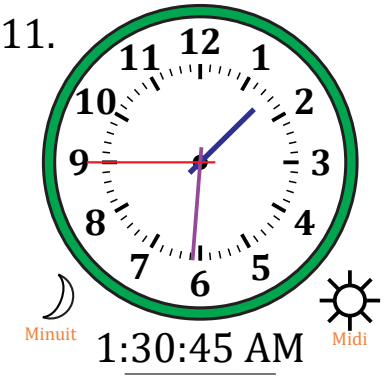

1:30:45 AM

12. 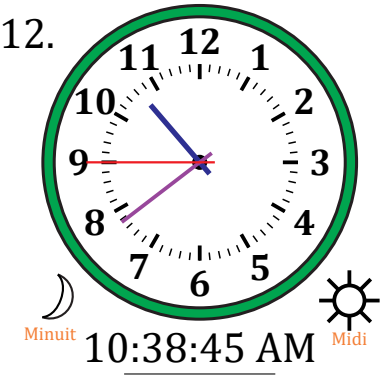

10:38:45 AM