Lecture d'une Horloge Analogique (E)

Nom: _____ Date: _____

Lisez chaque heure et écrivez-la dans l'espace sous l'horloge.

1.
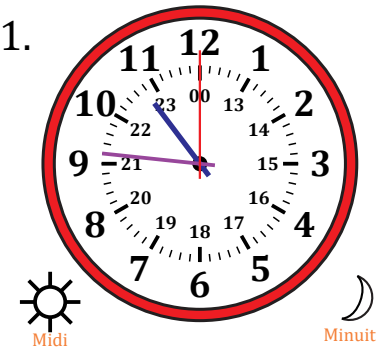

_____

2.
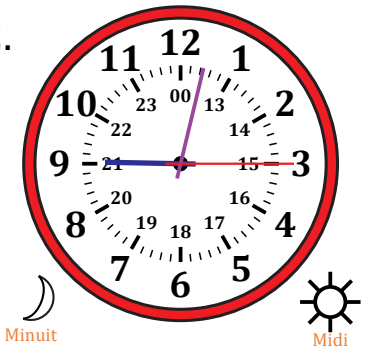

_____

3.
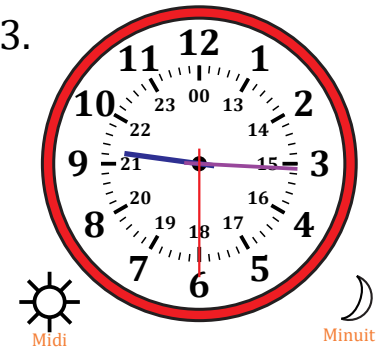

_____

4.
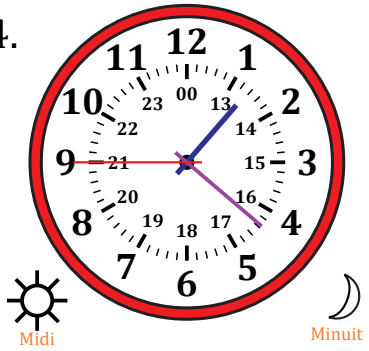

_____

5.
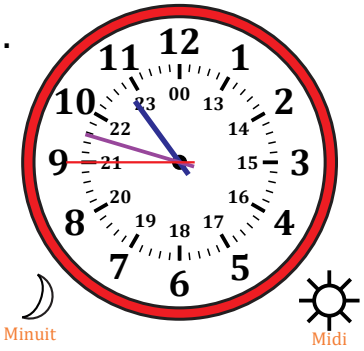

_____

6.
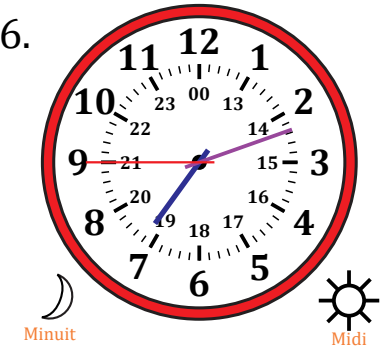

_____

7.
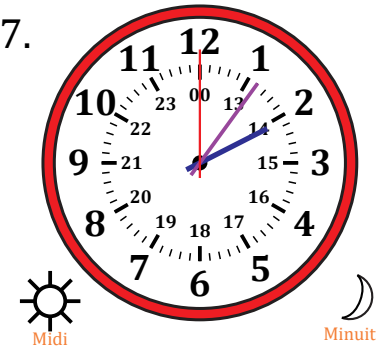

_____

8.
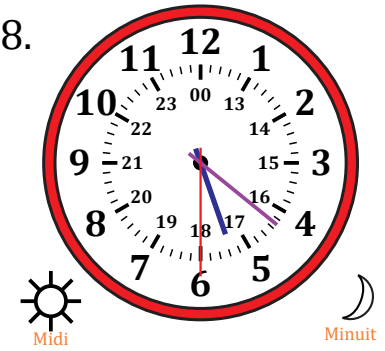

_____

9.
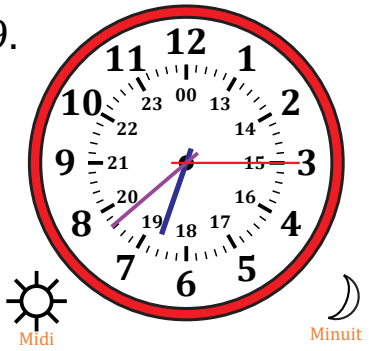

_____

10.
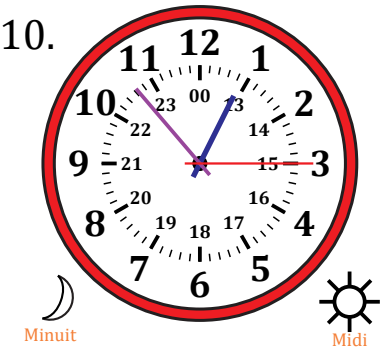

_____

11.
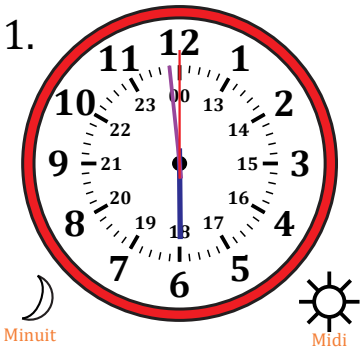

_____

12.
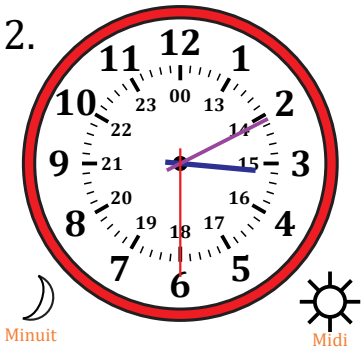

_____

Lecture d'une Horloge Analogique (E) Solutions

Nom: _____ Date: _____

Lisez chaque heure et écrivez-la dans l'espace sous l'horloge.

1. 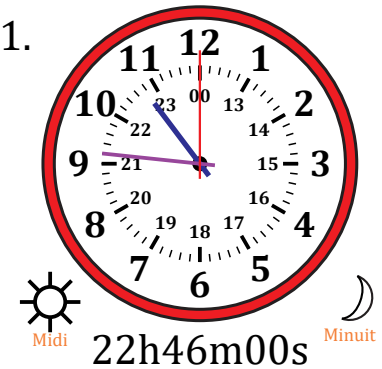

22h46m00s

2. 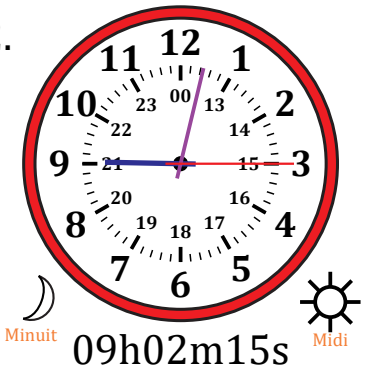

09h02m15s

3. 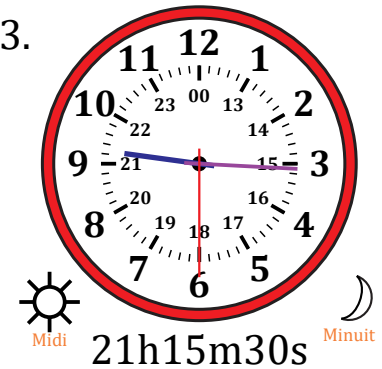

21h15m30s

4. 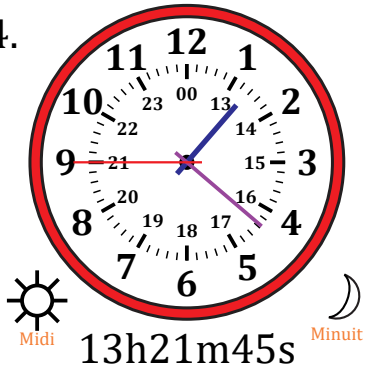

13h21m45s

5. 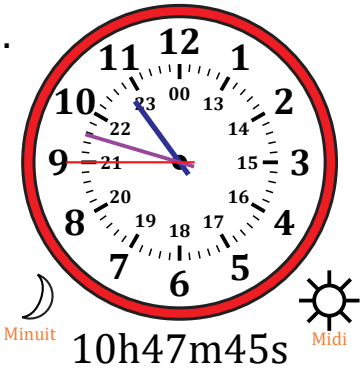

10h47m45s

6. 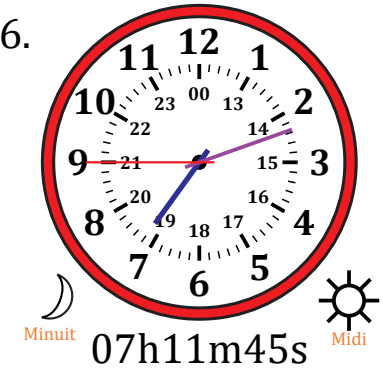

07h11m45s

7. 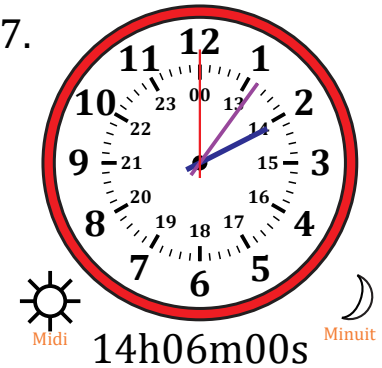

14h06m00s

8. 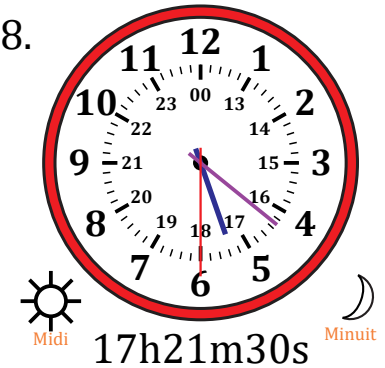

17h21m30s

9. 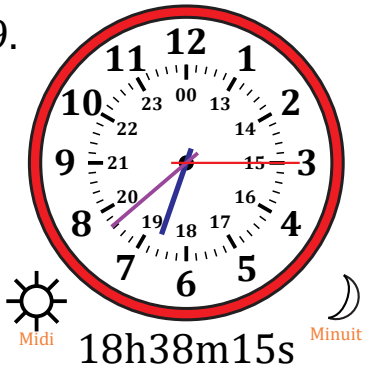

18h38m15s

10. 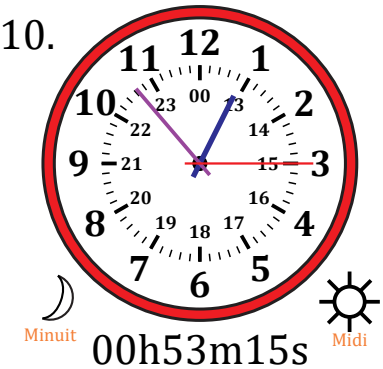

00h53m15s

11. 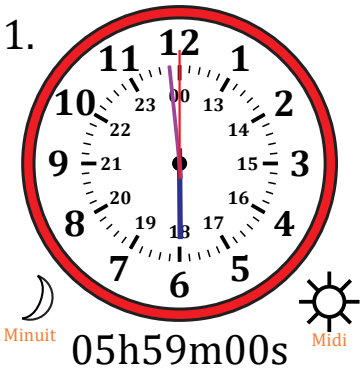

05h59m00s

12. 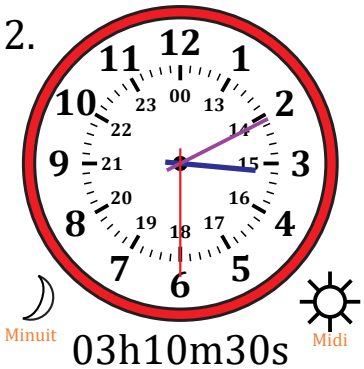

03h10m30s