Lecture d'une Horloge Analogique (B)

Nom: _____ Date: _____

Lisez chaque heure et écrivez-la dans l'espace sous l'horloge.

1.
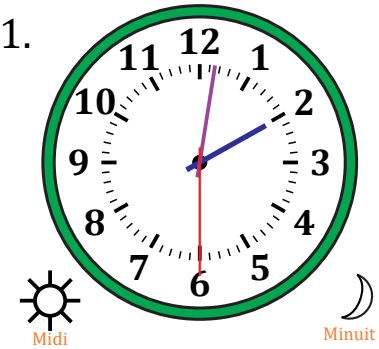

_____

2.
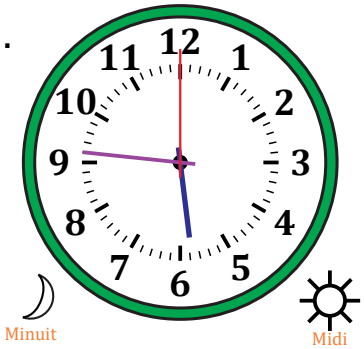

_____

3.
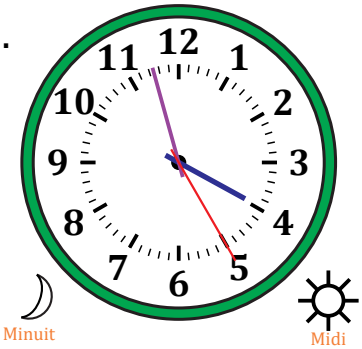

_____

4.
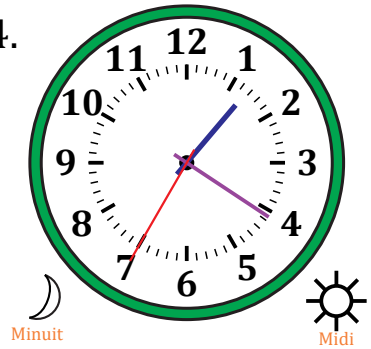

_____

5.
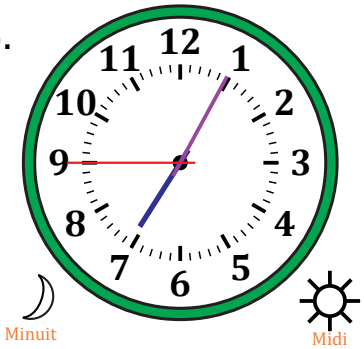

_____

6.
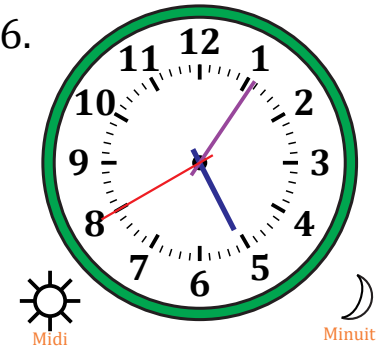

_____

7.
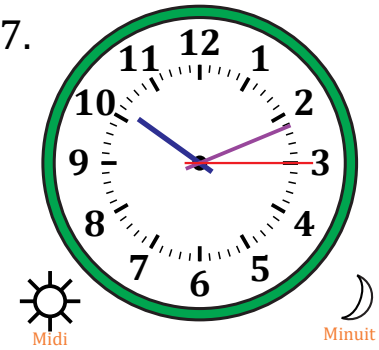

_____

8.
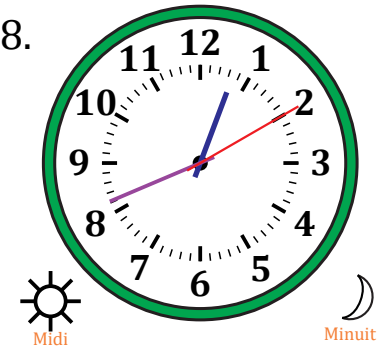

_____

9.
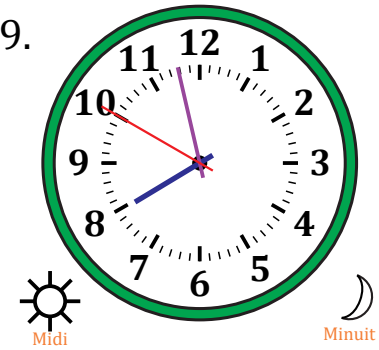

_____

10.
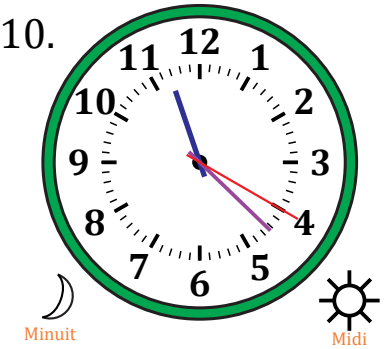

_____

11.
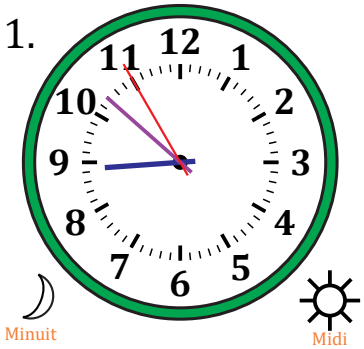

_____

12.
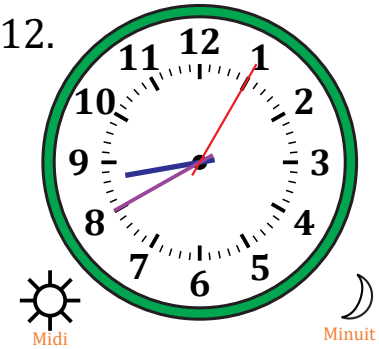

_____

Lecture d'une Horloge Analogique (B) Solutions

Nom: _____ Date: _____

Lisez chaque heure et écrivez-la dans l'espace sous l'horloge.

1.
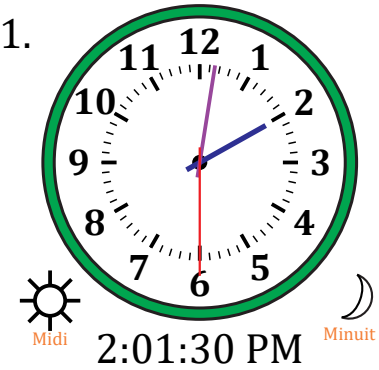

2:01:30 PM

2.
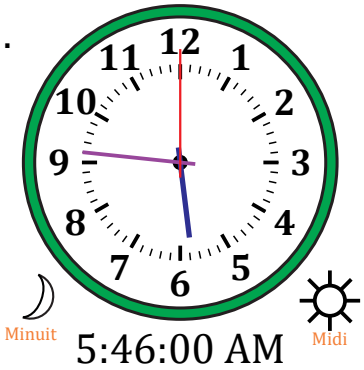

5:46:00 AM

3.
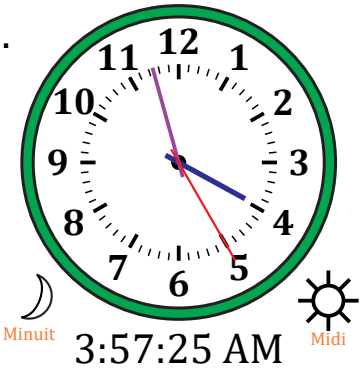

3:57:25 AM

4.
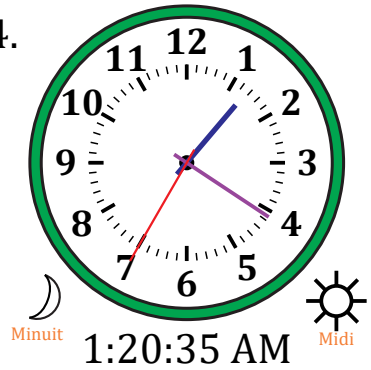

1:20:35 AM

5.
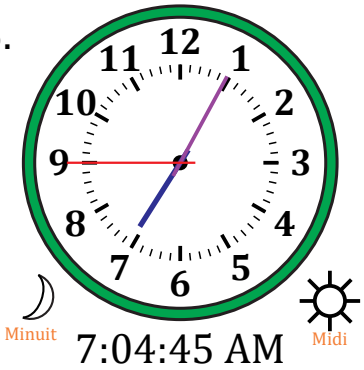

7:04:45 AM

6.
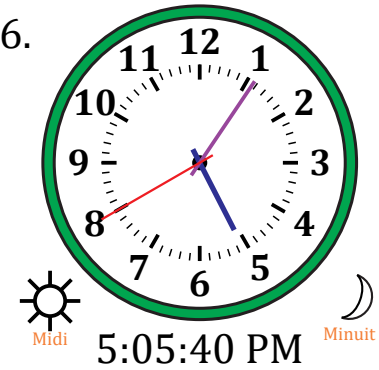

5:05:40 PM

7.
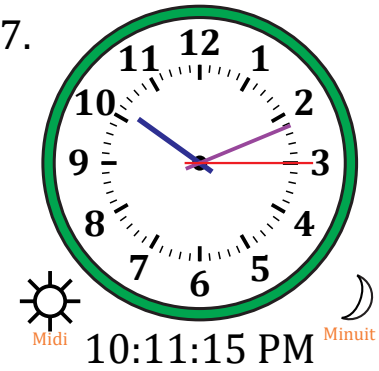

10:11:15 PM

8.
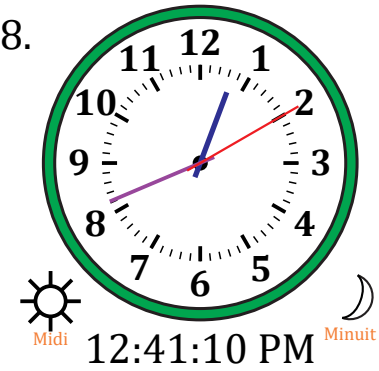

12:41:10 PM

9.
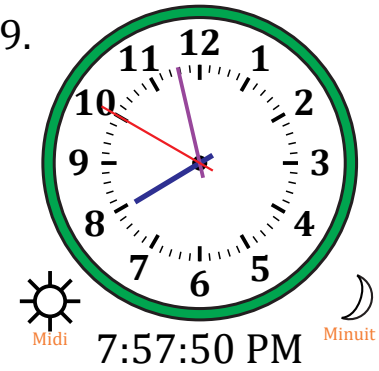

7:57:50 PM

10.
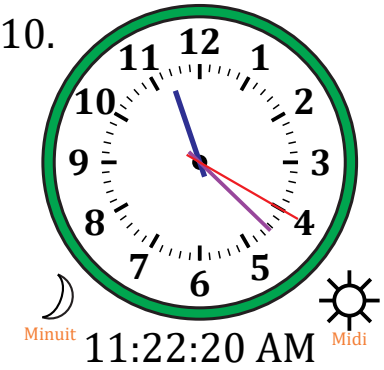

11:22:20 AM

11.
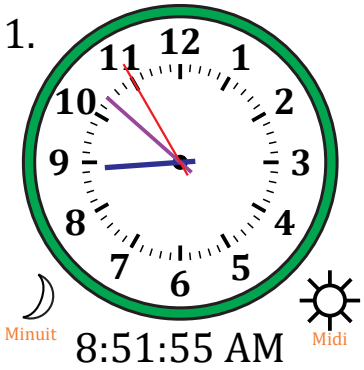

8:51:55 AM

12.
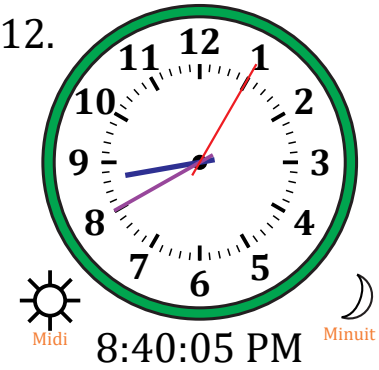

8:40:05 PM