Lecture d'une Horloge Analogique (A)

Nom: _____ Date: _____

Lisez chaque heure et écrivez-la dans l'espace sous l'horloge.

1.
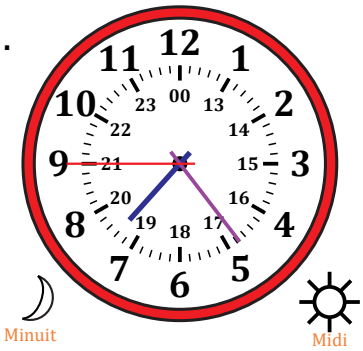

_____

2.
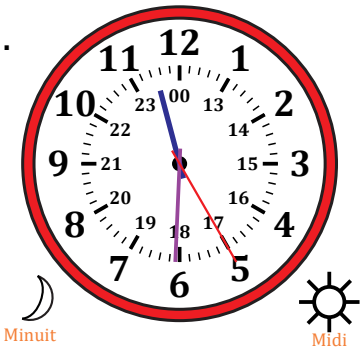

_____

3.
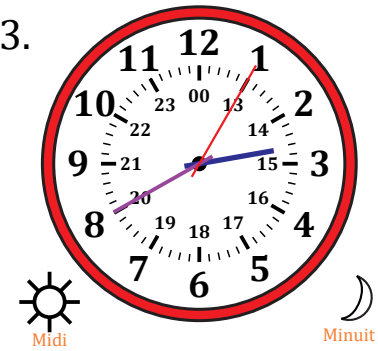

_____

4.
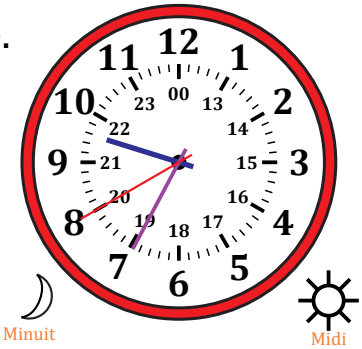

_____

5.
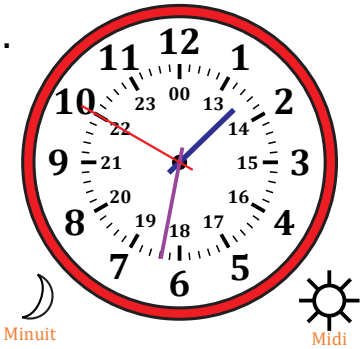

_____

6.
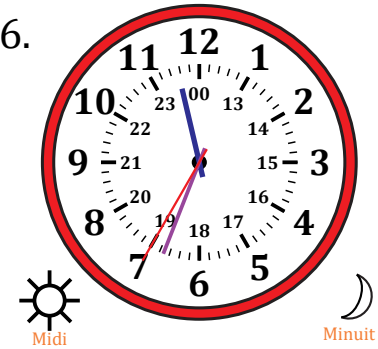

_____

7.
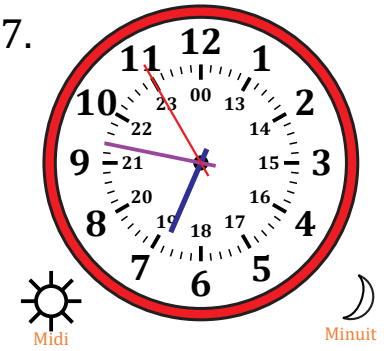

_____

8.
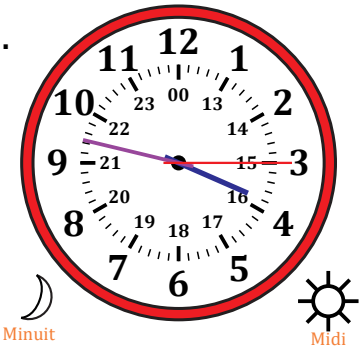

_____

9.
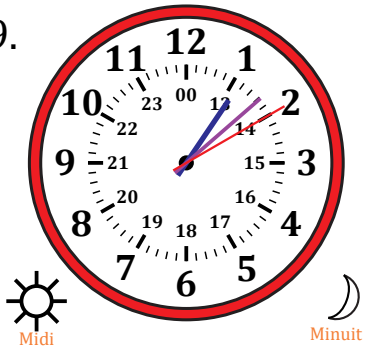

_____

10.
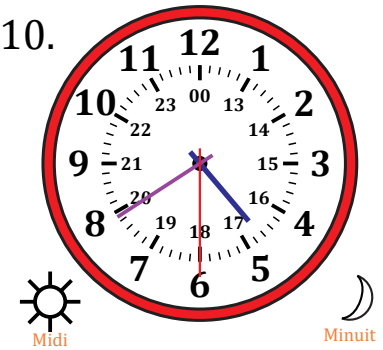

_____

11.
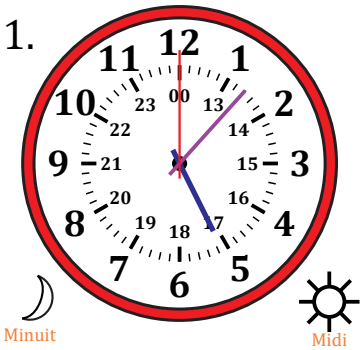

_____

12.
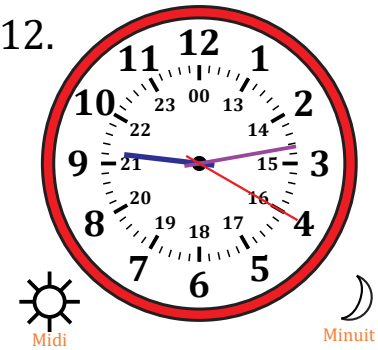

_____

Lecture d'une Horloge Analogique (A) Solutions

Nom: _____ Date: _____

Lisez chaque heure et écrivez-la dans l'espace sous l'horloge.

1. 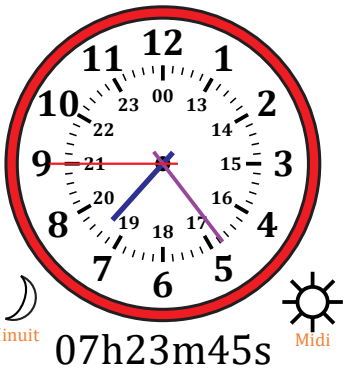

07h23m45s

2. 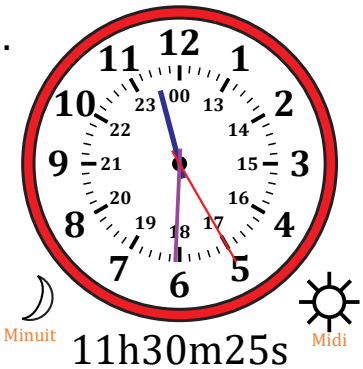

11h30m25s

3. 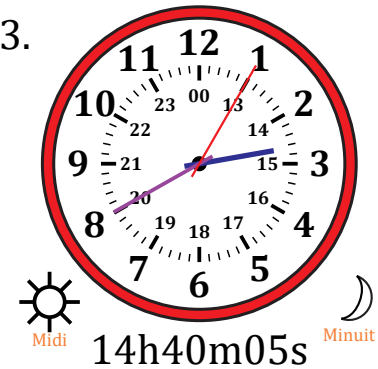

14h40m05s

4. 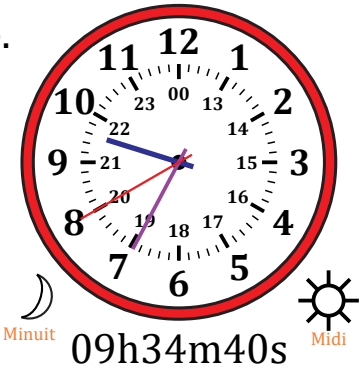

09h34m40s

5. 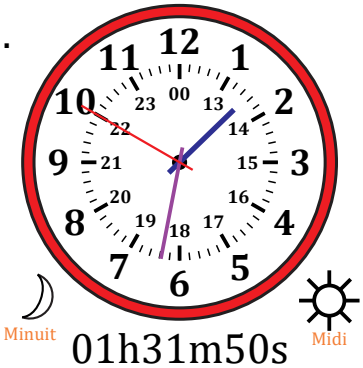

01h31m50s

6. 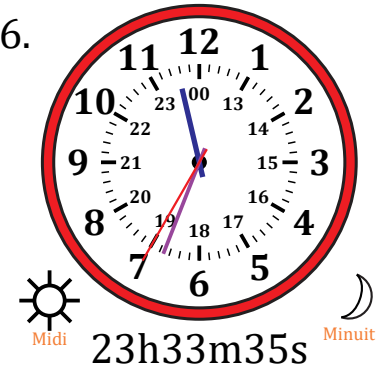

23h33m35s

7. 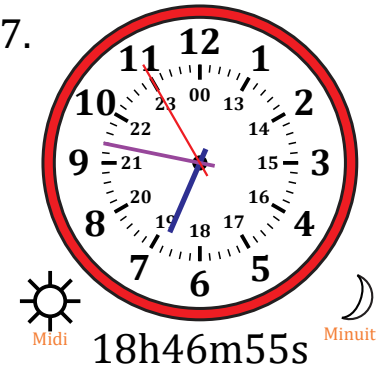

18h46m55s

8. 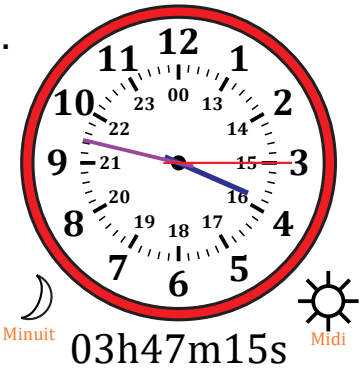

03h47m15s

9. 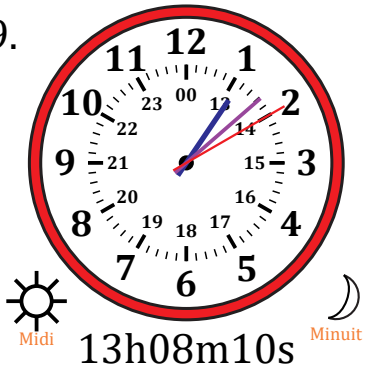

13h08m10s

10. 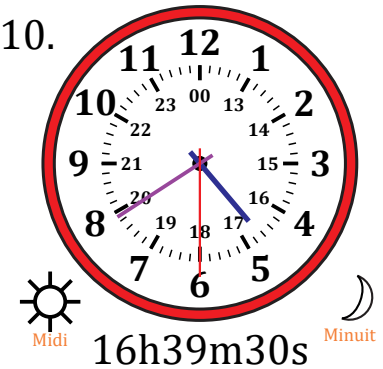

16h39m30s

11. 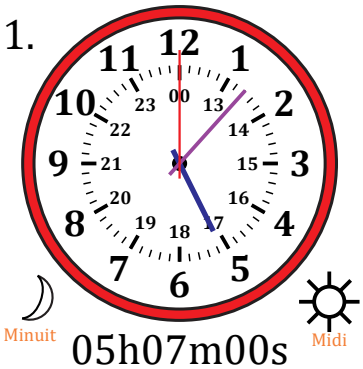

05h07m00s

12. 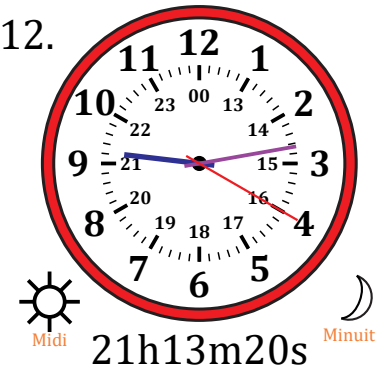

21h13m20s

Lecture d'une Horloge Analogique (B)

Nom: _____ Date: _____

Lisez chaque heure et écrivez-la dans l'espace sous l'horloge.

1.
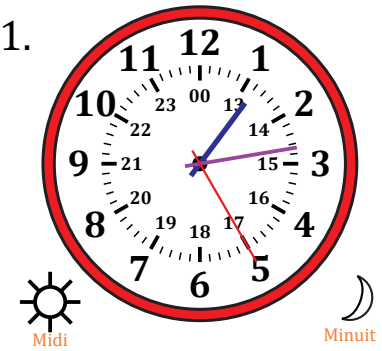

_____

2.
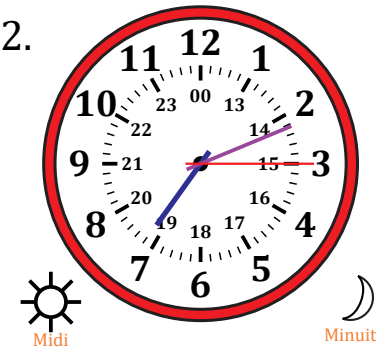

_____

3.
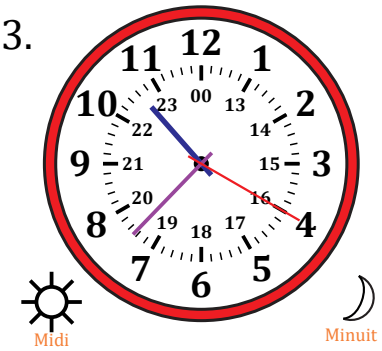

_____

4.
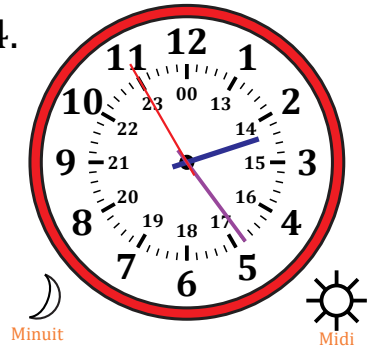

_____

5.
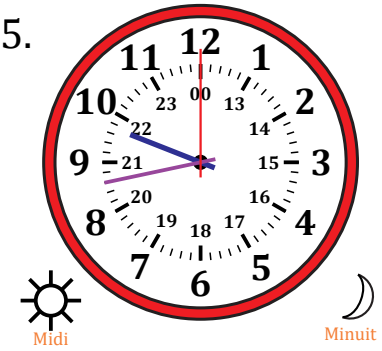

_____

6.
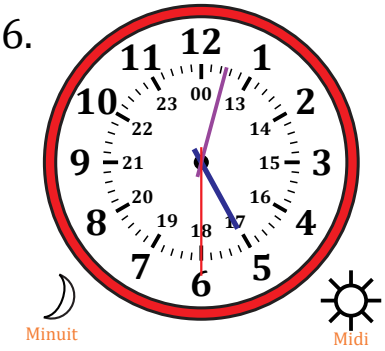

_____

7.
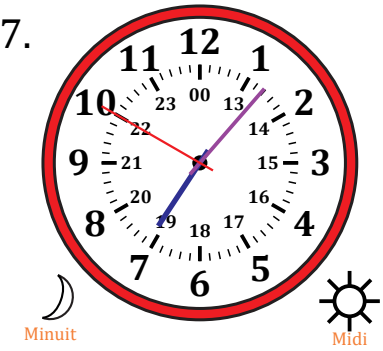

_____

8.
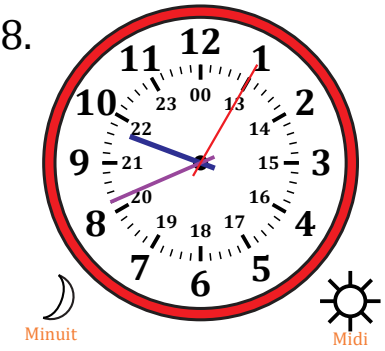

_____

9.
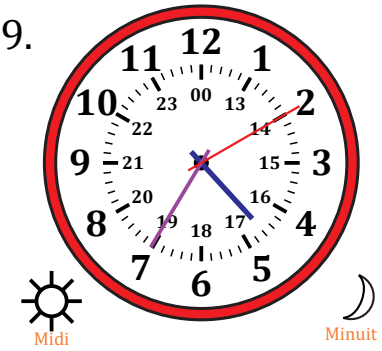

_____

10.
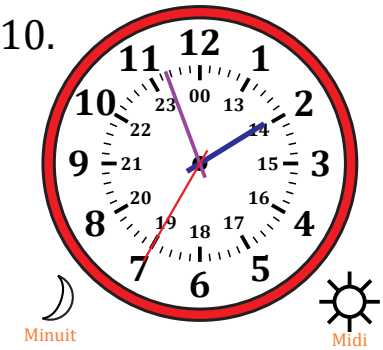

_____

11.
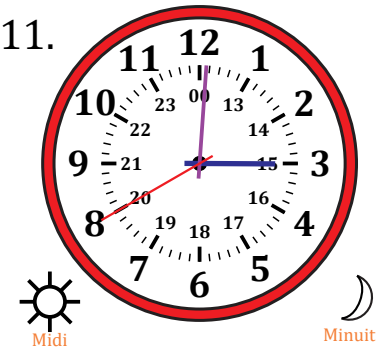

_____

12.
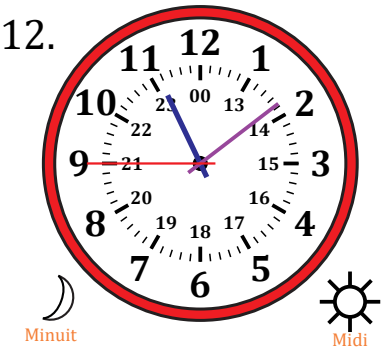

_____

Lecture d'une Horloge Analogique (B) Solutions

Nom: _____ Date: _____

Lisez chaque heure et écrivez-la dans l'espace sous l'horloge.

1. 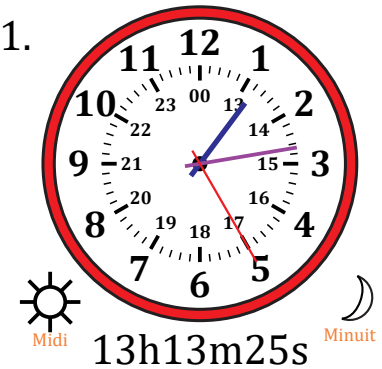

13h13m25s

2. 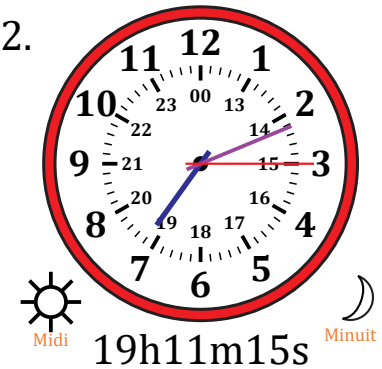

19h11m15s

3. 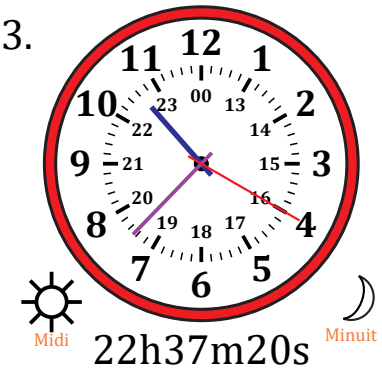

22h37m20s

4. 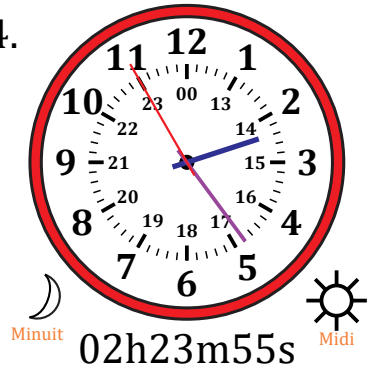

02h23m55s

5. 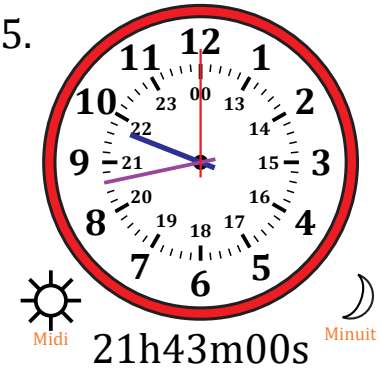

21h43m00s

6. 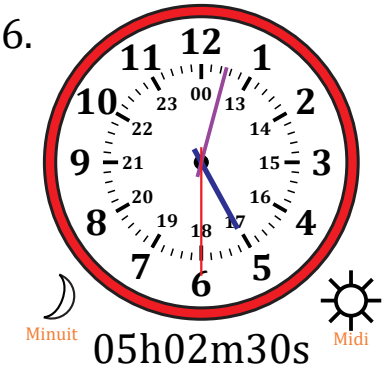

05h02m30s

7. 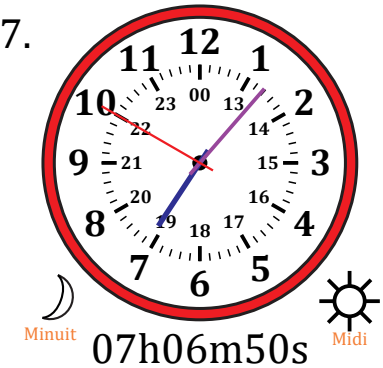

07h06m50s

8. 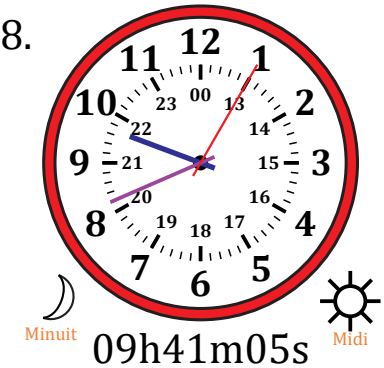

09h41m05s

9. 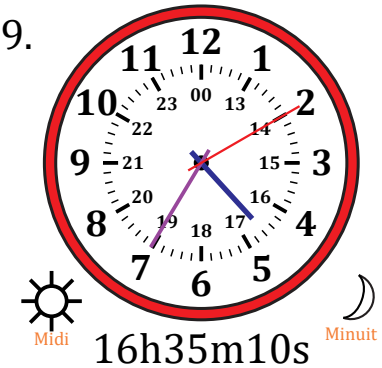

16h35m10s

10. 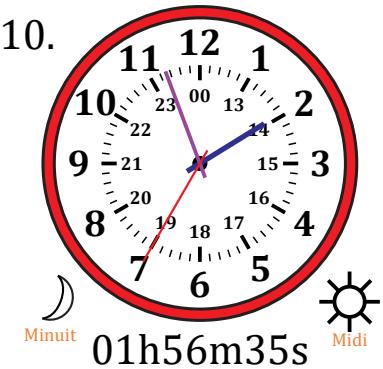

01h56m35s

11. 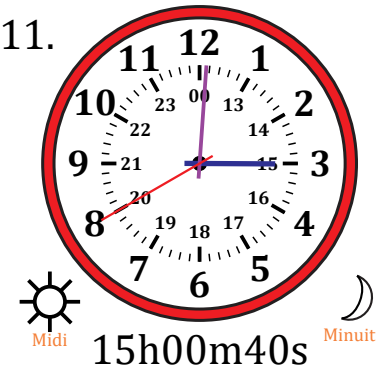

15h00m40s

12. 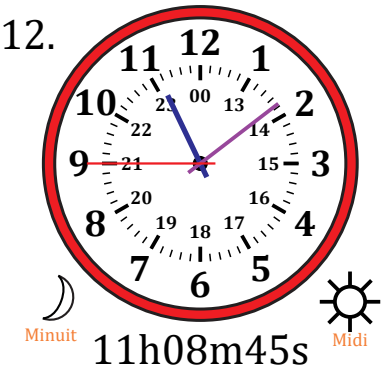

11h08m45s

Lecture d'une Horloge Analogique (C)

Nom: _____ Date: _____

Lisez chaque heure et écrivez-la dans l'espace sous l'horloge.

1.
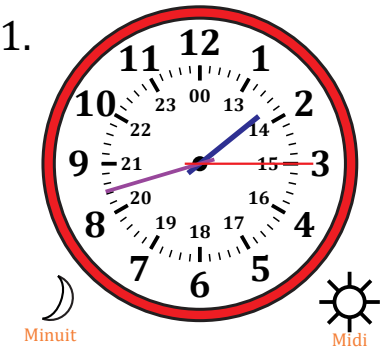

_____

2.
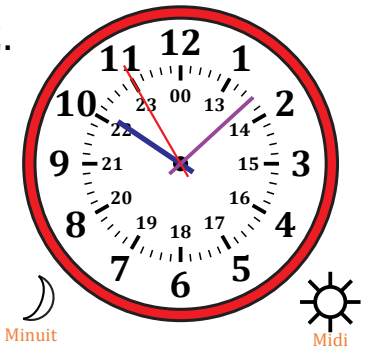

_____

3.
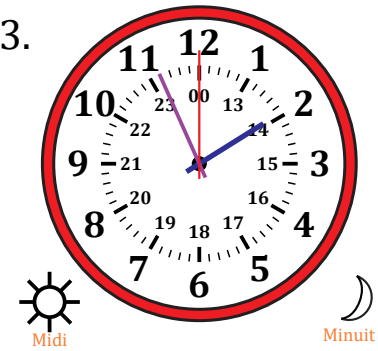

_____

4.
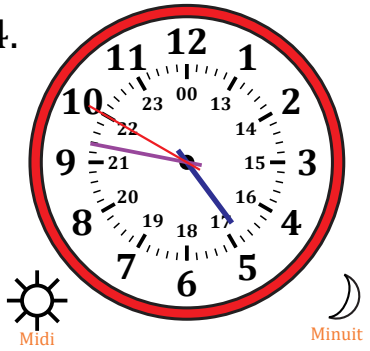

_____

5.
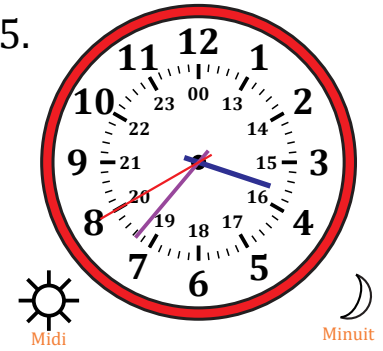

_____

6.
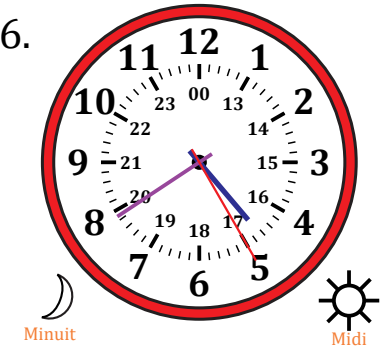

_____

7.
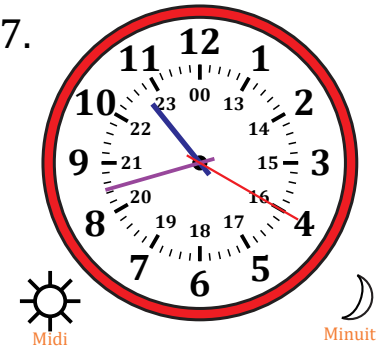

_____

8.
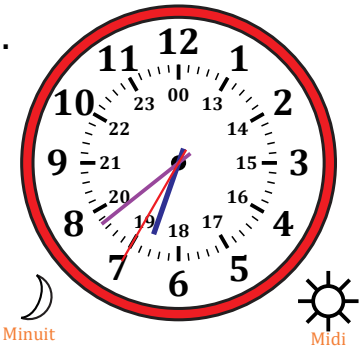

_____

9.
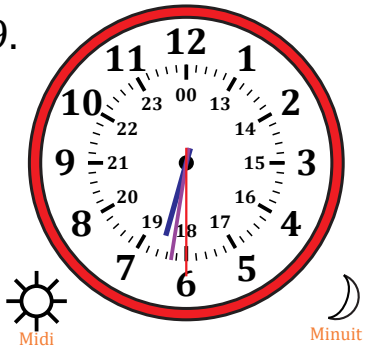

_____

10.
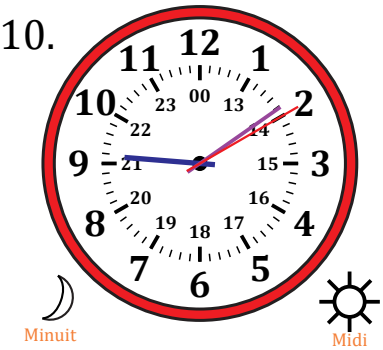

_____

11.
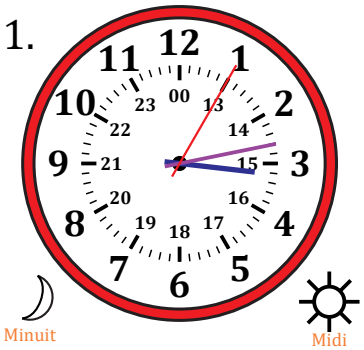

_____

12.
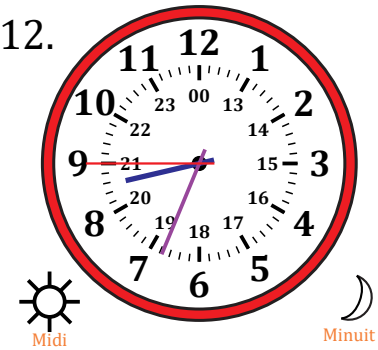

_____

Lecture d'une Horloge Analogique (C) Solutions

Nom: _____ Date: _____

Lisez chaque heure et écrivez-la dans l'espace sous l'horloge.

1. 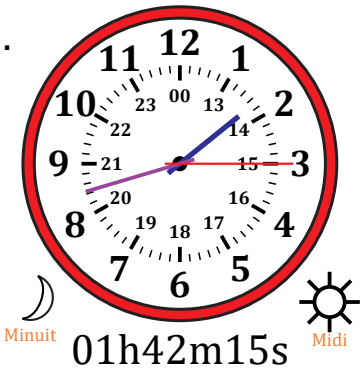

01h42m15s

2. 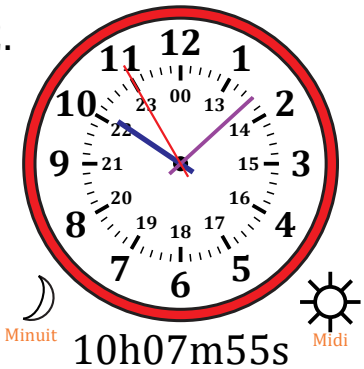

10h07m55s

3. 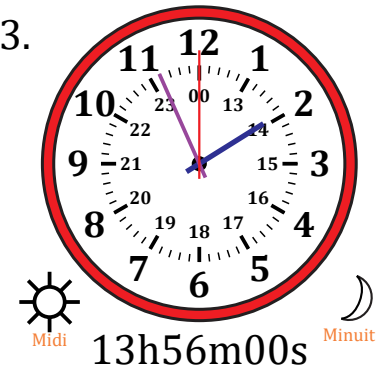

13h56m00s

4. 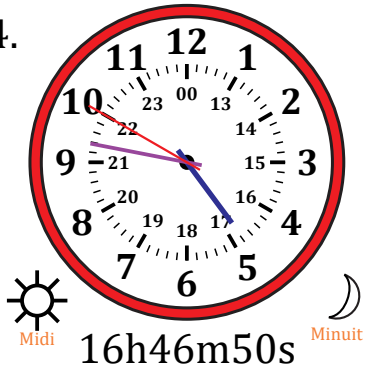

16h46m50s

5. 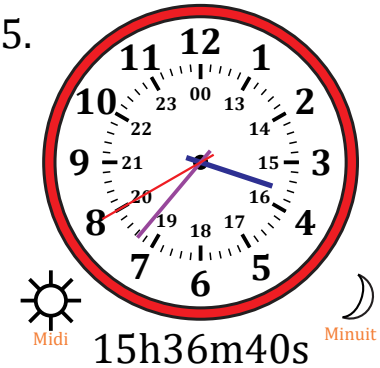

15h36m40s

6. 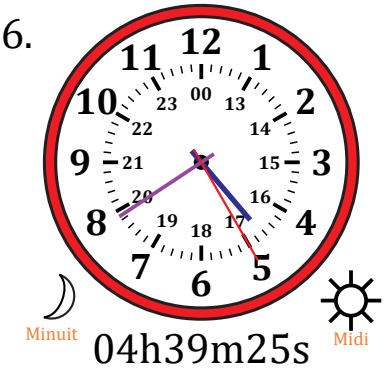

04h39m25s

7. 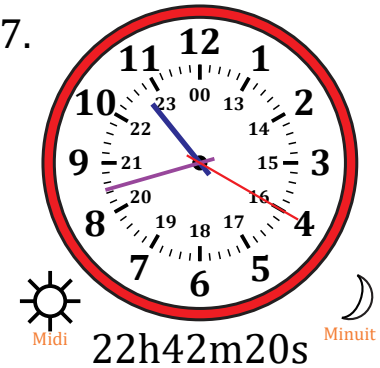

22h42m20s

8. 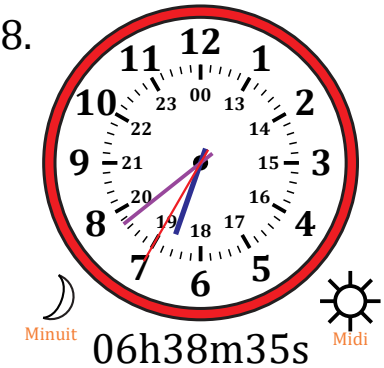

06h38m35s

9. 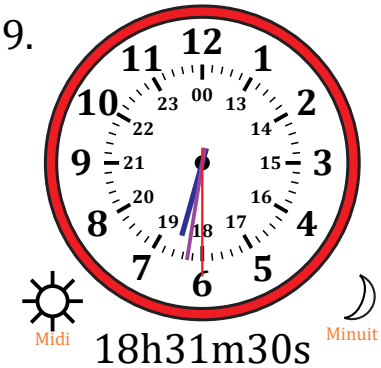

18h31m30s

10. 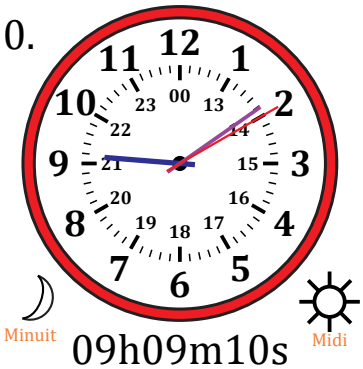

09h09m10s

11. 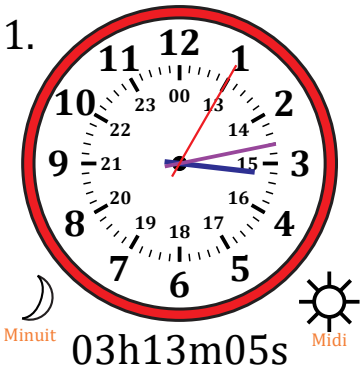

03h13m05s

12. 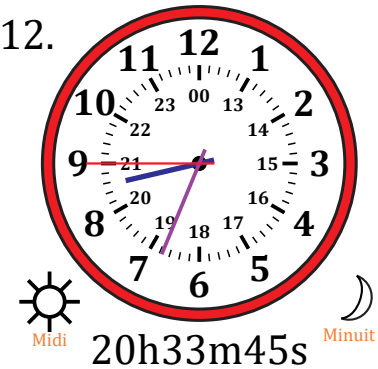

20h33m45s

Lecture d'une Horloge Analogique (D)

Nom: _____ Date: _____

Lisez chaque heure et écrivez-la dans l'espace sous l'horloge.

1.
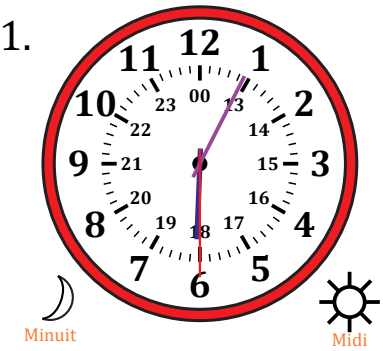

_____

2.
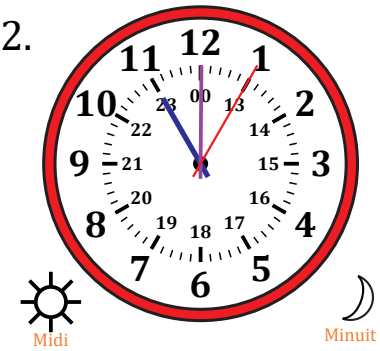

_____

3.
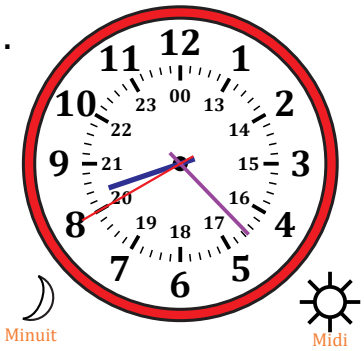

_____

4.
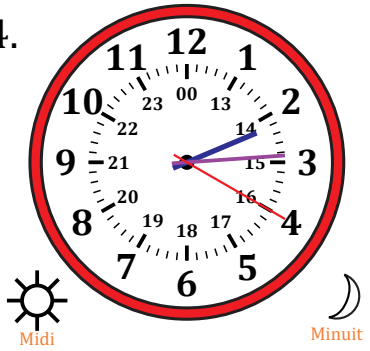

_____

5.
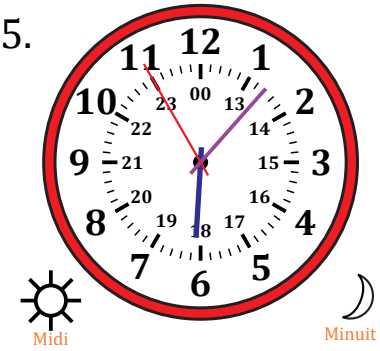

_____

6.
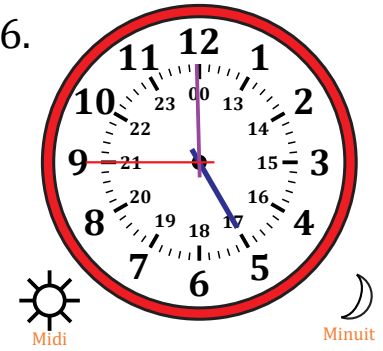

_____

7.
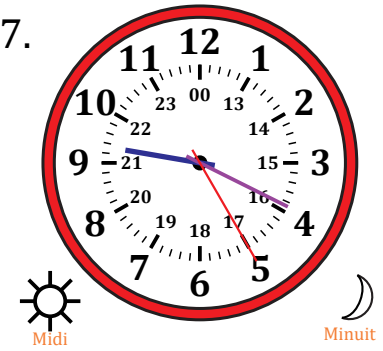

_____

8.
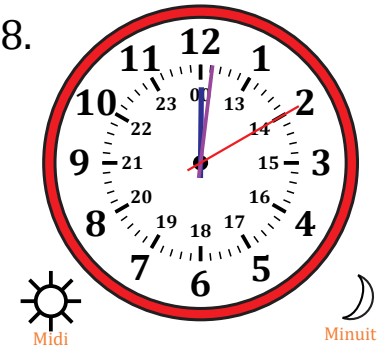

_____

9.
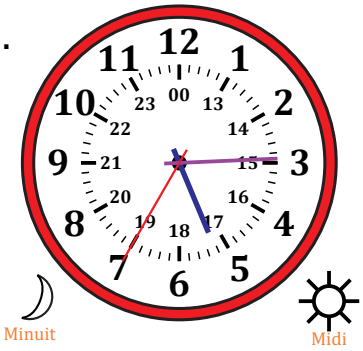

_____

10.
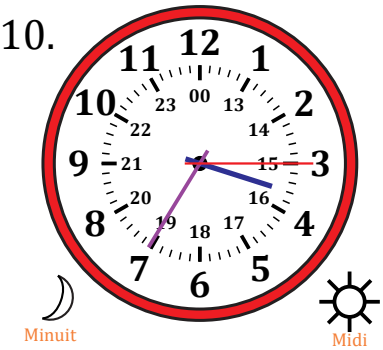

_____

11.
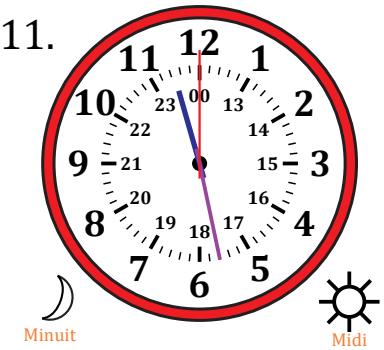

_____

12.
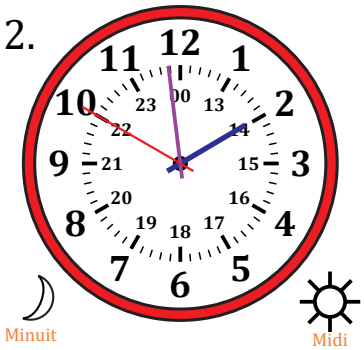

_____

Lecture d'une Horloge Analogique (D) Solutions

Nom: _____ Date: _____

Lisez chaque heure et écrivez-la dans l'espace sous l'horloge.

1. 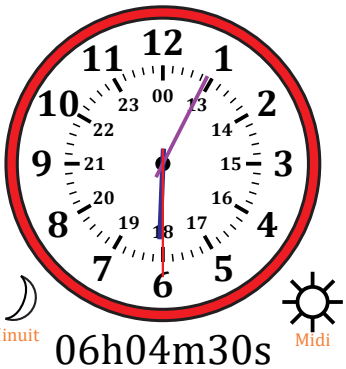

06h04m30s

2. 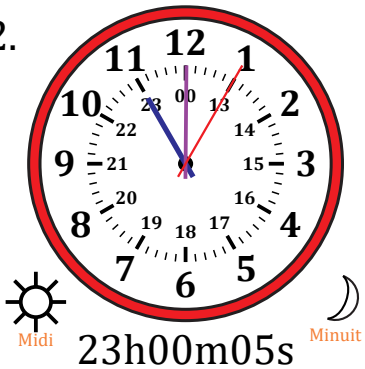

23h00m05s

3. 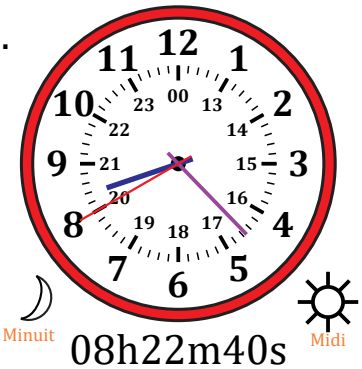

08h22m40s

4. 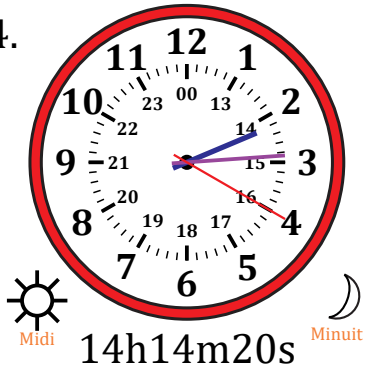

14h14m20s

5. 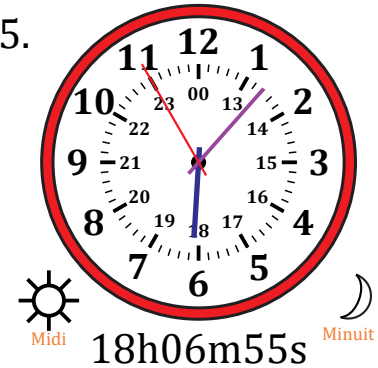

18h06m55s

6. 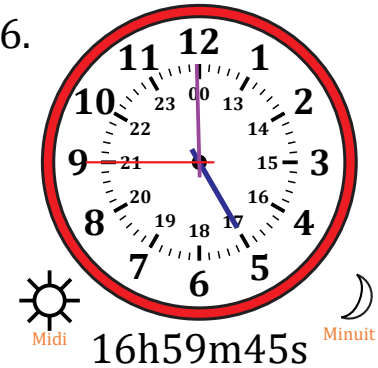

16h59m45s

7. 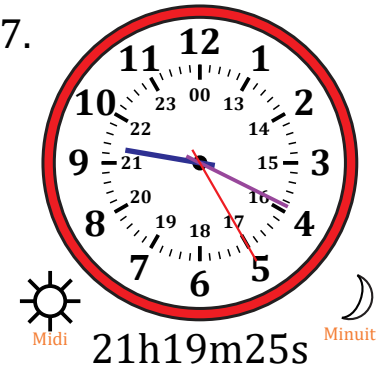

21h19m25s

8. 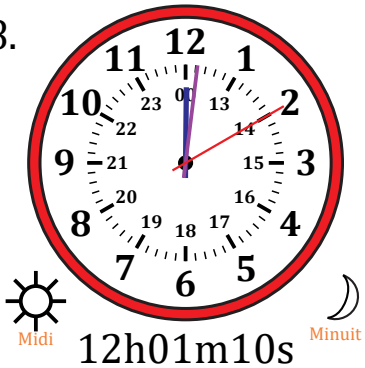

12h01m10s

9. 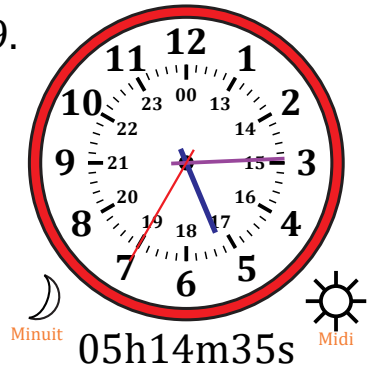

05h14m35s

10. 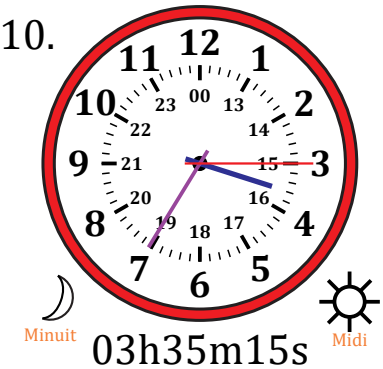

03h35m15s

11. 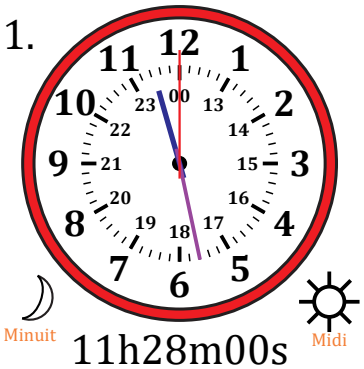

11h28m00s

12. 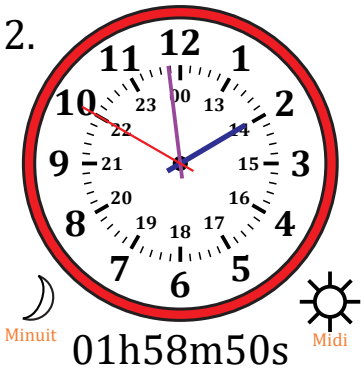

01h58m50s

Lecture d'une Horloge Analogique (E)

Nom: _____ Date: _____

Lisez chaque heure et écrivez-la dans l'espace sous l'horloge.

1.
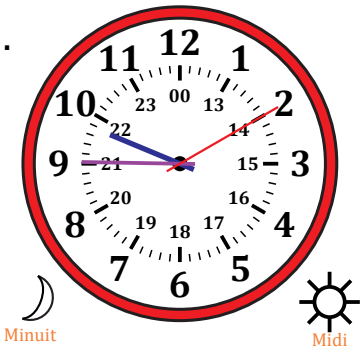

_____

2.
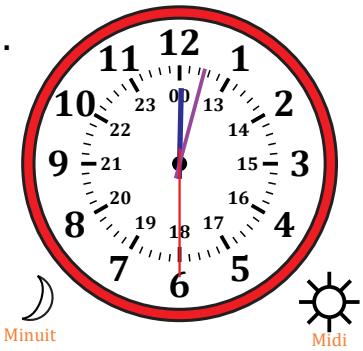

_____

3.
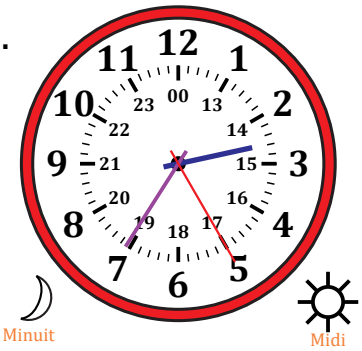

_____

4.
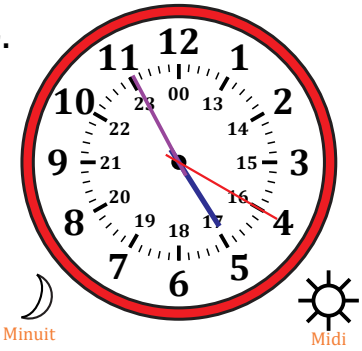

_____

5.
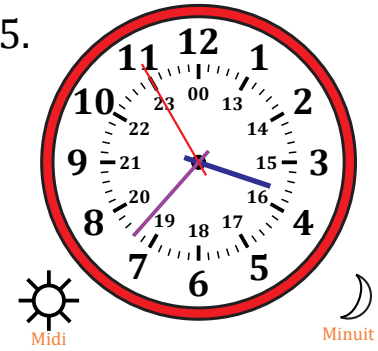

_____

6.
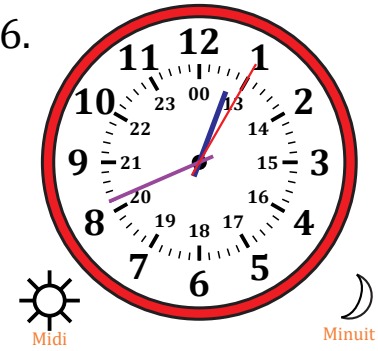

_____

7.
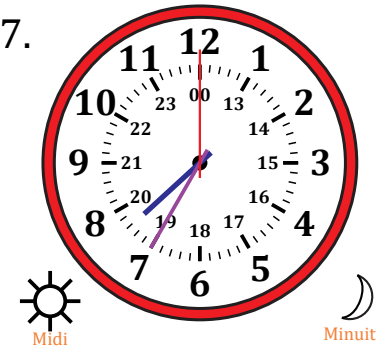

_____

8.
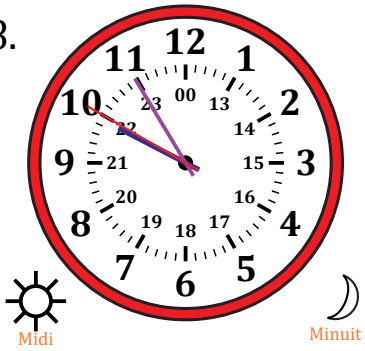

_____

9.
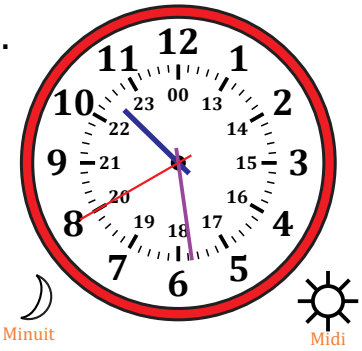

_____

10.
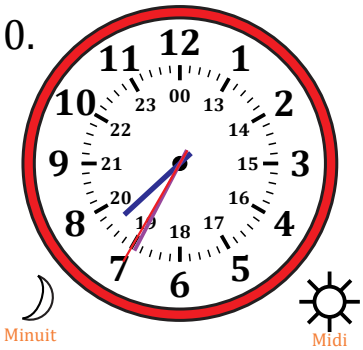

_____

11.
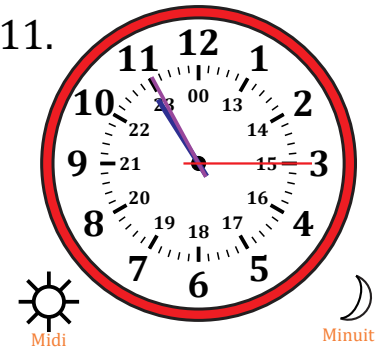

_____

12.
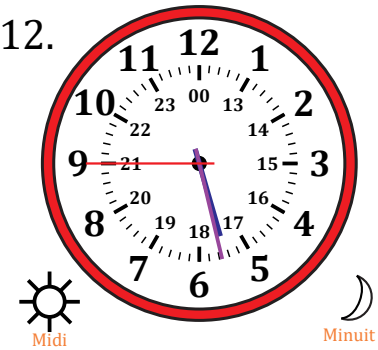

_____

Lecture d'une Horloge Analogique (E) Solutions

Nom: _____ Date: _____

Lisez chaque heure et écrivez-la dans l'espace sous l'horloge.

1. 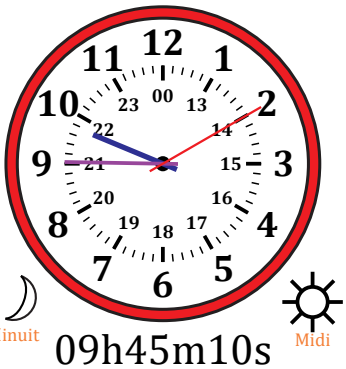

09h45m10s

2. 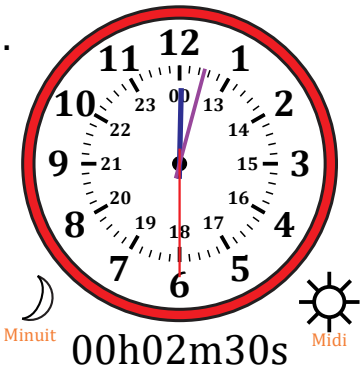

00h02m30s

3. 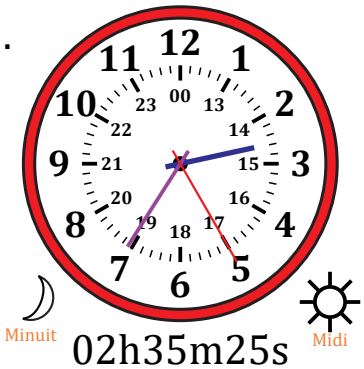

02h35m25s

4. 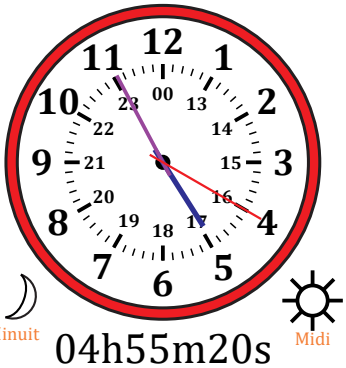

04h55m20s

5. 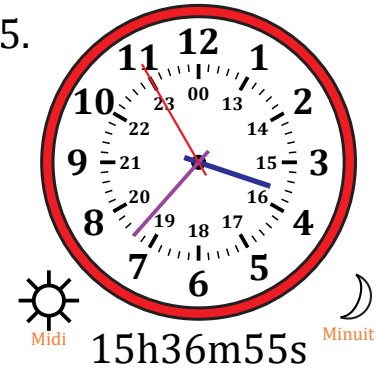

15h36m55s

6. 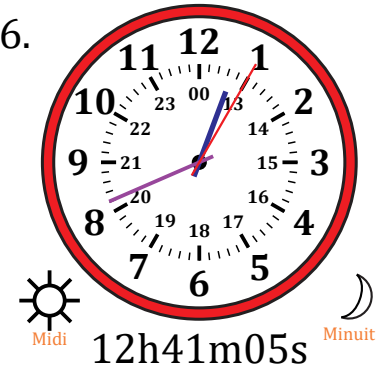

12h41m05s

7. 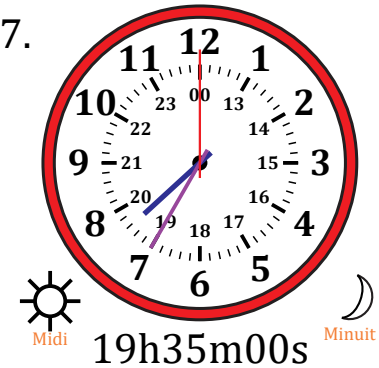

19h35m00s

8. 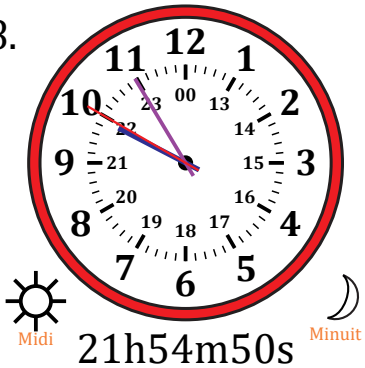

21h54m50s

9. 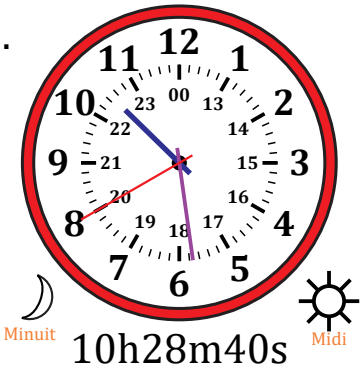

10h28m40s

10. 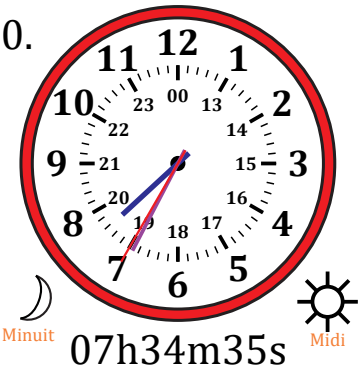

07h34m35s

11. 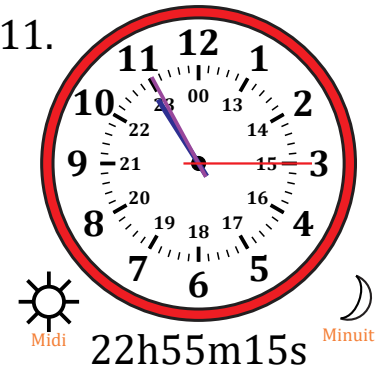

22h55m15s

12. 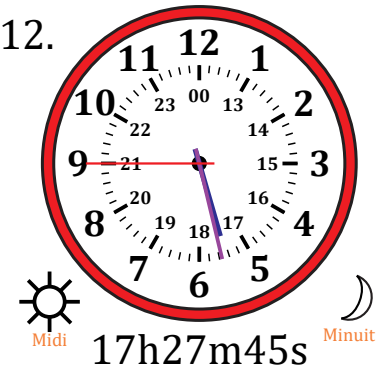

17h27m45s

Lecture d'une Horloge Analogique (F)

Nom: _____ Date: _____

Lisez chaque heure et écrivez-la dans l'espace sous l'horloge.

1.
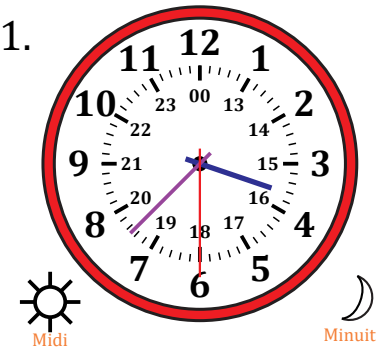

_____

2.
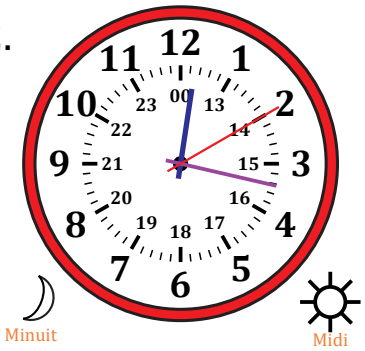

_____

3.
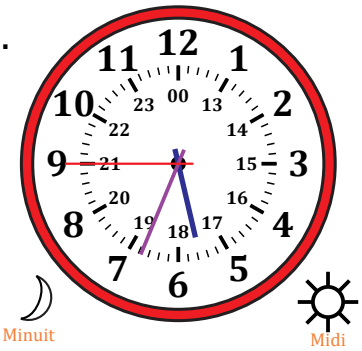

_____

4.
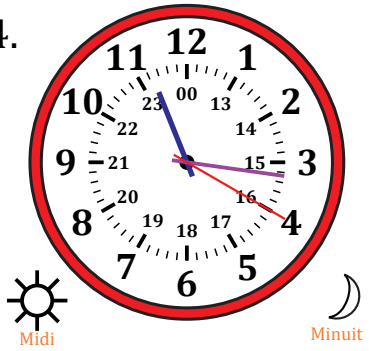

_____

5.
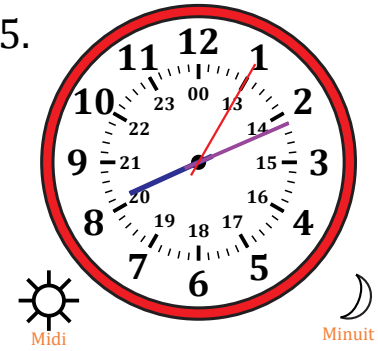

_____

6.
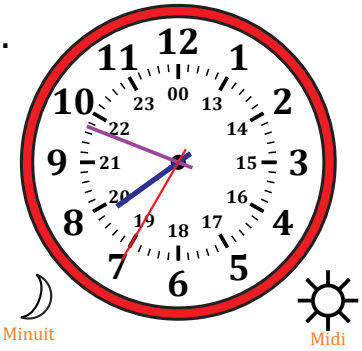

_____

7.
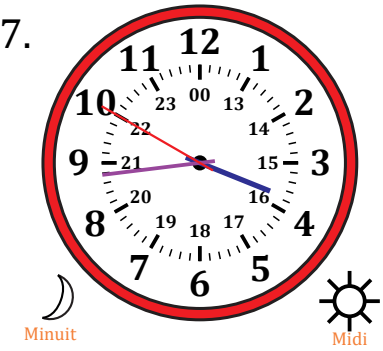

_____

8.
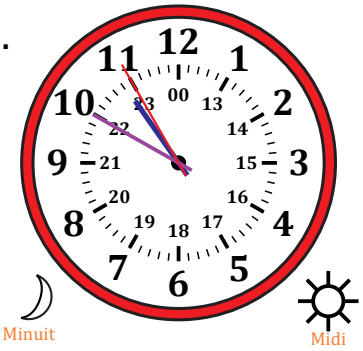

_____

9.
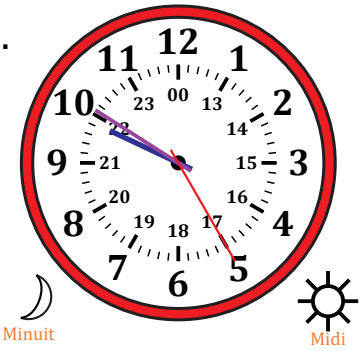

_____

10.
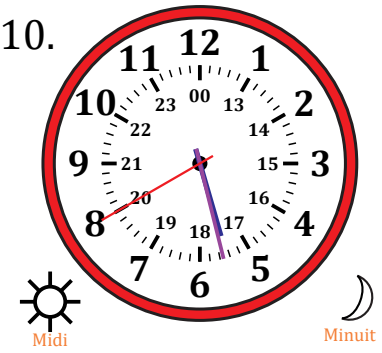

_____

11.
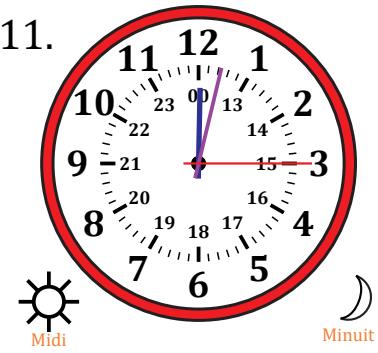

_____

12.
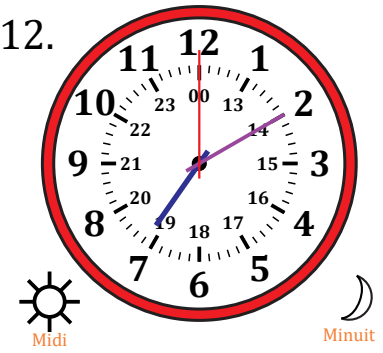

_____

Lecture d'une Horloge Analogique (F) Solutions

Nom: _____ Date: _____

Lisez chaque heure et écrivez-la dans l'espace sous l'horloge.

1. 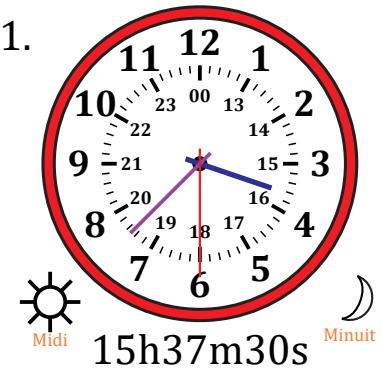

15h37m30s

2. 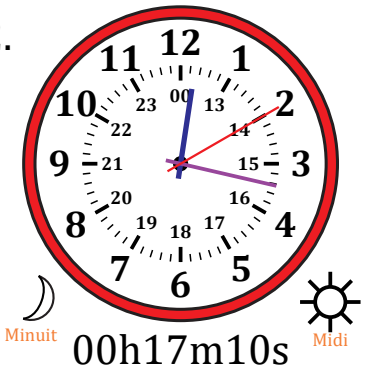

00h17m10s

3. 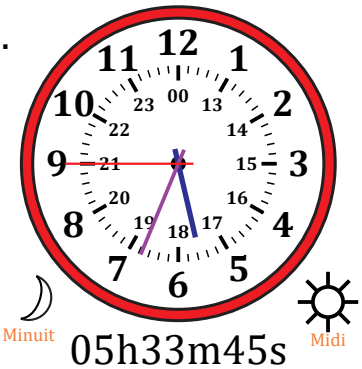

05h33m45s

4. 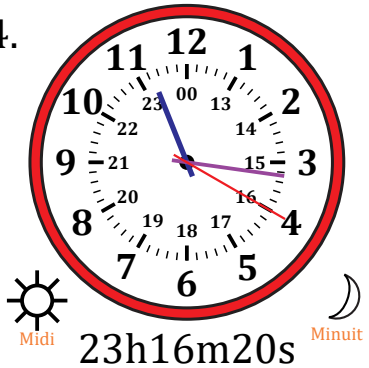

23h16m20s

5. 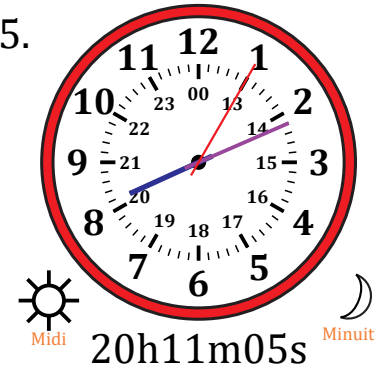

20h11m05s

6. 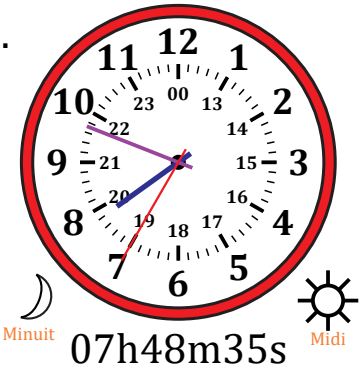

07h48m35s

7. 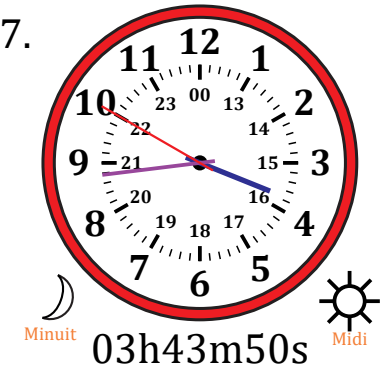

03h43m50s

8. 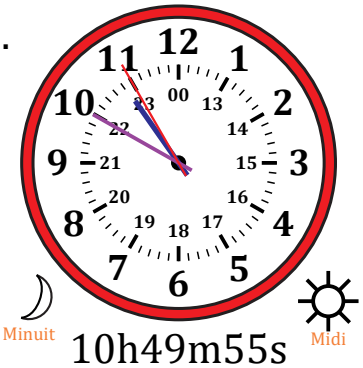

10h49m55s

9. 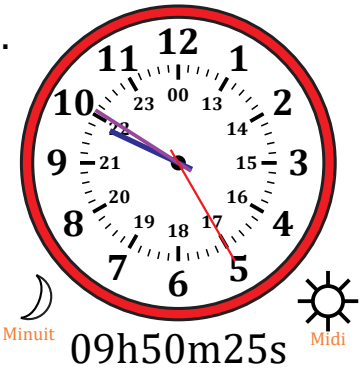

09h50m25s

10. 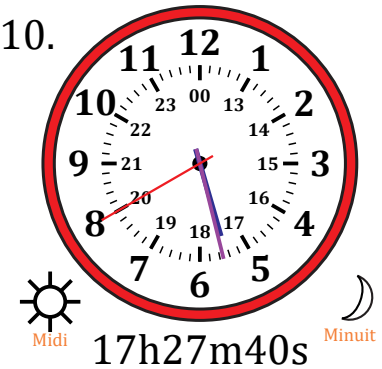

17h27m40s

11. 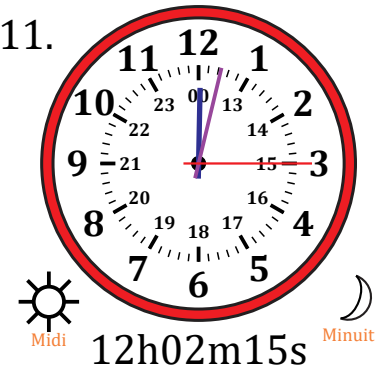

12h02m15s

12. 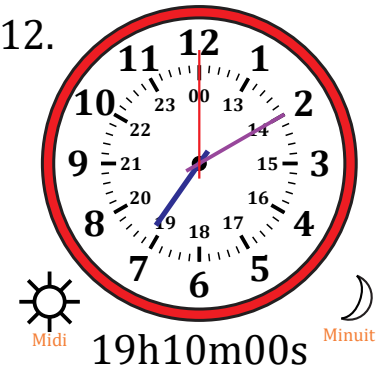

19h10m00s

Lecture d'une Horloge Analogique (G)

Nom: _____ Date: _____

Lisez chaque heure et écrivez-la dans l'espace sous l'horloge.

1.
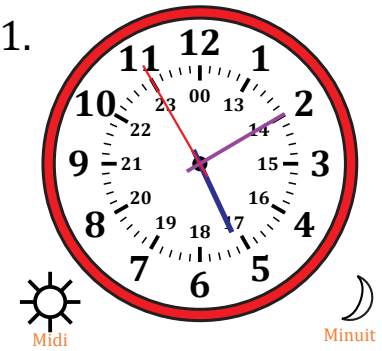

_____

2.
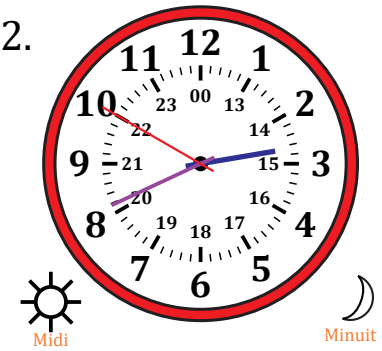

_____

3.
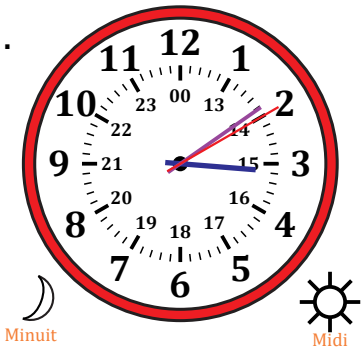

_____

4.
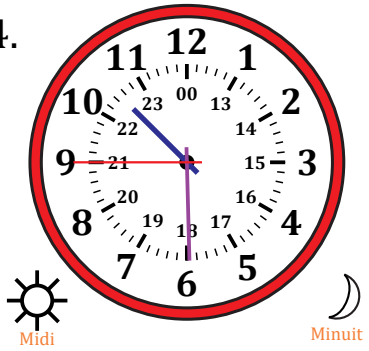

_____

5.
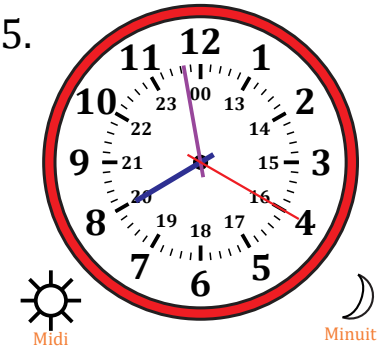

_____

6.
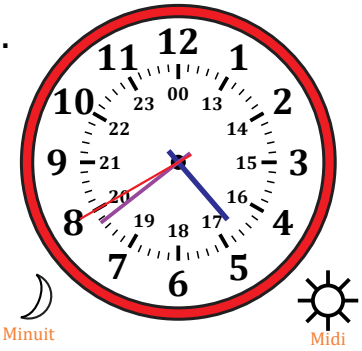

_____

7.
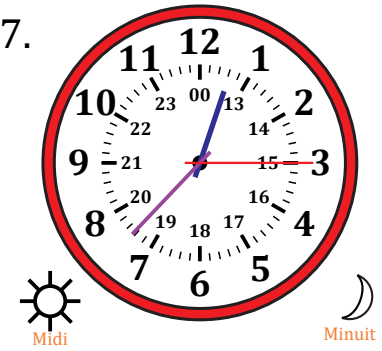

_____

8.
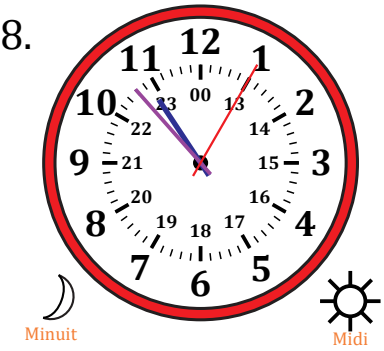

_____

9.
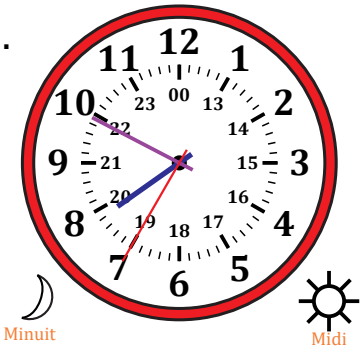

_____

10.
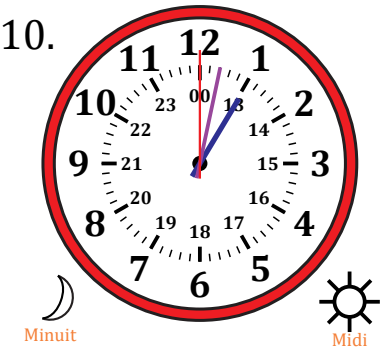

_____

11.
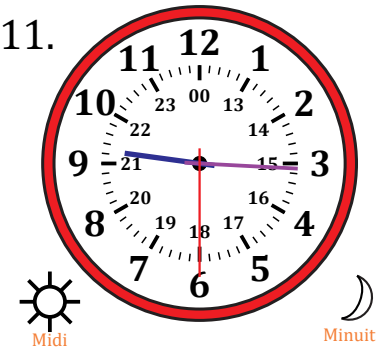

_____

12.
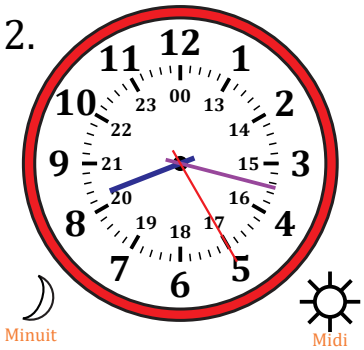

_____

Lecture d'une Horloge Analogique (G) Solutions

Nom: _____ Date: _____

Lisez chaque heure et écrivez-la dans l'espace sous l'horloge.

1. 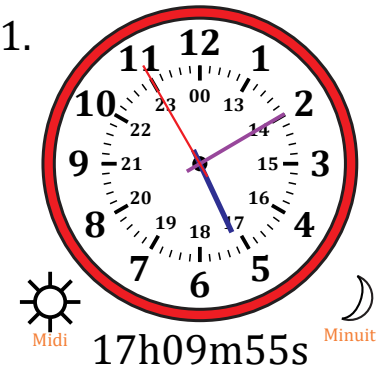

17h09m55s

2. 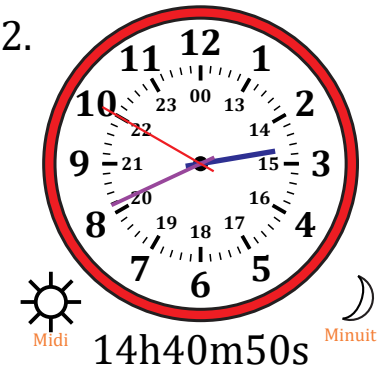

14h40m50s

3. 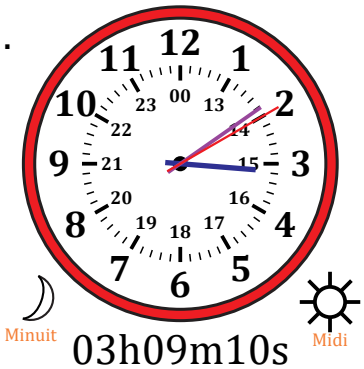

03h09m10s

4. 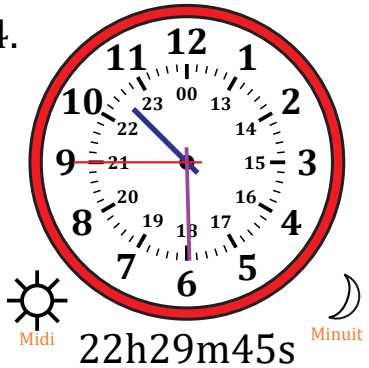

22h29m45s

5. 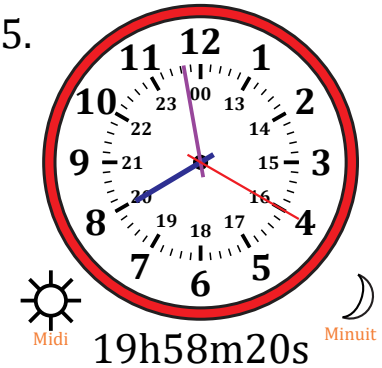

19h58m20s

6. 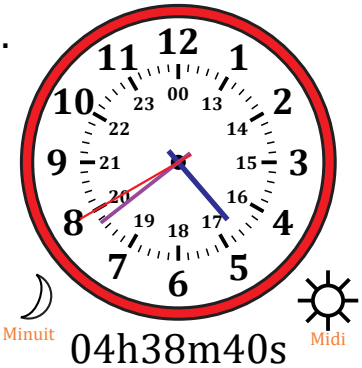

04h38m40s

7. 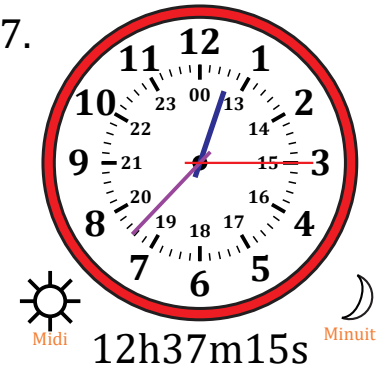

12h37m15s

8. 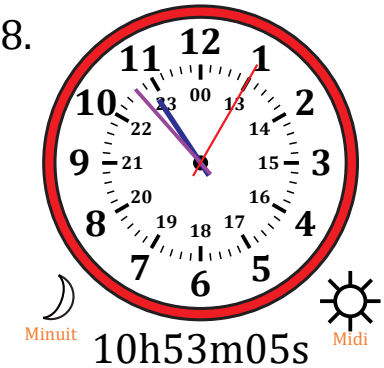

10h53m05s

9. 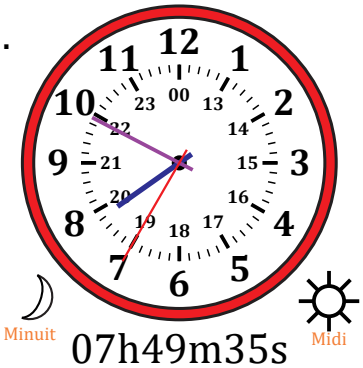

07h49m35s

10. 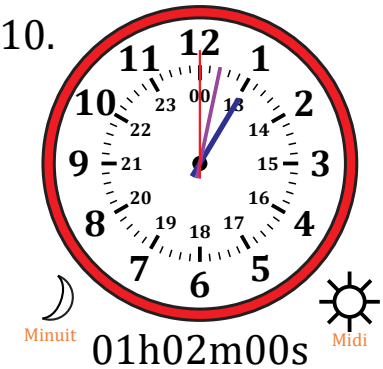

01h02m00s

11. 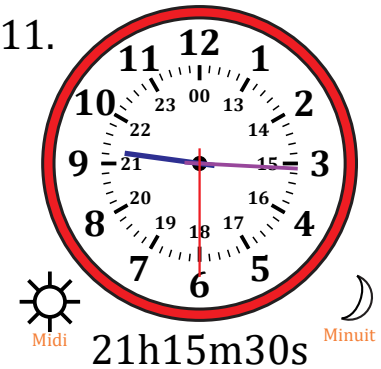

21h15m30s

12. 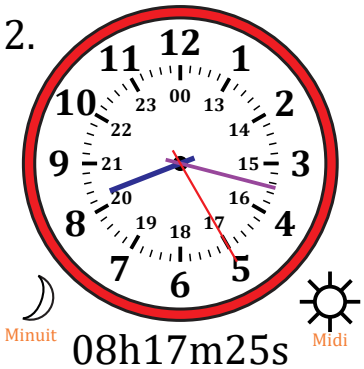

08h17m25s

Lecture d'une Horloge Analogique (H)

Nom: _____ Date: _____

Lisez chaque heure et écrivez-la dans l'espace sous l'horloge.

1.
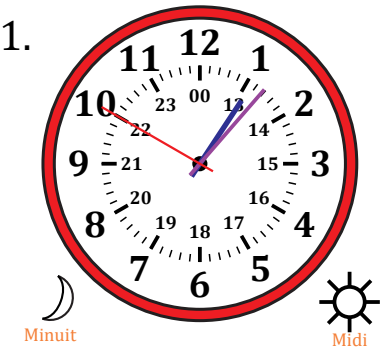

_____

2.
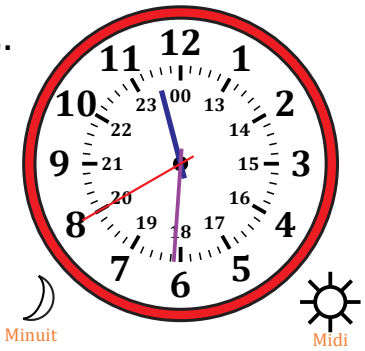

_____

3.
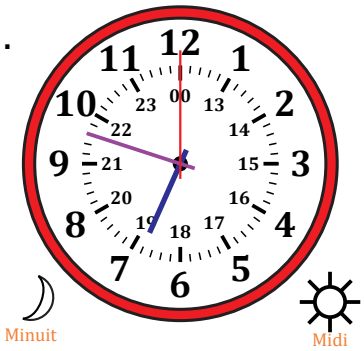

_____

4.
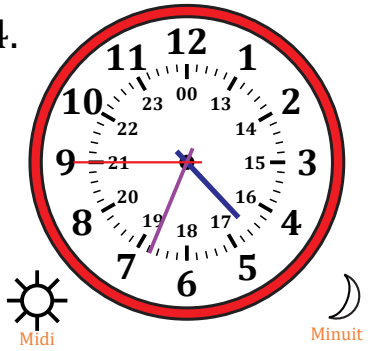

_____

5.
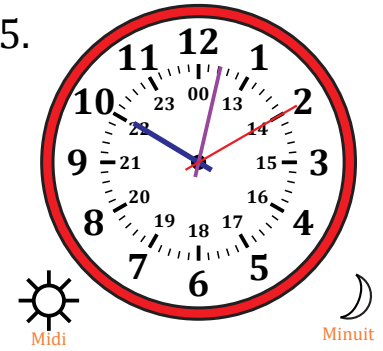

_____

6.
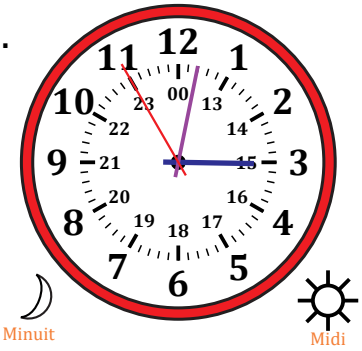

_____

7.
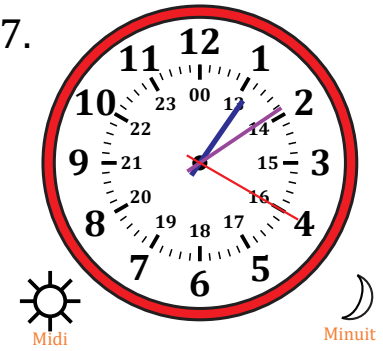

_____

8.
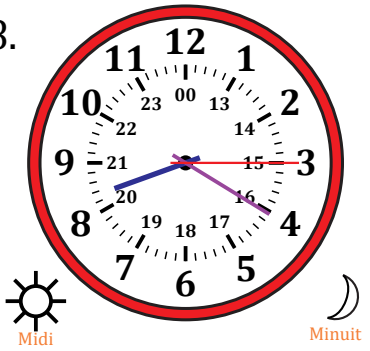

_____

9.
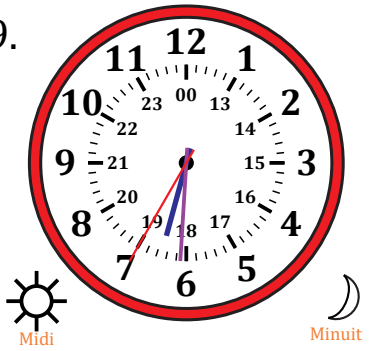

_____

10.
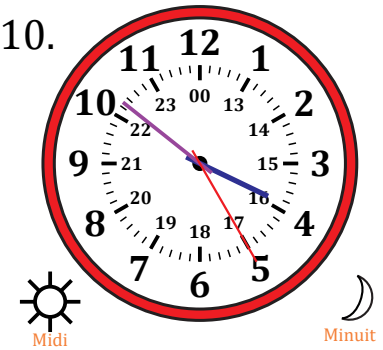

_____

11.
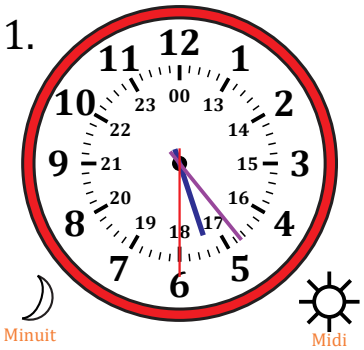

_____

12.
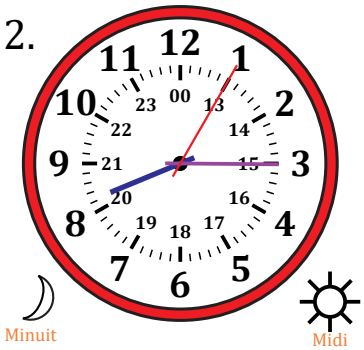

_____

Lecture d'une Horloge Analogique (H) Solutions

Nom: _____ Date: _____

Lisez chaque heure et écrivez-la dans l'espace sous l'horloge.

1. 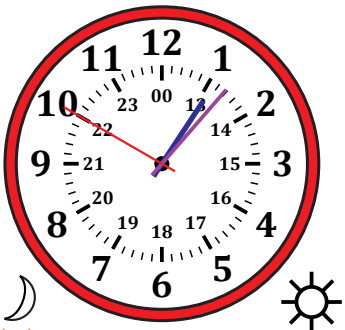

01h06m50s

2. 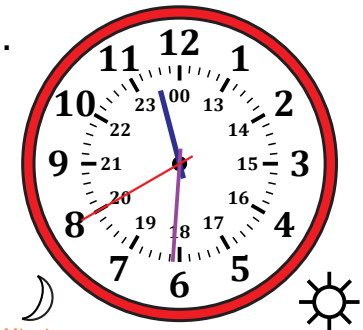

11h30m40s

3. 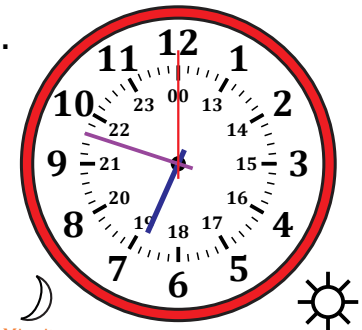

06h48m00s

4. 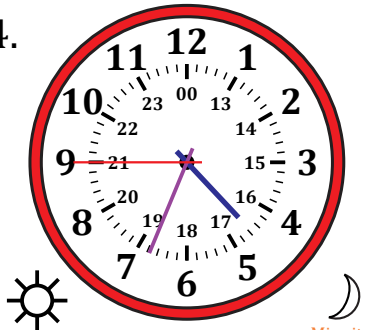

16h33m45s

5. 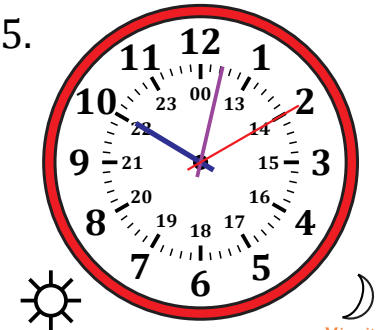

22h02m10s

6. 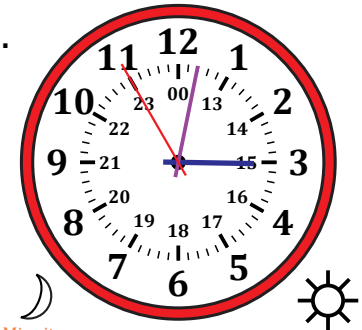

03h01m55s

7. 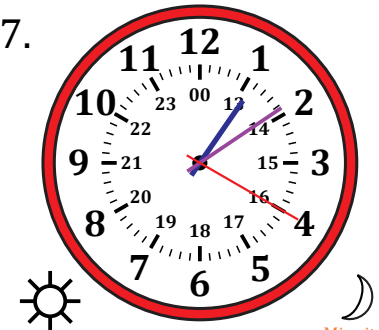

13h09m20s

8. 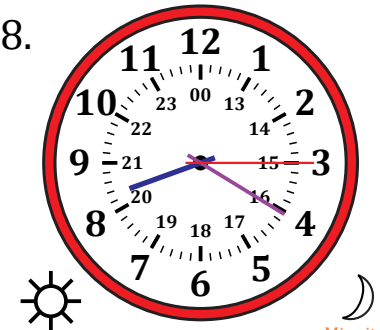

20h20m15s

9. 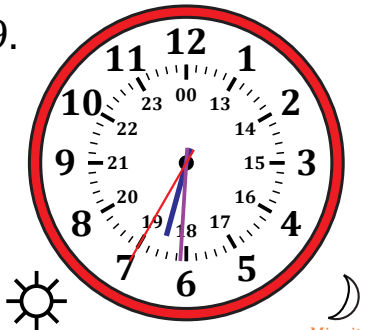

18h30m35s

10. 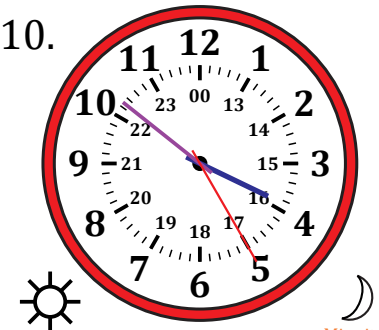

15h51m25s

11. 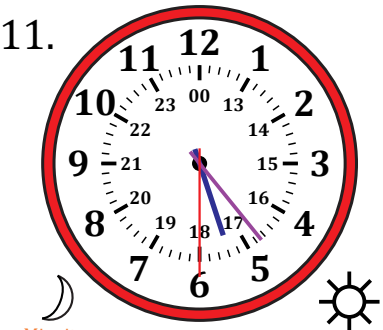

05h23m30s

12. 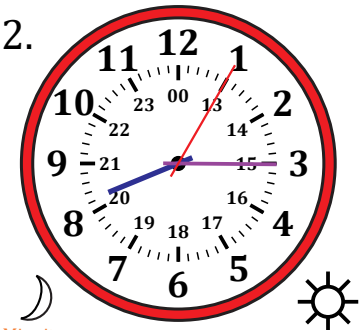

08h15m05s

Lecture d'une Horloge Analogique (I)

Nom: _____ Date: _____

Lisez chaque heure et écrivez-la dans l'espace sous l'horloge.

1.
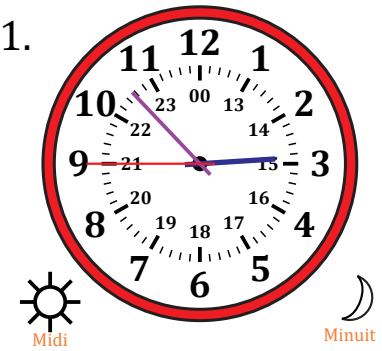

_____

2.
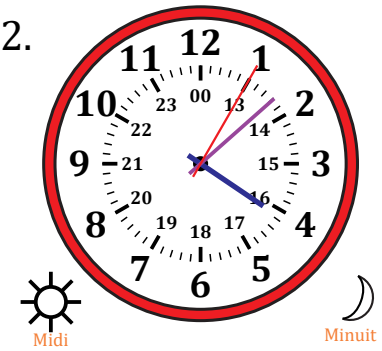

_____

3.
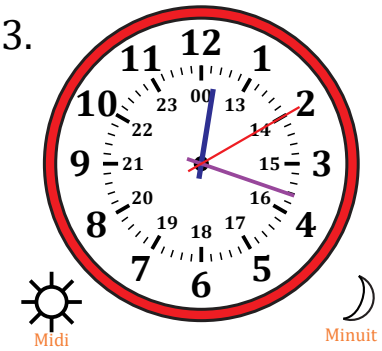

_____

4.
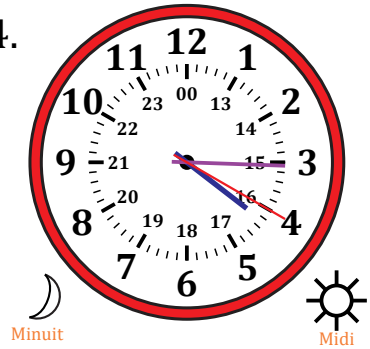

_____

5.
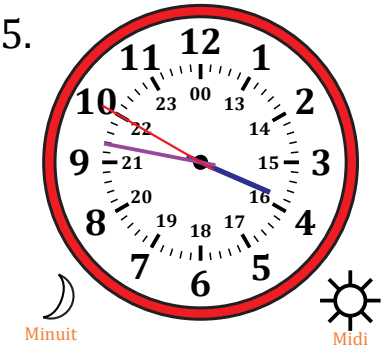

_____

6.
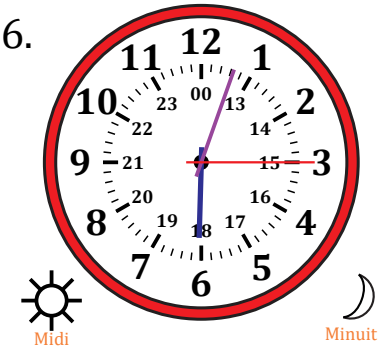

_____

7.
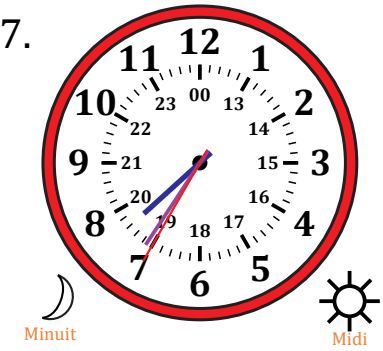

_____

8.
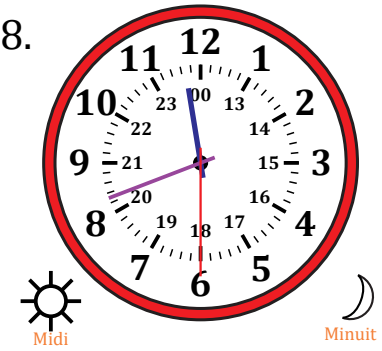

_____

9.
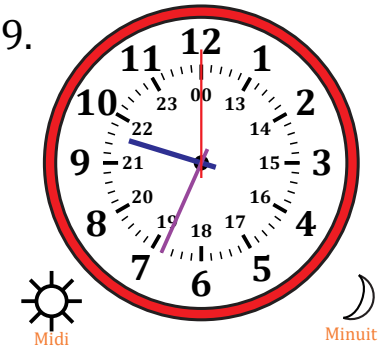

_____

10.
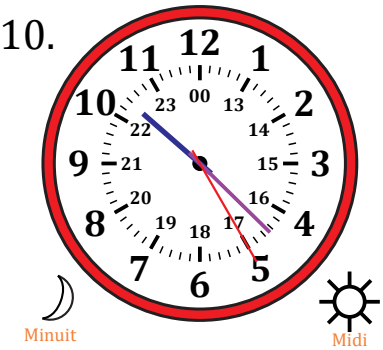

_____

11.
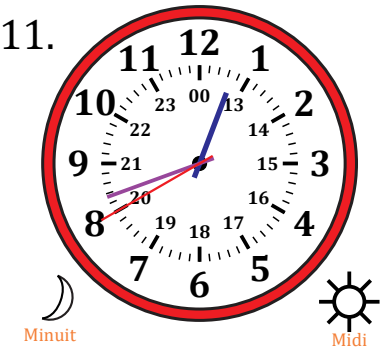

_____

12.
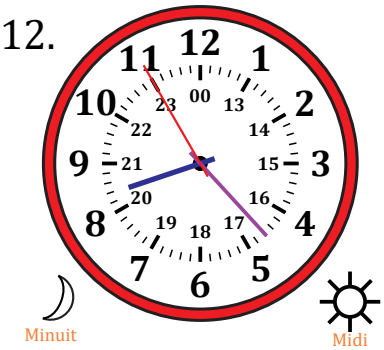

_____

Lecture d'une Horloge Analogique (I) Solutions

Nom: _____ Date: _____

Lisez chaque heure et écrivez-la dans l'espace sous l'horloge.

1. 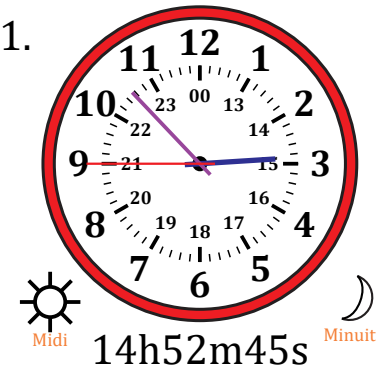

14h52m45s

2. 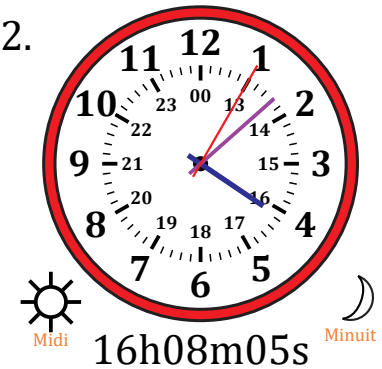

16h08m05s

3. 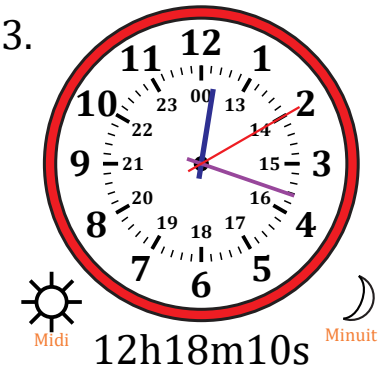

12h18m10s

4. 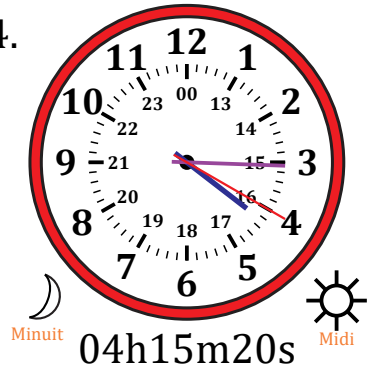

04h15m20s

5. 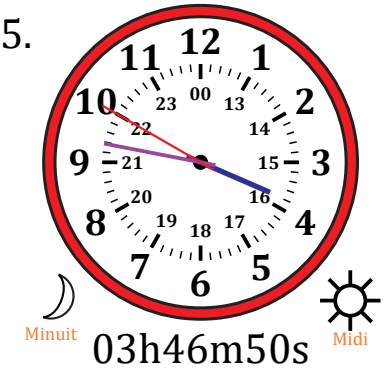

03h46m50s

6. 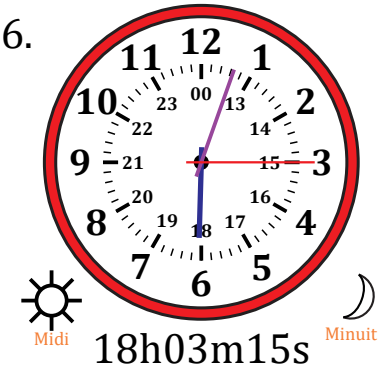

18h03m15s

7. 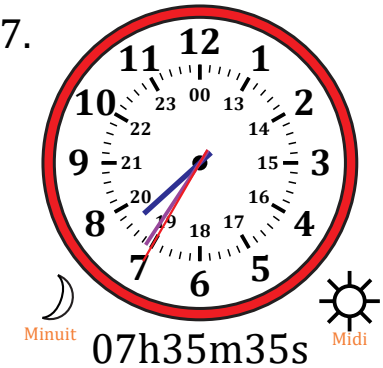

07h35m35s

8. 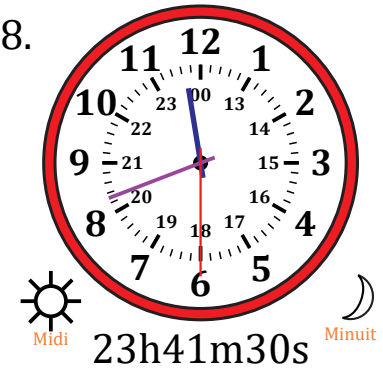

23h41m30s

9. 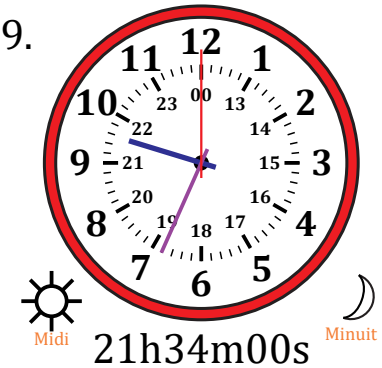

21h34m00s

10. 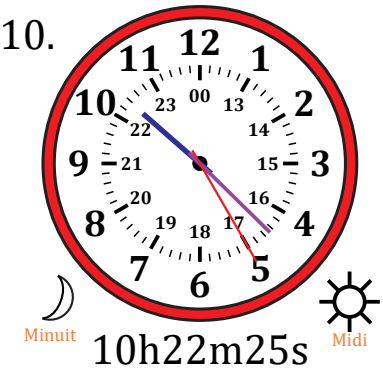

10h22m25s

11. 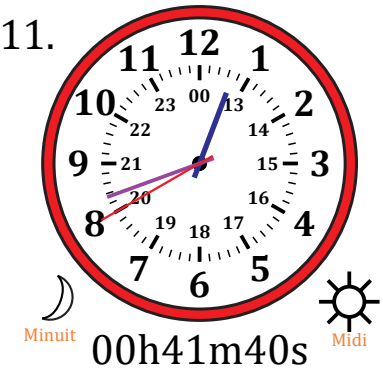

00h41m40s

12. 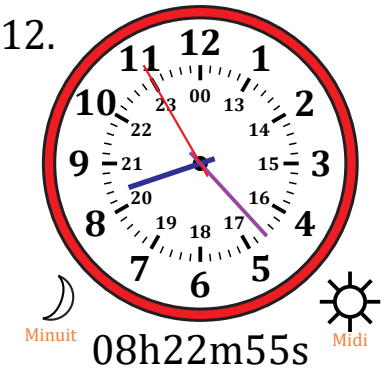

08h22m55s

Lecture d'une Horloge Analogique (J)

Nom: _____ Date: _____

Lisez chaque heure et écrivez-la dans l'espace sous l'horloge.

1.
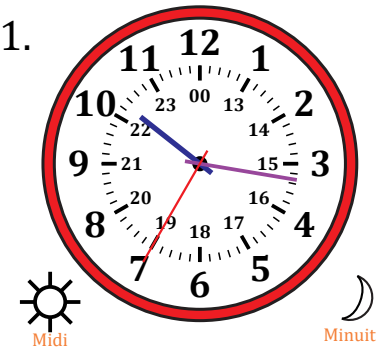

_____

2.
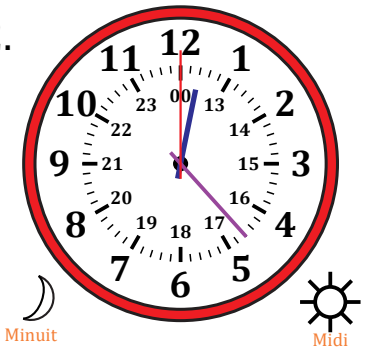

_____

3.
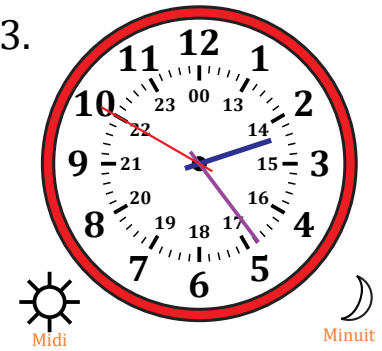

_____

4.
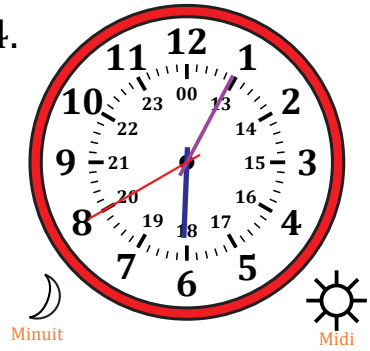

_____

5.
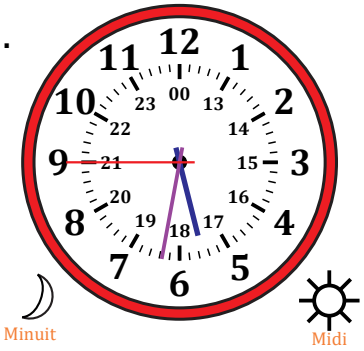

_____

6.
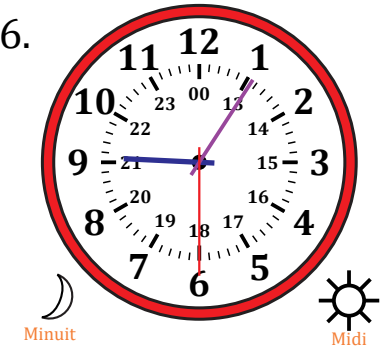

_____

7.
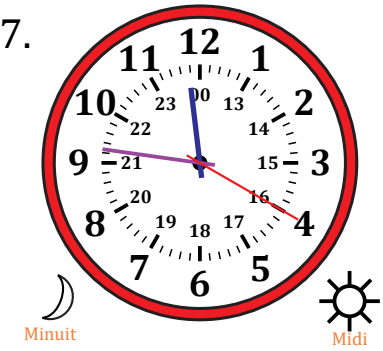

_____

8.
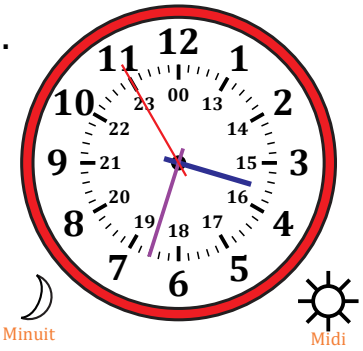

_____

9.
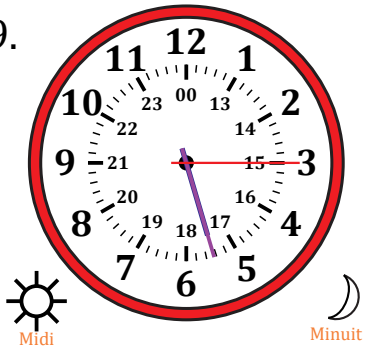

_____

10.
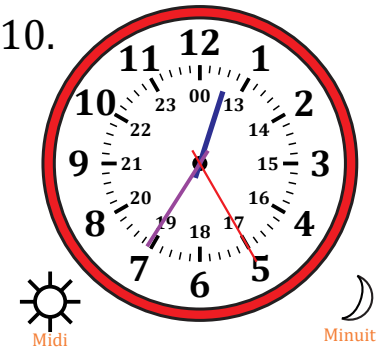

_____

11.
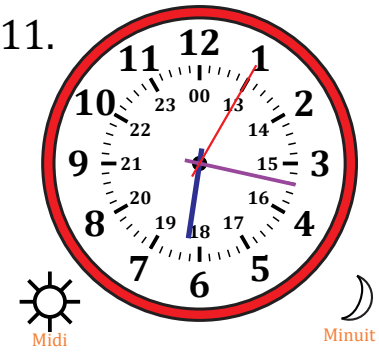

_____

12.
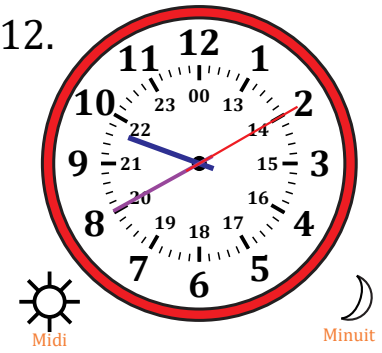

_____

Lecture d'une Horloge Analogique (J) Solutions

Nom: _____ Date: _____

Lisez chaque heure et écrivez-la dans l'espace sous l'horloge.

1. 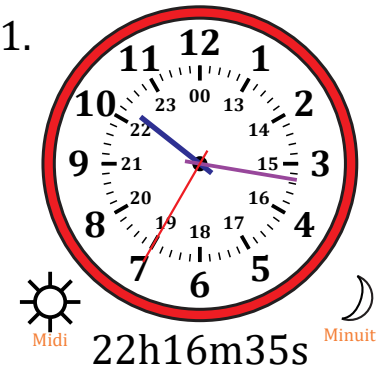

22h16m35s

2. 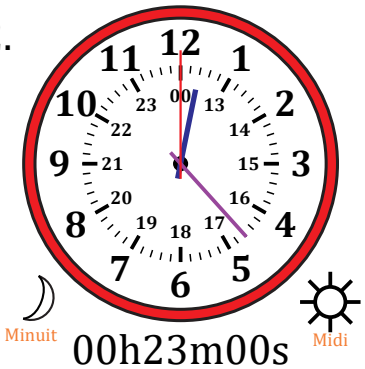

00h23m00s

3. 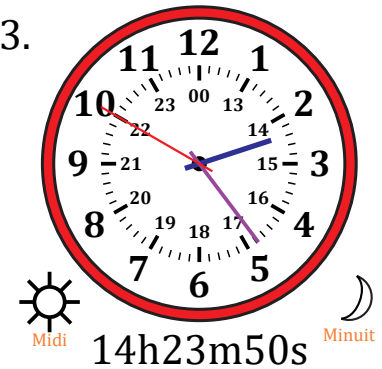

14h23m50s

4. 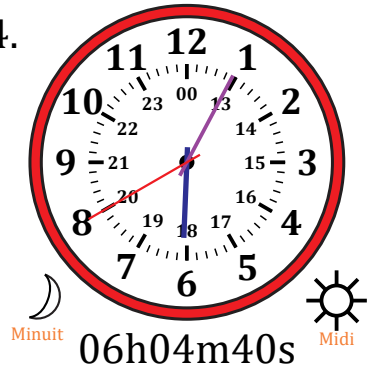

06h04m40s

5. 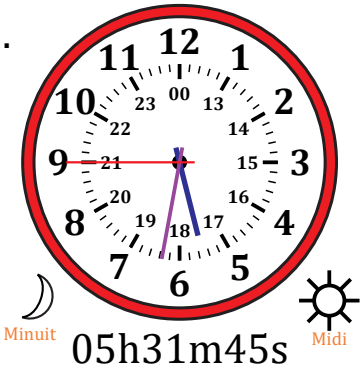

05h31m45s

6. 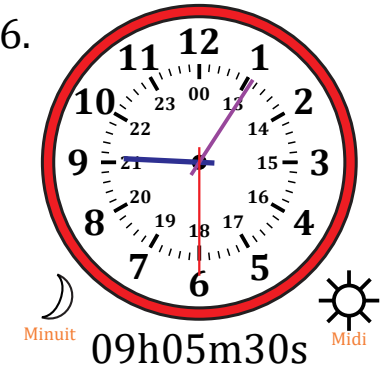

09h05m30s

7. 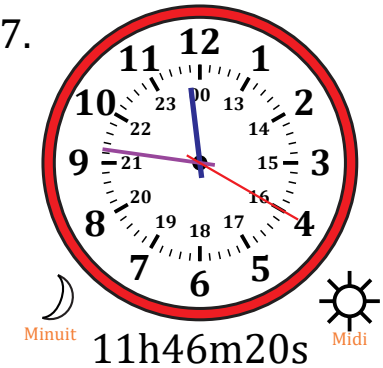

11h46m20s

8. 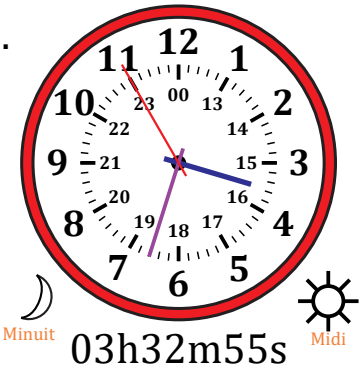

03h32m55s

9. 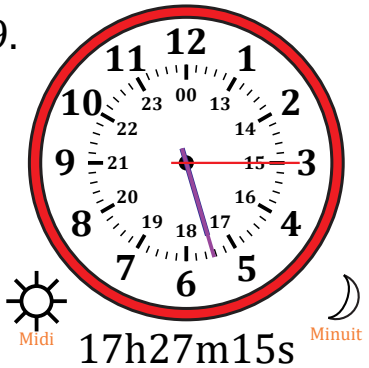

17h27m15s

10. 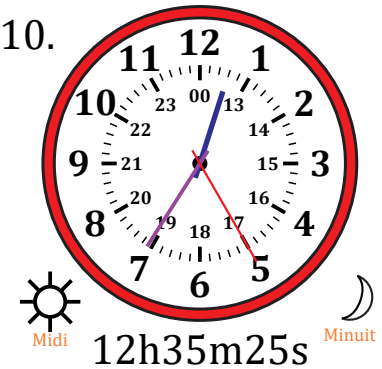

12h35m25s

11. 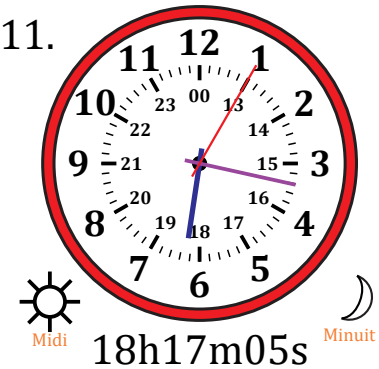

18h17m05s

12. 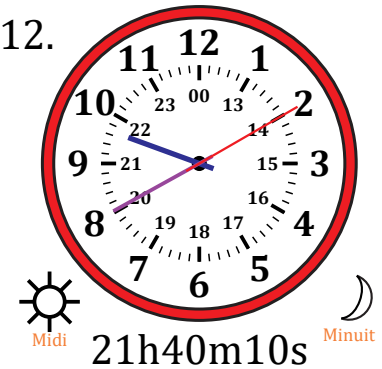

21h40m10s