Lecture d'une Horloge Analogique (I)

Nom: _____ Date: _____

Lisez chaque heure et écrivez-la dans l'espace sous l'horloge.

1.
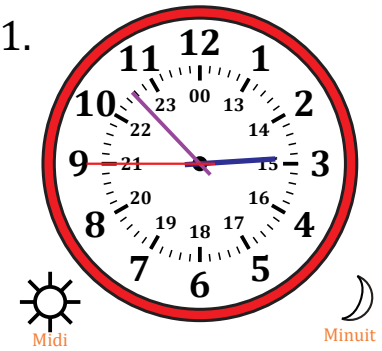

_____

2.
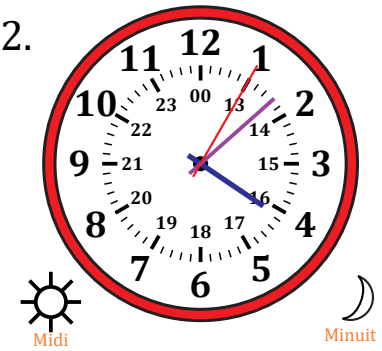

_____

3.
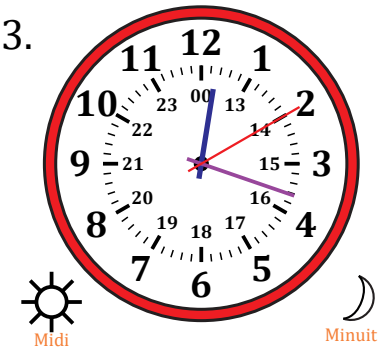

_____

4.
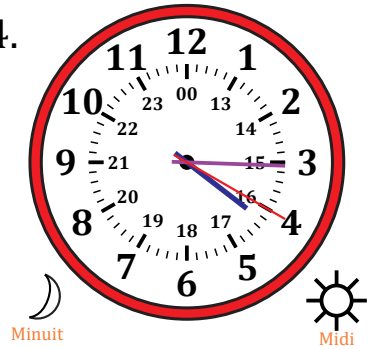

_____

5.
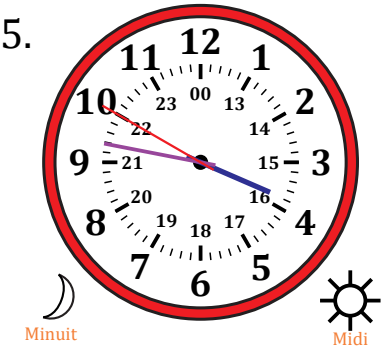

_____

6.
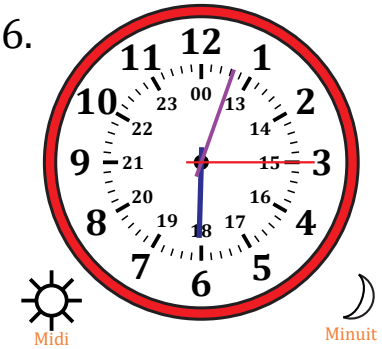

_____

7.
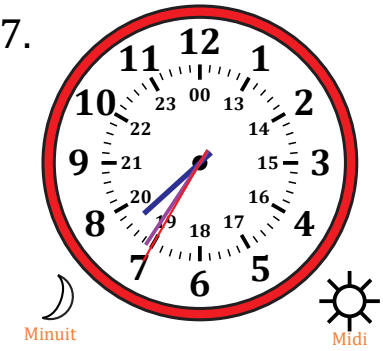

_____

8.
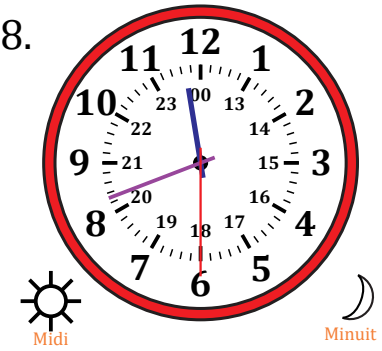

_____

9.
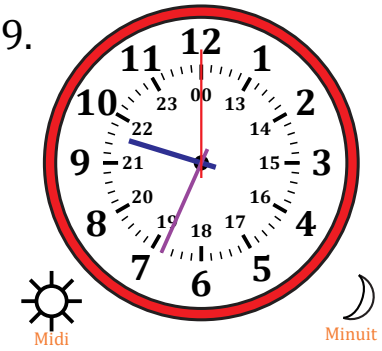

_____

10.
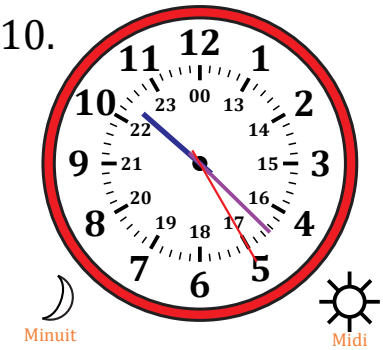

_____

11.
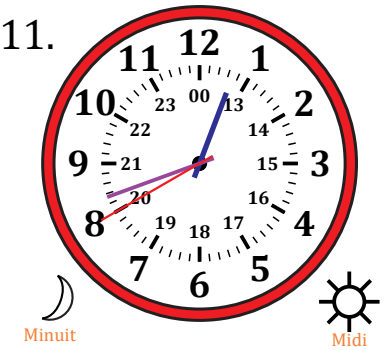

_____

12.
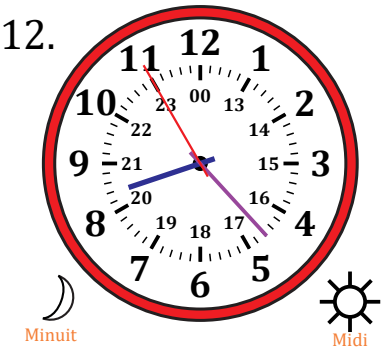

_____

Lecture d'une Horloge Analogique (I) Solutions

Nom: _____ Date: _____

Lisez chaque heure et écrivez-la dans l'espace sous l'horloge.

1. 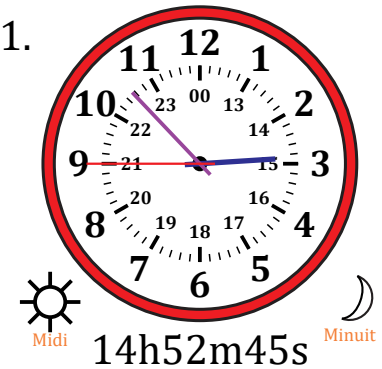

14h52m45s

2. 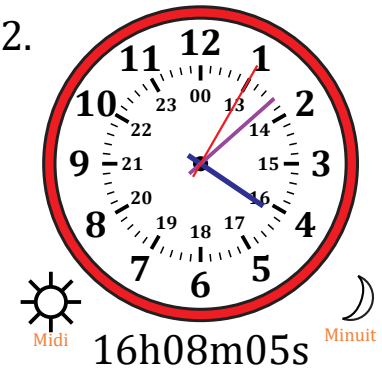

16h08m05s

3. 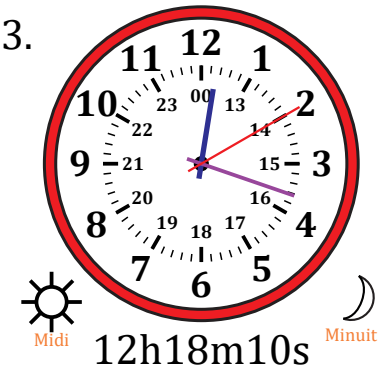

12h18m10s

4. 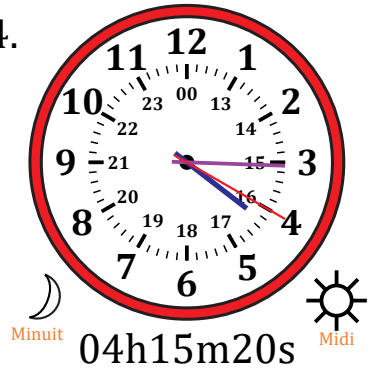

04h15m20s

5. 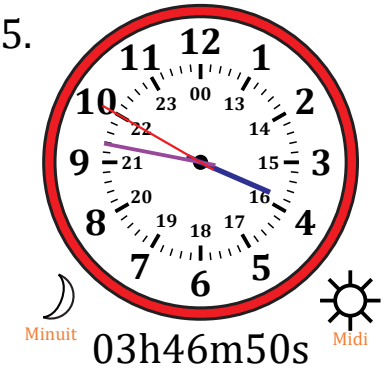

03h46m50s

6. 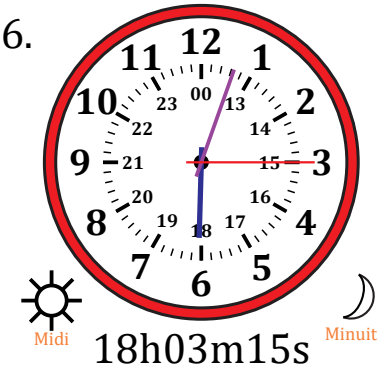

18h03m15s

7. 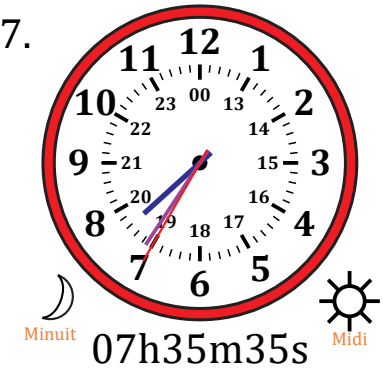

07h35m35s

8. 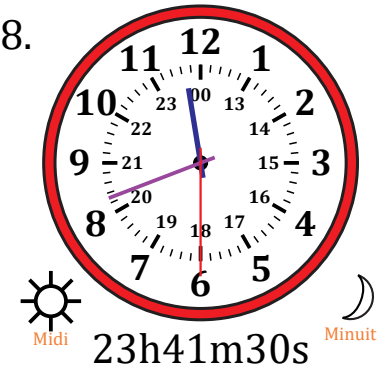

23h41m30s

9. 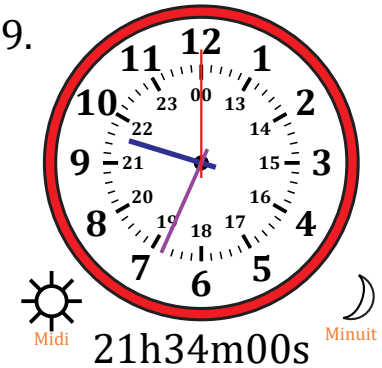

21h34m00s

10. 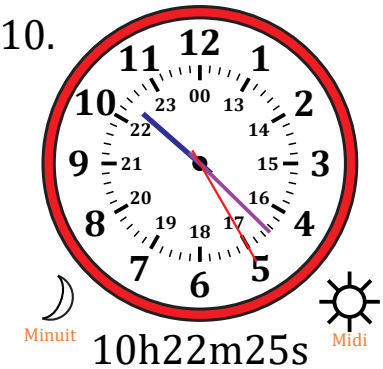

10h22m25s

11. 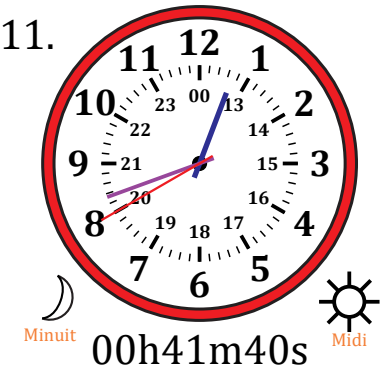

00h41m40s

12. 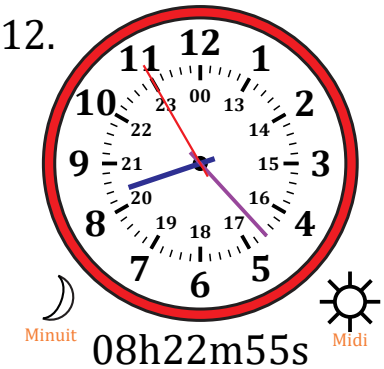

08h22m55s