Lecture d'une Horloge Analogique (H)

Nom: _____ Date: _____

Lisez chaque heure et écrivez-la dans l'espace sous l'horloge.

1.
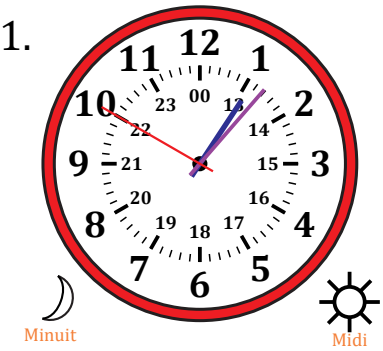

_____

2.
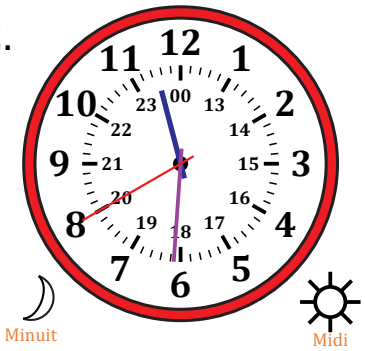

_____

3.
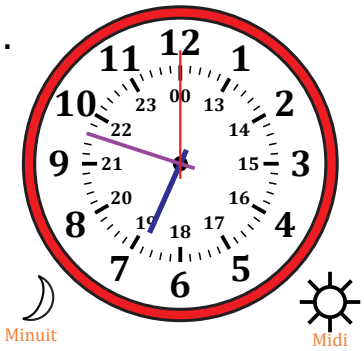

_____

4.
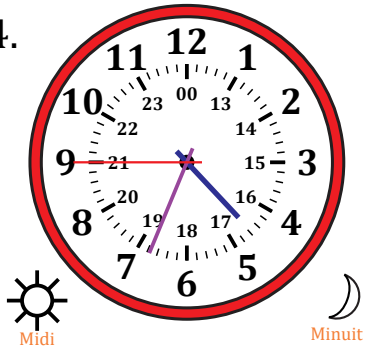

_____

5.
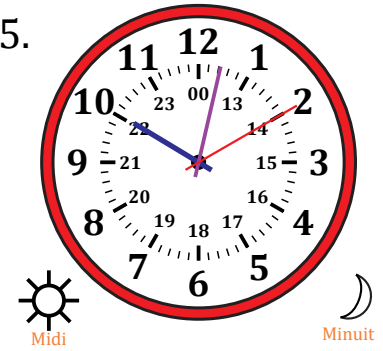

_____

6.
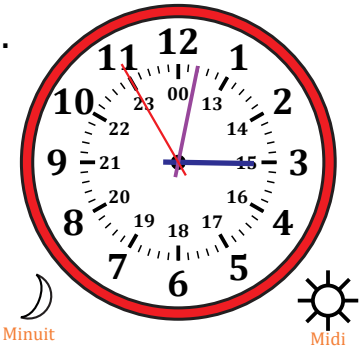

_____

7.
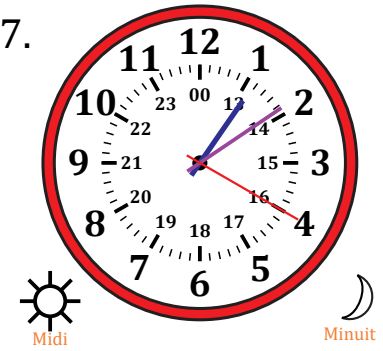

_____

8.
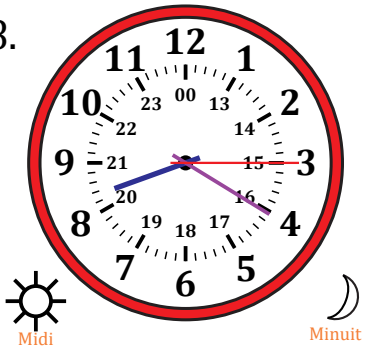

_____

9.
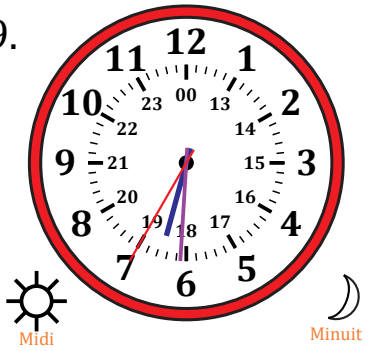

_____

10.
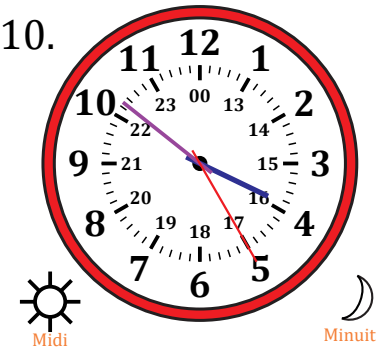

_____

11.
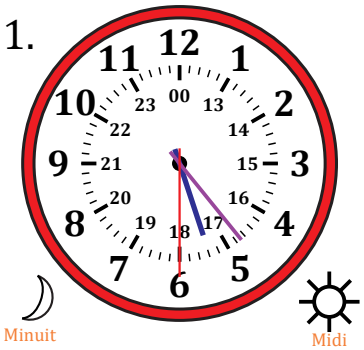

_____

12.
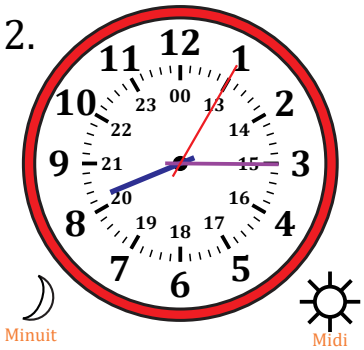

_____

Lecture d'une Horloge Analogique (H) Solutions

Nom: _____ Date: _____

Lisez chaque heure et écrivez-la dans l'espace sous l'horloge.

1. 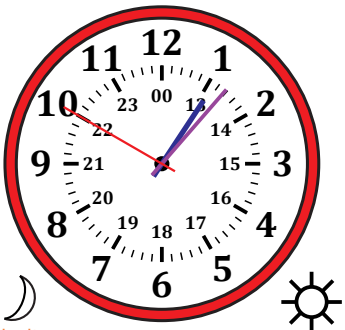

01h06m50s

2. 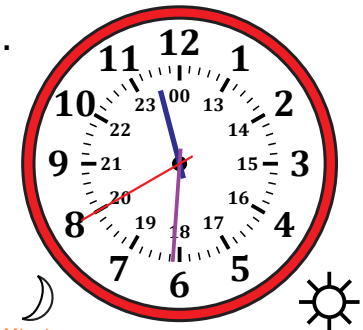

11h30m40s

3. 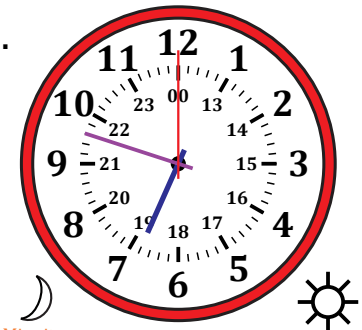

06h48m00s

4. 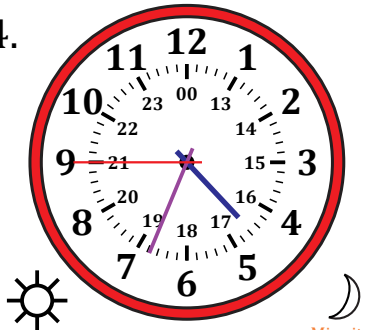

16h33m45s

5. 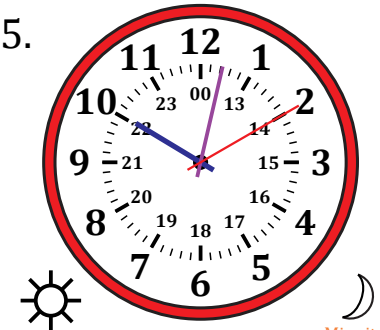

22h02m10s

6. 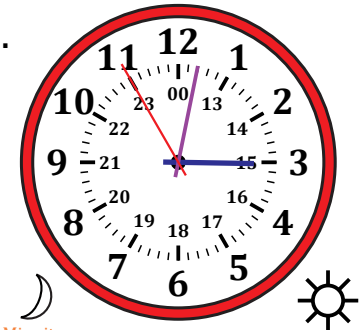

03h01m55s

7. 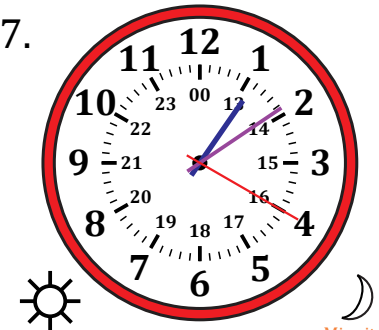

13h09m20s

8. 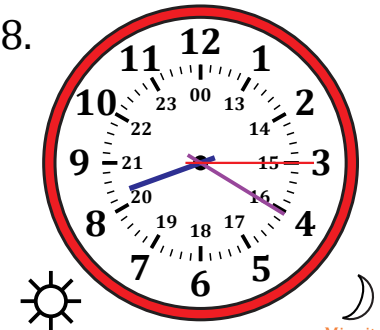

20h20m15s

9. 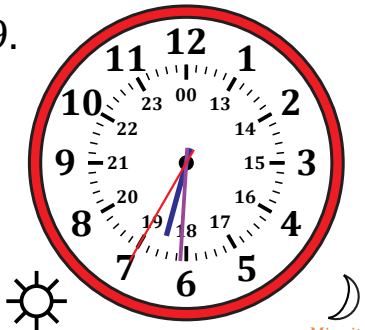

18h30m35s

10. 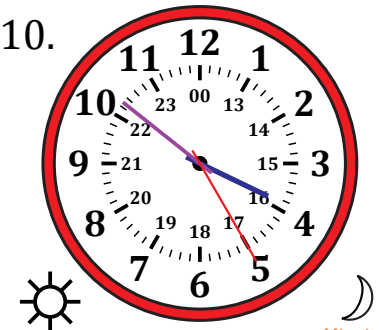

15h51m25s

11. 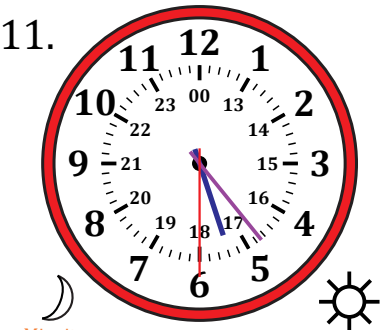

05h23m30s

12. 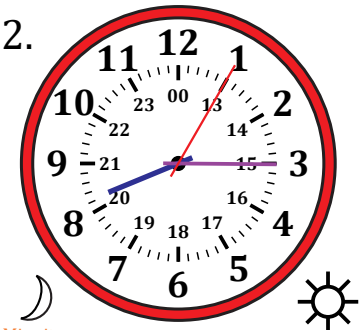

08h15m05s