Lecture d'une Horloge Analogique (E)

Nom: _____ Date: _____

Lisez chaque heure et écrivez-la dans l'espace sous l'horloge.

1.
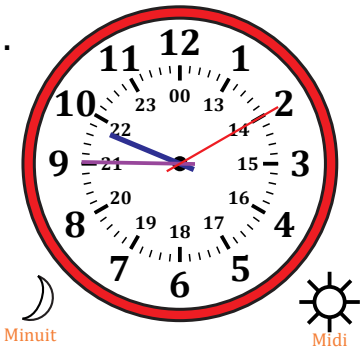

_____

2.
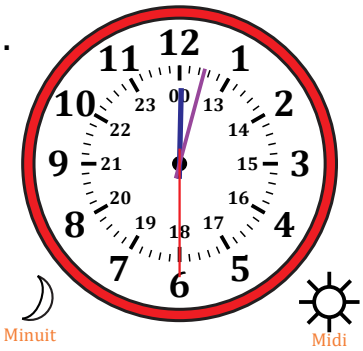

_____

3.
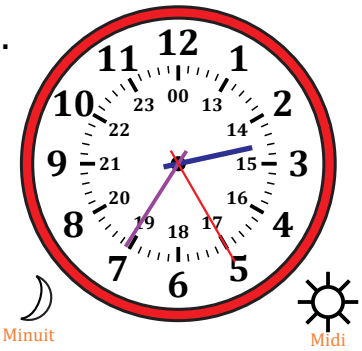

_____

4.
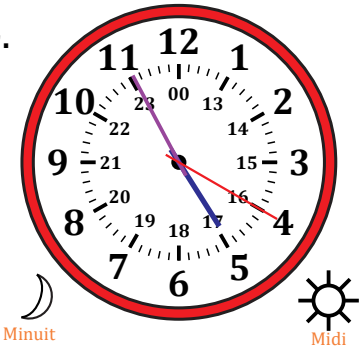

_____

5.
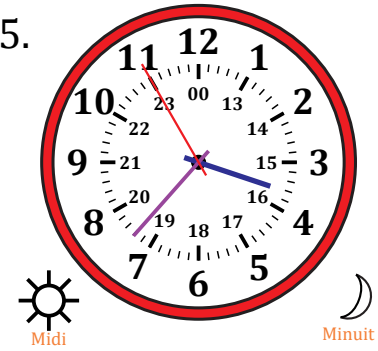

_____

6.
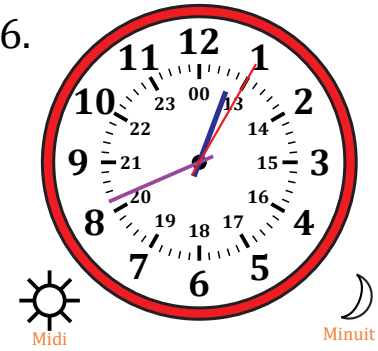

_____

7.
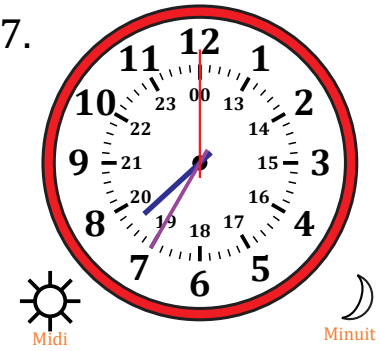

_____

8.
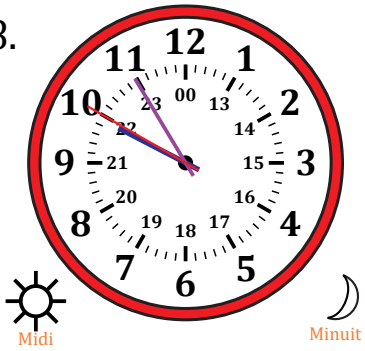

_____

9.
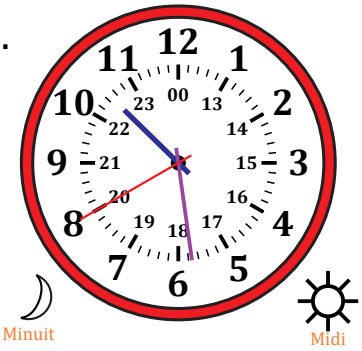

_____

10.
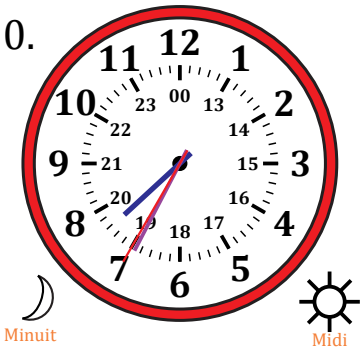

_____

11.
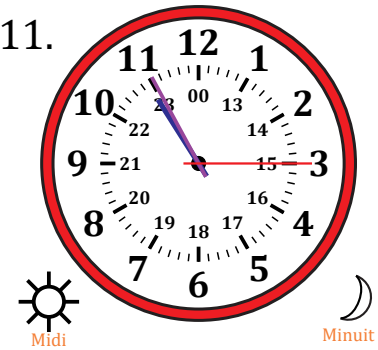

_____

12.
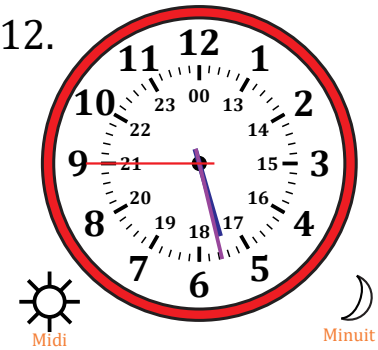

_____

Lecture d'une Horloge Analogique (E) Solutions

Nom: _____ Date: _____

Lisez chaque heure et écrivez-la dans l'espace sous l'horloge.

1. 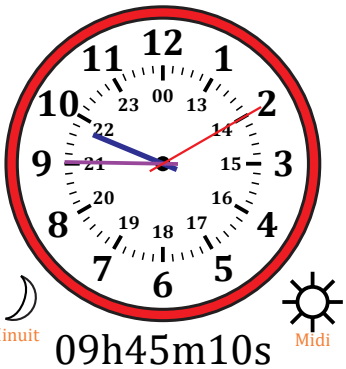

09h45m10s

2. 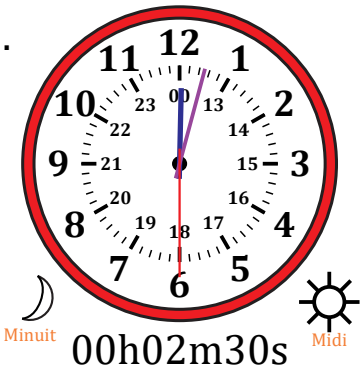

00h02m30s

3. 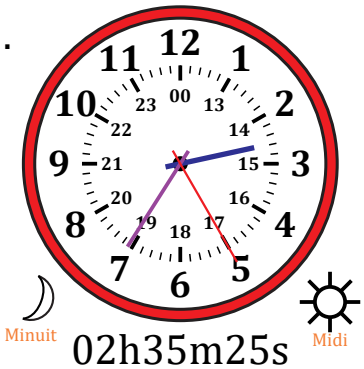

02h35m25s

4. 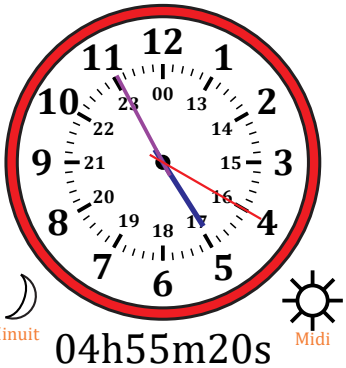

04h55m20s

5. 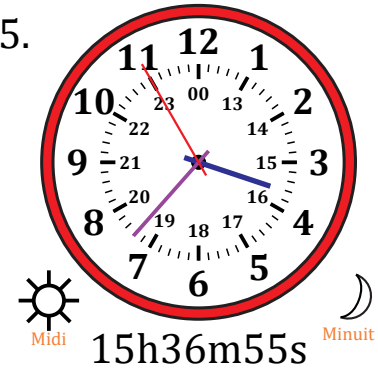

15h36m55s

6. 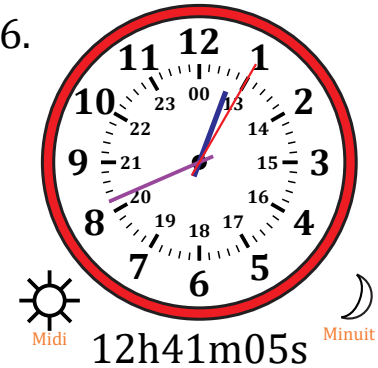

12h41m05s

7. 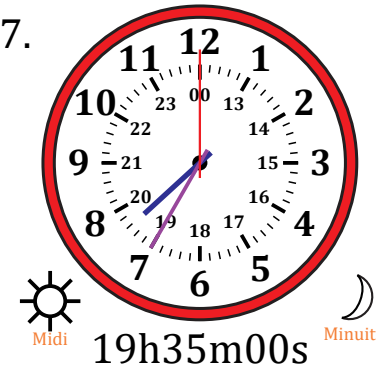

19h35m00s

8. 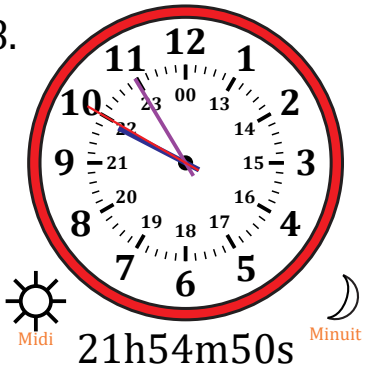

21h54m50s

9. 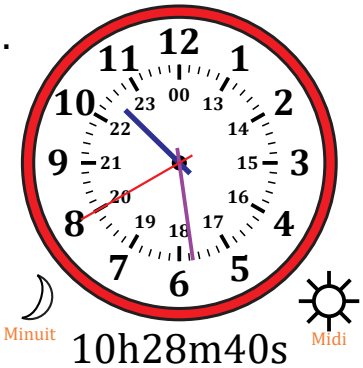

10h28m40s

10. 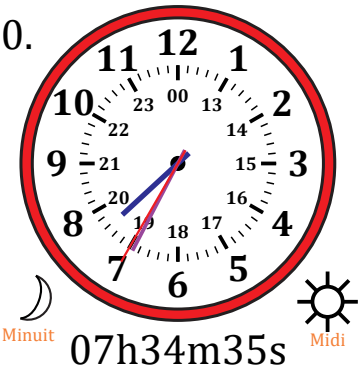

07h34m35s

11. 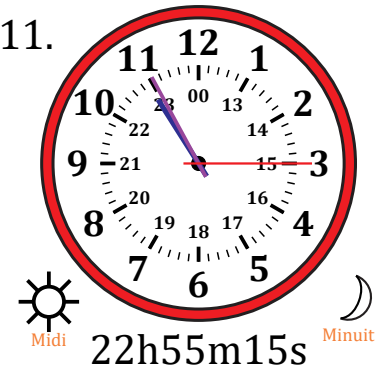

22h55m15s

12. 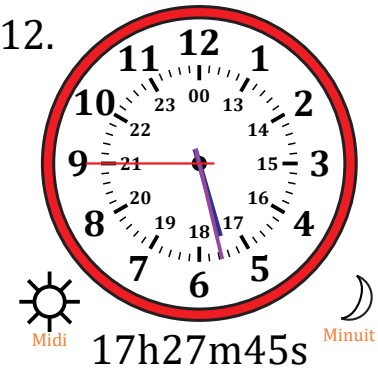

17h27m45s