Lecture d'une Horloge Analogique (G)

Nom: _____ Date: _____

Lisez chaque heure et écrivez-la dans l'espace sous l'horloge.

1.
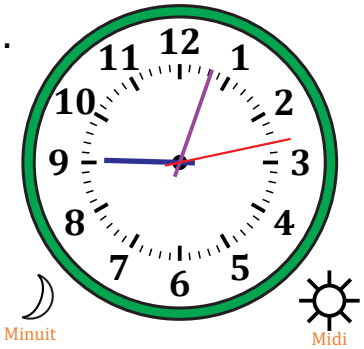

_____

2.
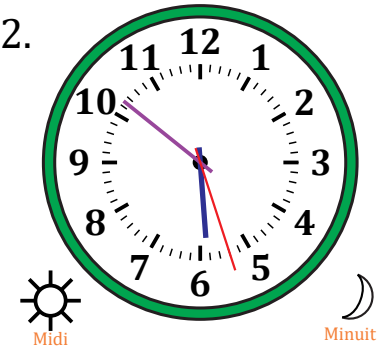

_____

3.
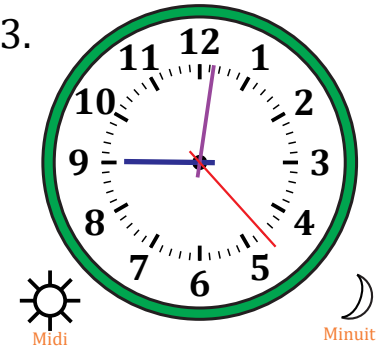

_____

4.
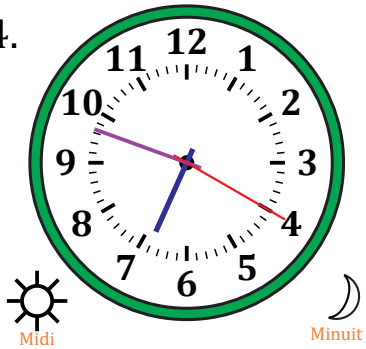

_____

5.
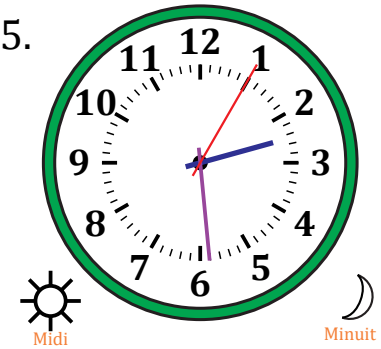

_____

6.
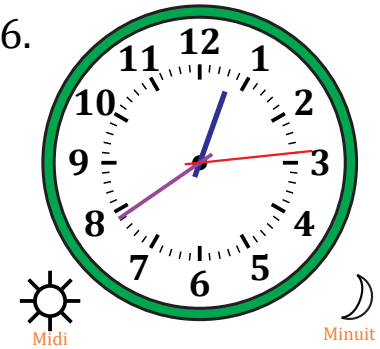

_____

7.
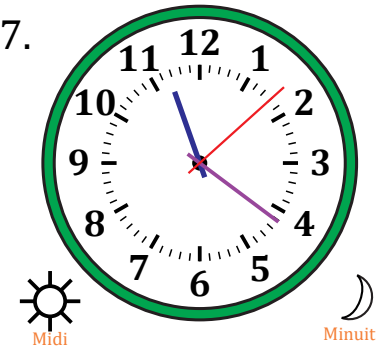

_____

8.
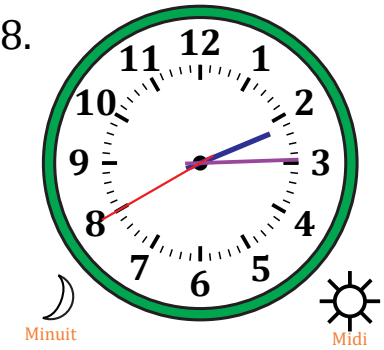

_____

9.
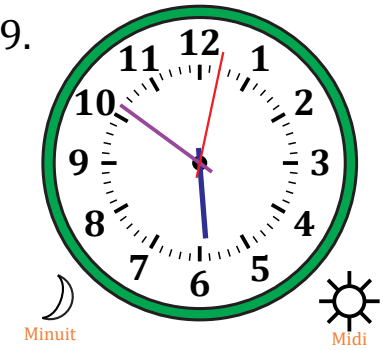

_____

10.
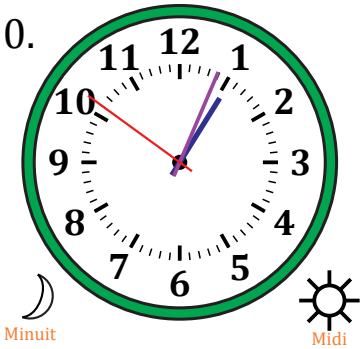

_____

11.
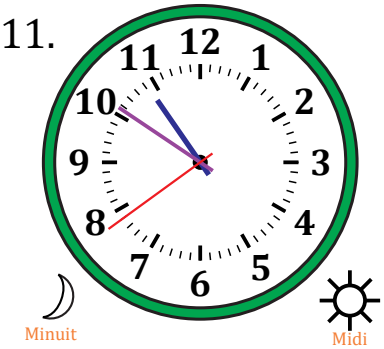

_____

12.
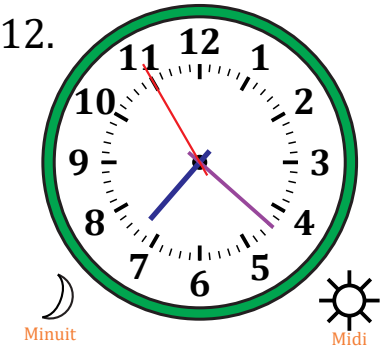

_____

Lecture d'une Horloge Analogique (G) Solutions

Nom: _____ Date: _____

Lisez chaque heure et écrivez-la dans l'espace sous l'horloge.

1. 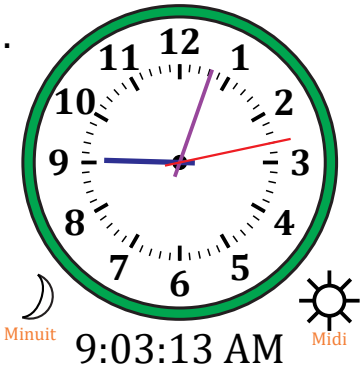

9:03:13 AM

2. 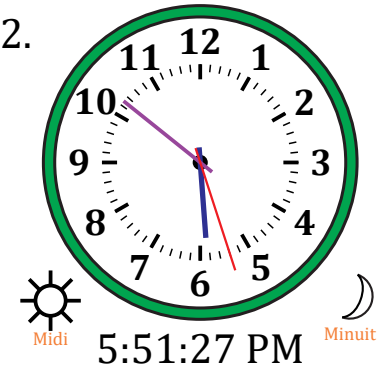

5:51:27 PM

3. 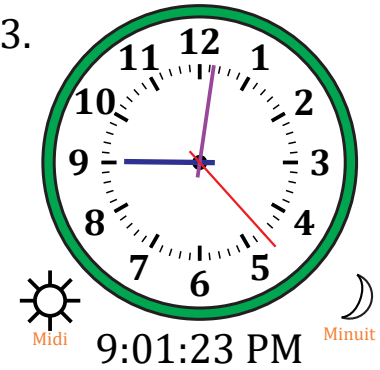

9:01:23 PM

4. 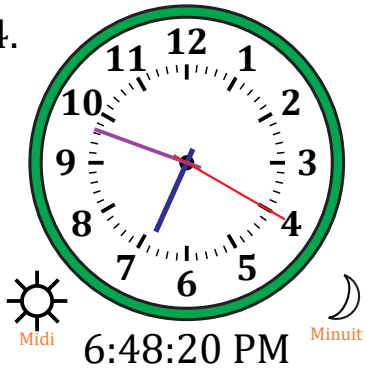

6:48:20 PM

5. 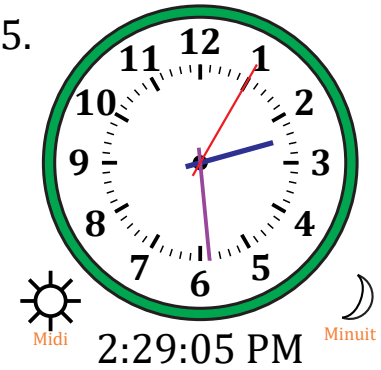

2:29:05 PM

6. 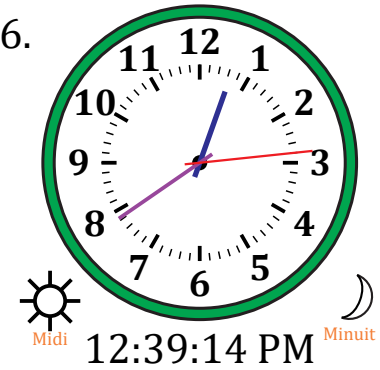

12:39:14 PM

7. 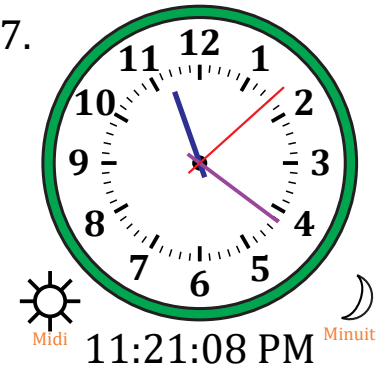

11:21:08 PM

8. 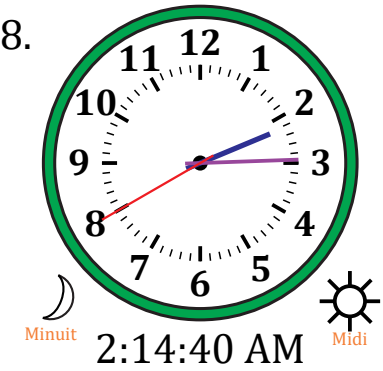

2:14:40 AM

9. 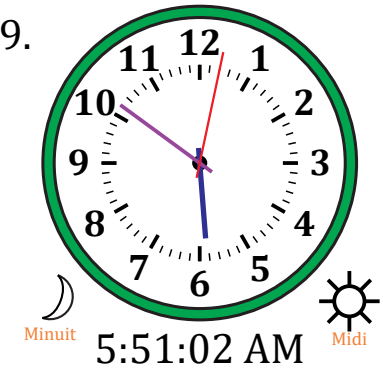

5:51:02 AM

10. 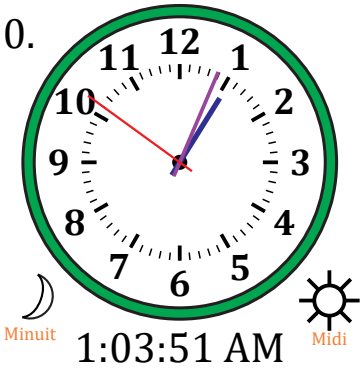

1:03:51 AM

11. 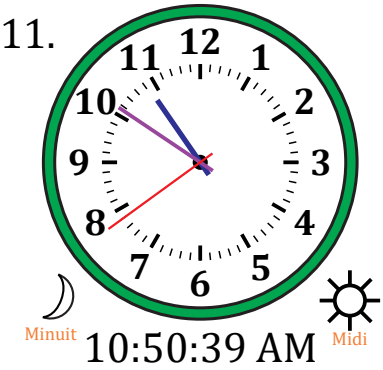

10:50:39 AM

12. 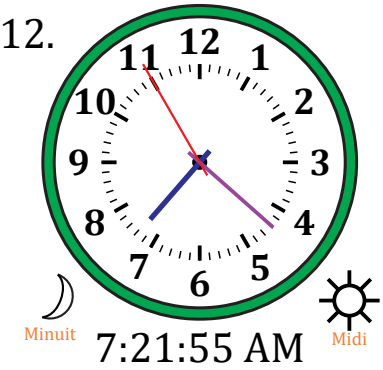

7:21:55 AM