Lecture d'une Horloge Analogique (F)

Nom: _____ Date: _____

Lisez chaque heure et écrivez-la dans l'espace sous l'horloge.

1.
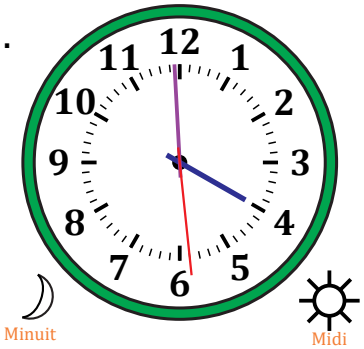

_____

2.
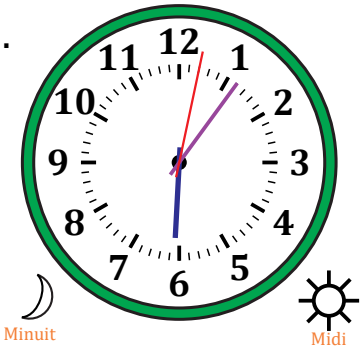

_____

3.
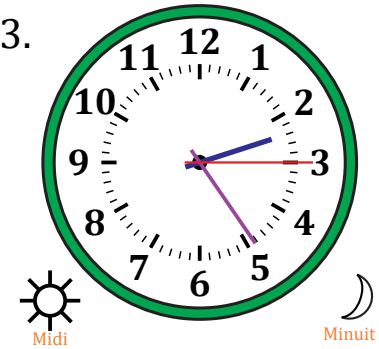

_____

4.
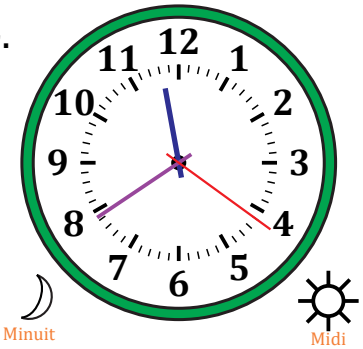

_____

5.
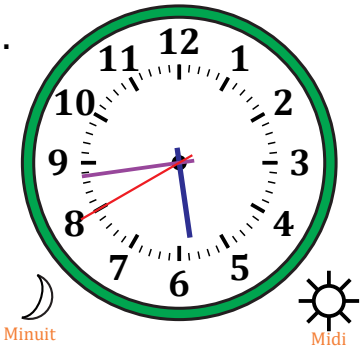

_____

6.
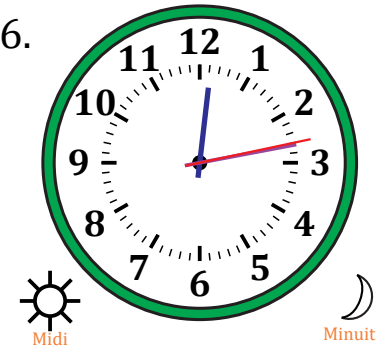

_____

7.
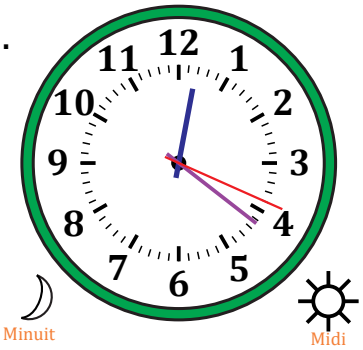

_____

8.
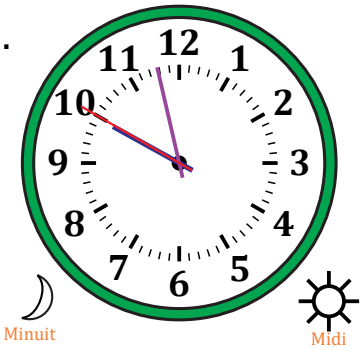

_____

9.
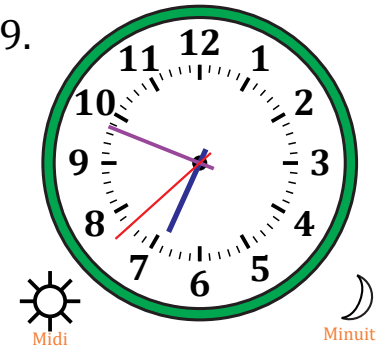

_____

10.
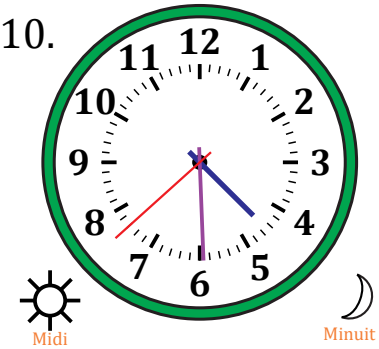

_____

11.
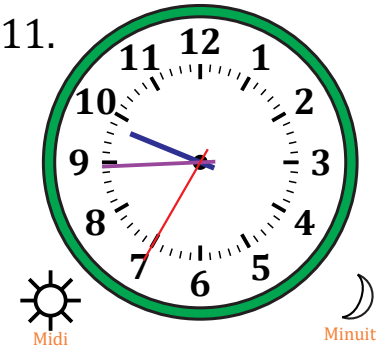

_____

12.
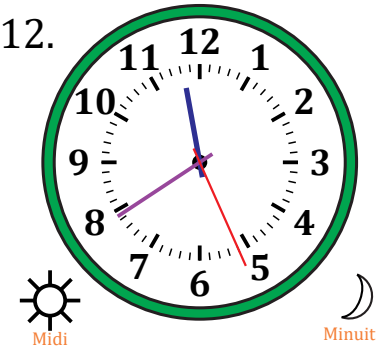

_____

Lecture d'une Horloge Analogique (F) Solutions

Nom: _____ Date: _____

Lisez chaque heure et écrivez-la dans l'espace sous l'horloge.

1.
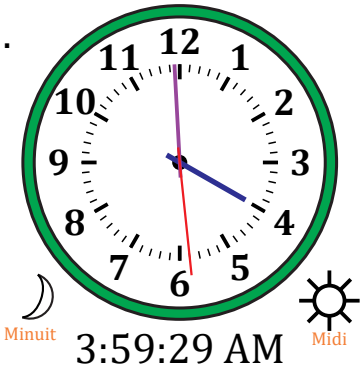

3:59:29 AM

2.
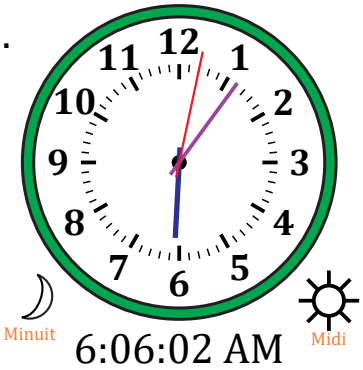

6:06:02 AM

3.
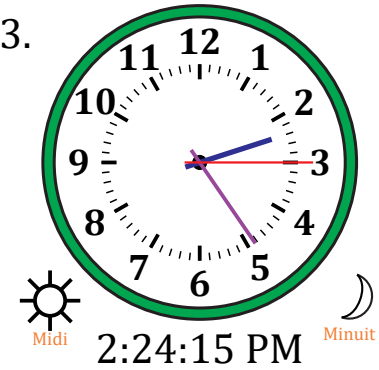

2:24:15 PM

4.
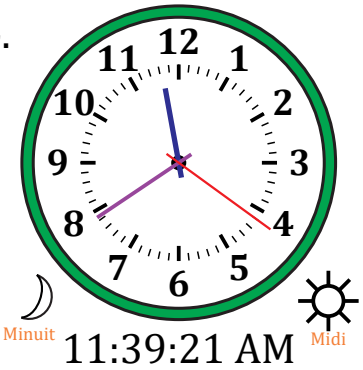

11:39:21 AM

5.
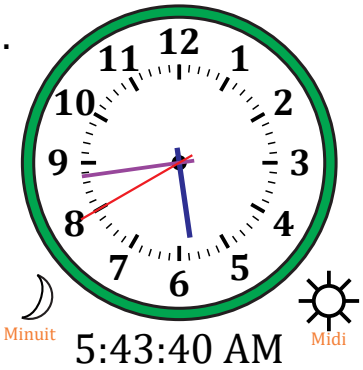

5:43:40 AM

6.
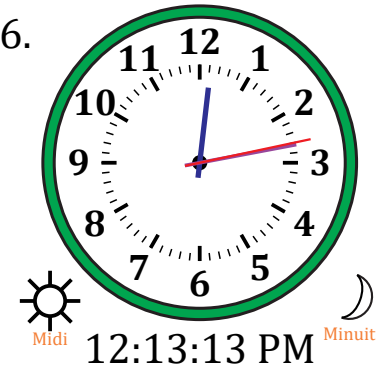

12:13:13 PM

7.
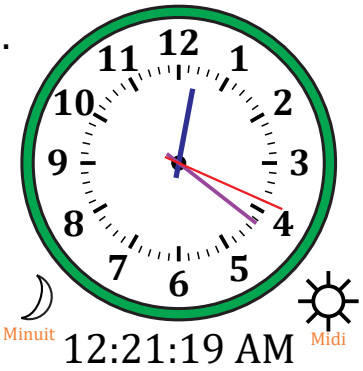

12:21:19 AM

8.
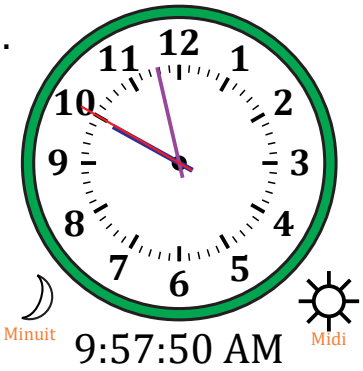

9:57:50 AM

9.
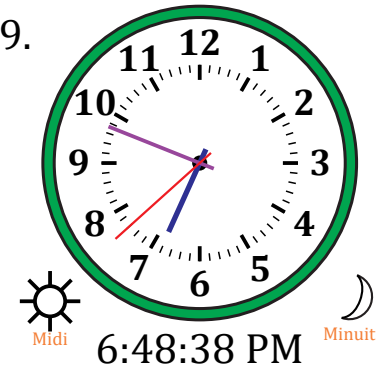

6:48:38 PM

10.
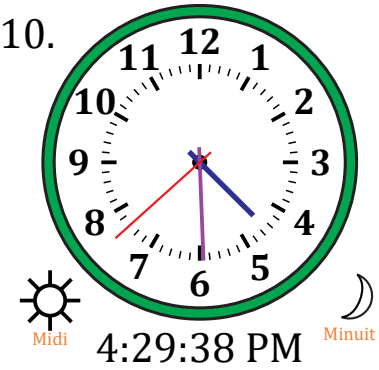

4:29:38 PM

11.
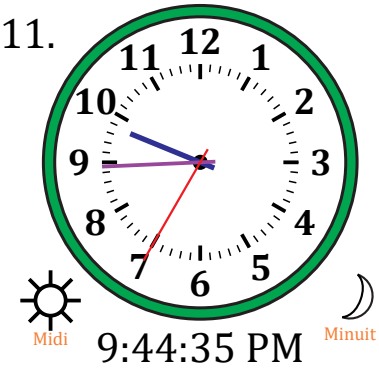

9:44:35 PM

12.
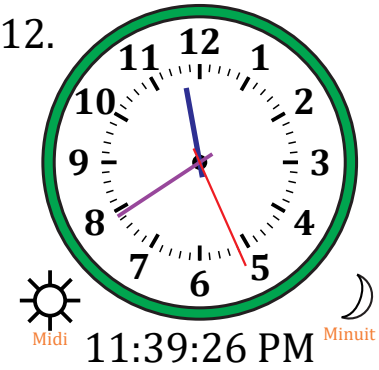

11:39:26 PM