Lecture d'une Horloge Analogique (C)

Nom: _____ Date: _____

Lisez chaque heure et écrivez-la dans l'espace sous l'horloge.

1.
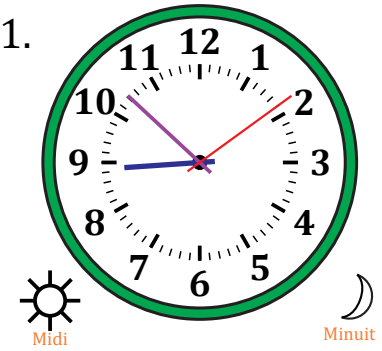

_____

2.
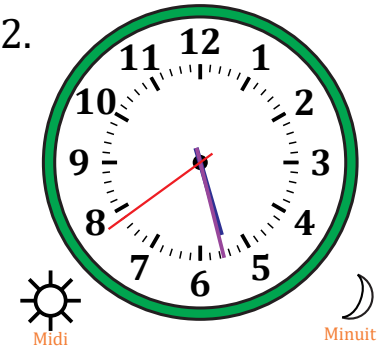

_____

3.
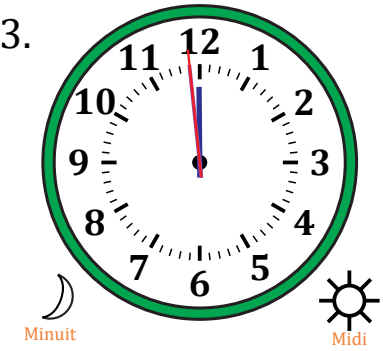

_____

4.
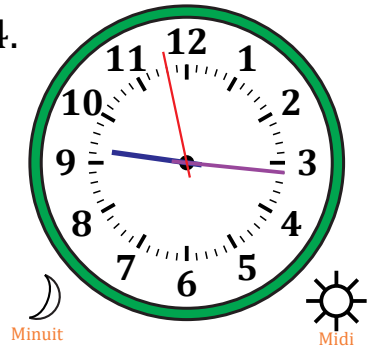

_____

5.
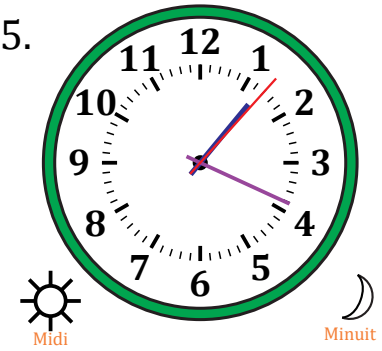

_____

6.
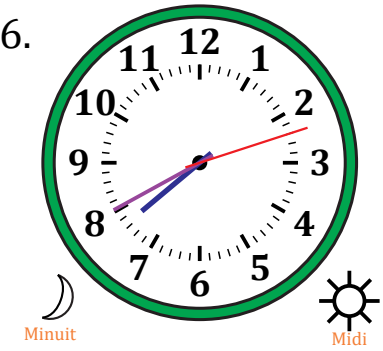

_____

7.
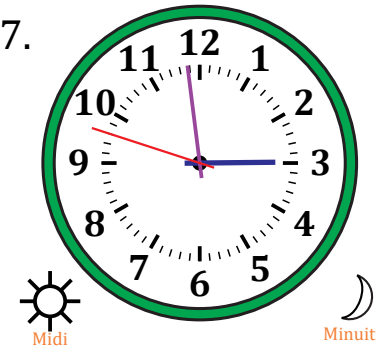

_____

8.
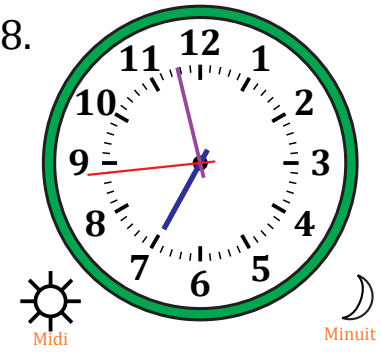

_____

9.
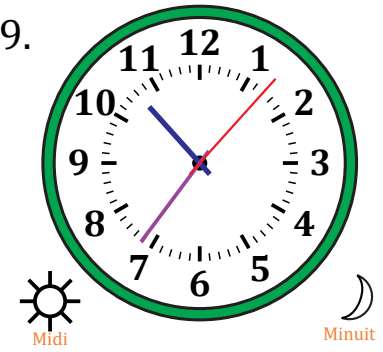

_____

10.
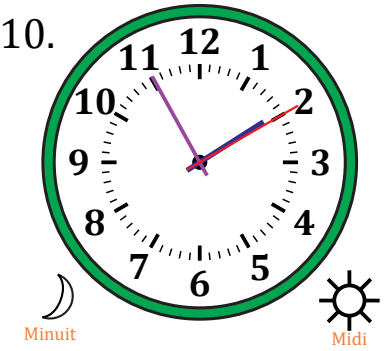

_____

11.
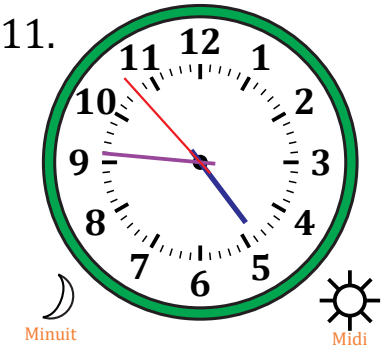

_____

12.
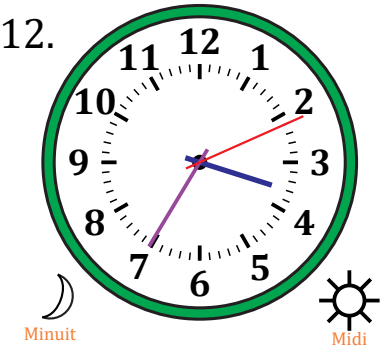

_____

Lecture d'une Horloge Analogique (C) Solutions

Nom: _____ Date: _____

Lisez chaque heure et écrivez-la dans l'espace sous l'horloge.

1. 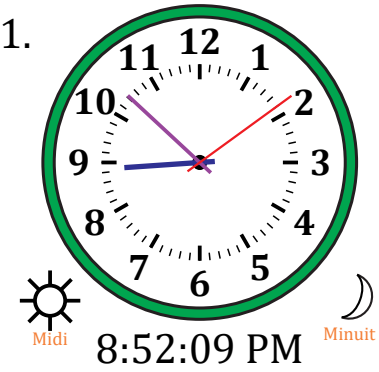

8:52:09 PM

2. 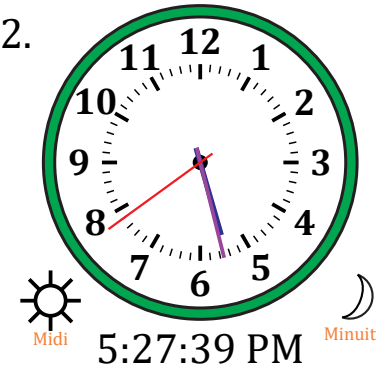

5:27:39 PM

3. 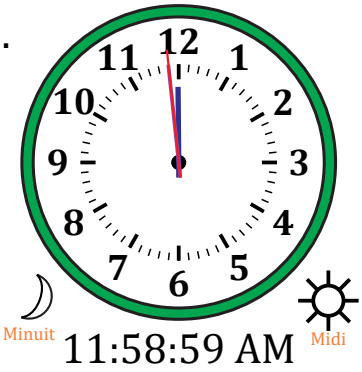

11:58:59 AM

4. 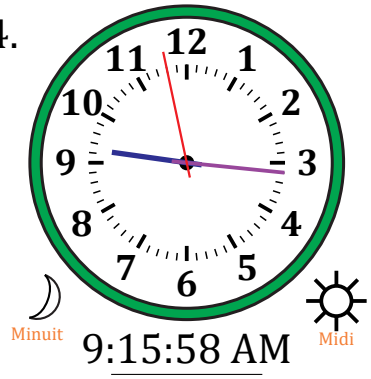

9:15:58 AM

5. 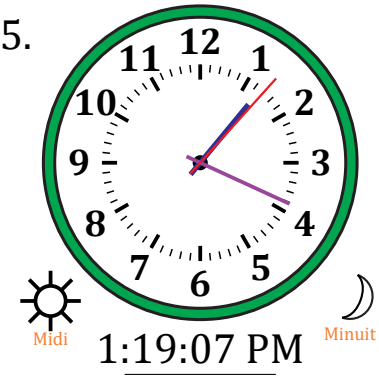

1:19:07 PM

6. 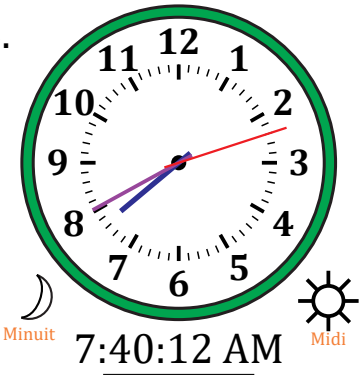

7:40:12 AM

7. 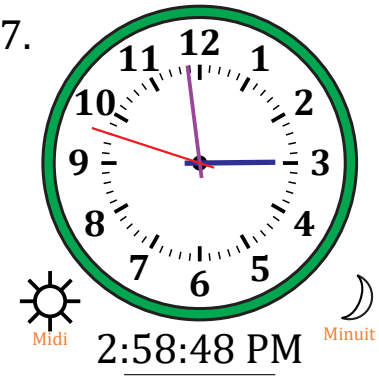

2:58:48 PM

8. 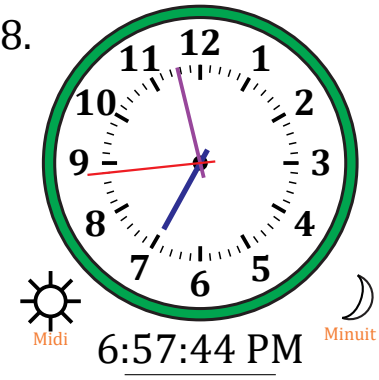

6:57:44 PM

9. 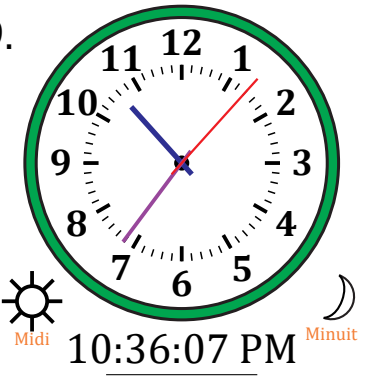

10:36:07 PM

10. 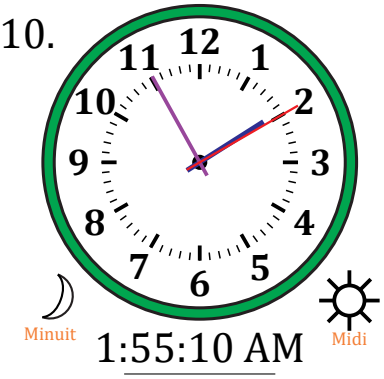

1:55:10 AM

11. 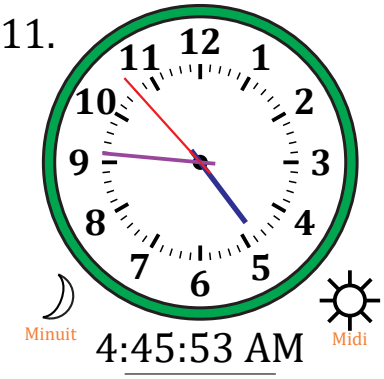

4:45:53 AM

12. 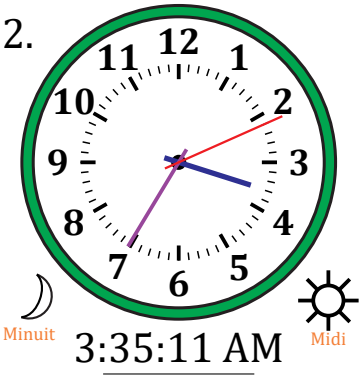

3:35:11 AM