Lecture d'une Horloge Analogique (B)

Nom: _____ Date: _____

Lisez chaque heure et écrivez-la dans l'espace sous l'horloge.

1.
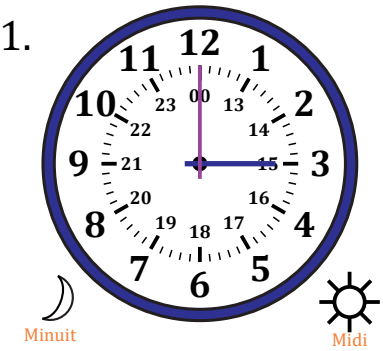

_____

2.
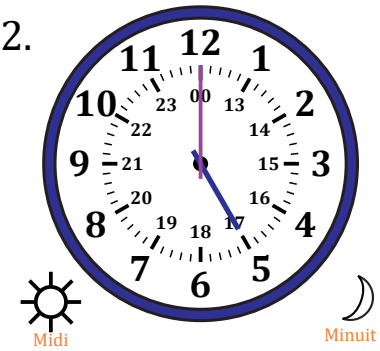

_____

3.
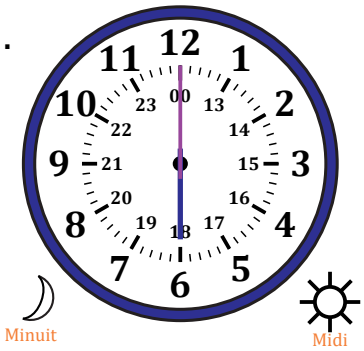

_____

4.
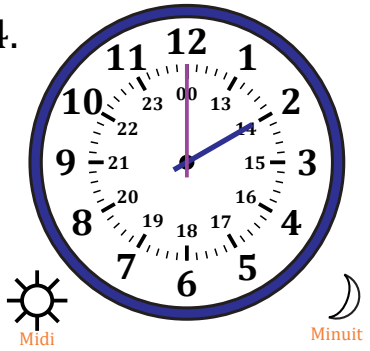

_____

5.
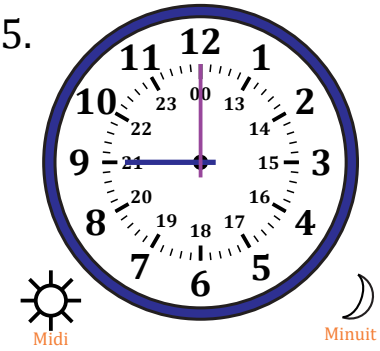

_____

6.
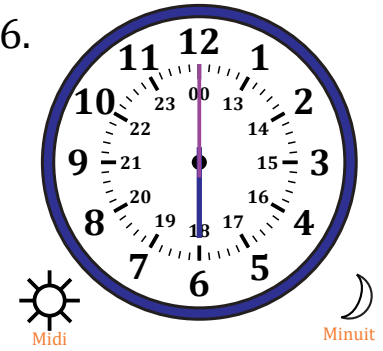

_____

7.
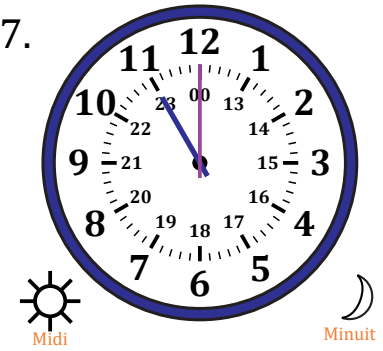

_____

8.
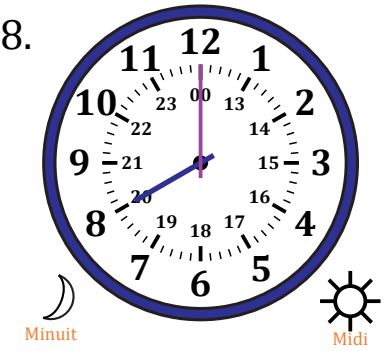

_____

9.
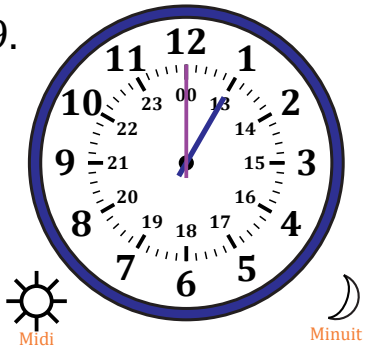

_____

10.
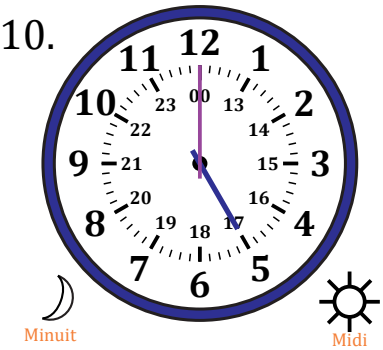

_____

11.
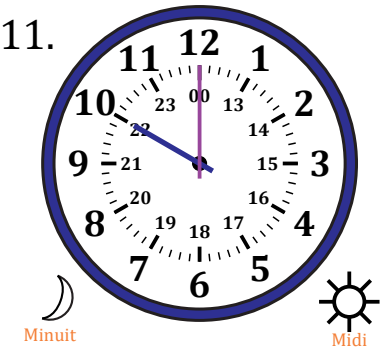

_____

12.
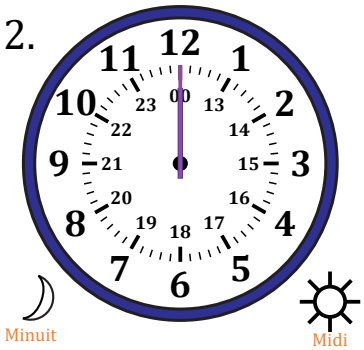

_____

Lecture d'une Horloge Analogique (B) Solutions

Nom: _____ Date: _____

Lisez chaque heure et écrivez-la dans l'espace sous l'horloge.

1. 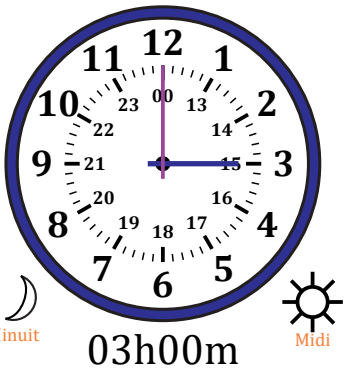

03h00m

2. 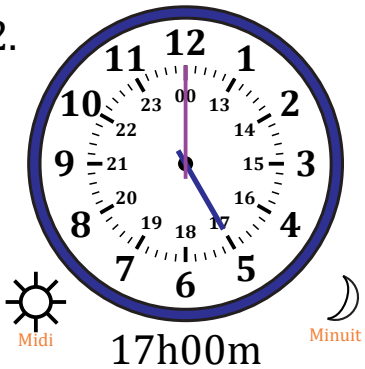

17h00m

3. 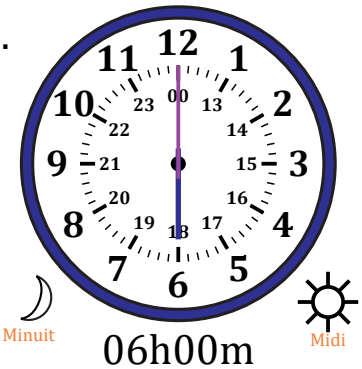

06h00m

4. 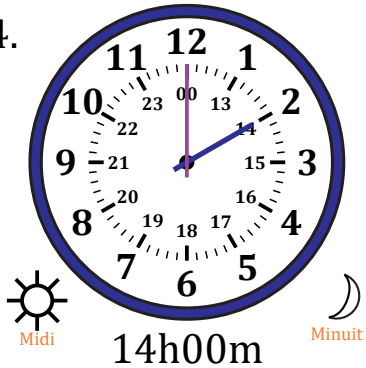

14h00m

5. 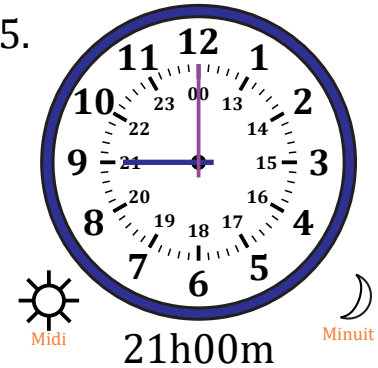

21h00m

6. 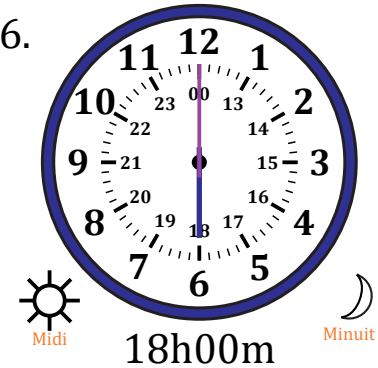

18h00m

7. 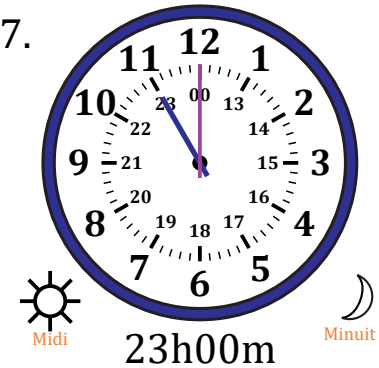

23h00m

8. 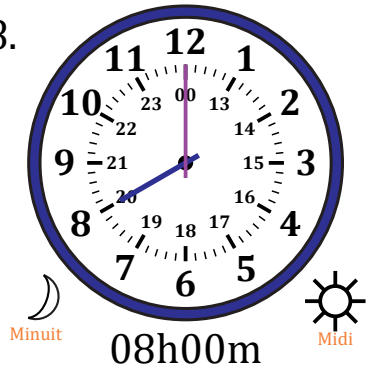

08h00m

9. 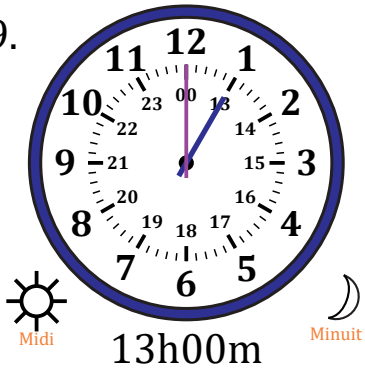

13h00m

10. 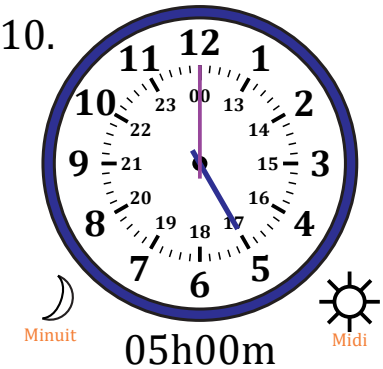

05h00m

11. 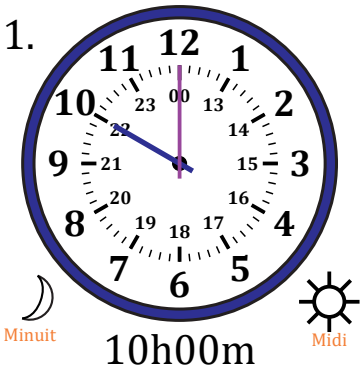

10h00m

12. 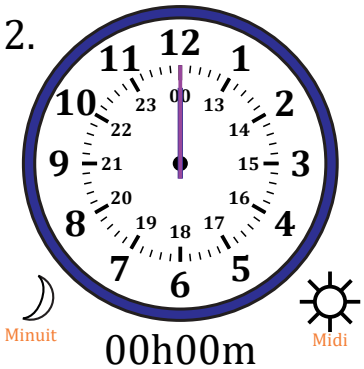

00h00m