


Lecture d'une Horloge Analogique (A)

Nom: _____

Date: _____

Lisez chaque heure et écrivez-la dans l'espace sous l'horloge.


1.



Minuit

Midi

2.



Minuit

Midi


3.



Midi

Minuit


4.



Midi

Minuit


5.



Midi

Minuit


6.



Midi

Minuit


7.



Minuit

Midi


8.



Minuit

Midi


9.



Midi

Minuit


10.



Minuit

Midi


11.



Midi

Minuit

12.



Minuit

Midi
