Lecture d'une Horloge Analogique (I)

Nom: _____ Date: _____

Lisez chaque heure et écrivez-la dans l'espace sous l'horloge.

1.
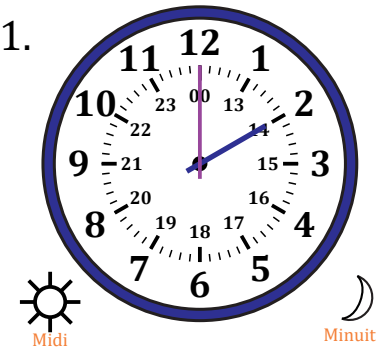

_____

2.
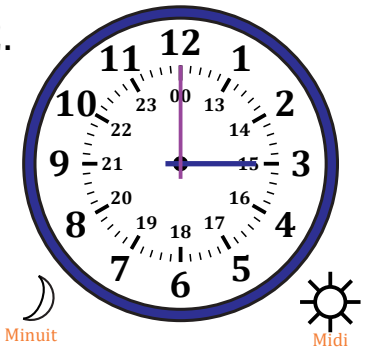

_____

3.
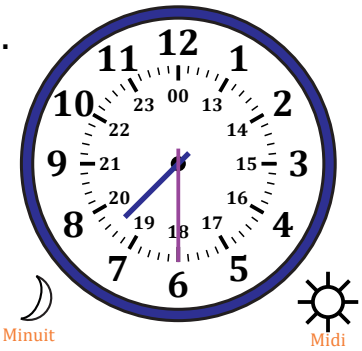

_____

4.
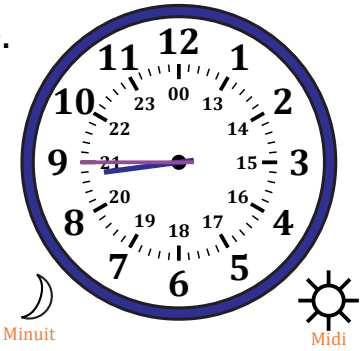

_____

5.
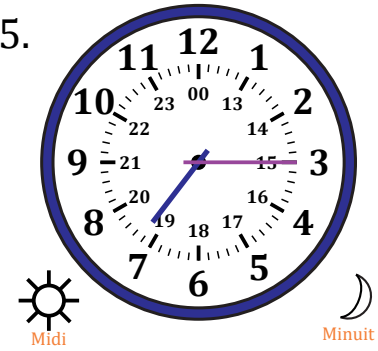

_____

6.
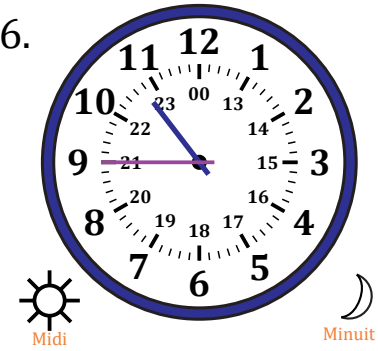

_____

7.
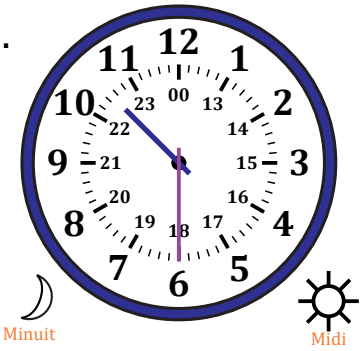

_____

8.
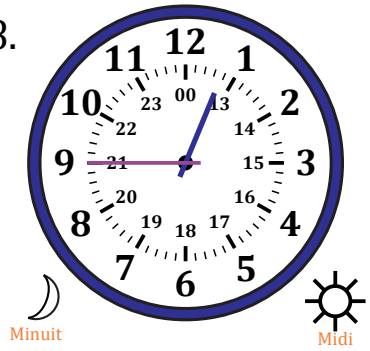

_____

9.
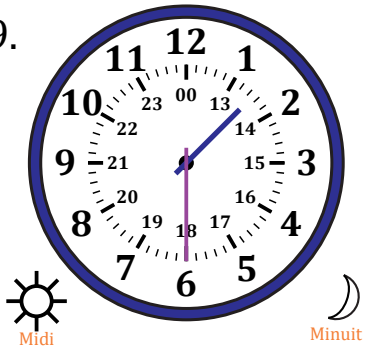

_____

10.
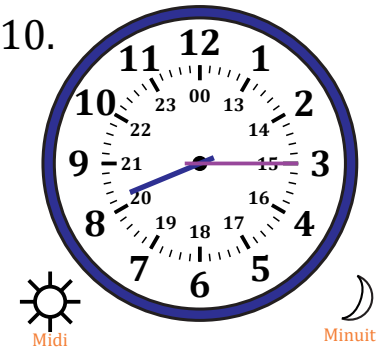

_____

11.
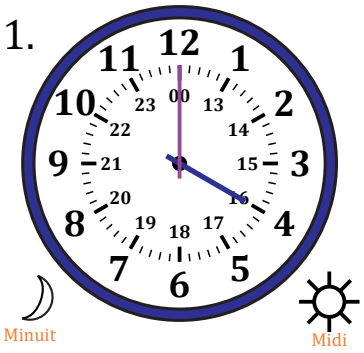

_____

12.
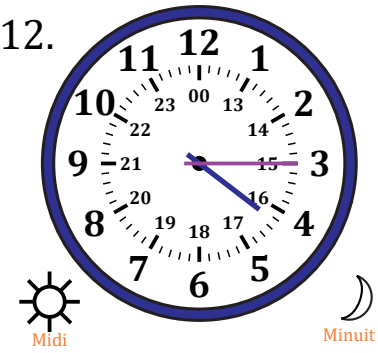

_____

Lecture d'une Horloge Analogique (I) Solutions

Nom: _____ Date: _____

Lisez chaque heure et écrivez-la dans l'espace sous l'horloge.

1. 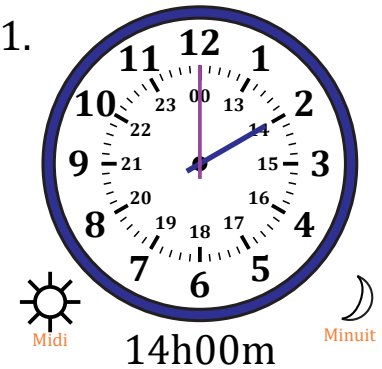

14h00m

2. 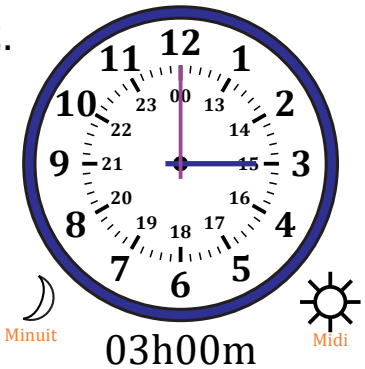

03h00m

3. 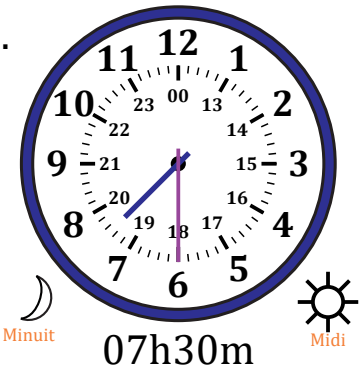

07h30m

4. 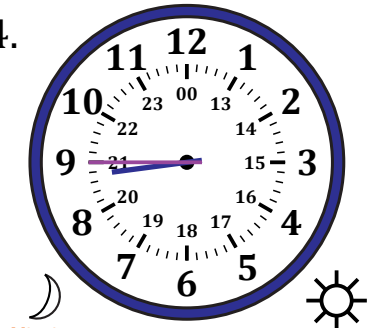

08h45m

5. 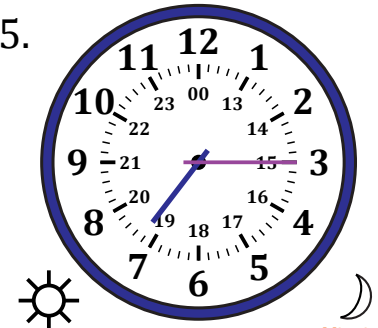

19h15m

6. 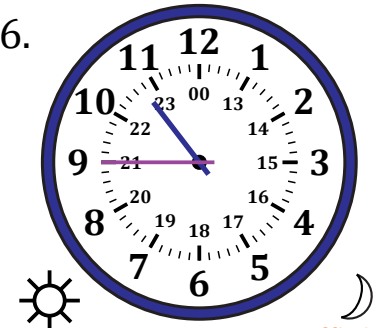

22h45m

7. 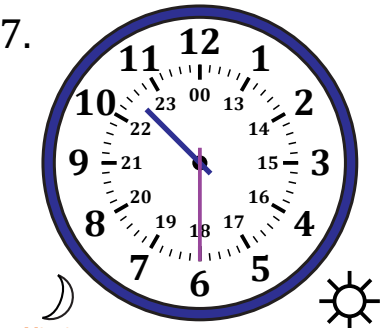

10h30m

8. 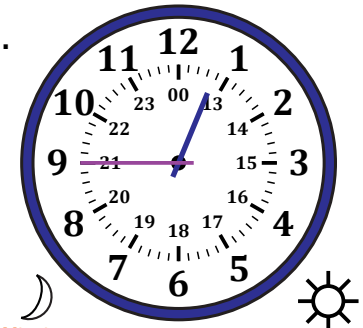

00h45m

9. 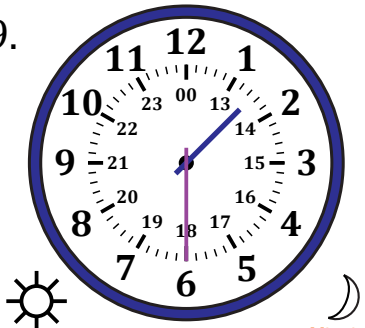

13h30m

10. 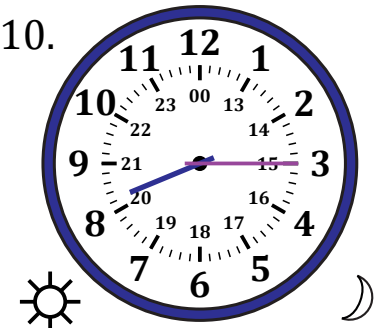

20h15m

11. 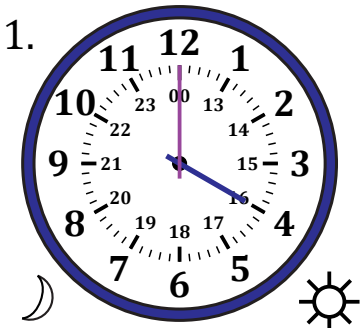

04h00m

12. 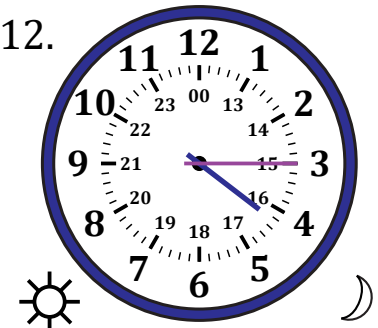

16h15m