Lecture d'une Horloge Analogique (F)

Nom: _____ Date: _____

Lisez chaque heure et écrivez-la dans l'espace sous l'horloge.

1.
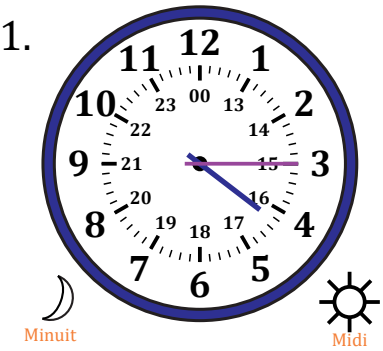

_____

2.
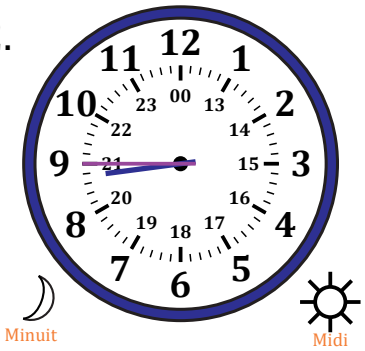

_____

3.
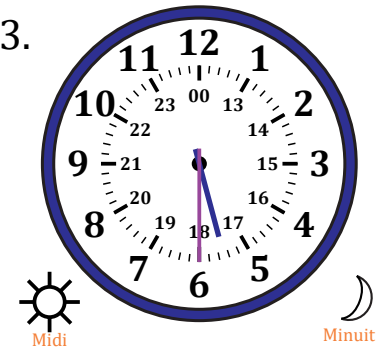

_____

4.
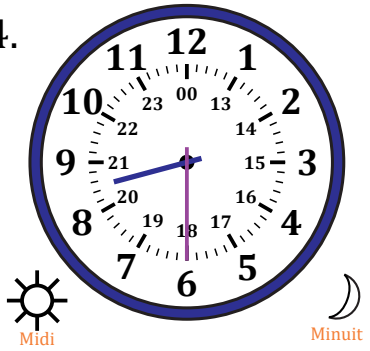

_____

5.
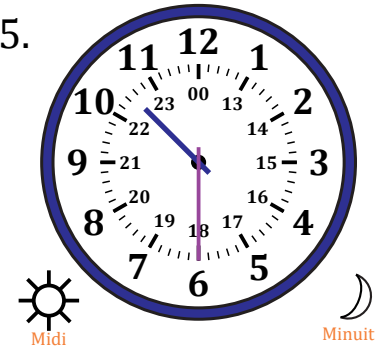

_____

6.
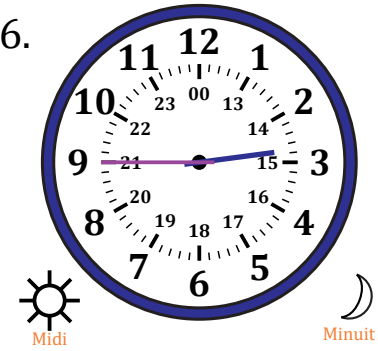

_____

7.
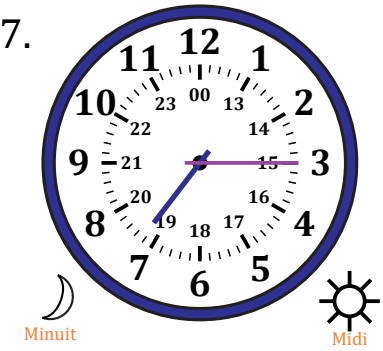

_____

8.
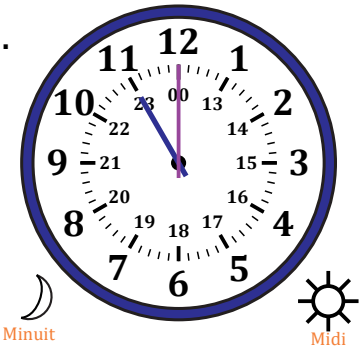

_____

9.
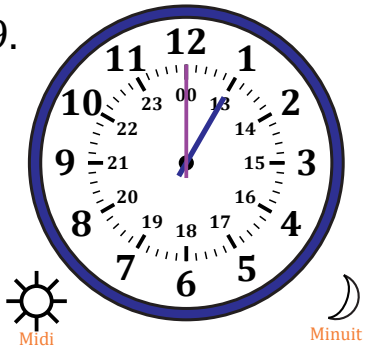

_____

10.
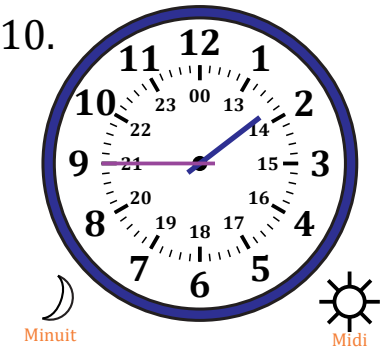

_____

11.
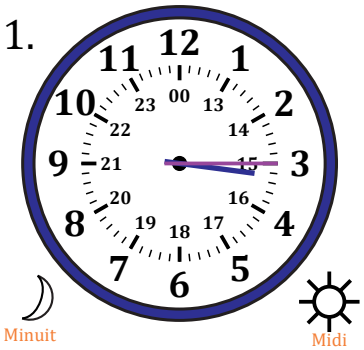

_____

12.
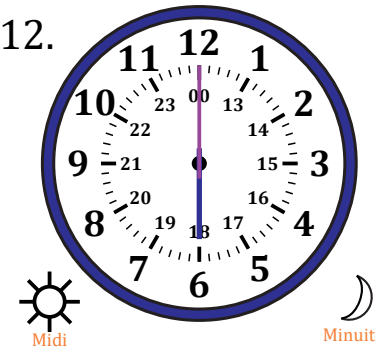

_____

Lecture d'une Horloge Analogique (F) Solutions

Nom: _____ Date: _____

Lisez chaque heure et écrivez-la dans l'espace sous l'horloge.

1. 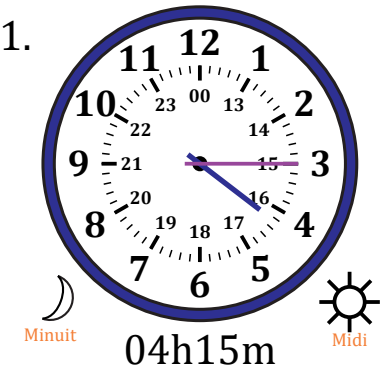

04h15m

2. 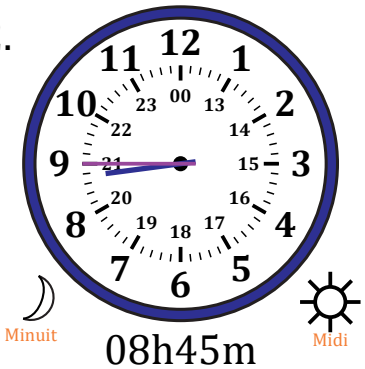

08h45m

3. 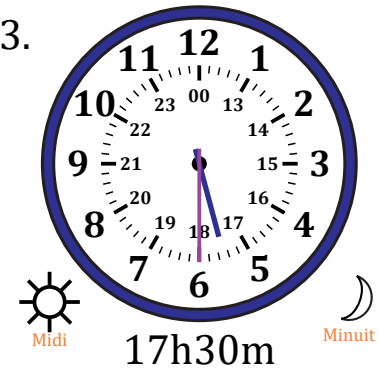

17h30m

4. 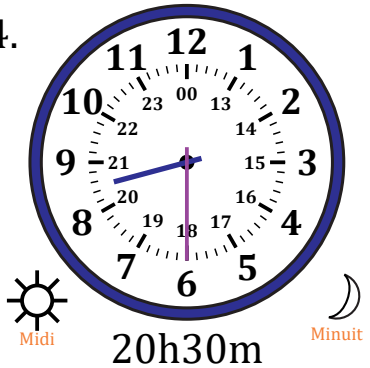

20h30m

5. 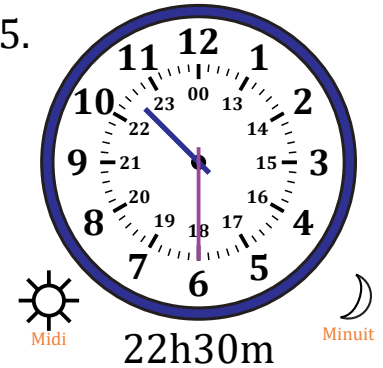

22h30m

6. 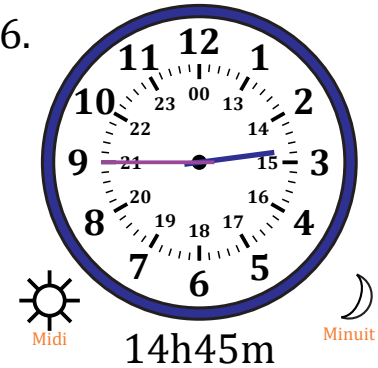

14h45m

7. 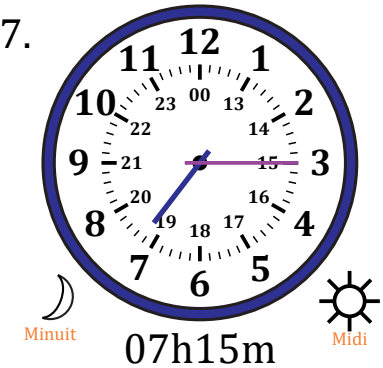

07h15m

8. 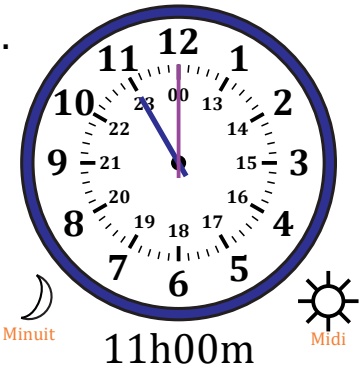

11h00m

9. 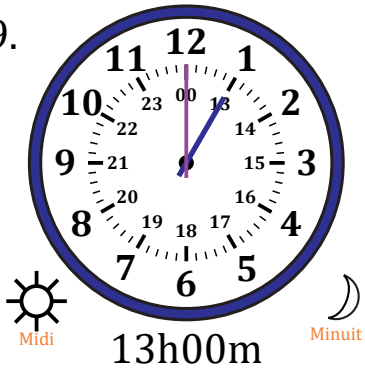

13h00m

10. 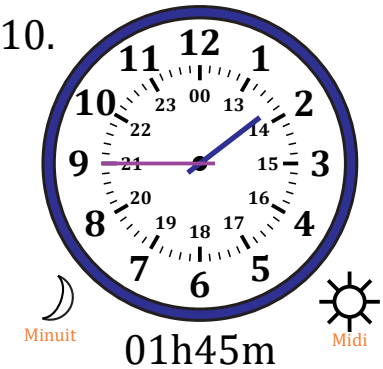

01h45m

11. 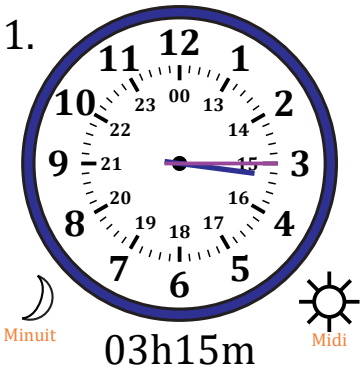

03h15m

12. 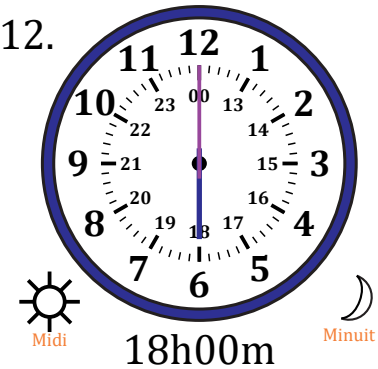

18h00m