Lecture d'une Horloge Analogique (C)

Nom: _____ Date: _____

Lisez chaque heure et écrivez-la dans l'espace sous l'horloge.

1.
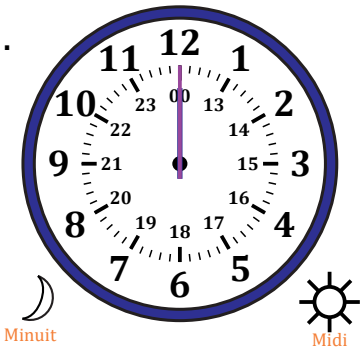

_____

2.
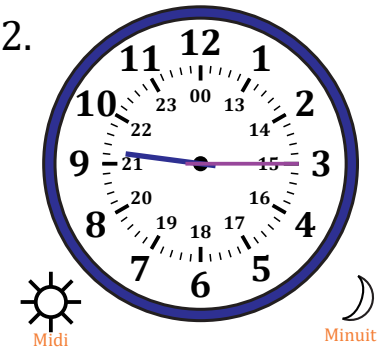

_____

3.
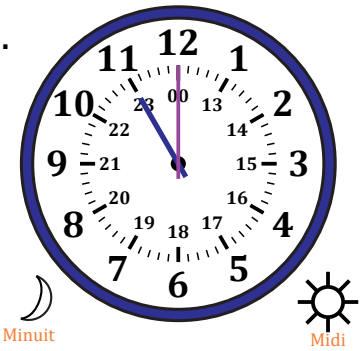

_____

4.
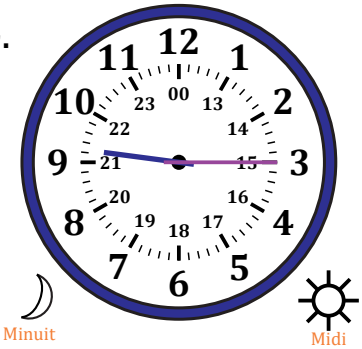

_____

5.
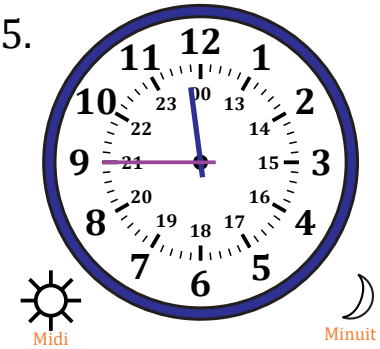

_____

6.
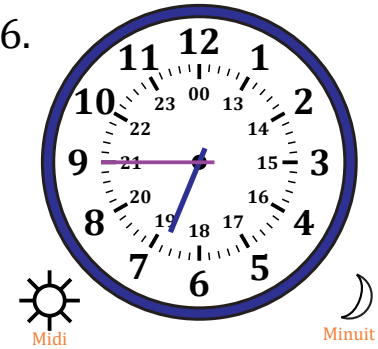

_____

7.
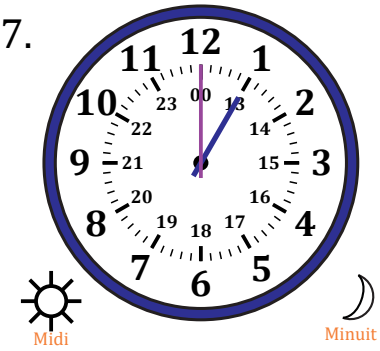

_____

8.
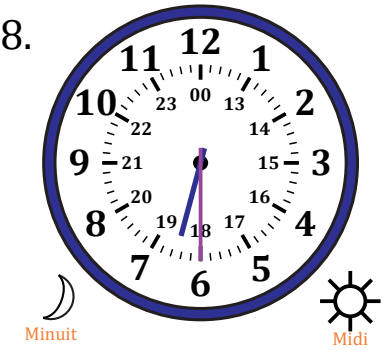

_____

9.
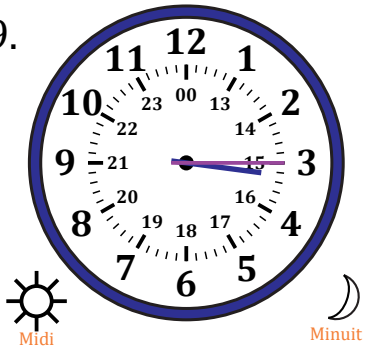

_____

10.
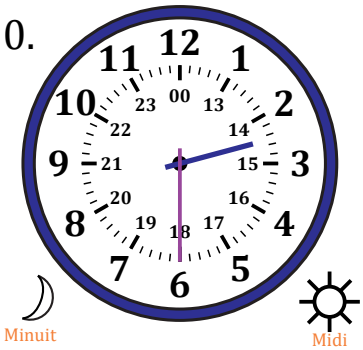

_____

11.
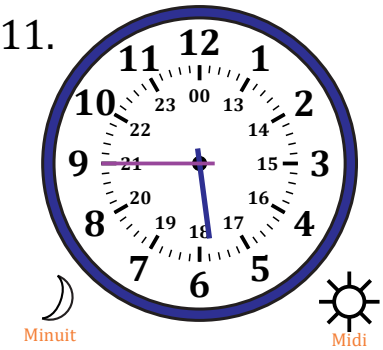

_____

12.
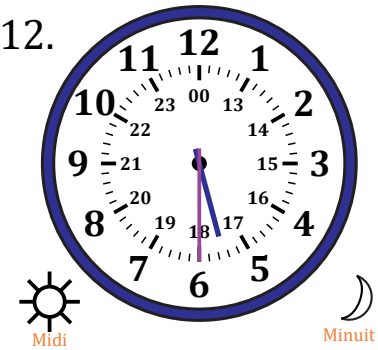

_____

Lecture d'une Horloge Analogique (C) Solutions

Nom: _____ Date: _____

Lisez chaque heure et écrivez-la dans l'espace sous l'horloge.

1. 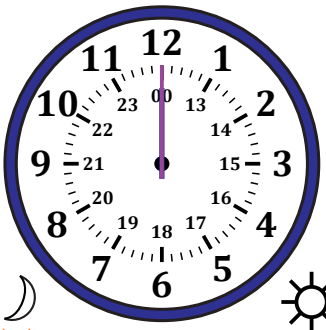

00h00m

2. 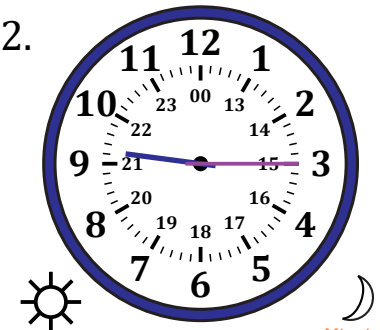

21h15m

3. 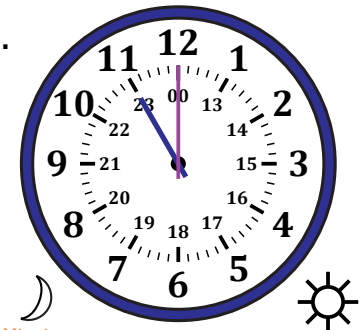

11h00m

4. 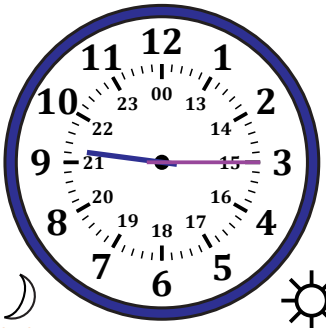

09h15m

5. 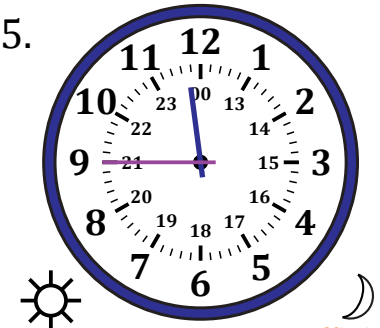

23h45m

6. 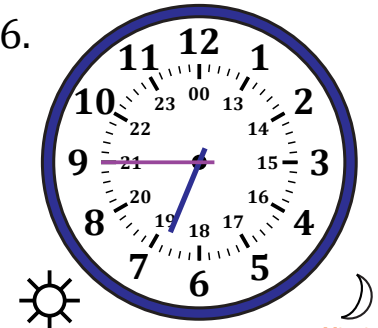

18h45m

7. 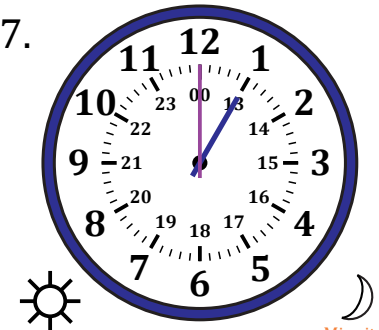

13h00m

8. 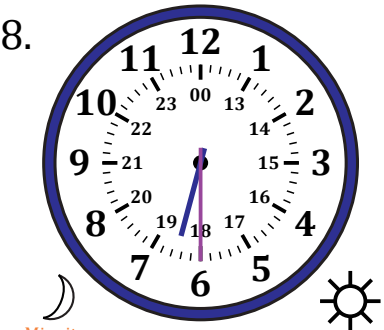

06h30m

9. 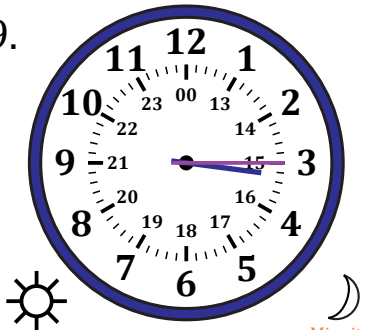

15h15m

10. 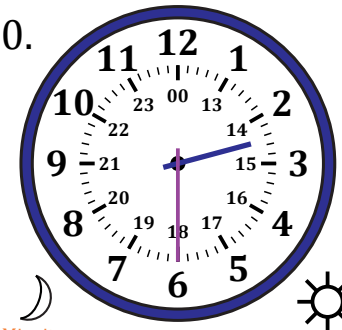

02h30m

11. 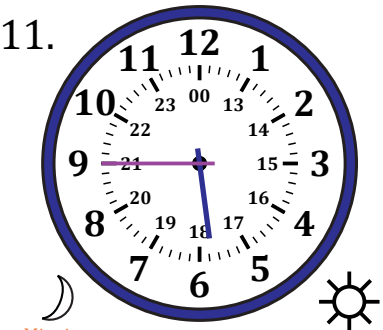

05h45m

12. 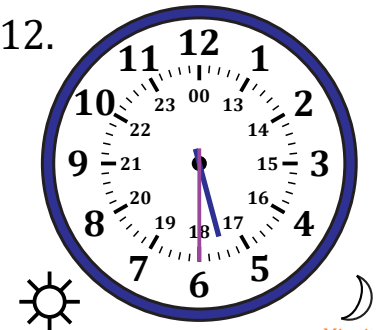

17h30m