Bissectrices Perpendiculaires (A)

Construisez la médiatrice pour chaque segment de ligne.

1.

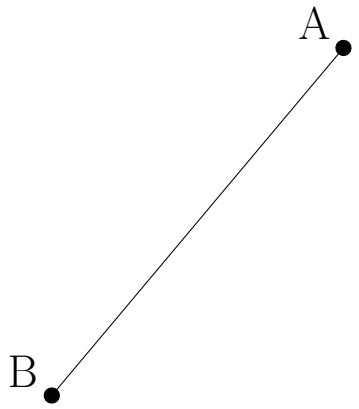

2.

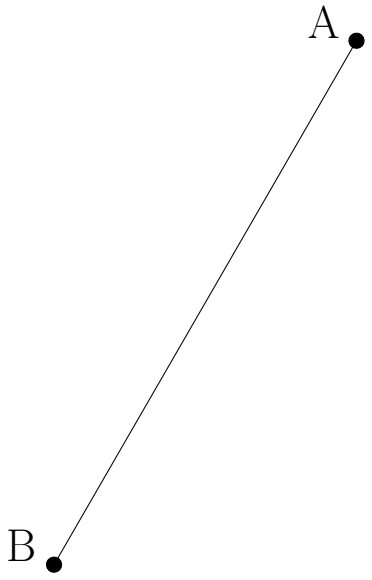

3.

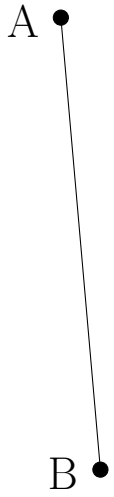

4.

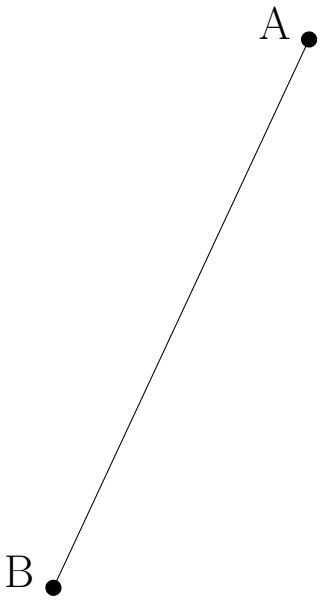