Fractions Équivalentes (C)

Nom: _____ Date: _____

Colorez le deuxième modèle de la même façon que le premier ensuite déterminez les fractions équivalentes.

1. 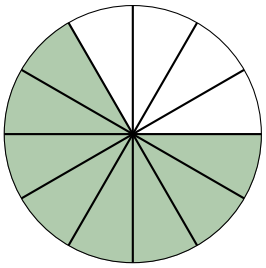 = 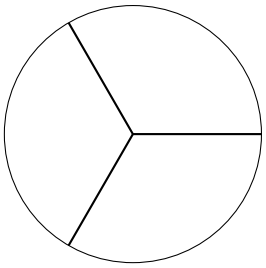 — = —

2. 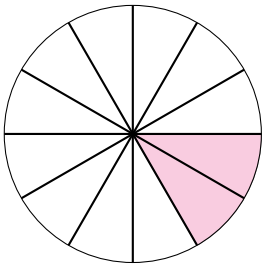 = 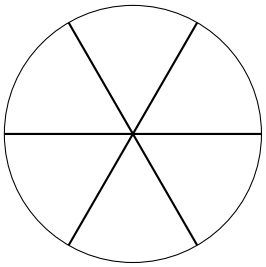 — = —

3. 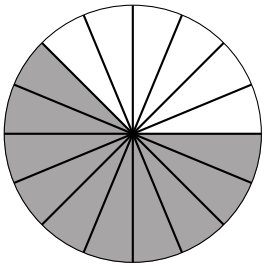 = 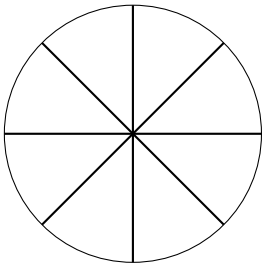 — = —

4. 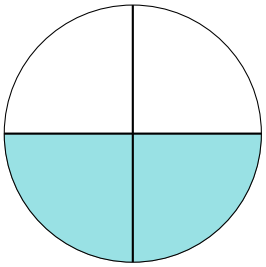 = 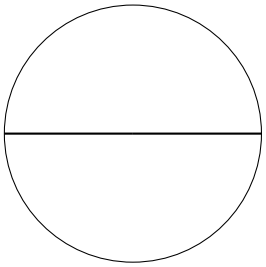 — = —

5. 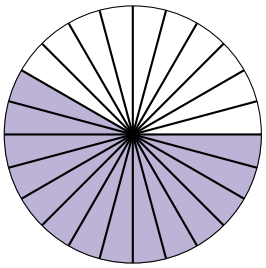 = 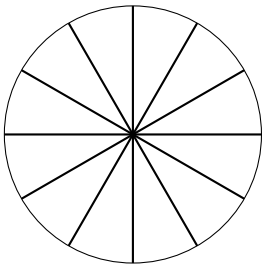 — = —

Fractions Équivalentes (C) Réponses

Nom: _____ Date: _____

Colorez le deuxième modèle de la même façon que le premier ensuite déterminez les fractions équivalentes.

1. 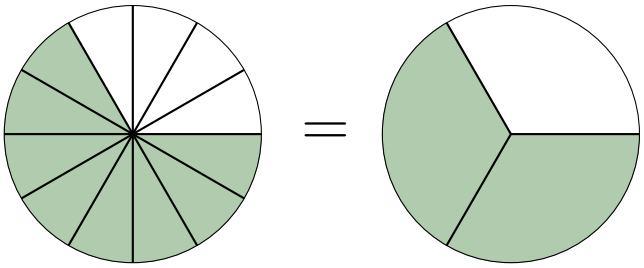

$\frac{2}{3} = \frac{8}{12}$

2. 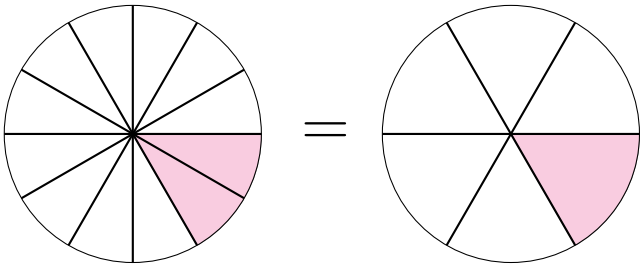

$\frac{1}{6} = \frac{2}{12}$

3. 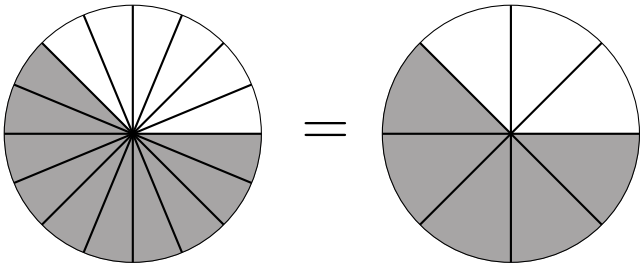

$\frac{5}{8} = \frac{10}{16}$

4. 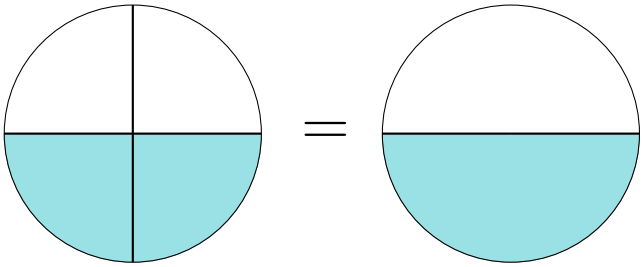

$\frac{1}{2} = \frac{2}{4}$

5. 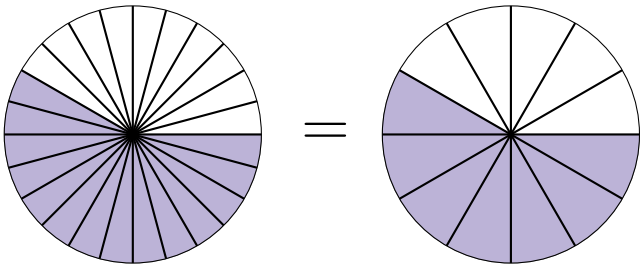

$\frac{7}{12} = \frac{14}{24}$