Coloriage des Fractions (A)

Colorez chaque groupe de figures pour représenter chaque fraction.

1.

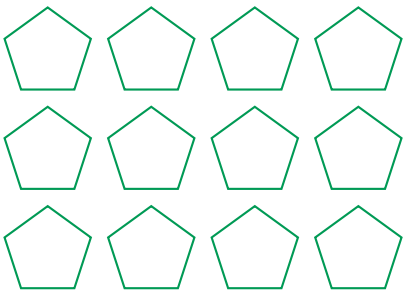

$\frac{3}{4}$

2.

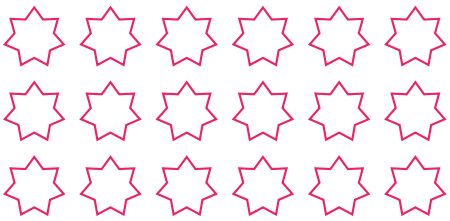

$\frac{1}{3}$

3.

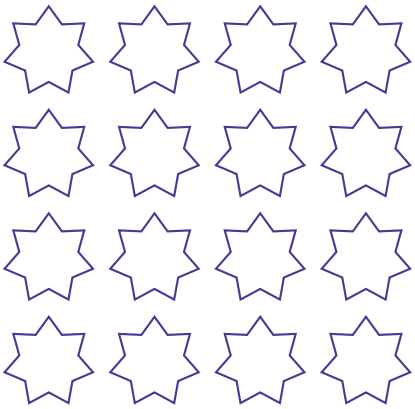

$\frac{1}{4}$

4.

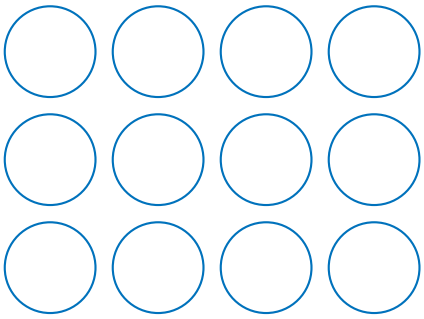

$\frac{1}{2}$

5.

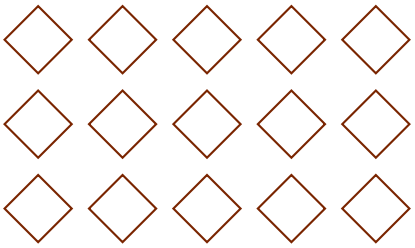

$\frac{2}{3}$

6.

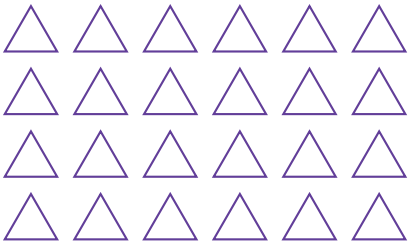

$\frac{1}{4}$

Coloriage des Fractions (A) Réponses

Colorez chaque groupe de figures pour représenter chaque fraction.

1.

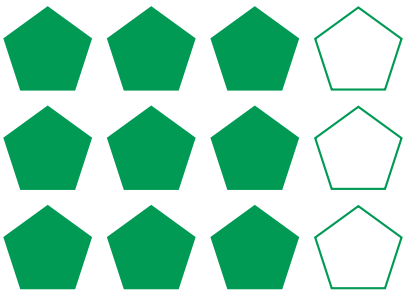

$\frac{3}{4}$

2.

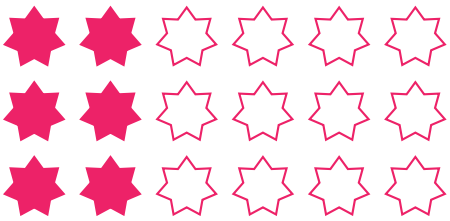

$\frac{1}{3}$

3.

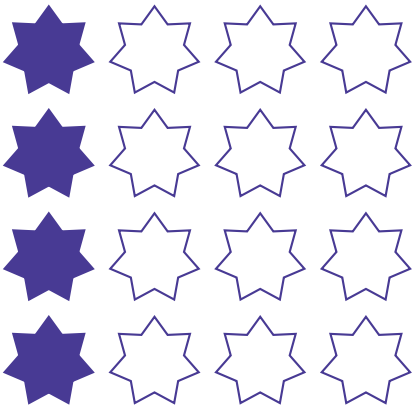

$\frac{1}{4}$

4.

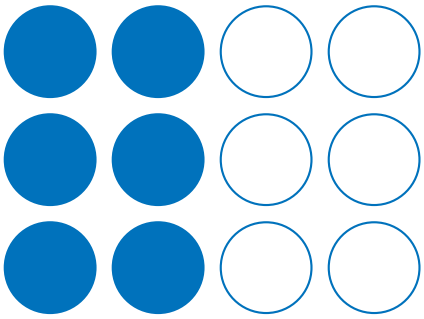

$\frac{1}{2}$

5.

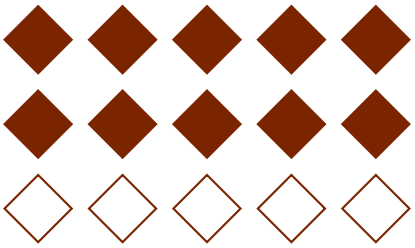

$\frac{2}{3}$

6.

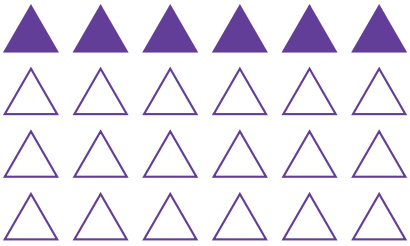

$\frac{1}{4}$

Coloriage des Fractions (B)

Colorez chaque groupe de figures pour représenter chaque fraction.

1.

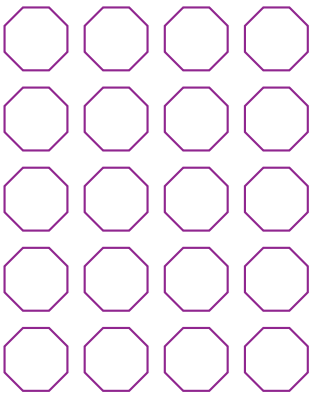

$\frac{3}{4}$

2.

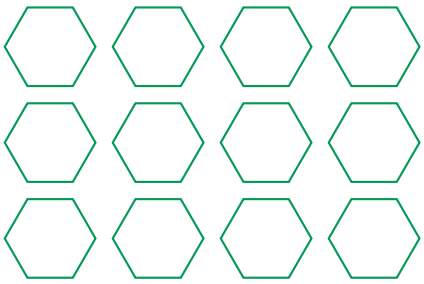

$\frac{1}{4}$

3.

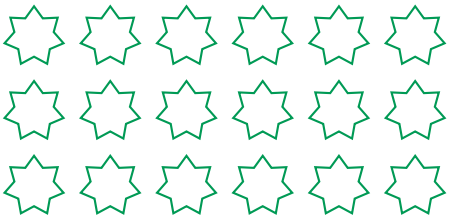

$\frac{2}{3}$

4.

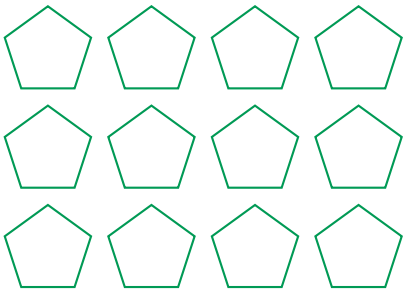

$\frac{1}{2}$

5.

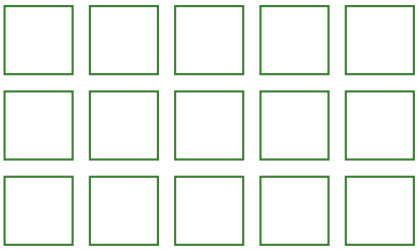

$\frac{1}{3}$

6.

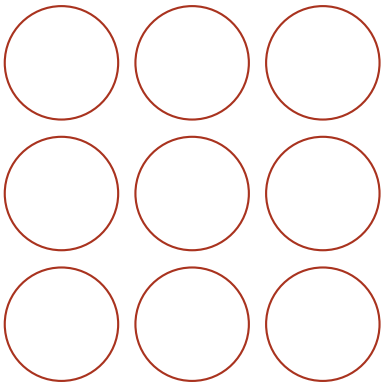

$\frac{1}{3}$

Coloriage des Fractions (B) Réponses

Colorez chaque groupe de figures pour représenter chaque fraction.

1.

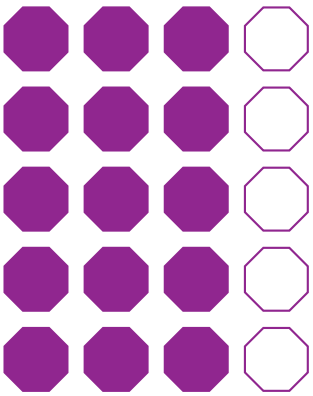

$\frac{3}{4}$

2.

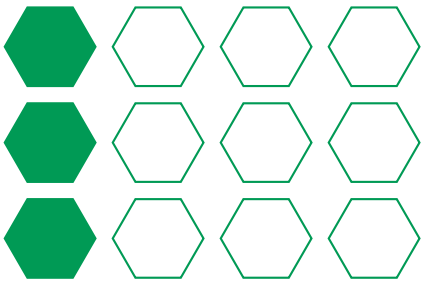

$\frac{1}{4}$

3.

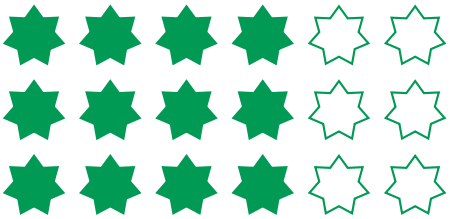

$\frac{2}{3}$

4.

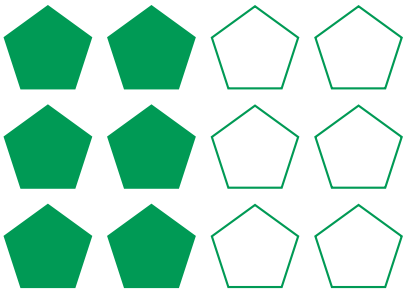

$\frac{1}{2}$

5.

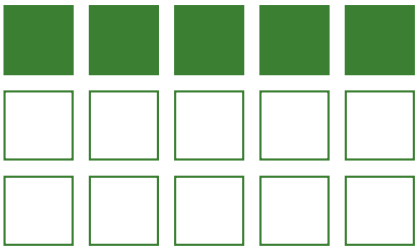

$\frac{1}{3}$

6.

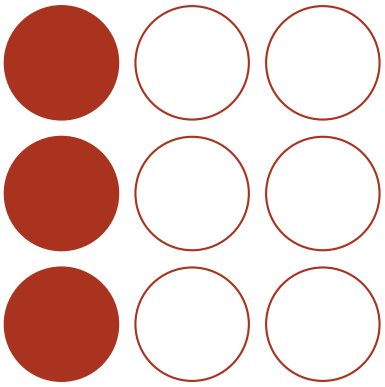

$\frac{1}{3}$

Coloriage des Fractions (C)

Colorez chaque groupe de figures pour représenter chaque fraction.

1.

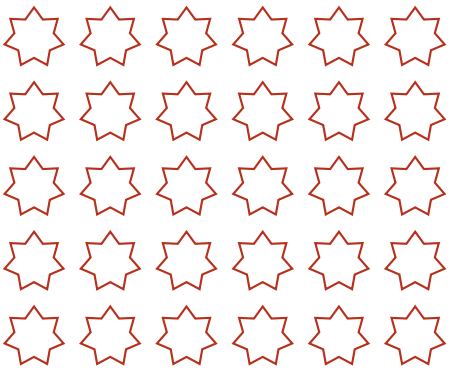

$\frac{1}{3}$

2.

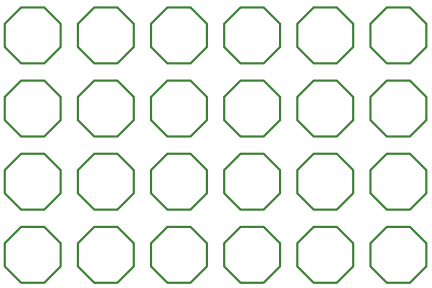

$\frac{1}{2}$

3.

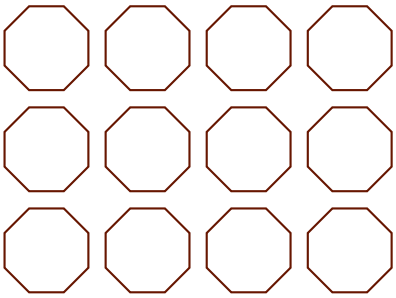

$\frac{2}{3}$

4.

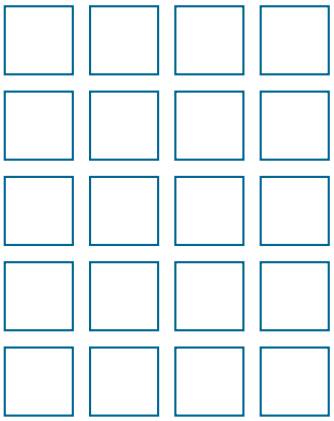

$\frac{3}{4}$

5.

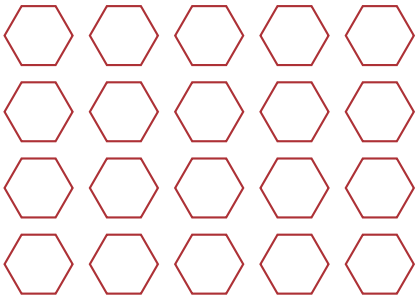

$\frac{3}{4}$

6.

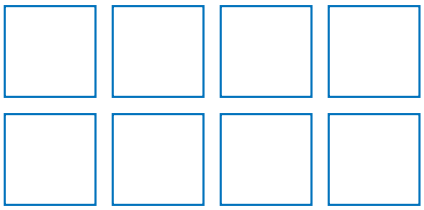

$\frac{1}{4}$

Coloriage des Fractions (C) Réponses

Colorez chaque groupe de figures pour représenter chaque fraction.

1.

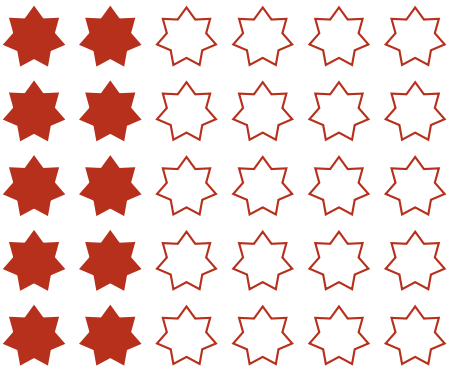

$\frac{1}{3}$

2.

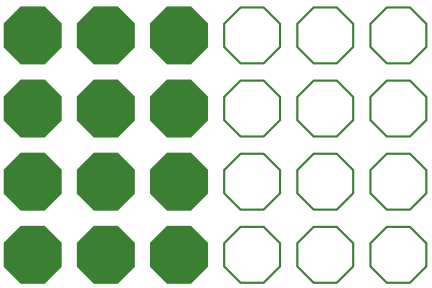

$\frac{1}{2}$

3.

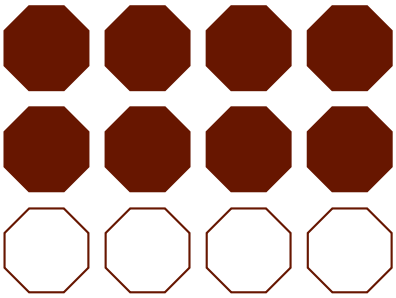

$\frac{2}{3}$

4.

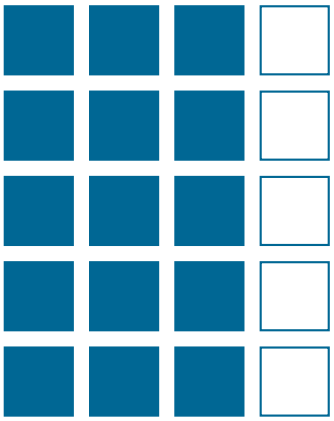

$\frac{3}{4}$

5.

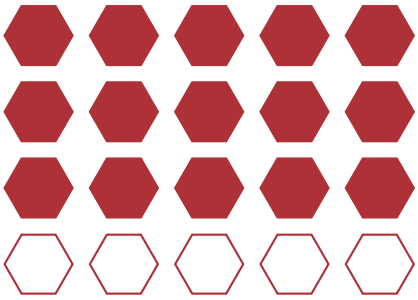

$\frac{3}{4}$

6.

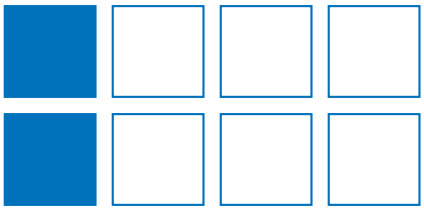

$\frac{1}{4}$

Coloriage des Fractions (D)

Colorez chaque groupe de figures pour représenter chaque fraction.

1.

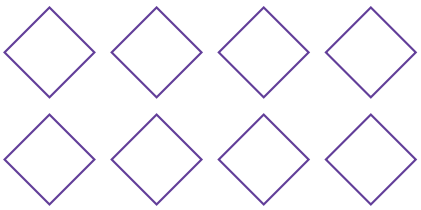

$\frac{1}{4}$

2.

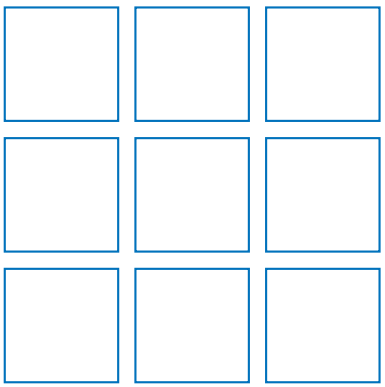

$\frac{2}{3}$

3.

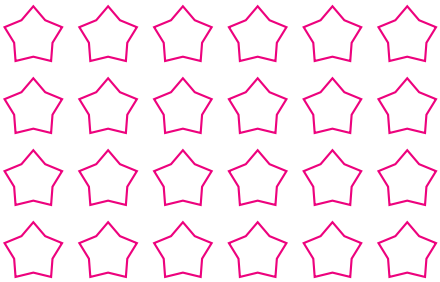

$\frac{1}{2}$

4.

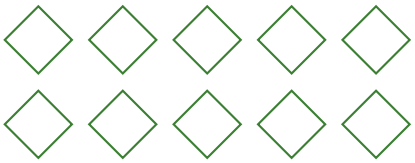

$\frac{1}{2}$

5.

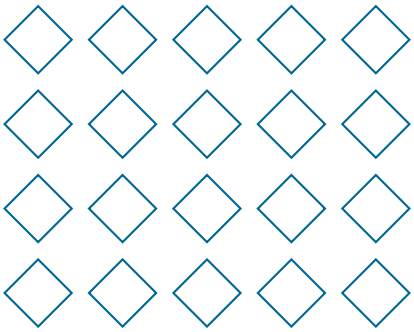

$\frac{3}{4}$

6.

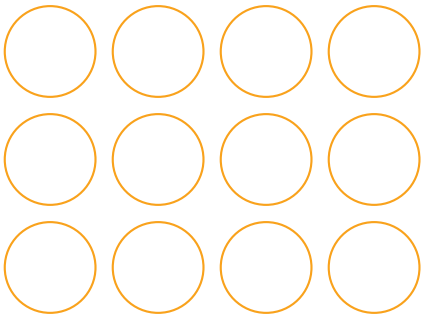

$\frac{1}{3}$

Coloriage des Fractions (D) Réponses

Colorez chaque groupe de figures pour représenter chaque fraction.

1.

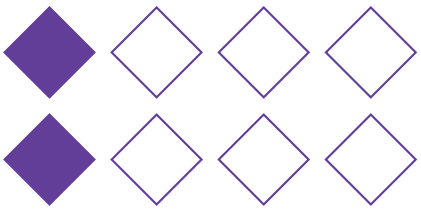

$\frac{1}{4}$

2.

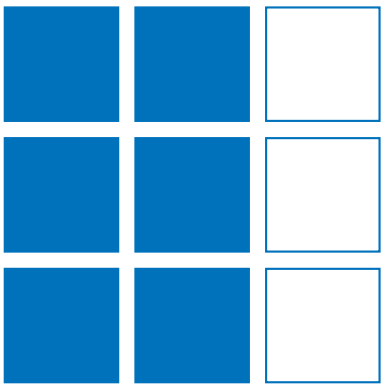

$\frac{2}{3}$

3.

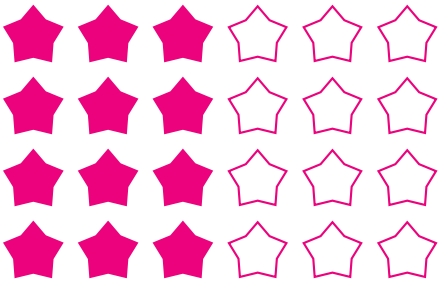

$\frac{1}{2}$

4.

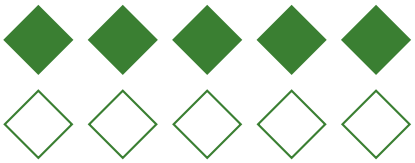

$\frac{1}{2}$

5.

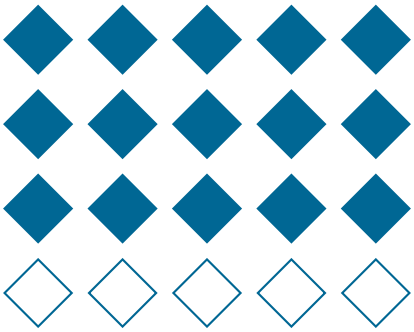

$\frac{3}{4}$

6.

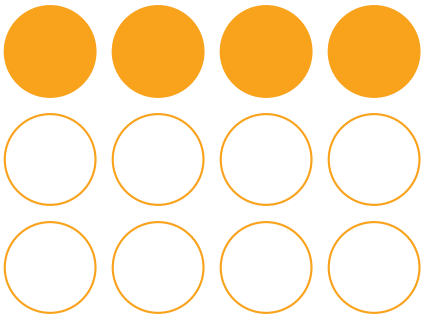

$\frac{1}{3}$

Coloriage des Fractions (E)

Colorez chaque groupe de figures pour représenter chaque fraction.

1.

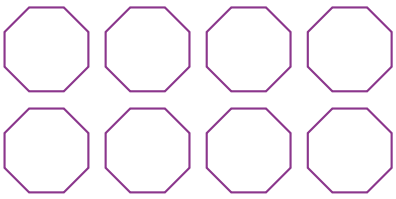

$\frac{1}{4}$

2.

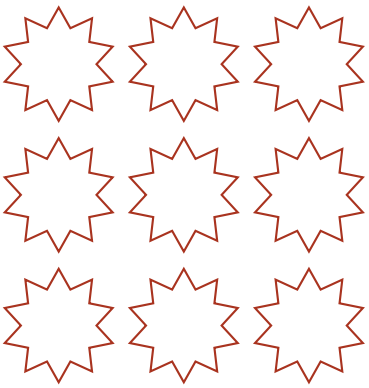

$\frac{1}{3}$

3.

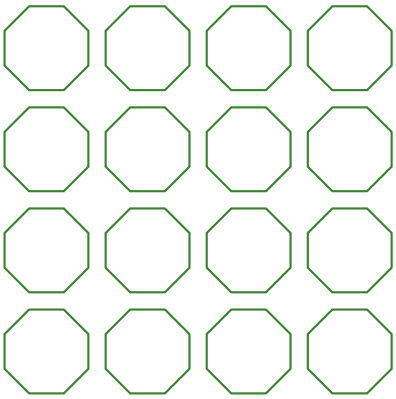

$\frac{3}{4}$

4.

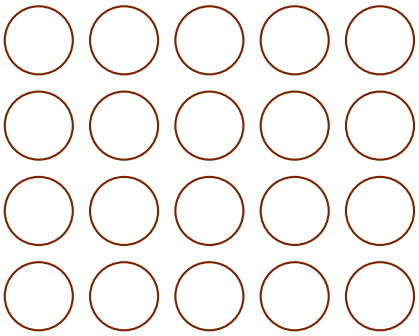

$\frac{3}{4}$

5.

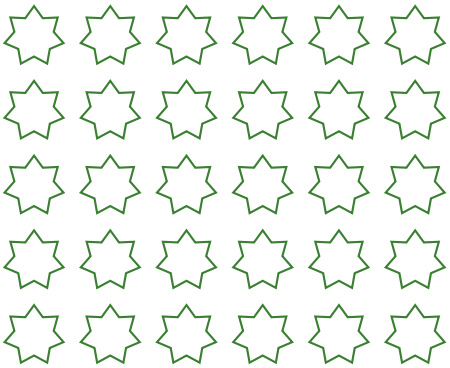

$\frac{2}{3}$

6.

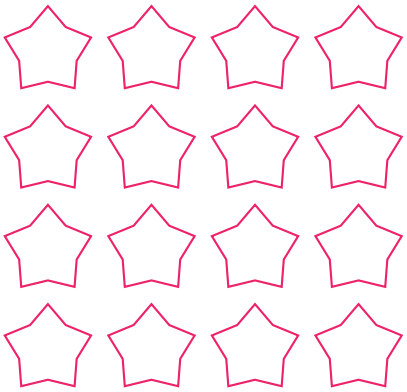

$\frac{1}{2}$

Coloriage des Fractions (E) Réponses

Colorez chaque groupe de figures pour représenter chaque fraction.

1.

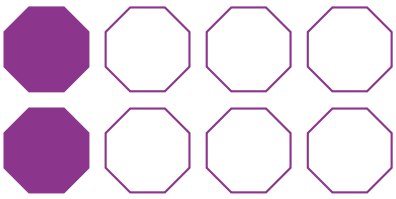

$\frac{1}{4}$

2.

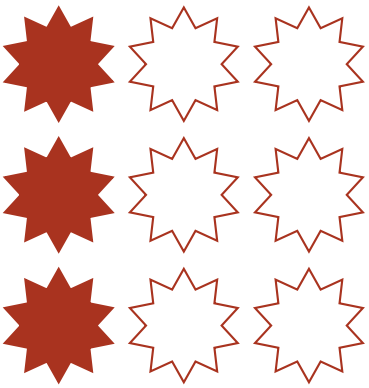

$\frac{1}{3}$

3.

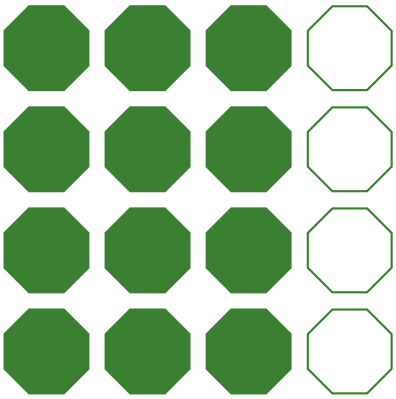

$\frac{3}{4}$

4.

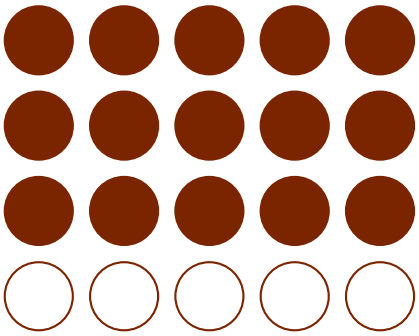

$\frac{3}{4}$

5.

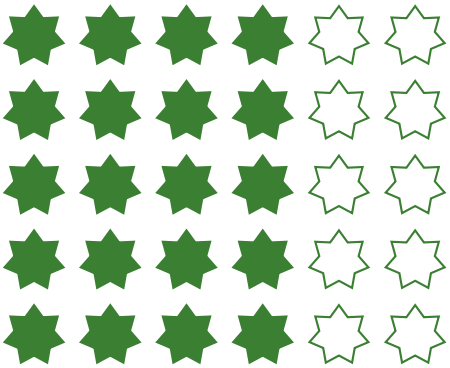

$\frac{2}{3}$

6.

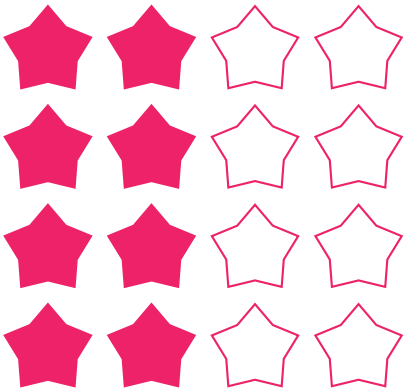

$\frac{1}{2}$

Coloriage des Fractions (F)

Colorez chaque groupe de figures pour représenter chaque fraction.

1.

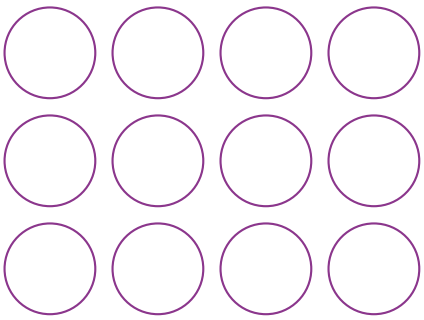

$\frac{1}{2}$

2.

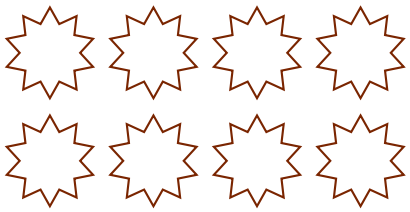

$\frac{1}{4}$

3.

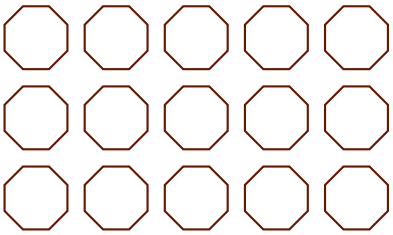

$\frac{2}{3}$

4.

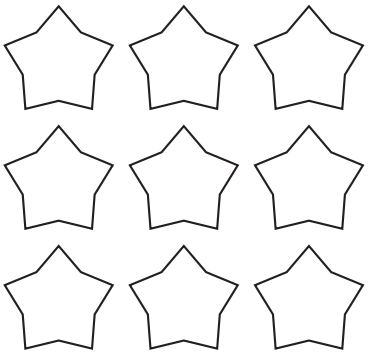

$\frac{1}{3}$

5.

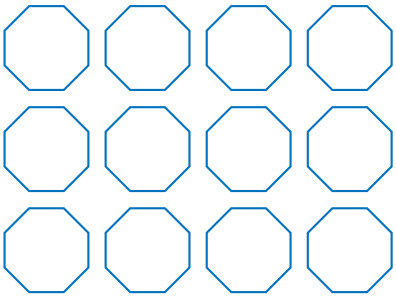

$\frac{1}{4}$

6.

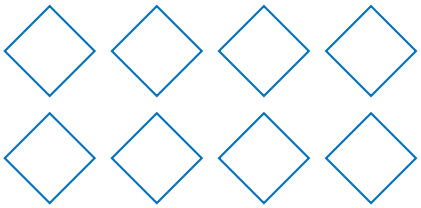

$\frac{3}{4}$

Coloriage des Fractions (F) Réponses

Colorez chaque groupe de figures pour représenter chaque fraction.

1.

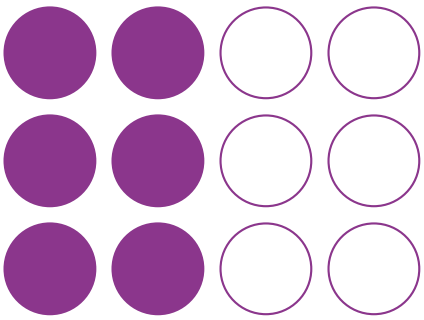

$\frac{1}{2}$

2.

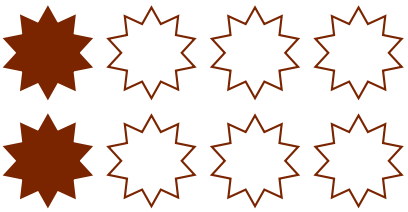

$\frac{1}{4}$

3.

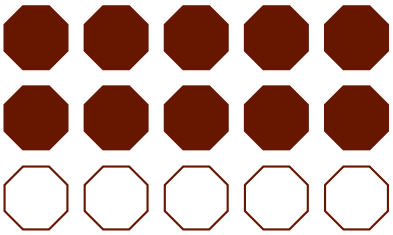

$\frac{2}{3}$

4.

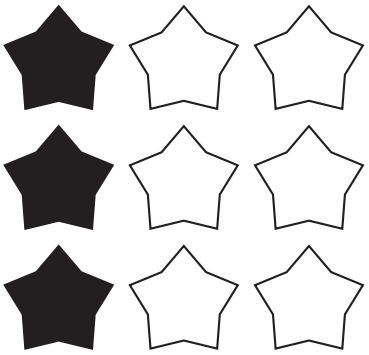

$\frac{1}{3}$

5.

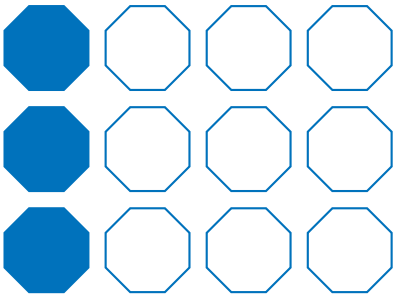

$\frac{1}{4}$

6.

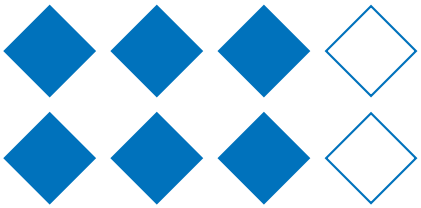

$\frac{3}{4}$

Coloriage des Fractions (G)

Colorez chaque groupe de figures pour représenter chaque fraction.

1.

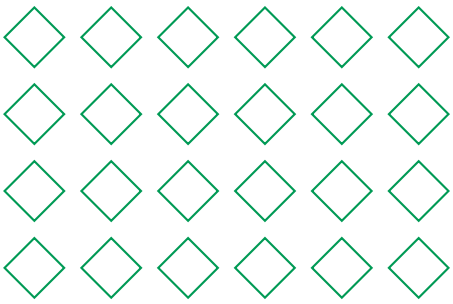

$\frac{3}{4}$

2.

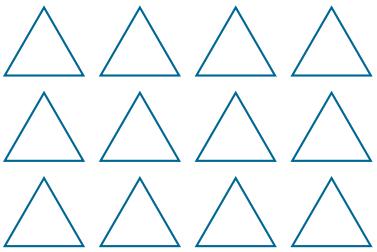

$\frac{1}{2}$

3.

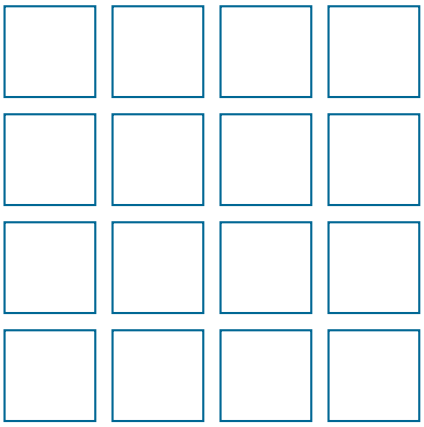

$\frac{1}{4}$

4.

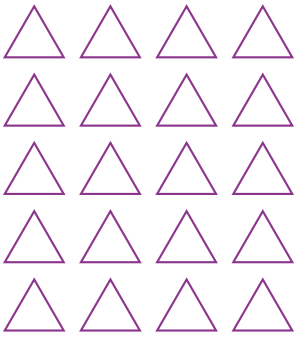

$\frac{1}{4}$

5.

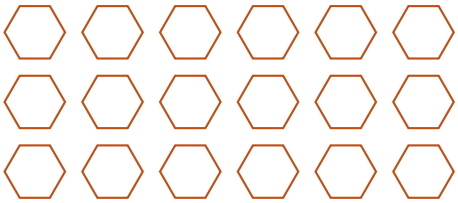

$\frac{1}{3}$

6.

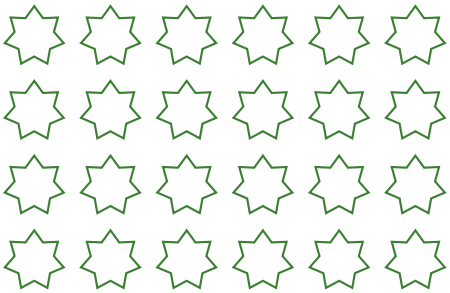

$\frac{2}{3}$

Coloriage des Fractions (G) Réponses

Colorez chaque groupe de figures pour représenter chaque fraction.

1.

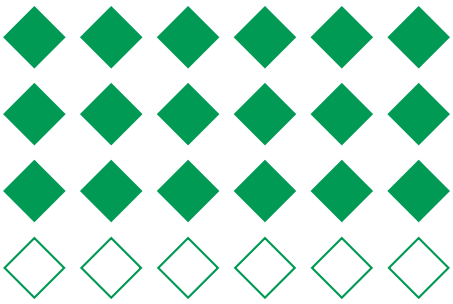

$\frac{3}{4}$

2.

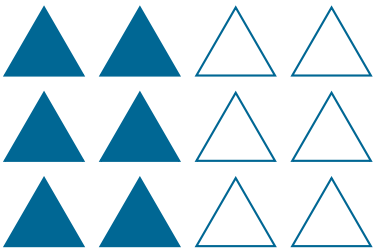

$\frac{1}{2}$

3.

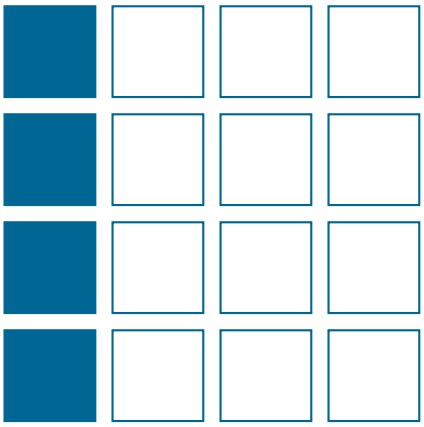

$\frac{1}{4}$

4.

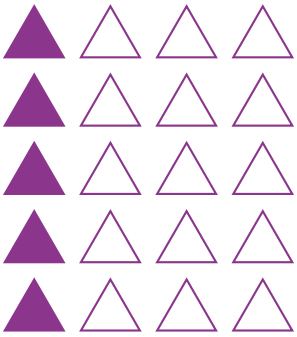

$\frac{1}{4}$

5.

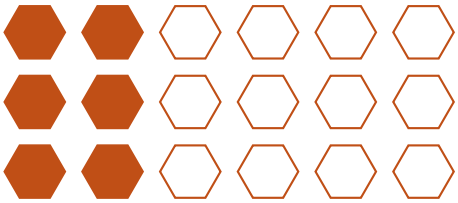

$\frac{1}{3}$

6.

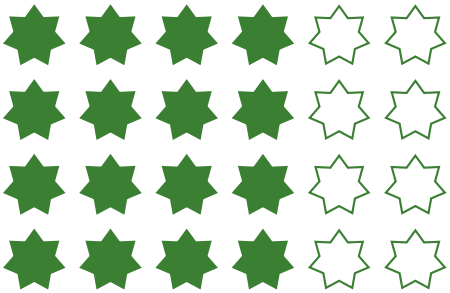

$\frac{2}{3}$

Coloriage des Fractions (H)

Colorez chaque groupe de figures pour représenter chaque fraction.

1.

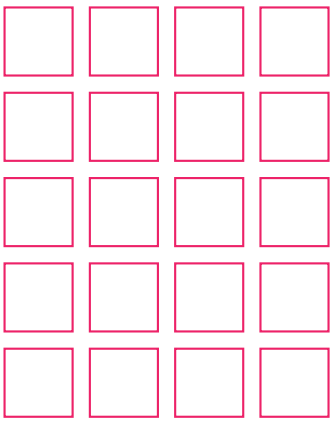

$\frac{1}{4}$

2.

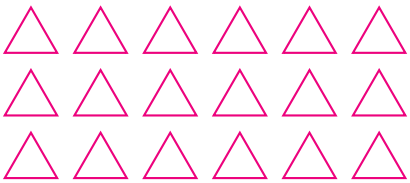

$\frac{1}{3}$

3.

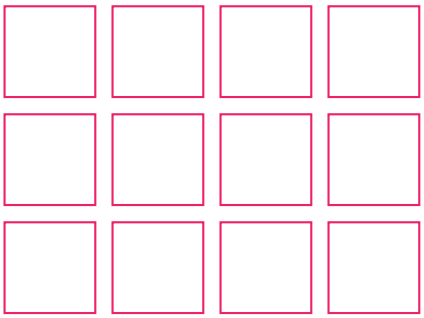

$\frac{2}{3}$

4.

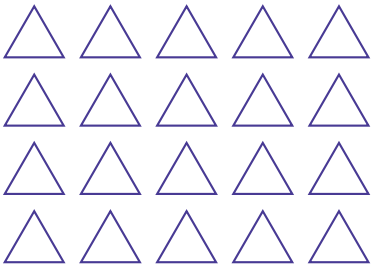

$\frac{3}{4}$

5.

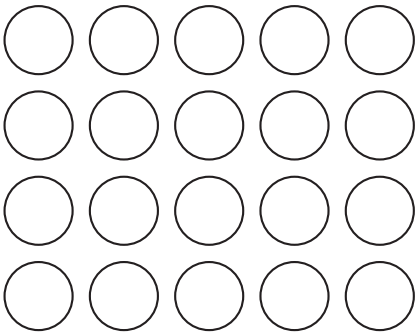

$\frac{1}{2}$

6.

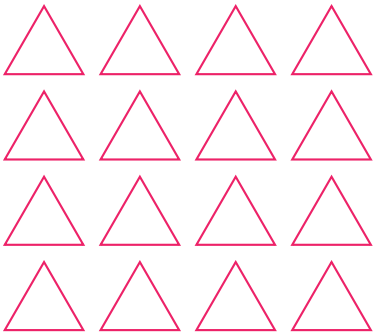

$\frac{3}{4}$

Coloriage des Fractions (H) Réponses

Colorez chaque groupe de figures pour représenter chaque fraction.

1.

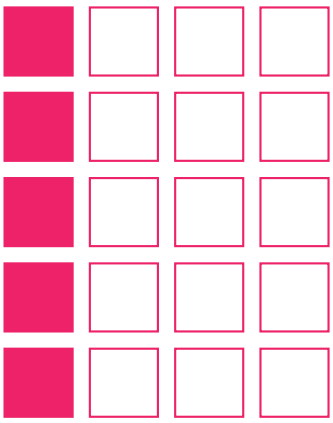

$\frac{1}{4}$

2.

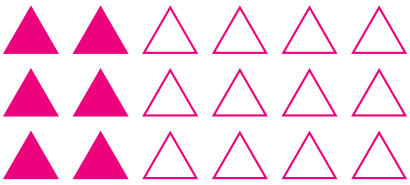

$\frac{1}{3}$

3.

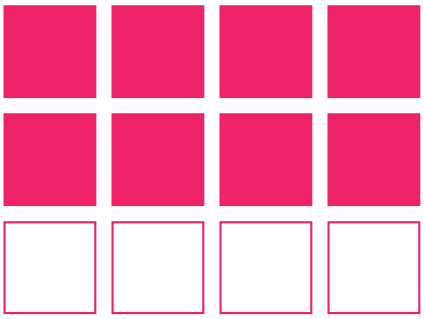

$\frac{2}{3}$

4.

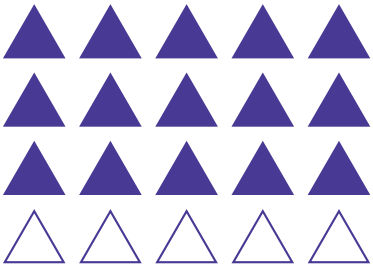

$\frac{3}{4}$

5.

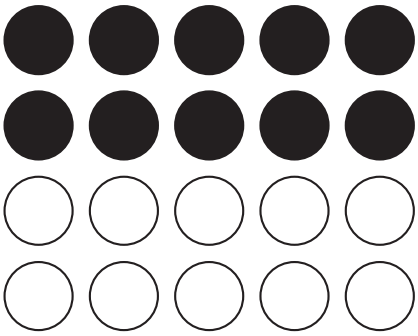

$\frac{1}{2}$

6.

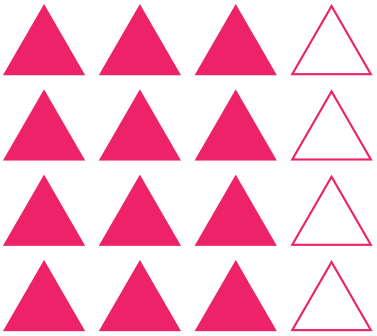

$\frac{3}{4}$

Coloriage des Fractions (I)

Colorez chaque groupe de figures pour représenter chaque fraction.

1.

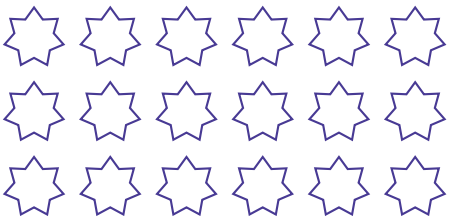

$\frac{1}{3}$

2.

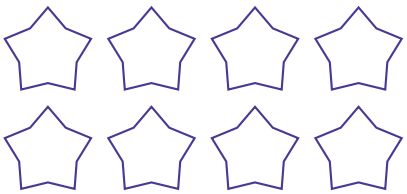

$\frac{3}{4}$

3.

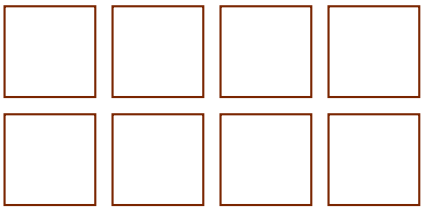

$\frac{1}{4}$

4.

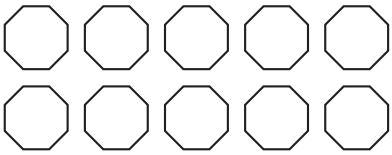

$\frac{1}{2}$

5.

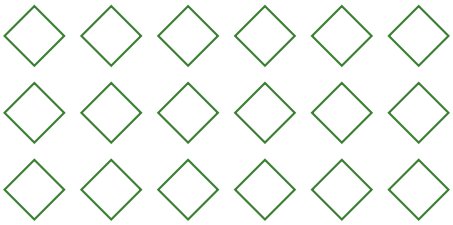

$\frac{1}{3}$

6.

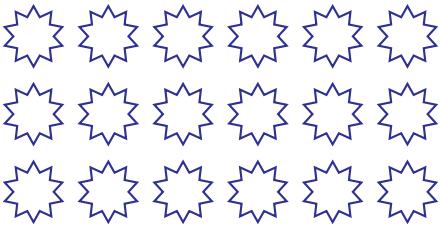

$\frac{2}{3}$

Coloriage des Fractions (I) Réponses

Colorez chaque groupe de figures pour représenter chaque fraction.

1.

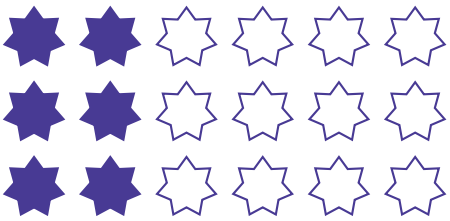

$\frac{1}{3}$

2.

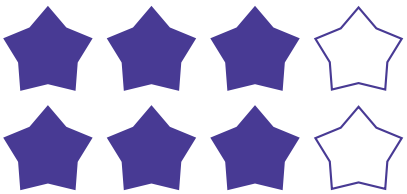

$\frac{3}{4}$

3.

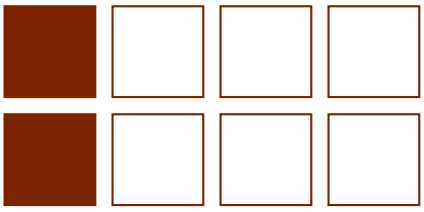

$\frac{1}{4}$

4.

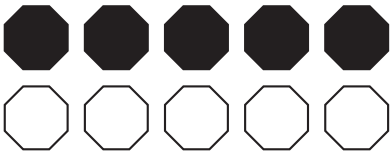

$\frac{1}{2}$

5.

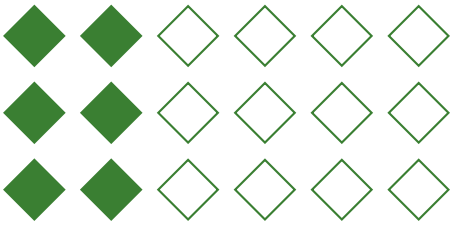

$\frac{1}{3}$

6.

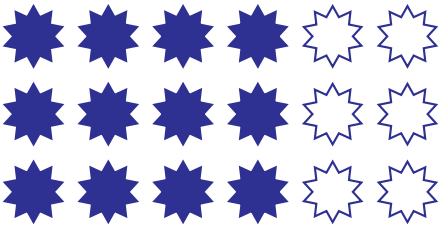

$\frac{2}{3}$

Coloriage des Fractions (J)

Colorez chaque groupe de figures pour représenter chaque fraction.

1.

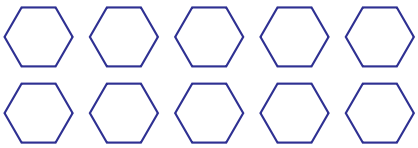

$\frac{1}{2}$

2.

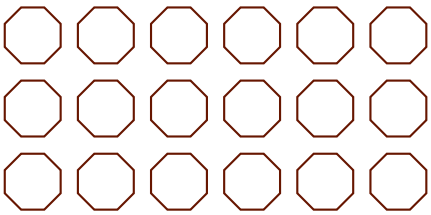

$\frac{2}{3}$

3.

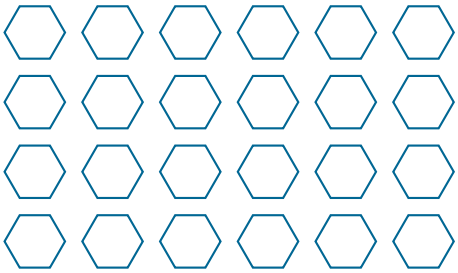

$\frac{3}{4}$

4.

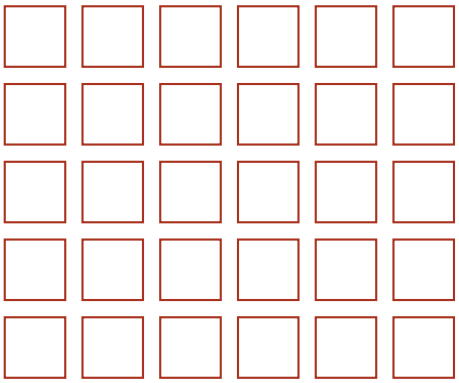

$\frac{1}{3}$

5.

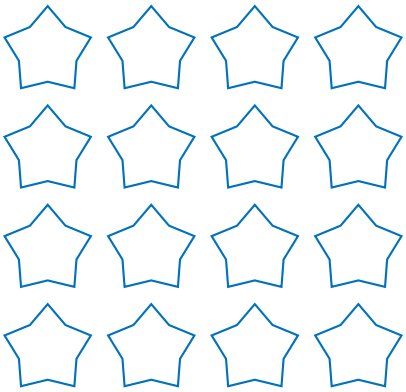

$\frac{1}{4}$

6.

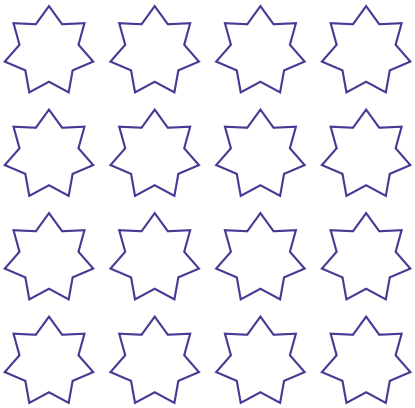

$\frac{1}{4}$

Coloriage des Fractions (J) Réponses

Colorez chaque groupe de figures pour représenter chaque fraction.

1.

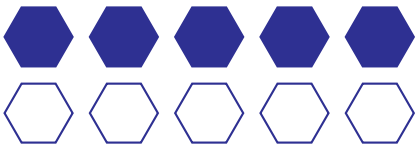

$\frac{1}{2}$

2.

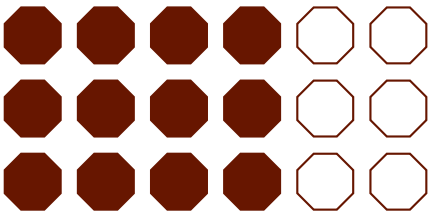

$\frac{2}{3}$

3.

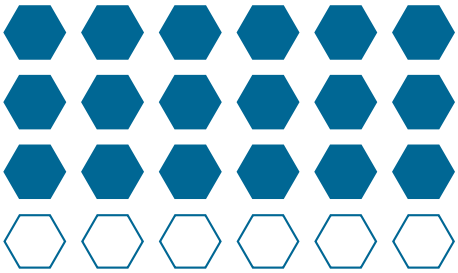

$\frac{3}{4}$

4.

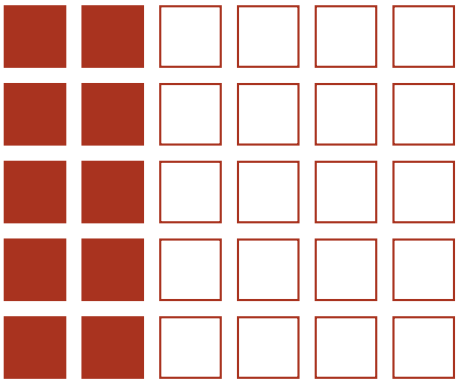

$\frac{1}{3}$

5.

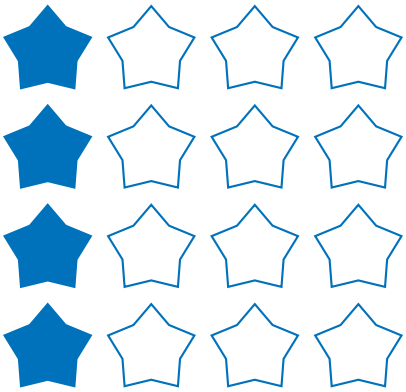

$\frac{1}{4}$

6.

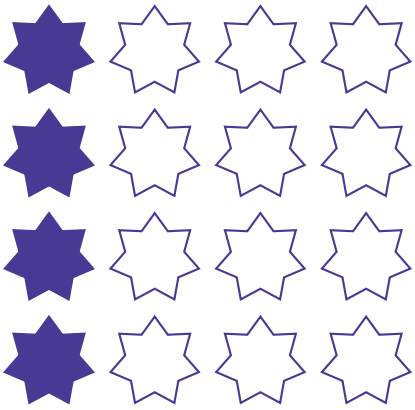

$\frac{1}{4}$