Représentation de Nombres (B)

Quel nombre est représenté par chaque groupe de blocs ci-dessous?

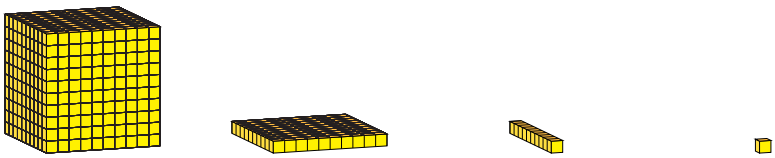

1000 100 10 1

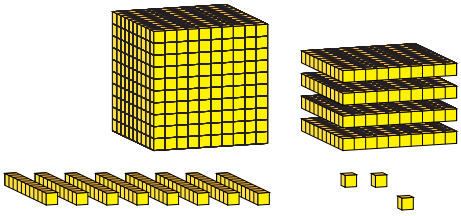

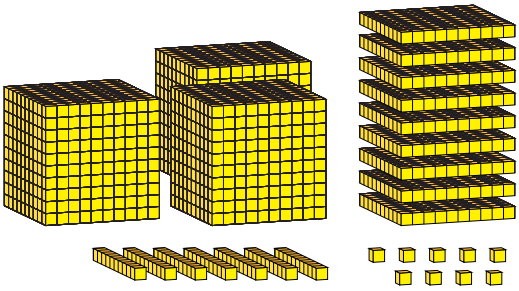

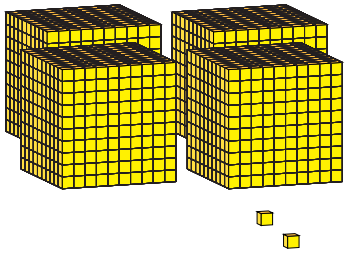

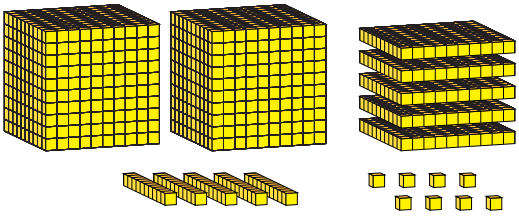

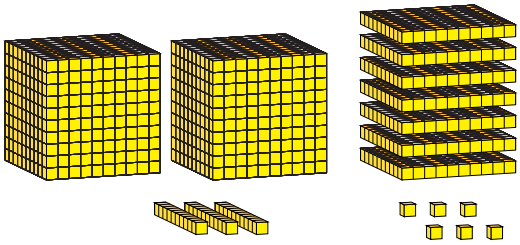

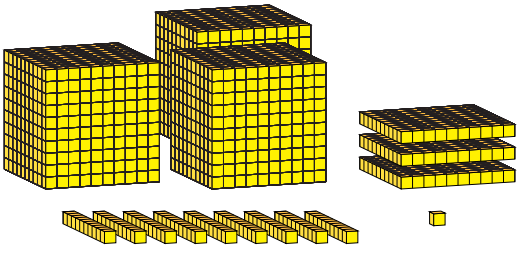

Représentation de Nombres (B) Réponses

Quel nombre est représenté par chaque groupe de blocs ci-dessous?

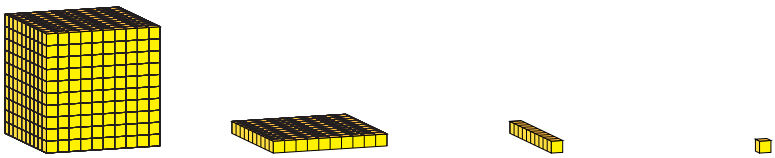

1000 100 10 1

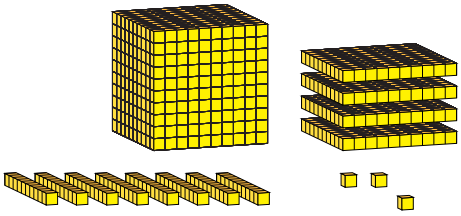

1483

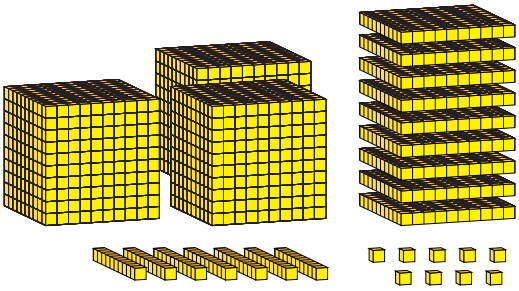

3979

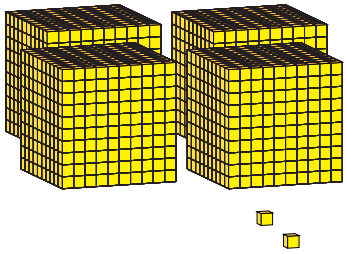

4002

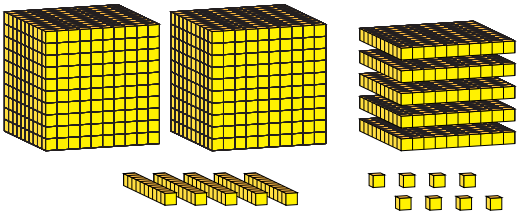

2558

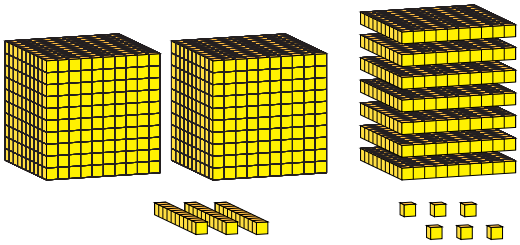

2736

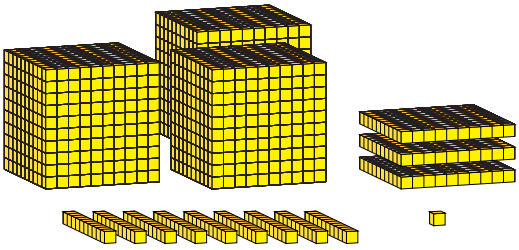

3391