Place d'Aiguiles sur Une Horloge Analogique (F)

Nom: _____ Date: _____

Placer les aiguilles de l'horloge pour qu'elles montrent le temps indiqué.

1.

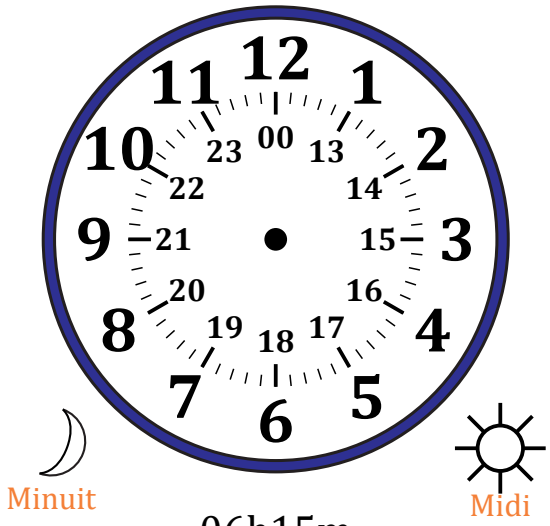

06h15m

2.

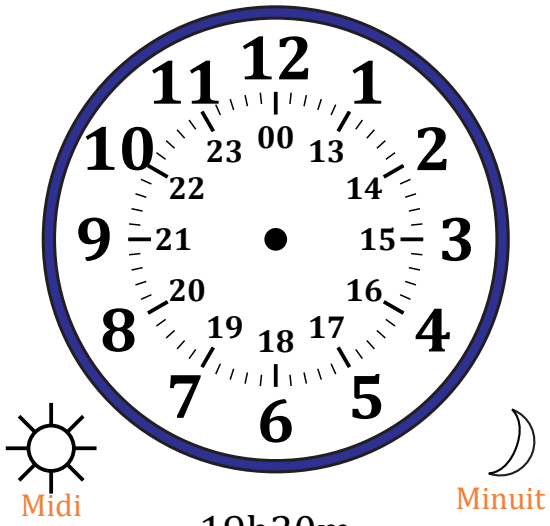

19h30m

3.

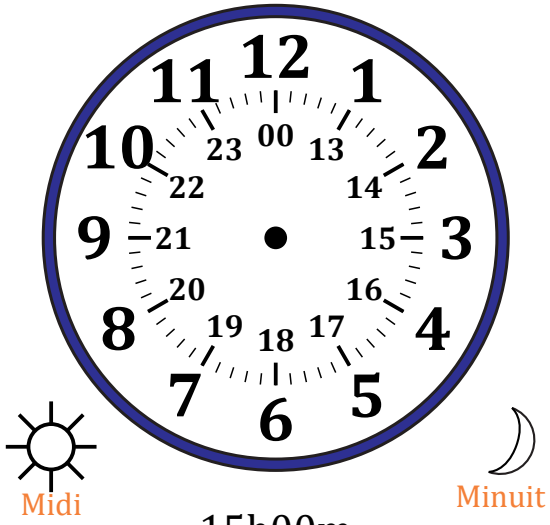

15h00m

4.

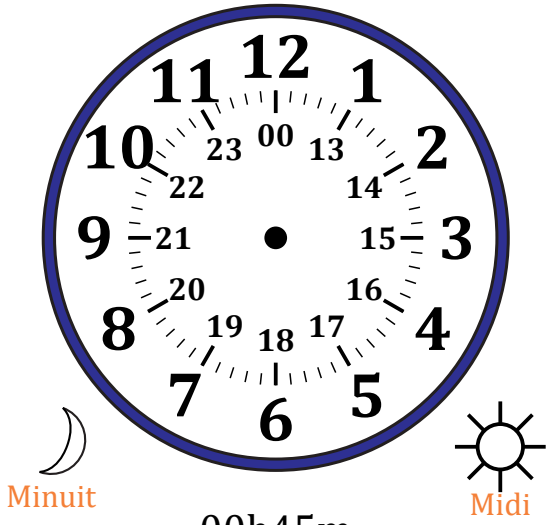

00h45m

Place d'Aiguiles sur Une Horloge Analogique (F) Solutions

Nom: _____ Date: _____

Placer les aiguilles de l'horloge pour qu'elles montrent le temps indiqué.

1.

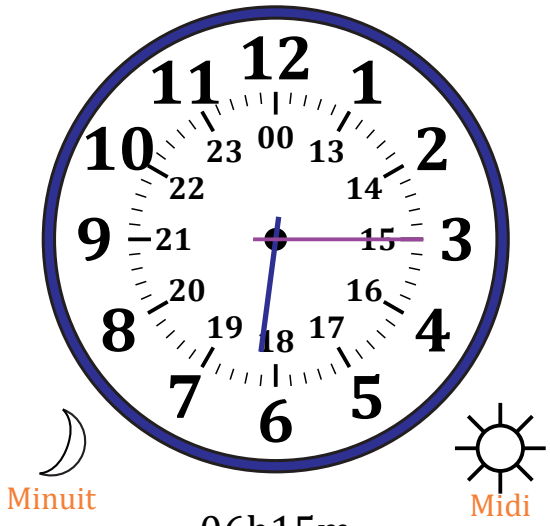

06h15m

2.

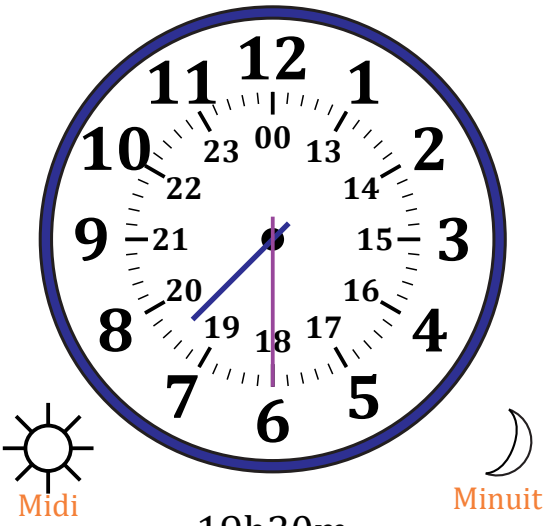

19h30m

3.

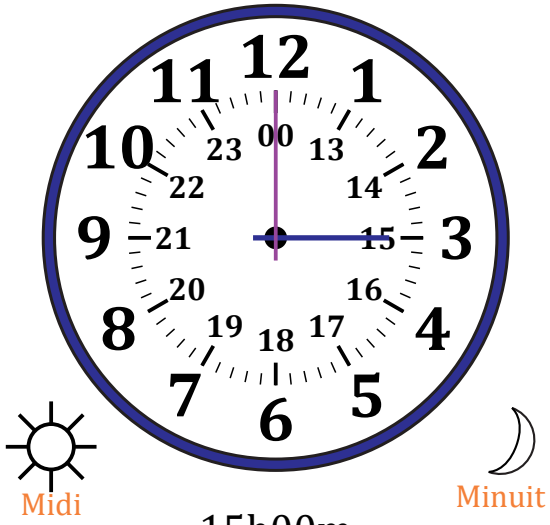

15h00m

4.

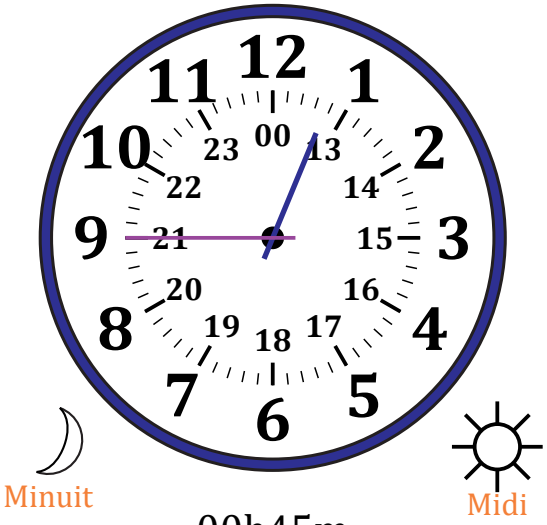

00h45m