Place d'Aiguiles sur Une Horloge Analogique (E)

Nom: _____ Date: _____

Placer les aiguilles de l'horloge pour qu'elles montrent le temps indiqué.

1.
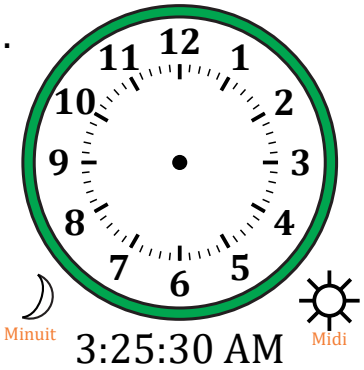

3:25:30 AM

2.
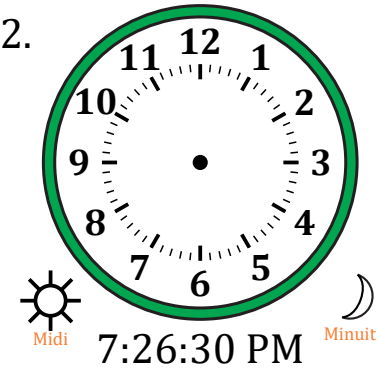

7:26:30 PM

3.
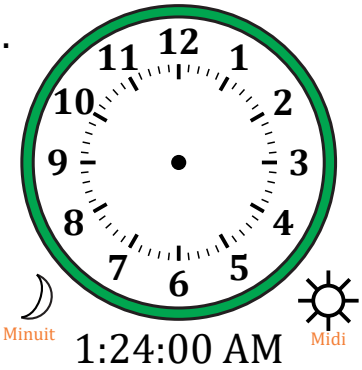

1:24:00 AM

4.
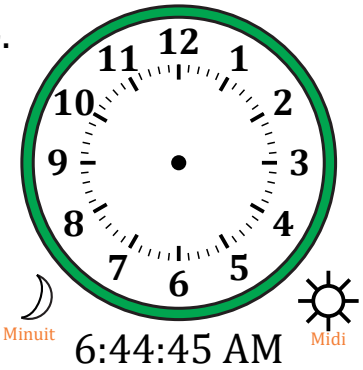

6:44:45 AM

5.
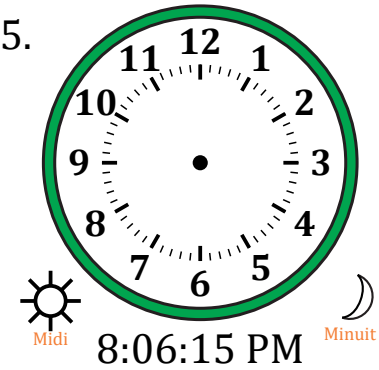

8:06:15 PM

6.
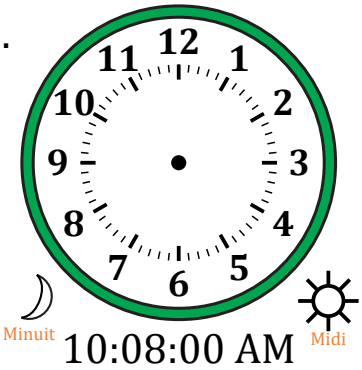

10:08:00 AM

7.
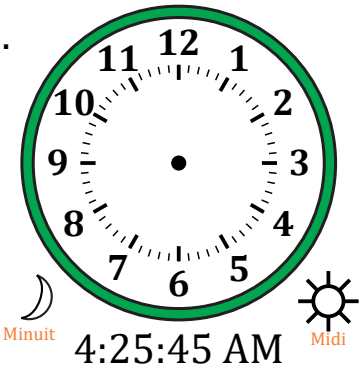

4:25:45 AM

8.
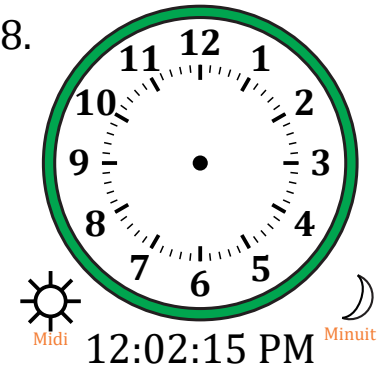

12:02:15 PM

9.
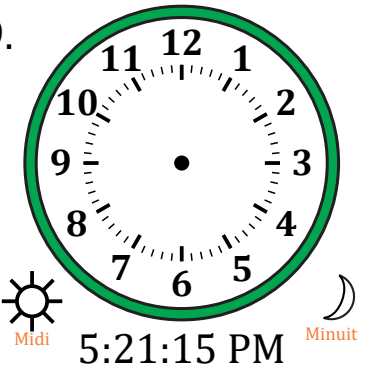

5:21:15 PM

10.
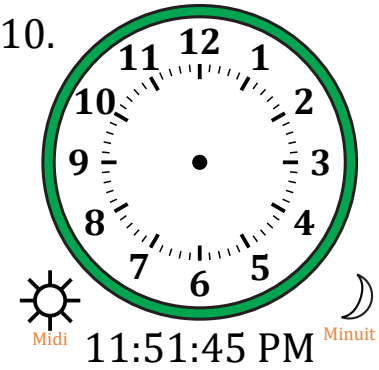

11:51:45 PM

11.
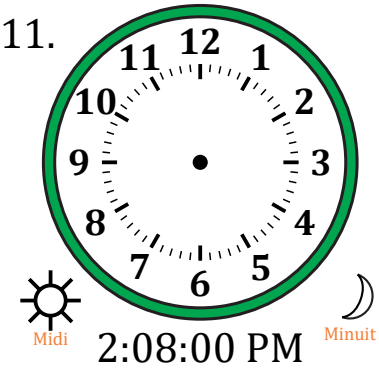

2:08:00 PM

12.
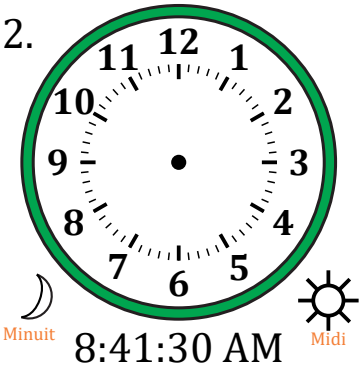

8:41:30 AM

Place d'Aiguiles sur Une Horloge Analogique (E) Solutions

Nom: _____ Date: _____

Placer les aiguilles de l'horloge pour qu'elles montrent le temps indiqué.

1.
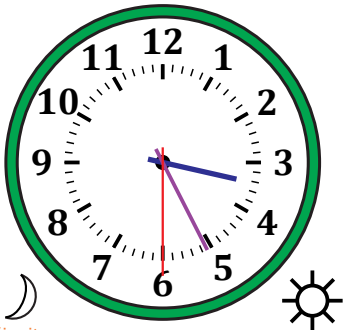

3:25:30 AM

2.
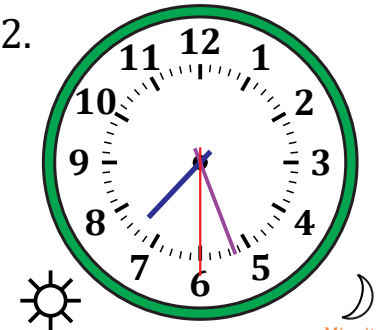

7:26:30 PM

3.
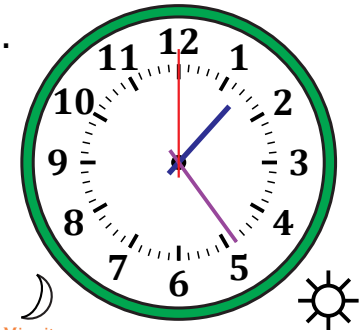

1:24:00 AM

4.
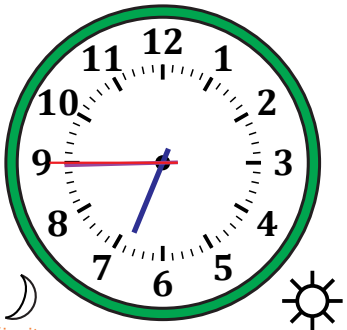

6:44:45 AM

5.
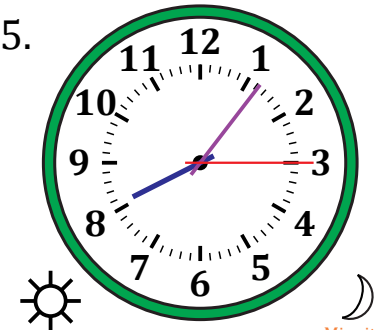

8:06:15 PM

6.
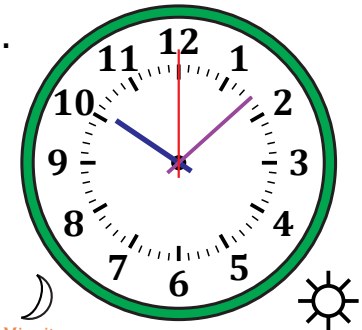

10:08:00 AM

7.
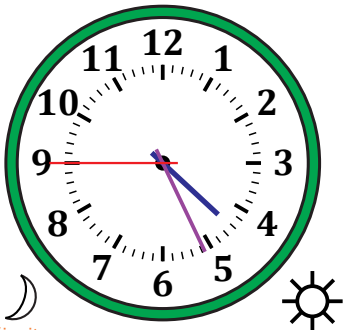

4:25:45 AM

8.
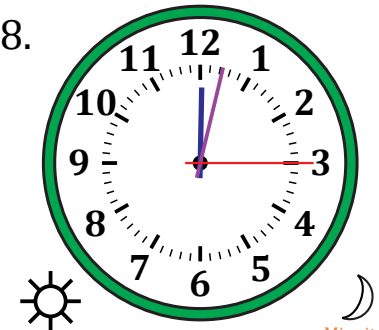

12:02:15 PM

9.
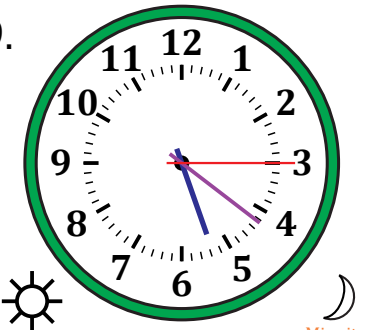

5:21:15 PM

10.
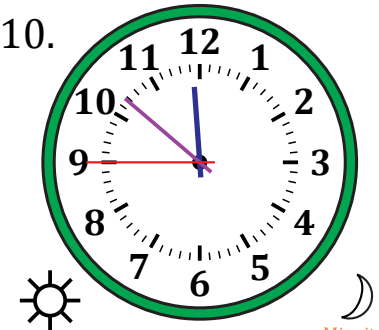

11:51:45 PM

11.
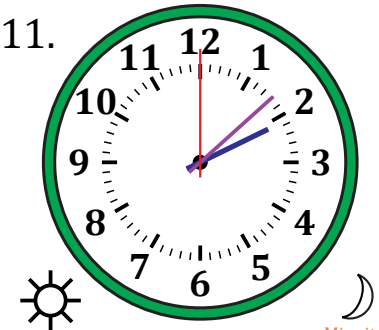

2:08:00 PM

12.
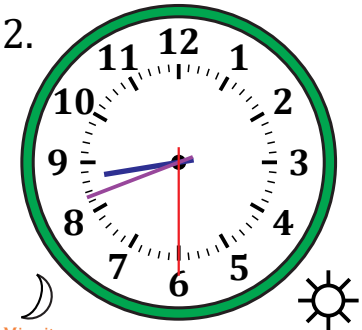

8:41:30 AM