Place d'Aiguiles sur Une Horloge Analogique (J)

Nom: _____ Date: _____

Placer les aiguilles de l'horloge pour qu'elles montrent le temps indiqué.

1.
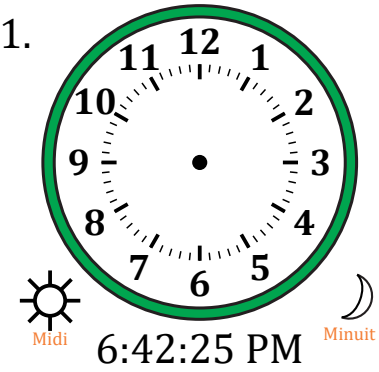

6:42:25 PM

2.
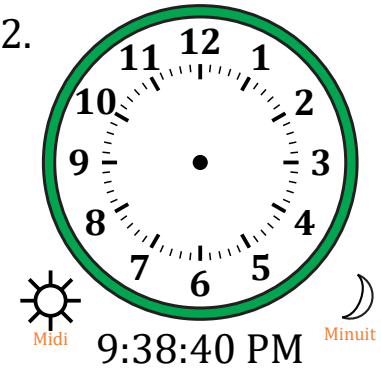

9:38:40 PM

3.
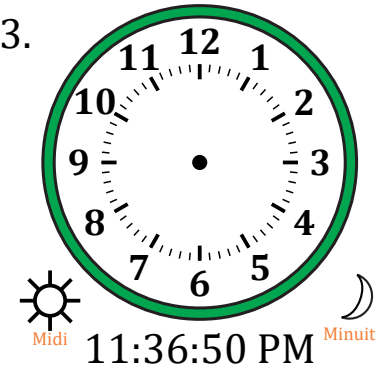

11:36:50 PM

4.
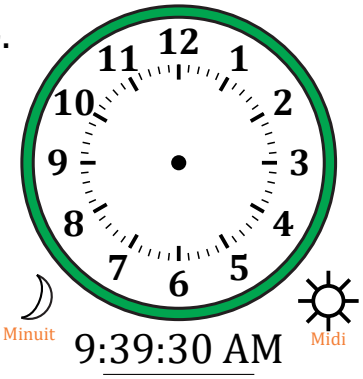

9:39:30 AM

5.
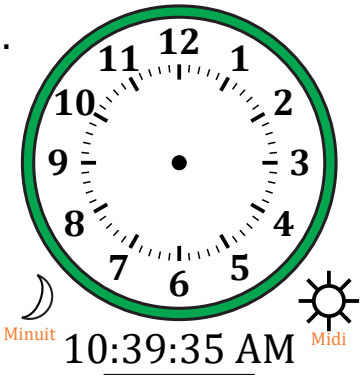

10:39:35 AM

6.
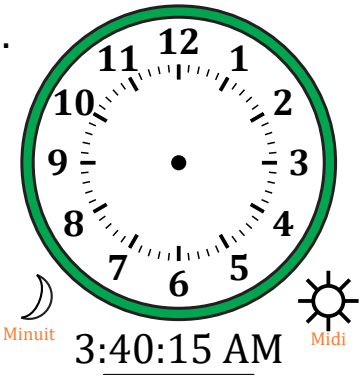

3:40:15 AM

7.
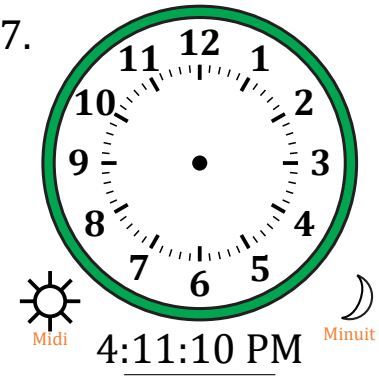

4:11:10 PM

8.
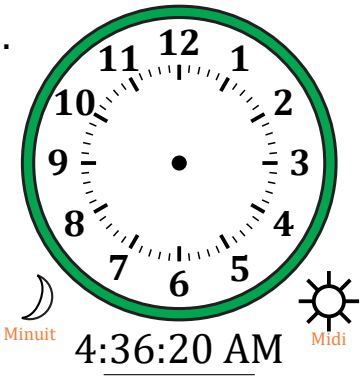

4:36:20 AM

9.
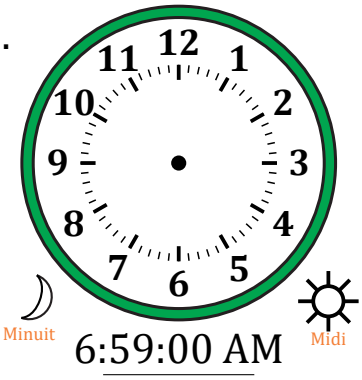

6:59:00 AM

10.
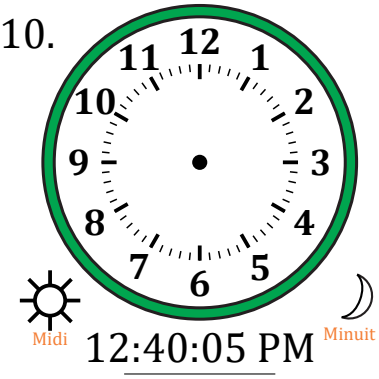

12:40:05 PM

11.
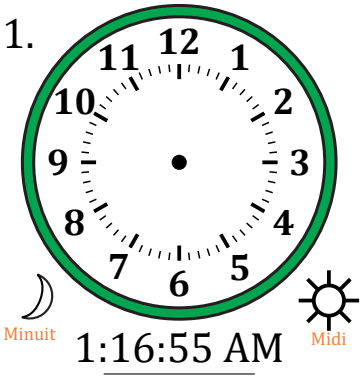

1:16:55 AM

12.
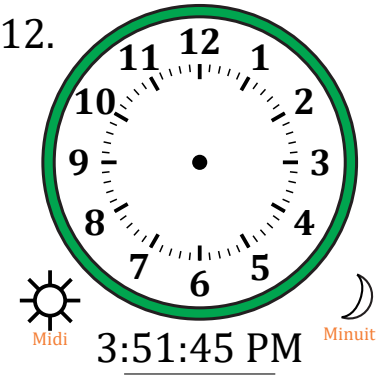

3:51:45 PM

Place d'Aiguiles sur Une Horloge Analogique (J) Solutions

Nom: _____ Date: _____

Placer les aiguilles de l'horloge pour qu'elles montrent le temps indiqué.

1. 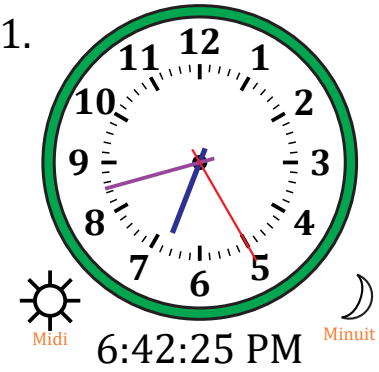

6:42:25 PM

2. 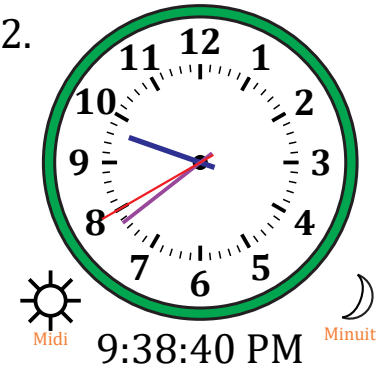

9:38:40 PM

3. 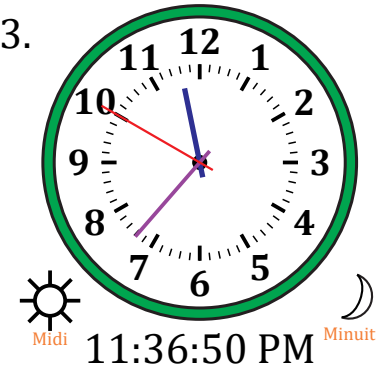

11:36:50 PM

4. 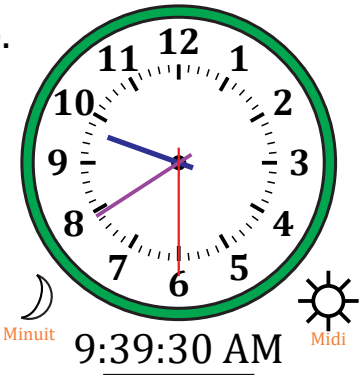

9:39:30 AM

5. 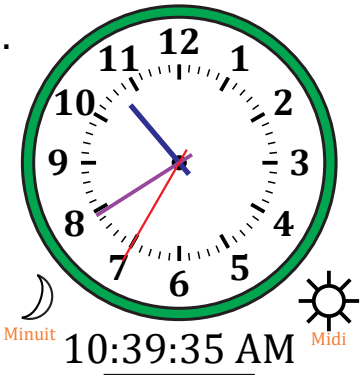

10:39:35 AM

6. 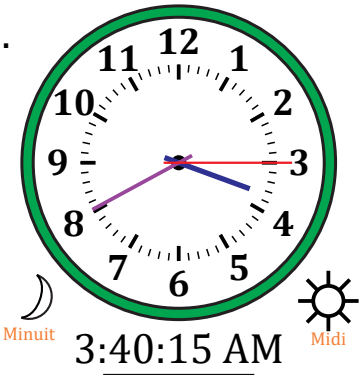

3:40:15 AM

7. 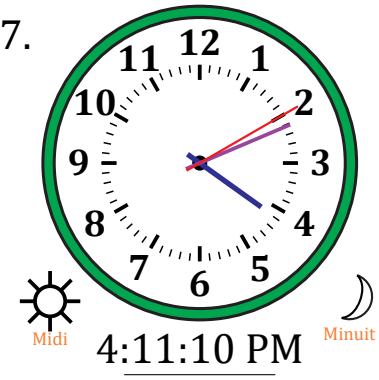

4:11:10 PM

8. 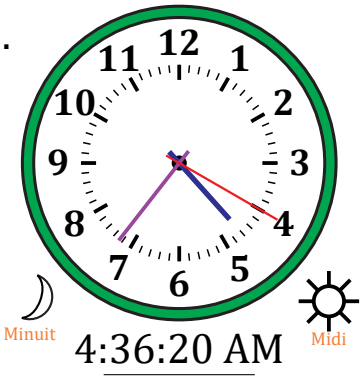

4:36:20 AM

9. 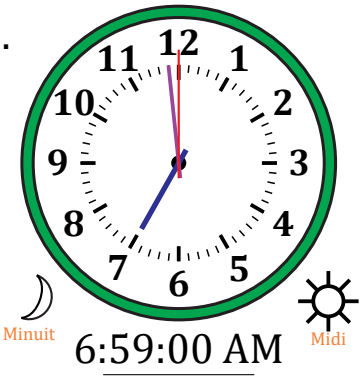

6:59:00 AM

10. 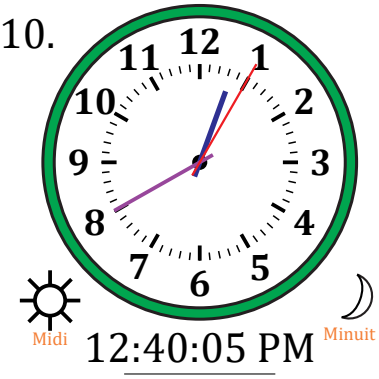

12:40:05 PM

11. 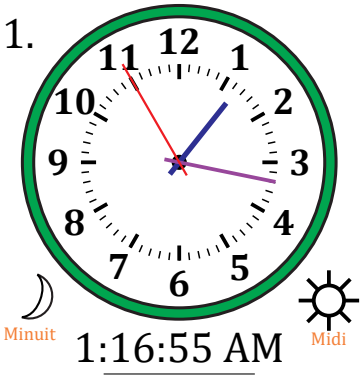

1:16:55 AM

12. 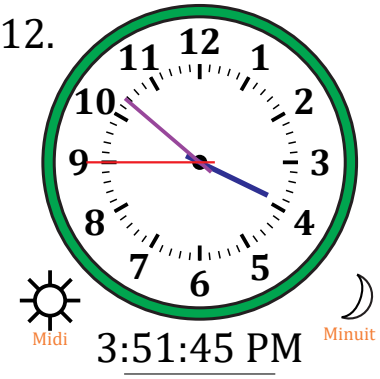

3:51:45 PM