Place d'Aiguiles sur Une Horloge Analogique (G)

Nom: _____ Date: _____

Placer les aiguilles de l'horloge pour qu'elles montrent le temps indiqué.

1. 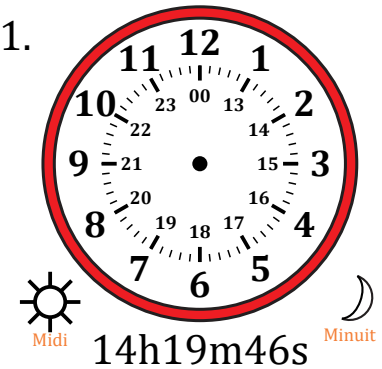

14h19m46s

2. 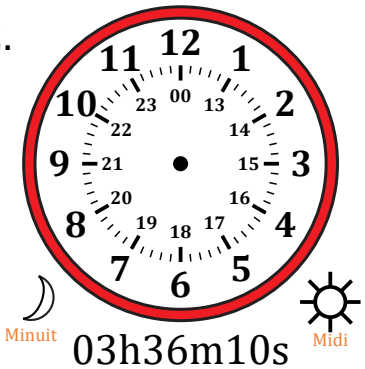

03h36m10s

3. 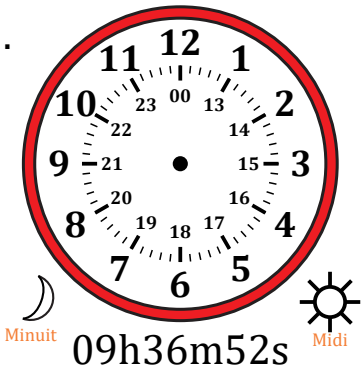

09h36m52s

4. 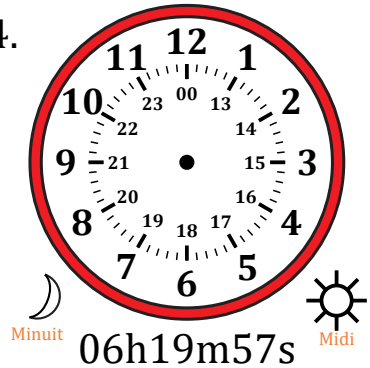

06h19m57s

5. 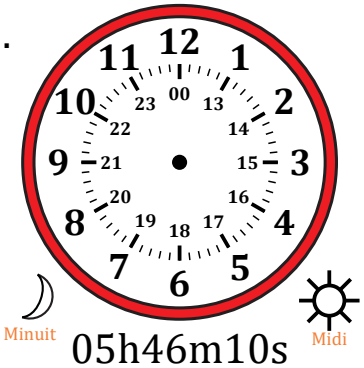

05h46m10s

6. 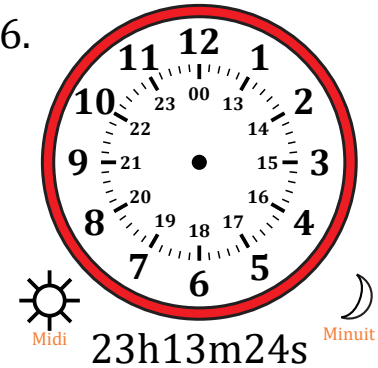

23h13m24s

7. 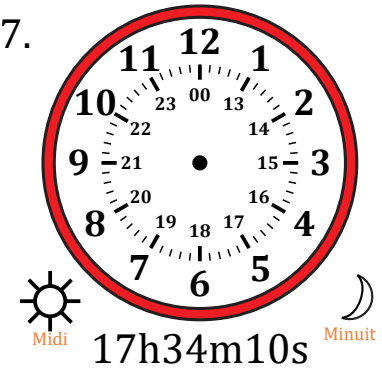

17h34m10s

8. 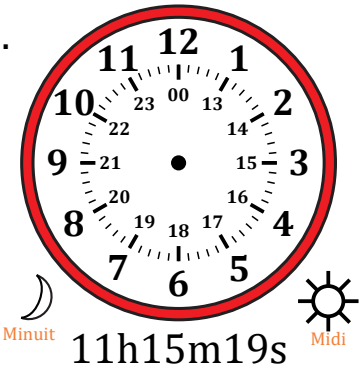

11h15m19s

9. 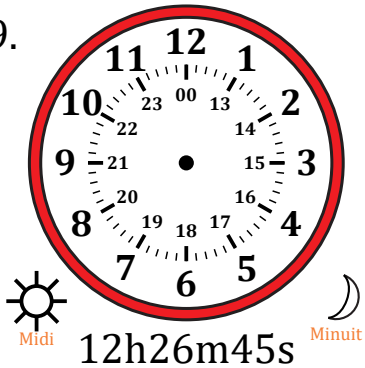

12h26m45s

10. 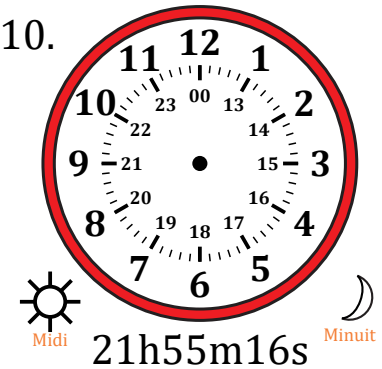

21h55m16s

11. 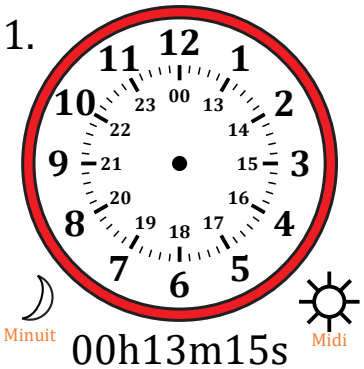

00h13m15s

12. 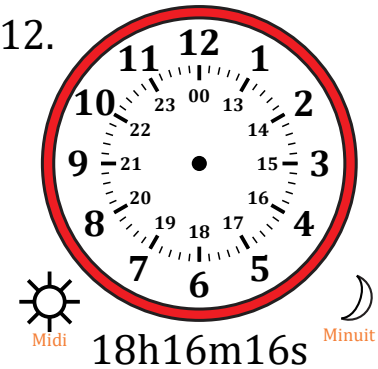

18h16m16s

Place d'Aiguiles sur Une Horloge Analogique (G) Solutions

Nom: _____ Date: _____

Placer les aiguilles de l'horloge pour qu'elles montrent le temps indiqué.

1. 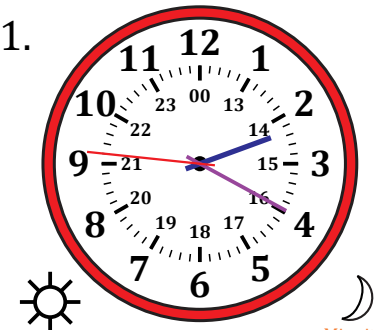

14h19m46s

2. 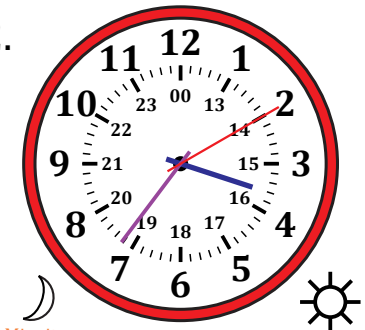

03h36m10s

3. 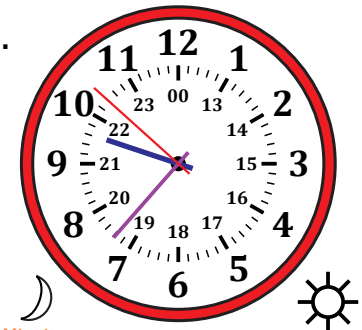

09h36m52s

4. 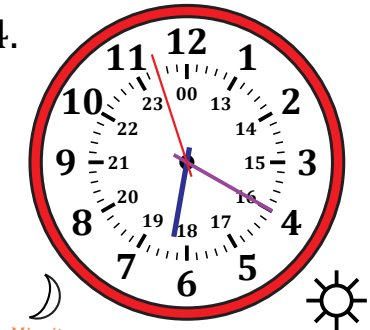

06h19m57s

5. 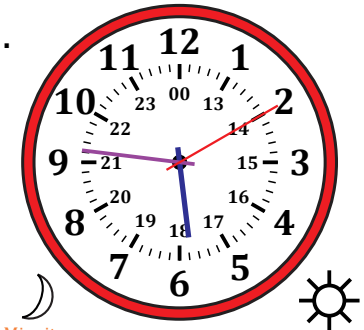

05h46m10s

6. 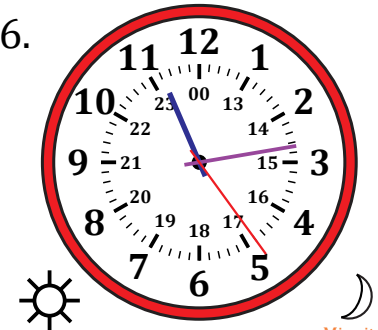

23h13m24s

7. 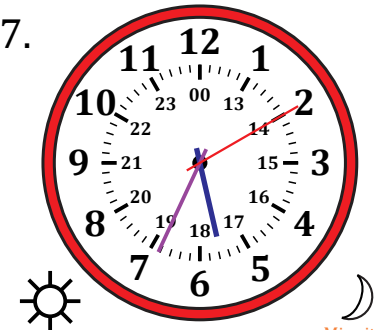

17h34m10s

8. 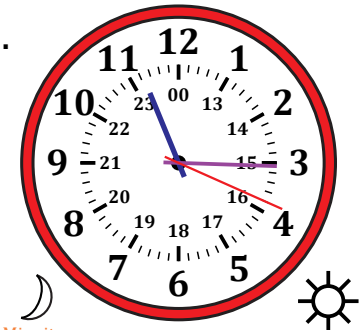

11h15m19s

9. 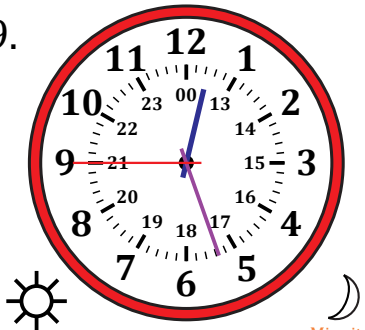

12h26m45s

10. 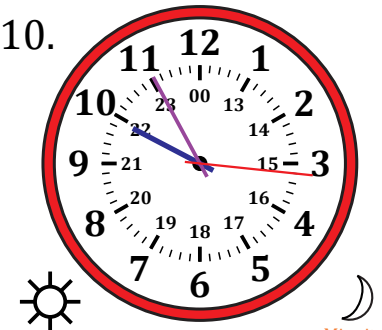

21h55m16s

11. 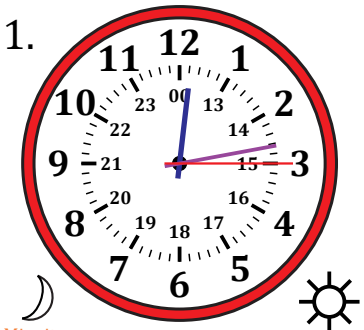

00h13m15s

12. 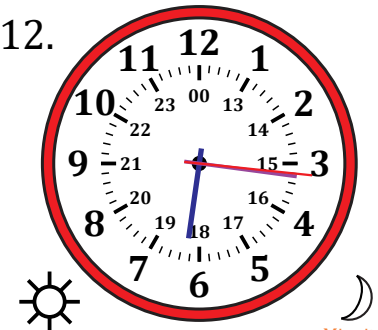

18h16m16s