Place d'Aiguiles sur Une Horloge Analogique (H)

Nom: _____ Date: _____

Placer les aiguilles de l'horloge pour qu'elles montrent le temps indiqué.

1. 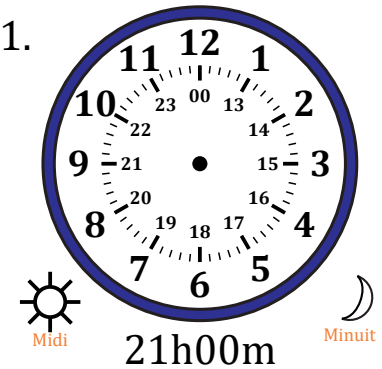

21h00m

2. 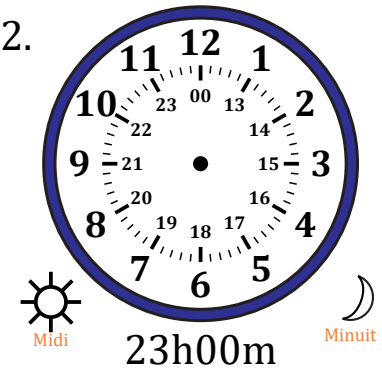

23h00m

3. 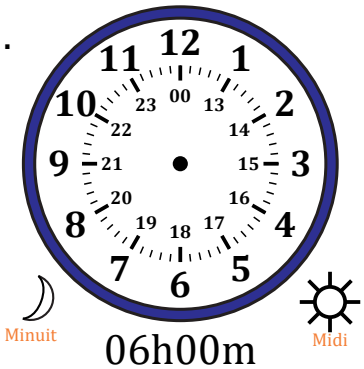

06h00m

4. 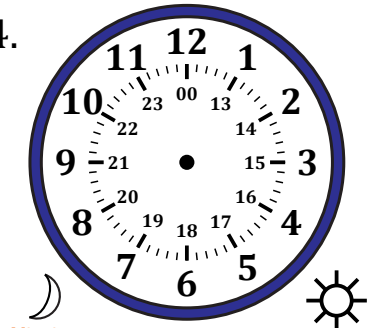

08h00m

5. 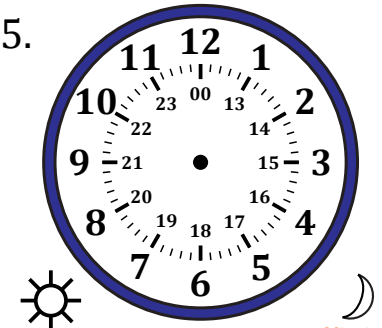

18h00m

6. 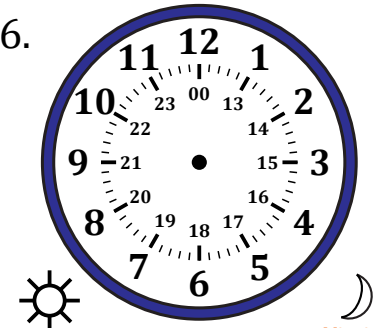

15h00m

7. 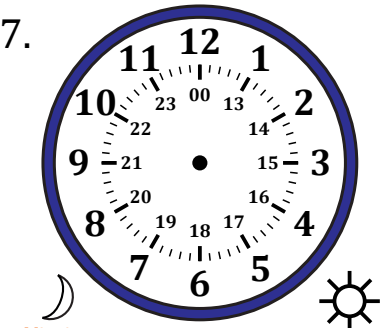

05h00m

8. 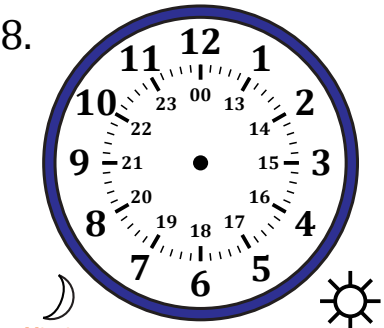

00h00m

9. 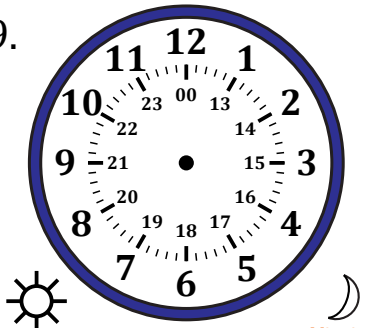

13h00m

10. 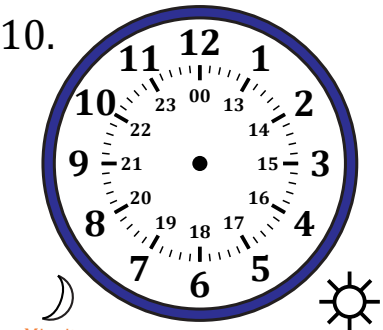

11h00m

11. 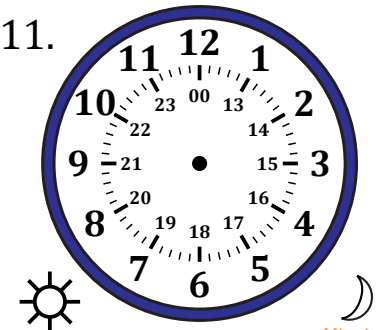

17h00m

12. 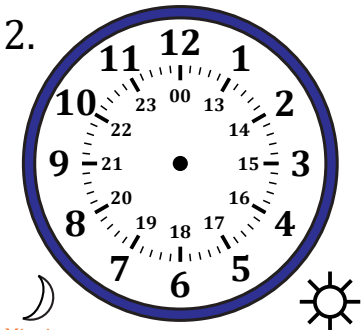

02h00m

Place d'Aiguiles sur Une Horloge Analogique (H) Solutions

Nom: _____ Date: _____

Placer les aiguilles de l'horloge pour qu'elles montrent le temps indiqué.

1.
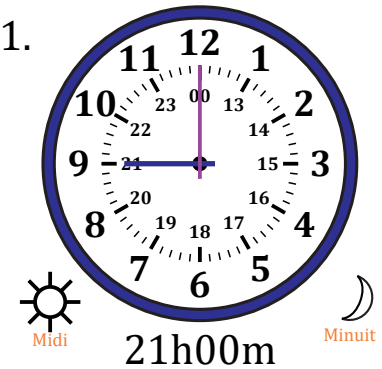

21h00m

2.
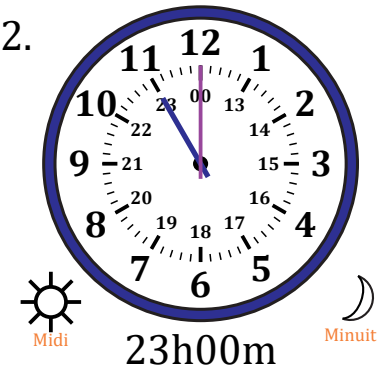

23h00m

3.
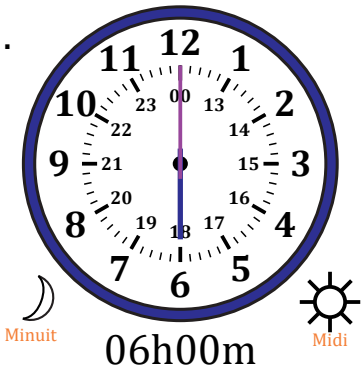

06h00m

4.
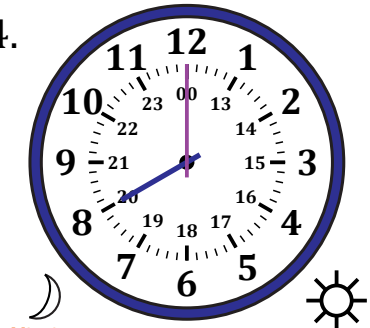

08h00m

5.
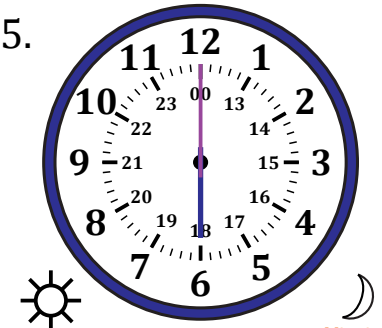

18h00m

6.
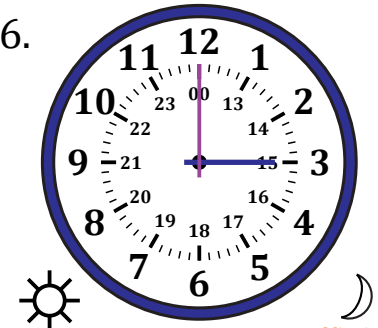

15h00m

7.
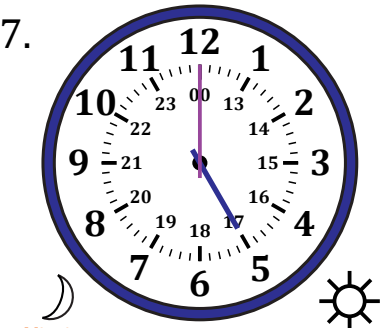

05h00m

8.
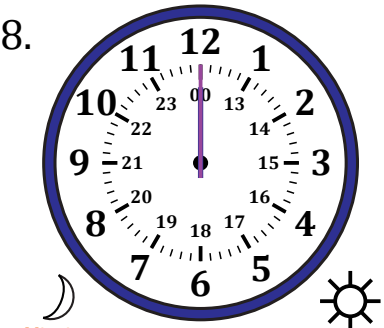

00h00m

9.
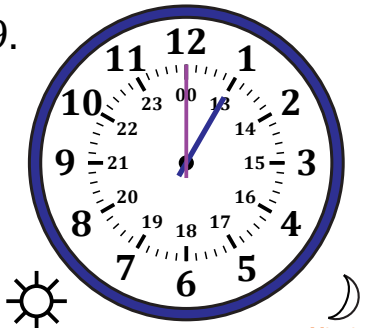

13h00m

10.
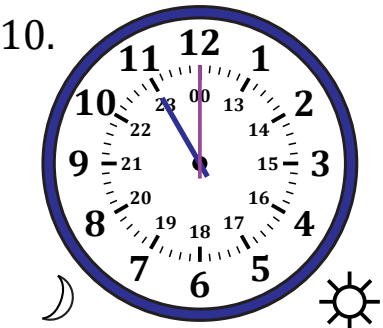

11h00m

11.
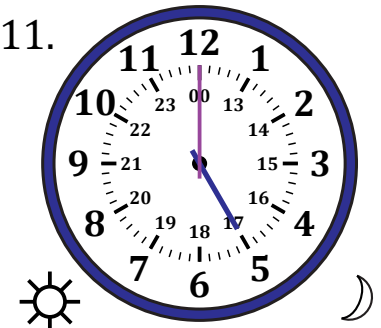

17h00m

12.
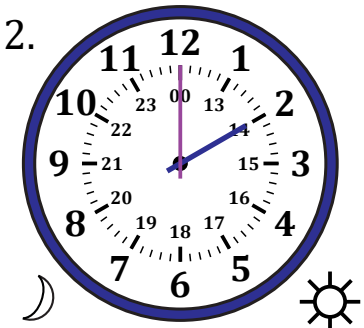

02h00m