Place d'Aiguiles sur Une Horloge Analogique (B)

Nom: _____ Date: _____

Placer les aiguilles de l'horloge pour qu'elles montrent le temps indiqué.

1. 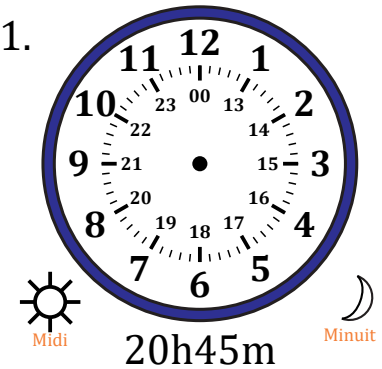

20h45m

2. 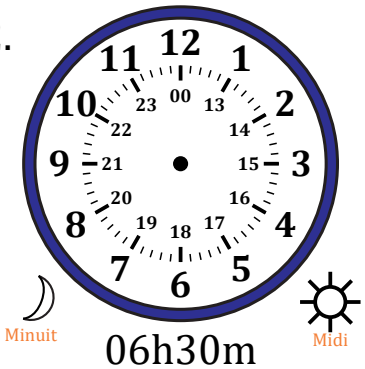

06h30m

3. 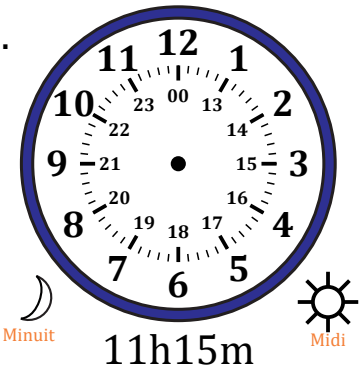

11h15m

4. 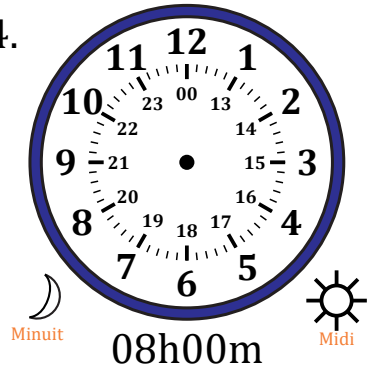

08h00m

5. 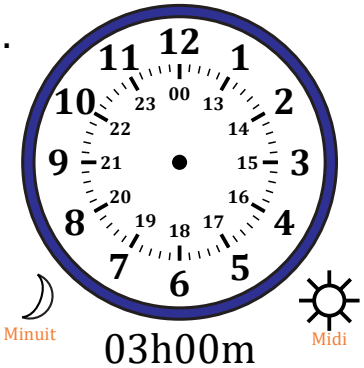

03h00m

6. 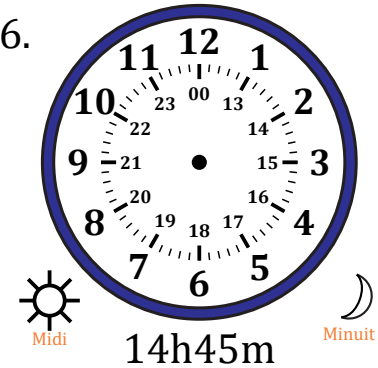

14h45m

7. 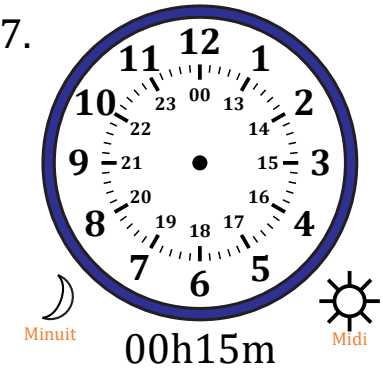

00h15m

8. 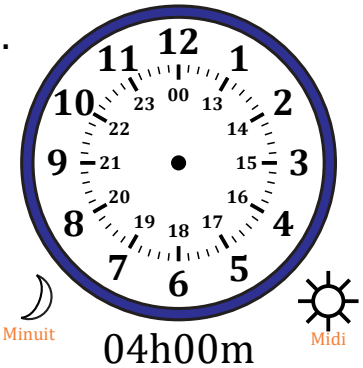

04h00m

9. 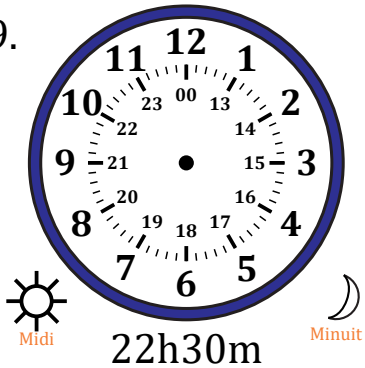

22h30m

10. 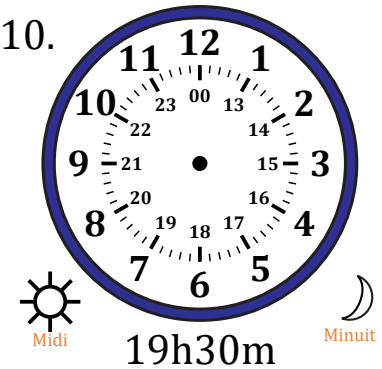

19h30m

11. 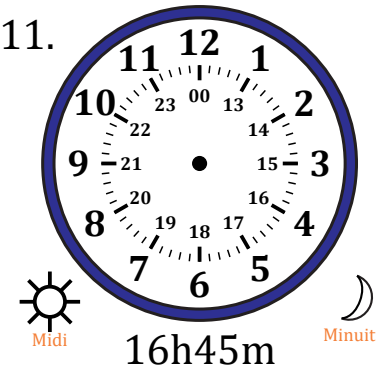

16h45m

12. 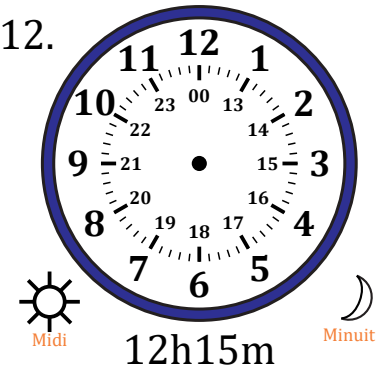

12h15m

Place d'Aiguiles sur Une Horloge Analogique (B) Solutions

Nom: _____ Date: _____

Placer les aiguilles de l'horloge pour qu'elles montrent le temps indiqué.

1. 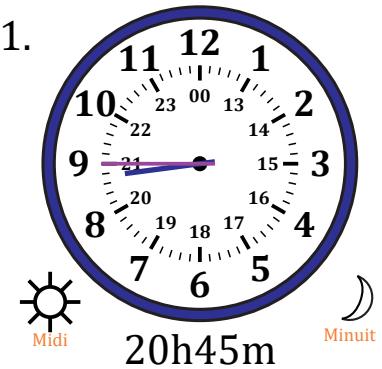

20h45m

2. 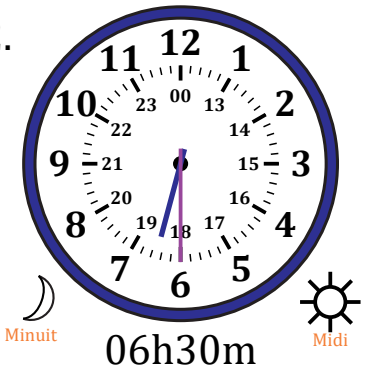

06h30m

3. 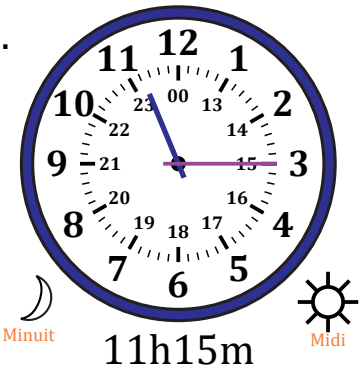

11h15m

4. 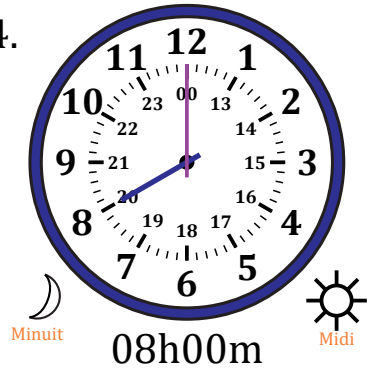

08h00m

5. 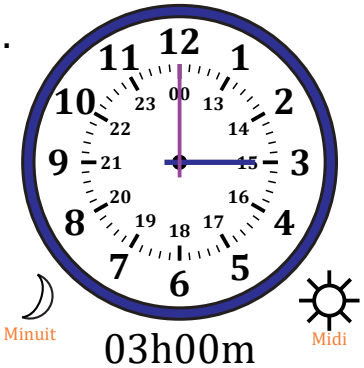

03h00m

6. 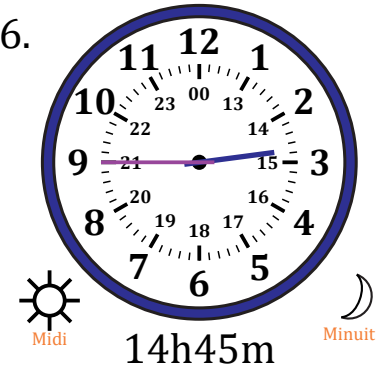

14h45m

7. 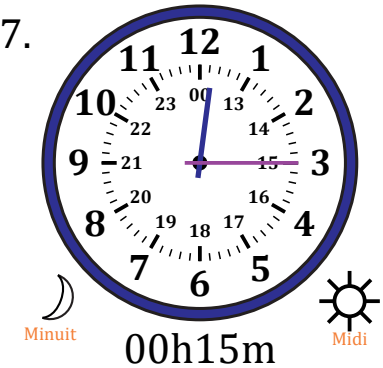

00h15m

8. 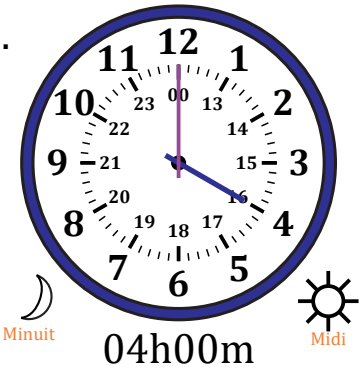

04h00m

9. 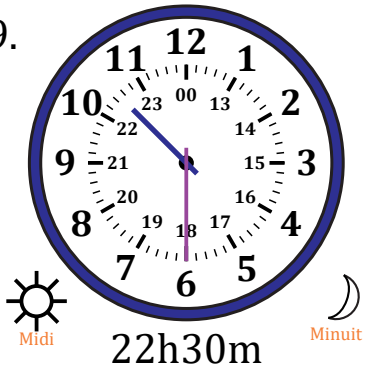

22h30m

10. 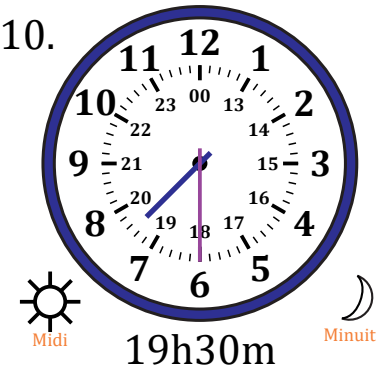

19h30m

11. 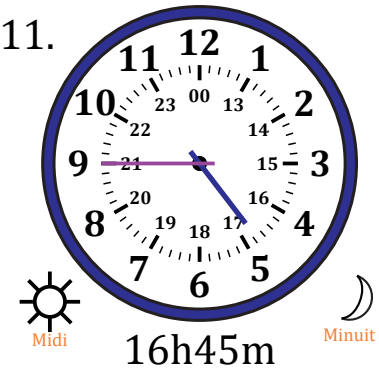

16h45m

12. 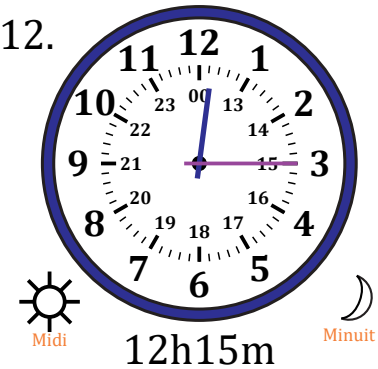

12h15m