Place d'Aiguiles sur Une Horloge Analogique (J)

Nom: _____ Date: _____

Placer les aiguilles de l'horloge pour qu'elles montrent le temps indiqué.

1. 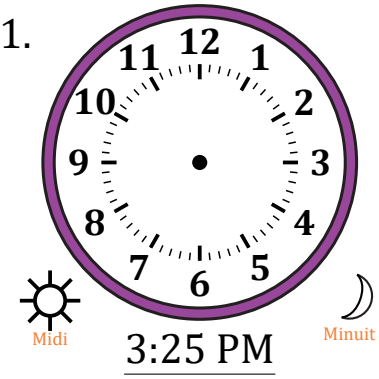

3:25 PM

2. 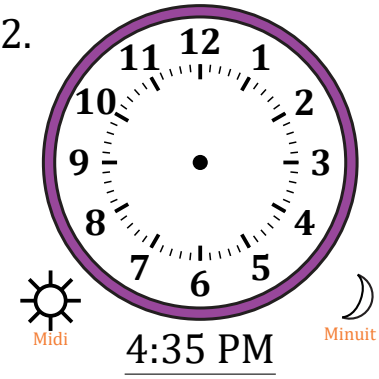

4:35 PM

3. 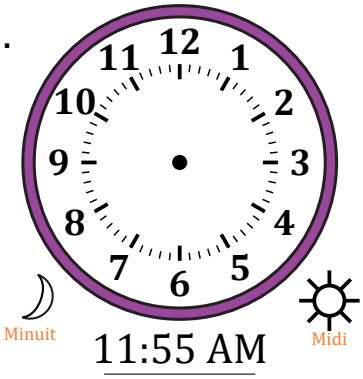

11:55 AM

4. 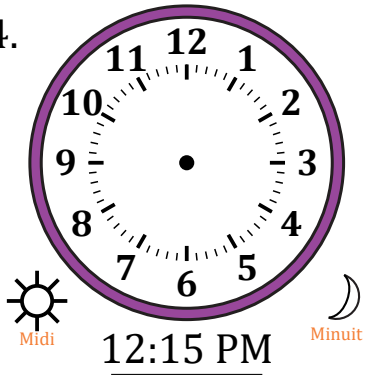

12:15 PM

5. 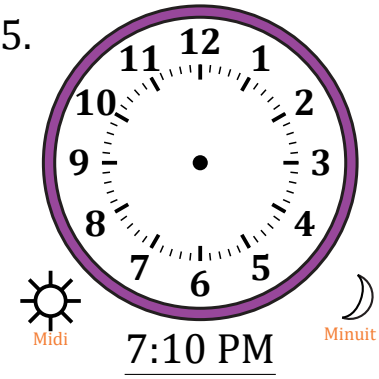

7:10 PM

6. 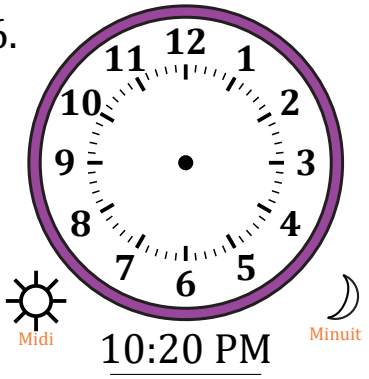

10:20 PM

7. 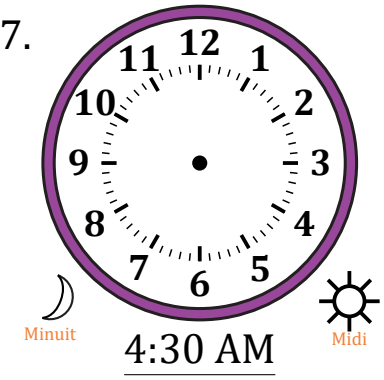

4:30 AM

8. 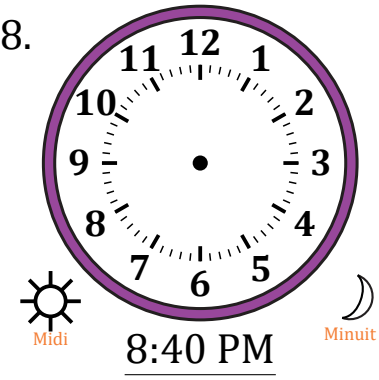

8:40 PM

9. 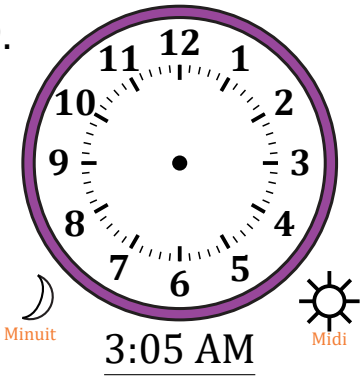

3:05 AM

10. 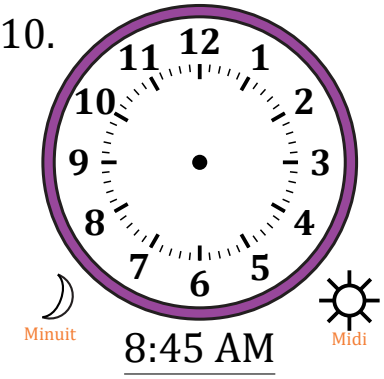

8:45 AM

11. 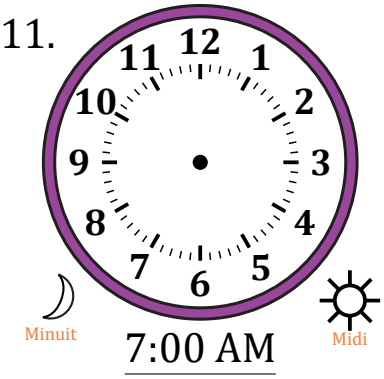

7:00 AM

12. 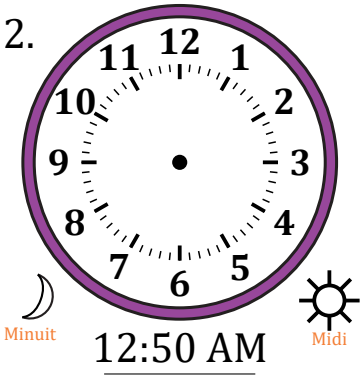

12:50 AM

Place d'Aiguiles sur Une Horloge Analogique (J) Solutions

Nom: _____ Date: _____

Placer les aiguilles de l'horloge pour qu'elles montrent le temps indiqué.

1. 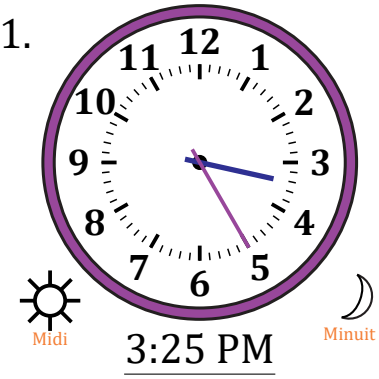

3:25 PM

2. 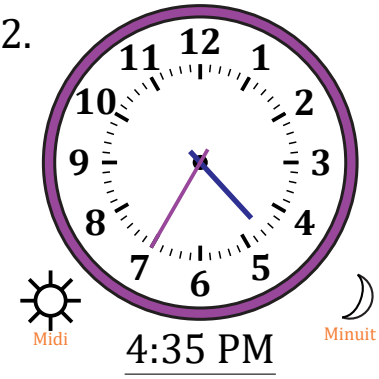

4:35 PM

3. 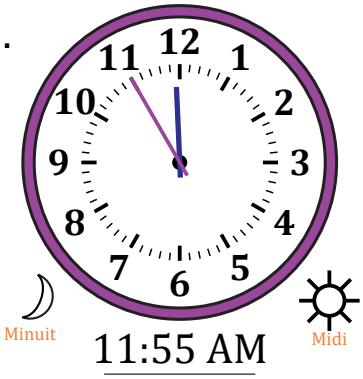

11:55 AM

4. 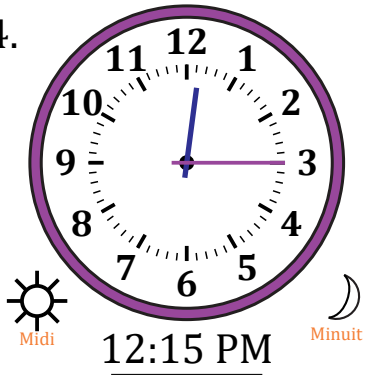

12:15 PM

5. 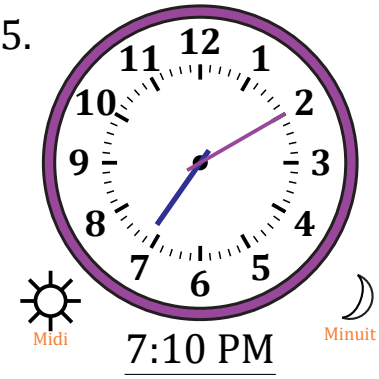

7:10 PM

6. 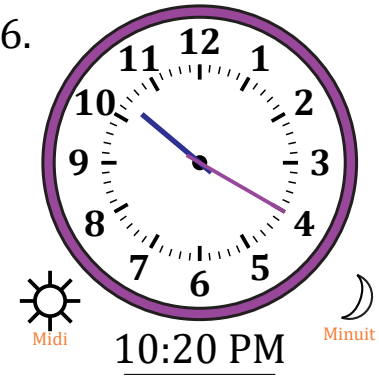

10:20 PM

7. 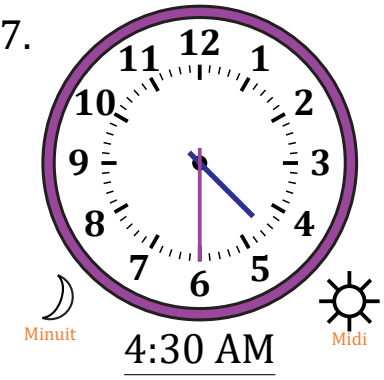

4:30 AM

8. 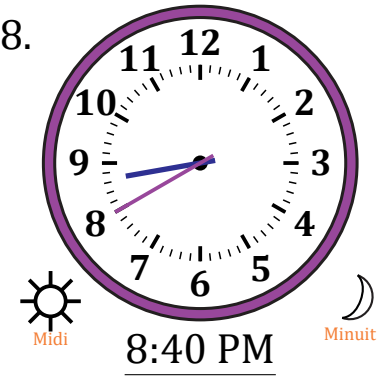

8:40 PM

9. 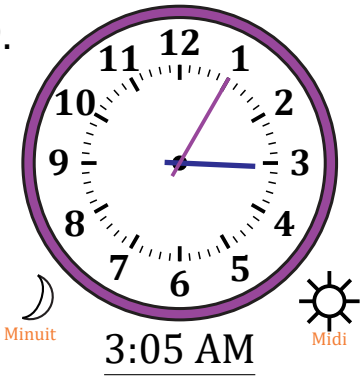

3:05 AM

10. 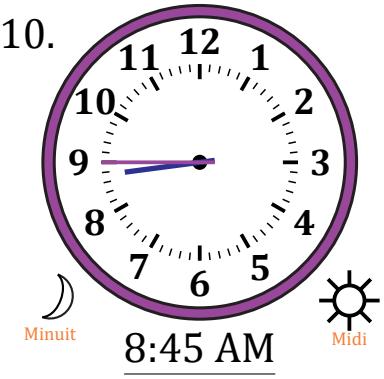

8:45 AM

11. 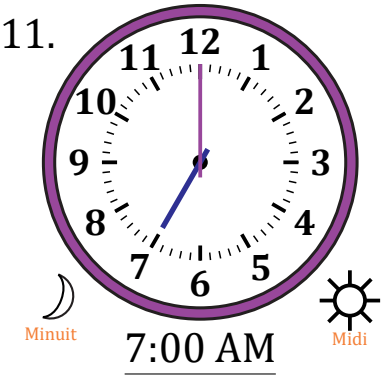

7:00 AM

12. 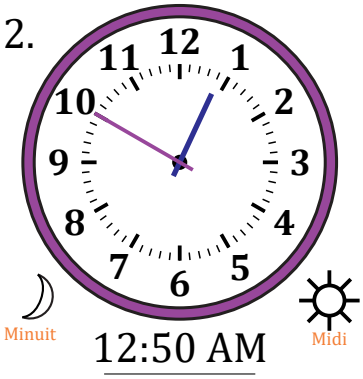

12:50 AM